veb-saytimiz: Zokirjon.com

Zokirjon.com veb-sayti orqali o‘zingiz uchun kerakli ma’lumotlarni yuklab oling.

+99890-530-88-18 nomerga telegramdan yozishingiz yoki jek456 izlab telegramga yozishingiz so‘raladi.

Telegramda murojaatingizga o‘z vaqtida javob beriladi.

Hujjat word variant dos. formatda beriladi.

Rus bog‘chalarga tayyorlov guruh fevral oyi ko‘rgazmani to‘liq holda olish uchun telegramdan yozing.

Telegram kanalimiz:

@maktabgacha_tt

Narxi: 15000

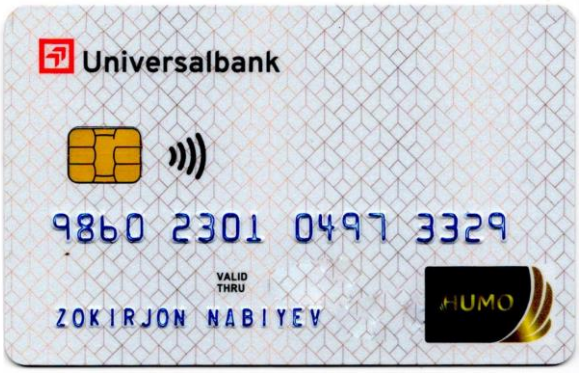

To‘lov uchun: HUMO 9860230104973329

Plastik egasi Nabiyev Zokirjon

DIQQAT!!!

Bu hujjatni hech kimga tarqatmaslik sharti bilan olishingiz mumkin.
Sizga bu OMONAT qilib beriladi.
To‘liq holda olganingizdan so‘ng:
Faqat o‘zingiz uchun foydalaning.
Hech kimga bermang hattoki eng yaqin insoningizga ham.
Internet veb-saytlarga joylamang.
Telegram orqali kanal va gruppalarga tarqatmang.

OMONATGA HIYONAT QILMANG.

Февраль

Тема месяца

Удивительный мир

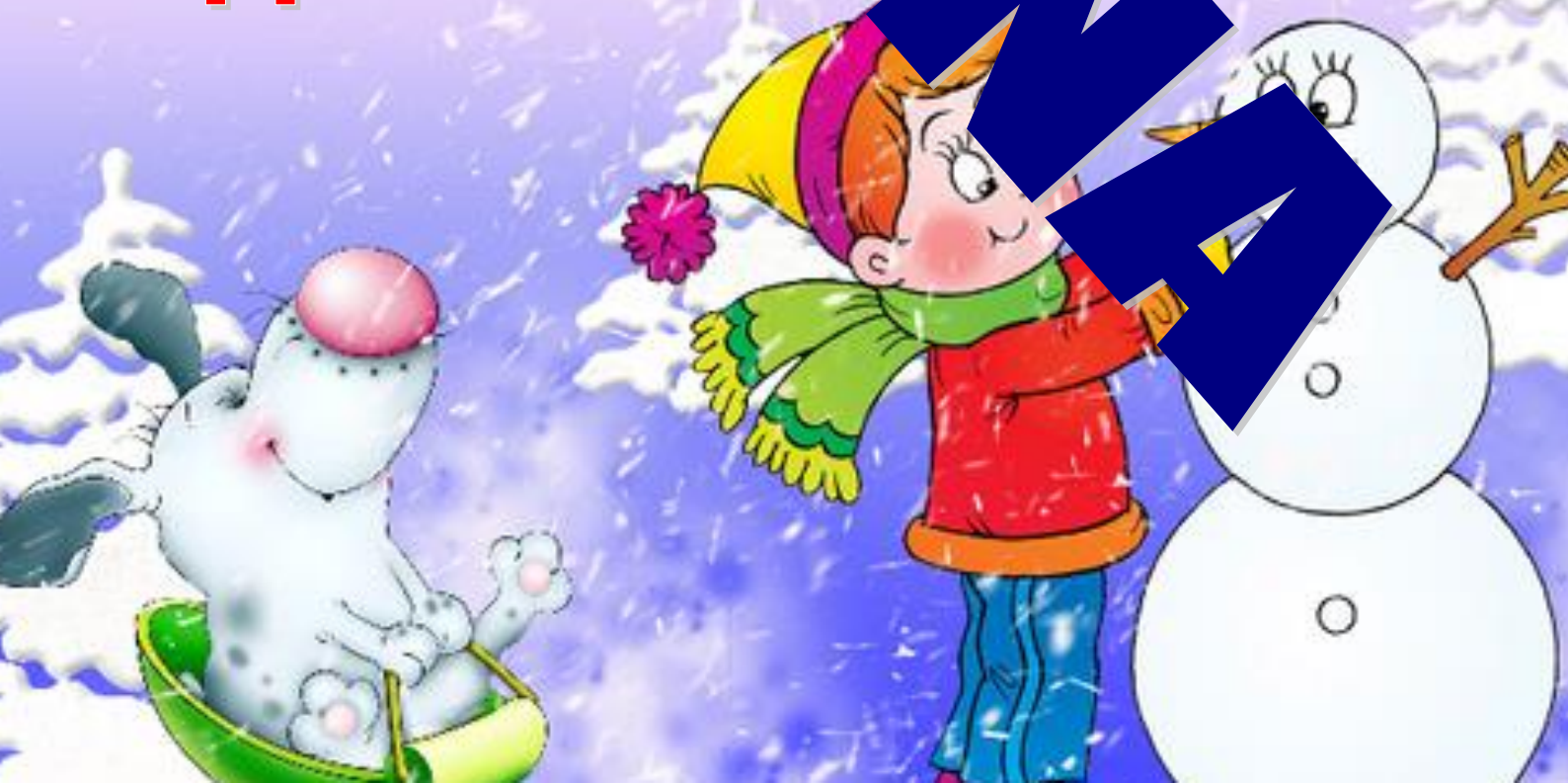

ЗАМЕНА

Подготовительная группа

1 неделя

Страны Советы

ЖАЛИЕВА

Подготовительная группа

2 неделя

Страны мира

ЖАЛИЕВА

Подготовительная группа

3 неделя

Великие деятели Узбекистана

ЖАМИШИД

Подготовительная группа

Неделя

История книги и человека

МАМИШКА

Январь

Подготовительная группа

Тема месяца:

Удивительный мир

1 неделя Страны соседи

2 неделя Страны мира

3 неделя Великие деятели Узбекистана

4 неделя История книги

ЖАМИЛА

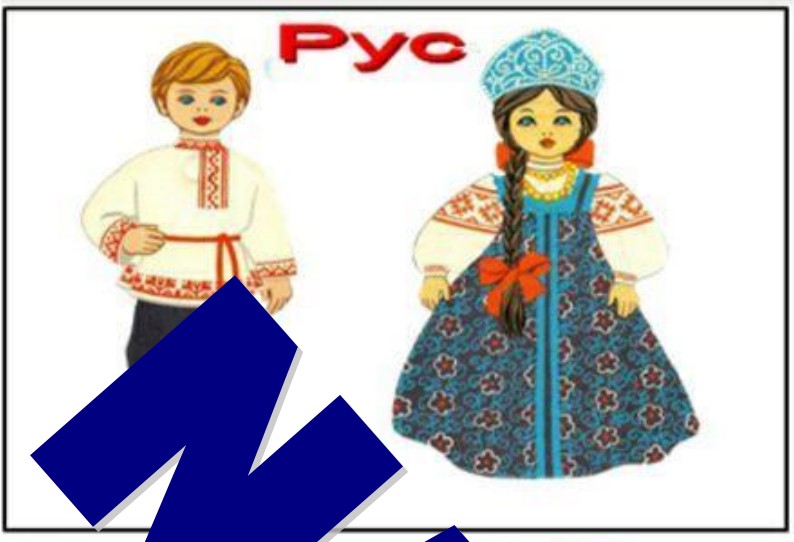

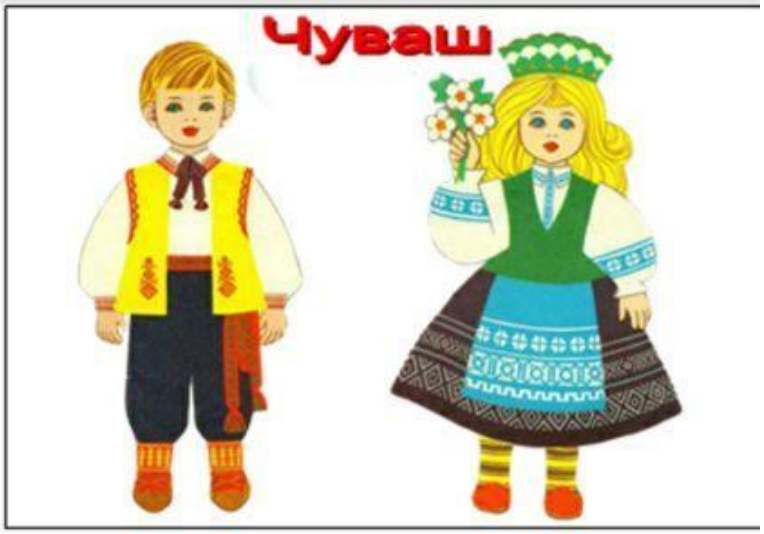

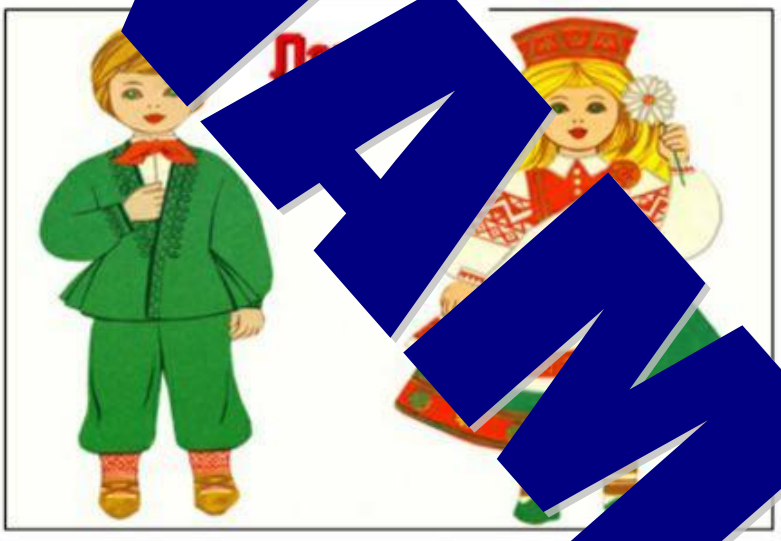

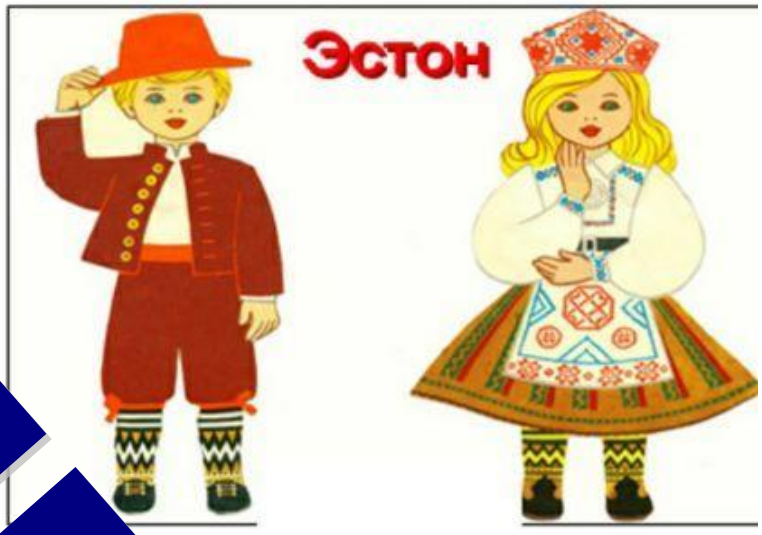

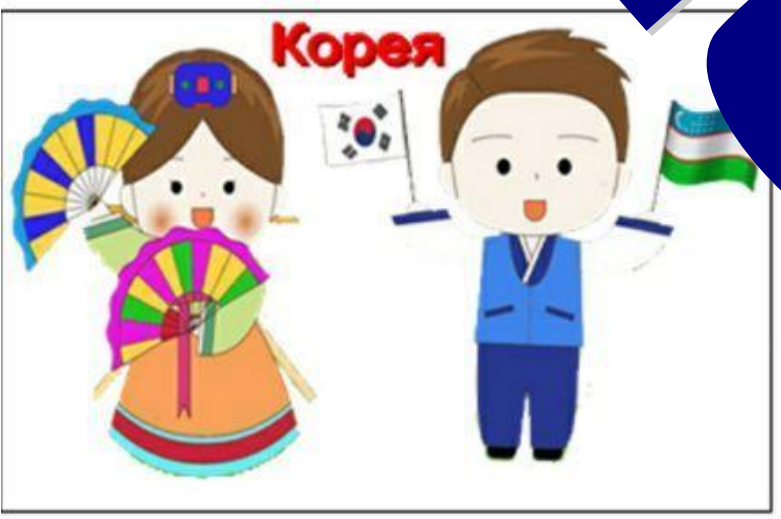

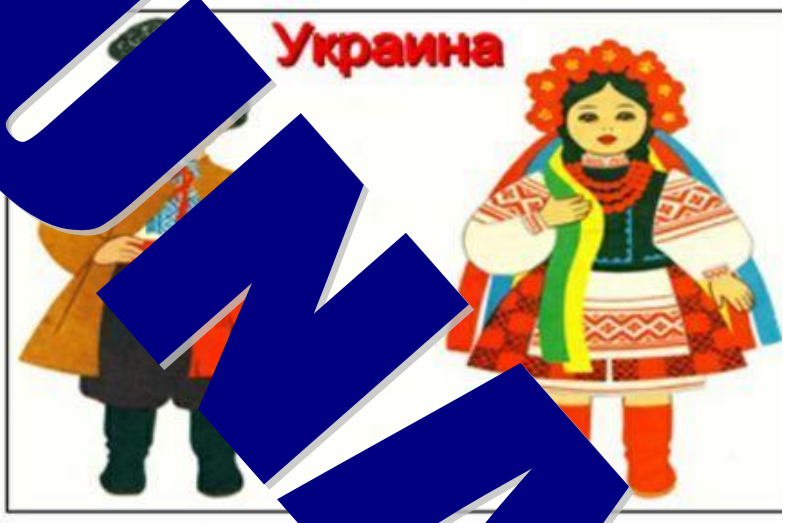

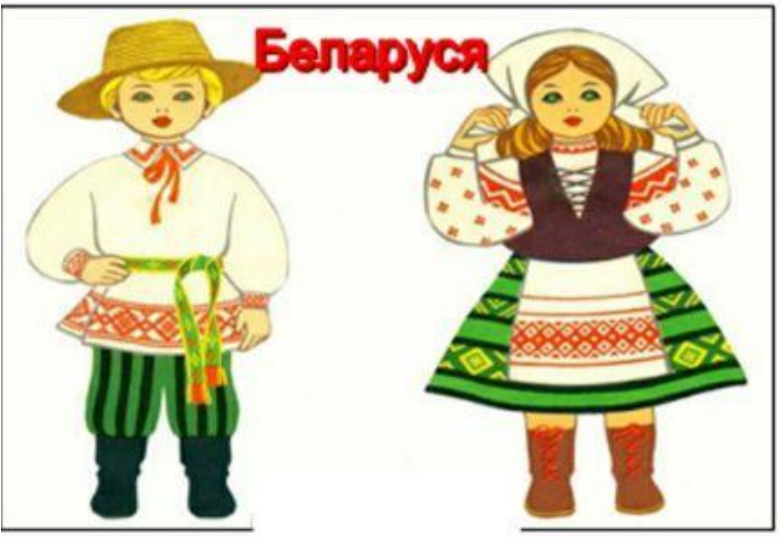

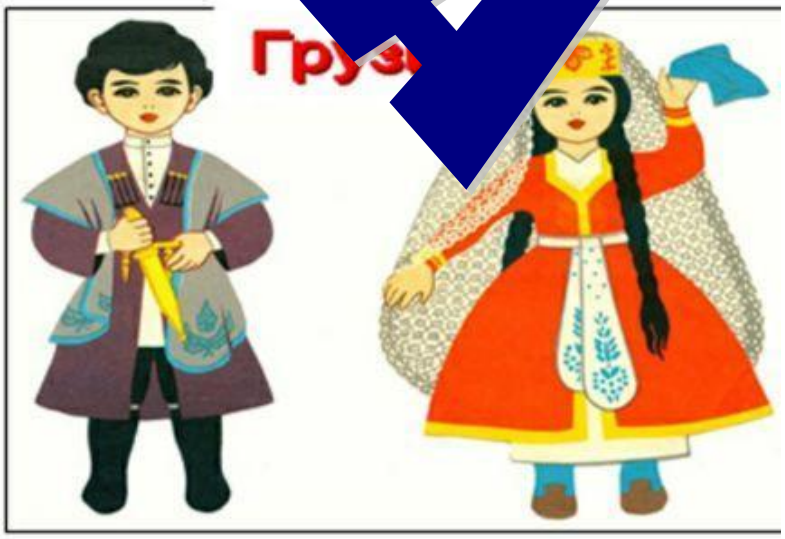

ЧАЙМИНА

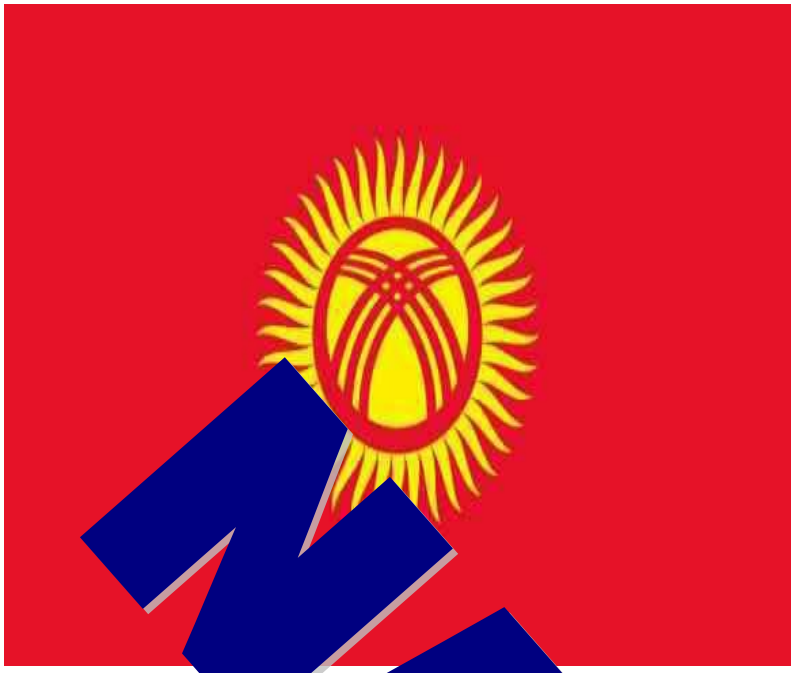

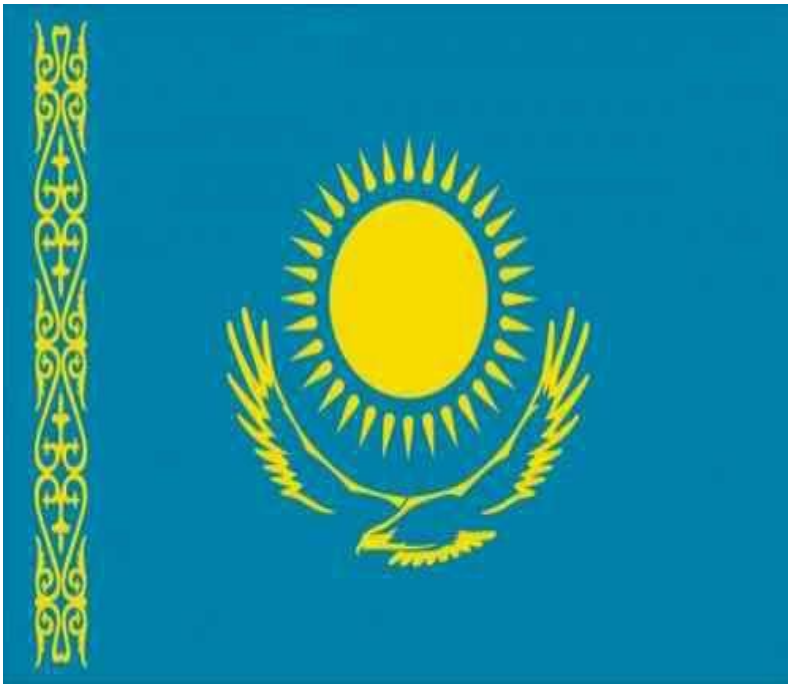

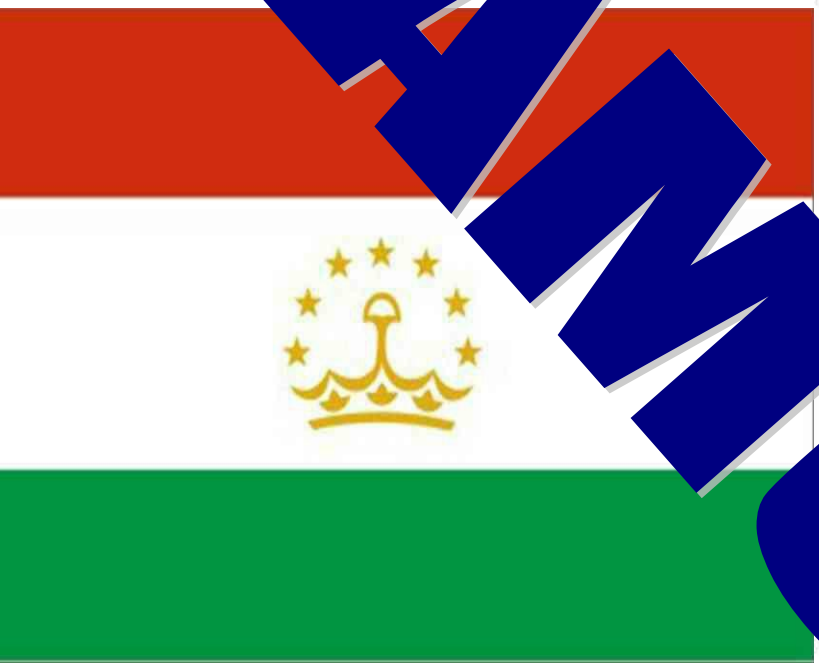

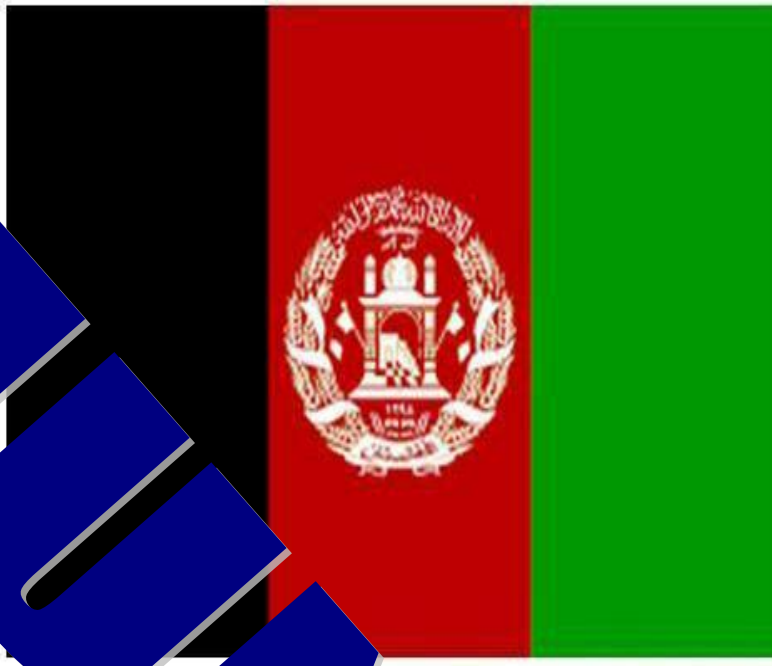

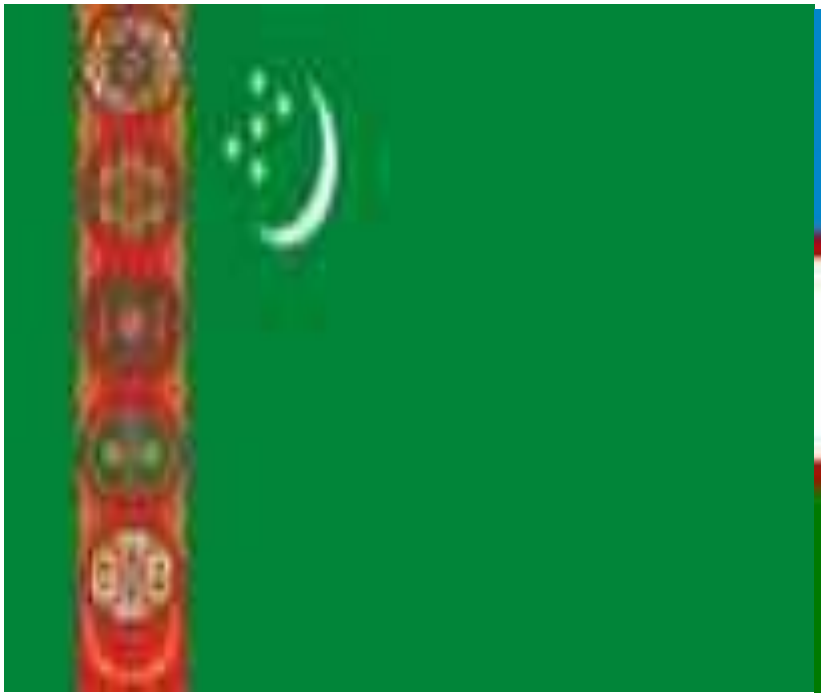

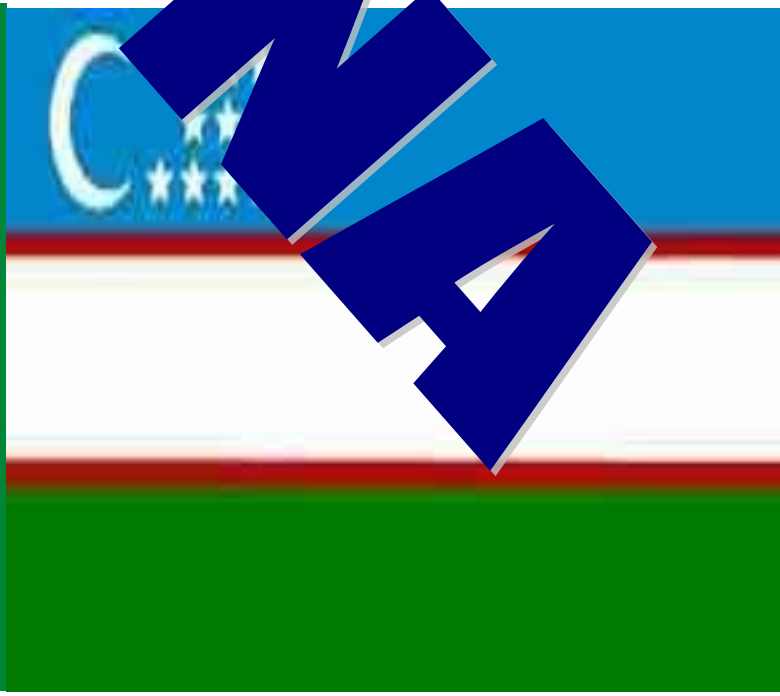

NAMUNA

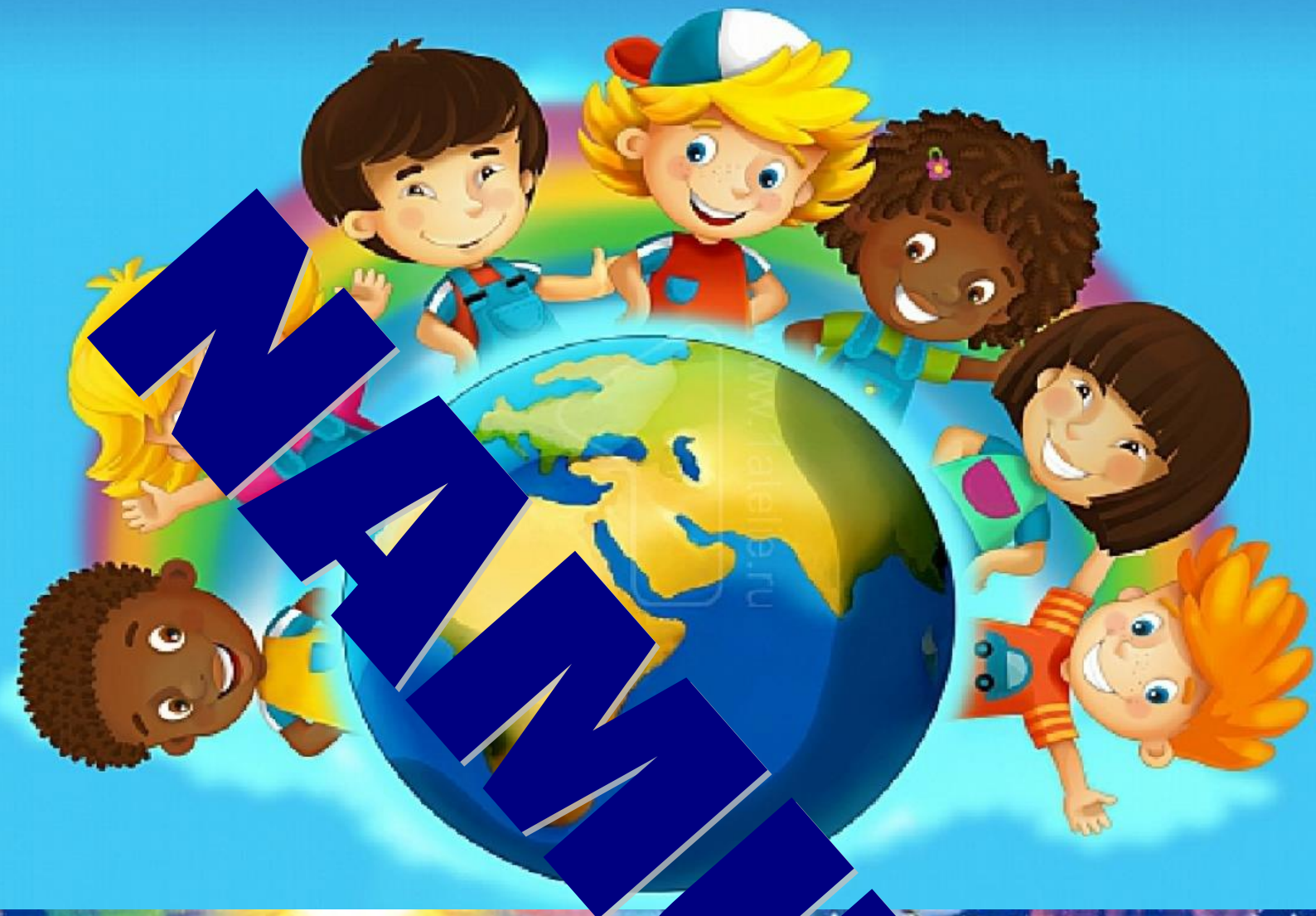

NAMUNA

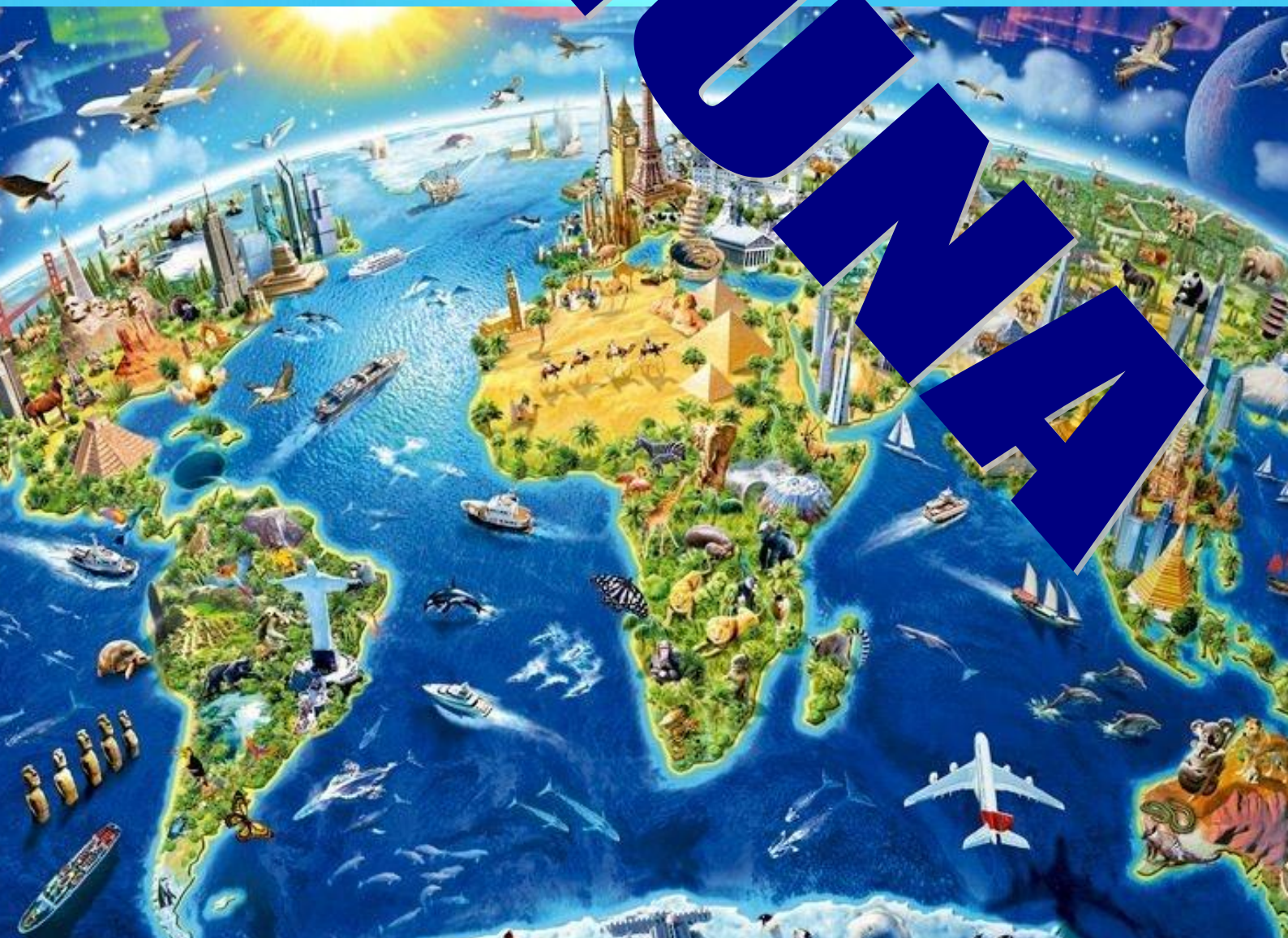

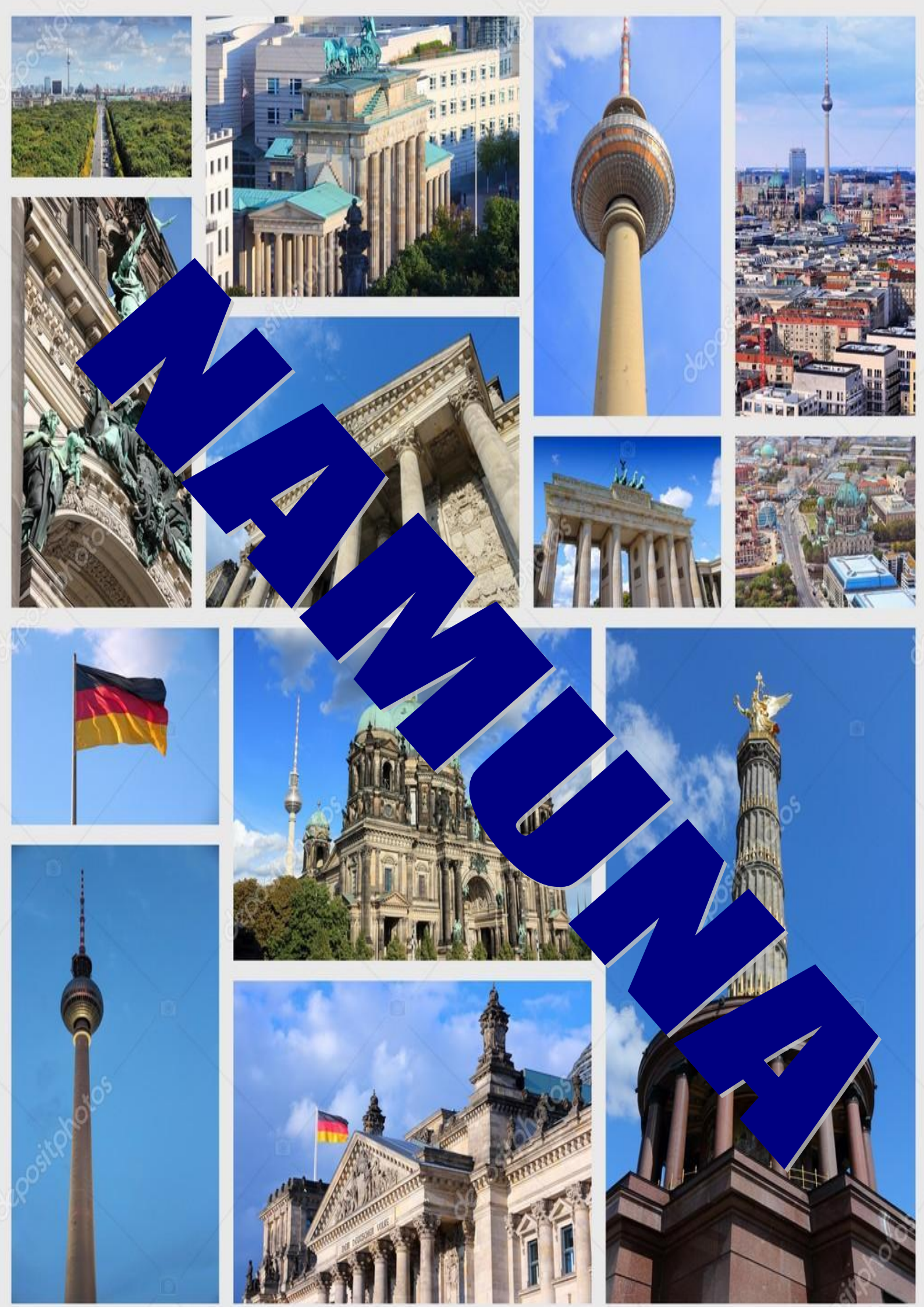
NAAMUINA

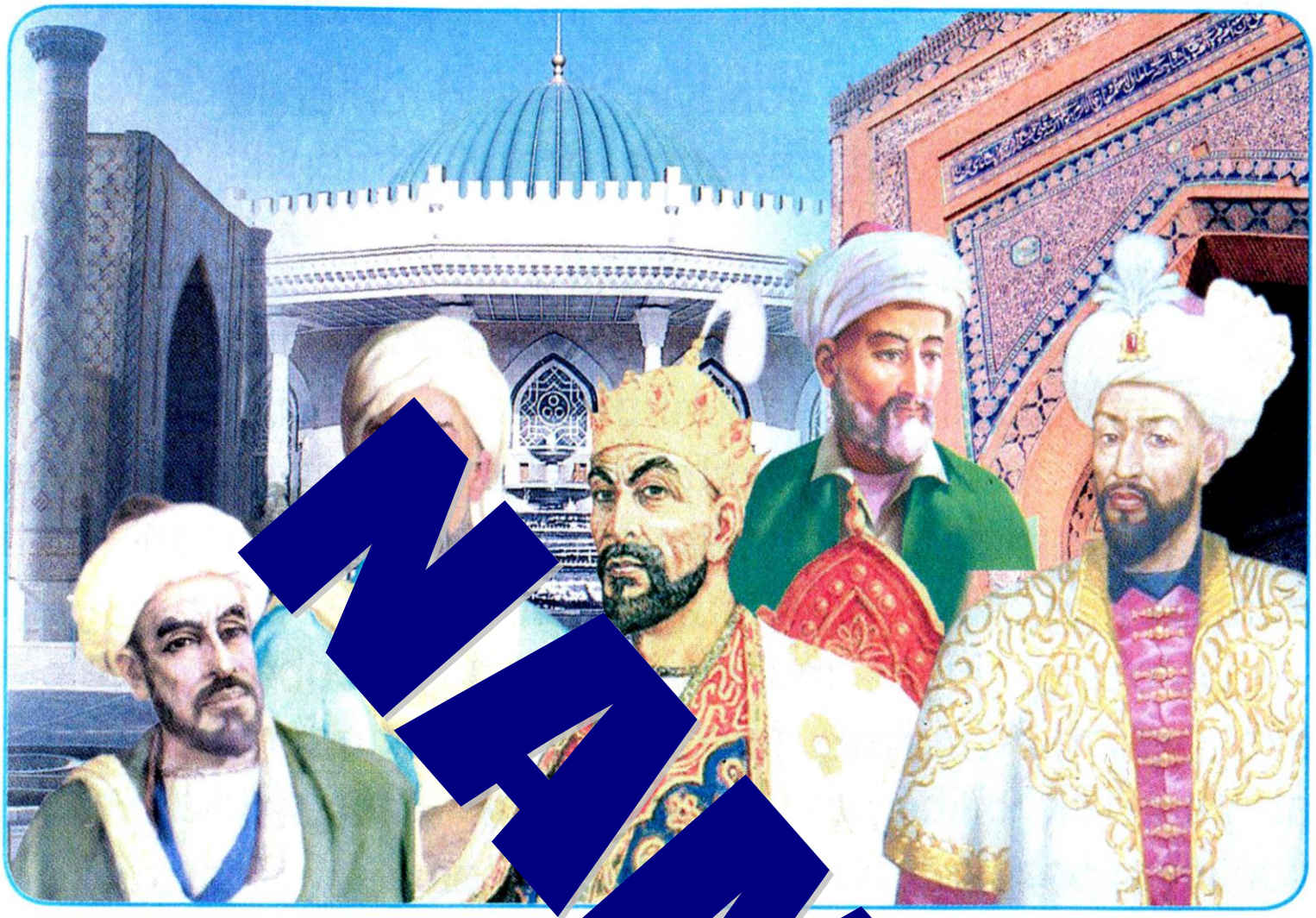

NAMUNA

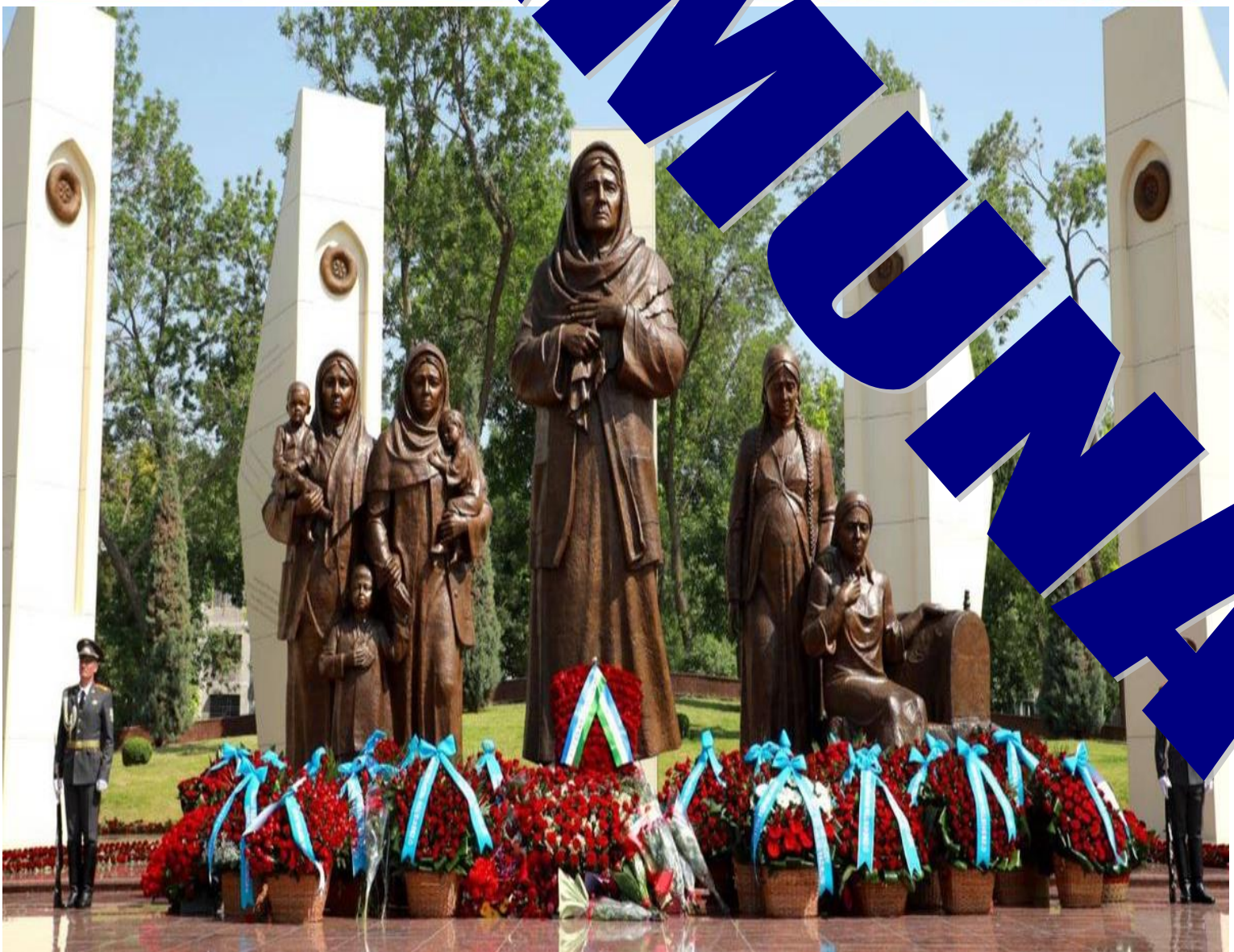

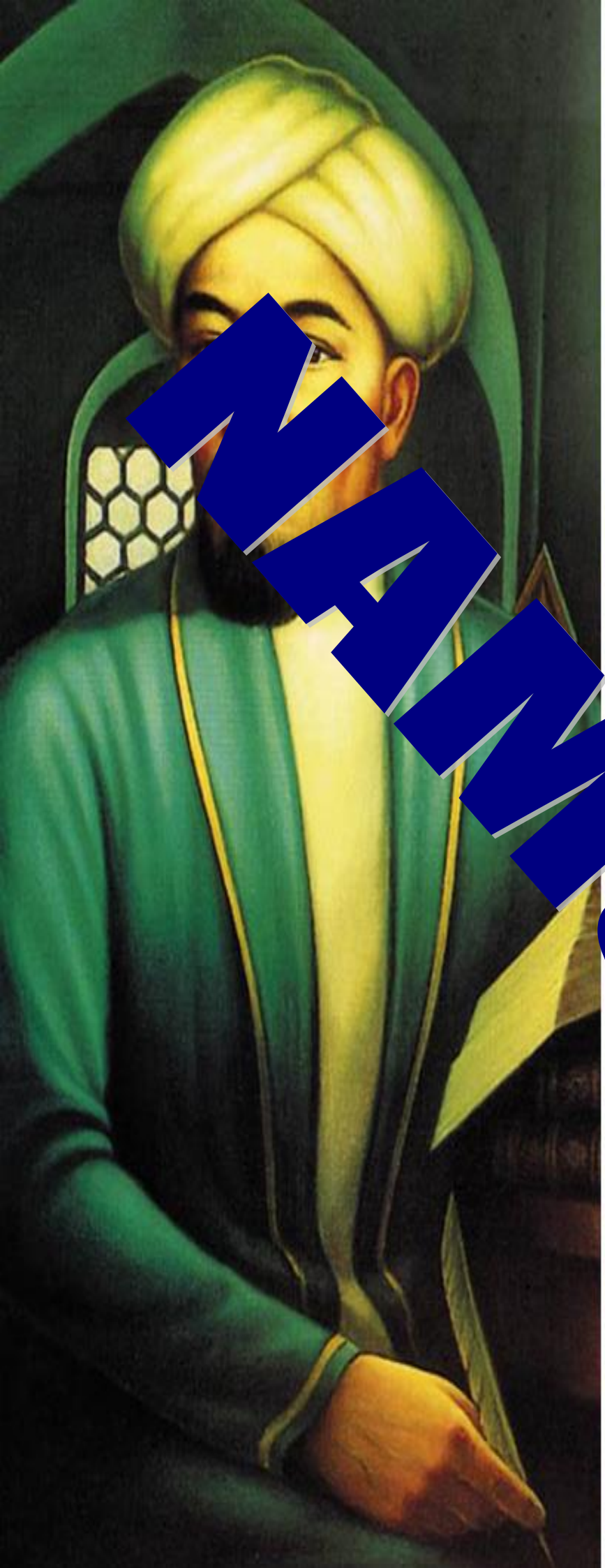

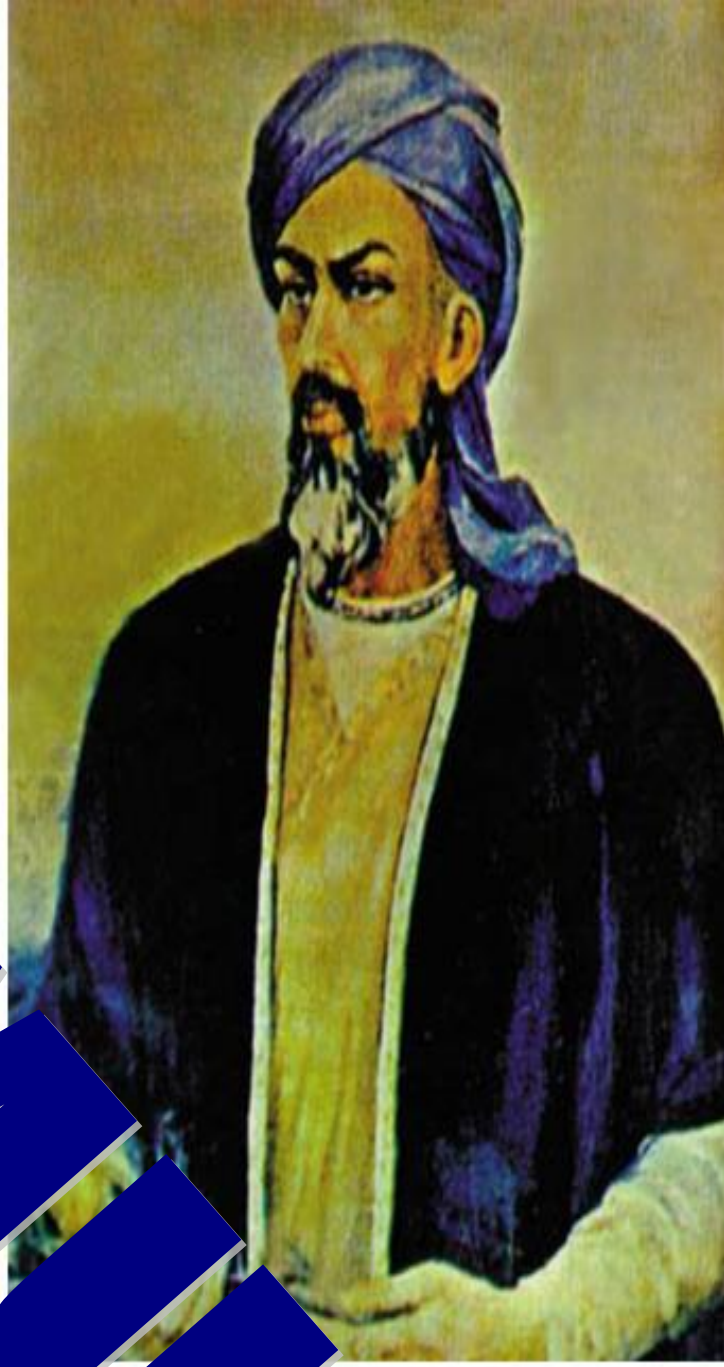

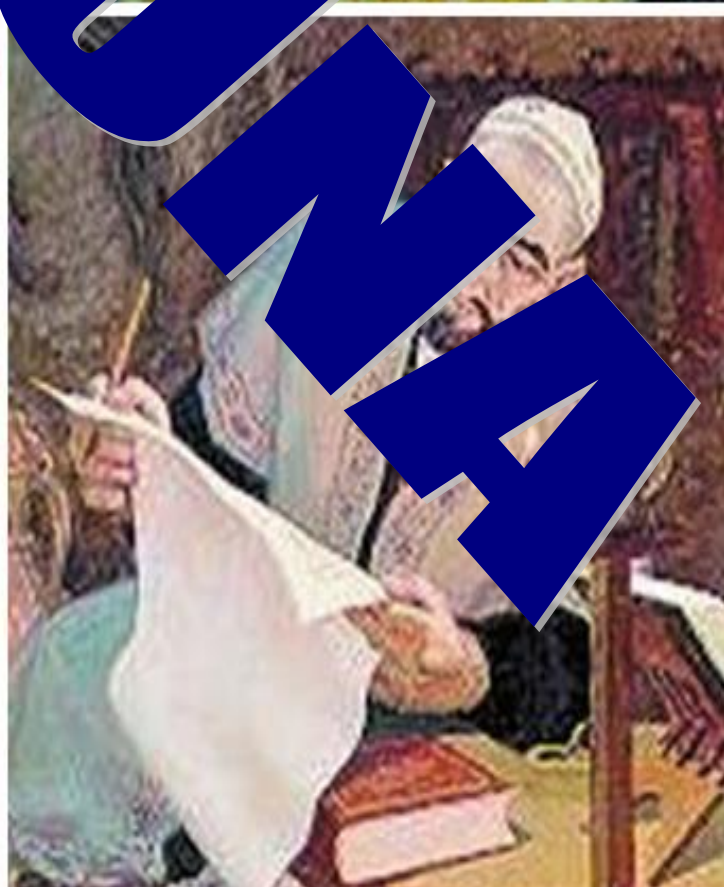

NAMUNA

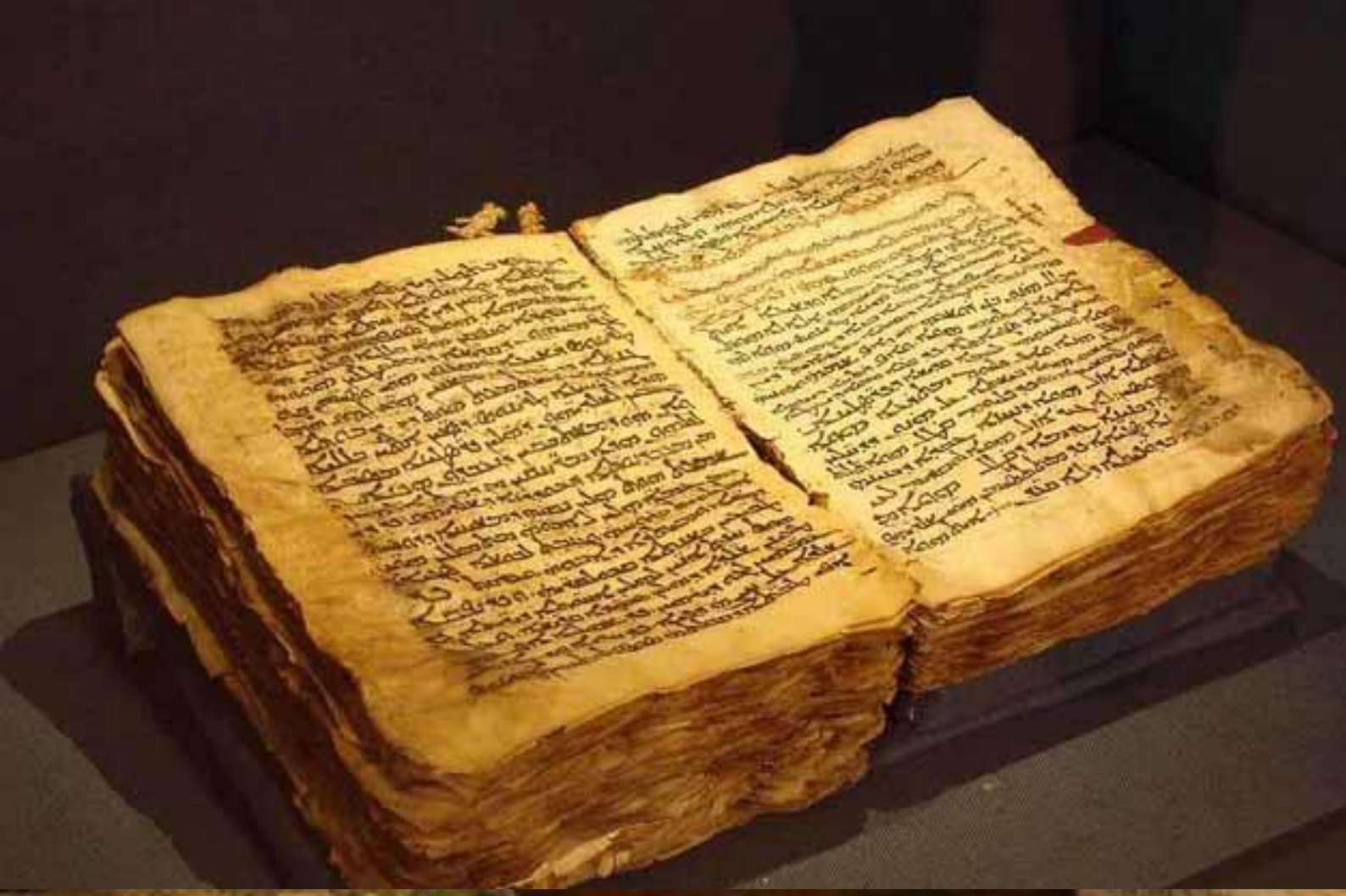

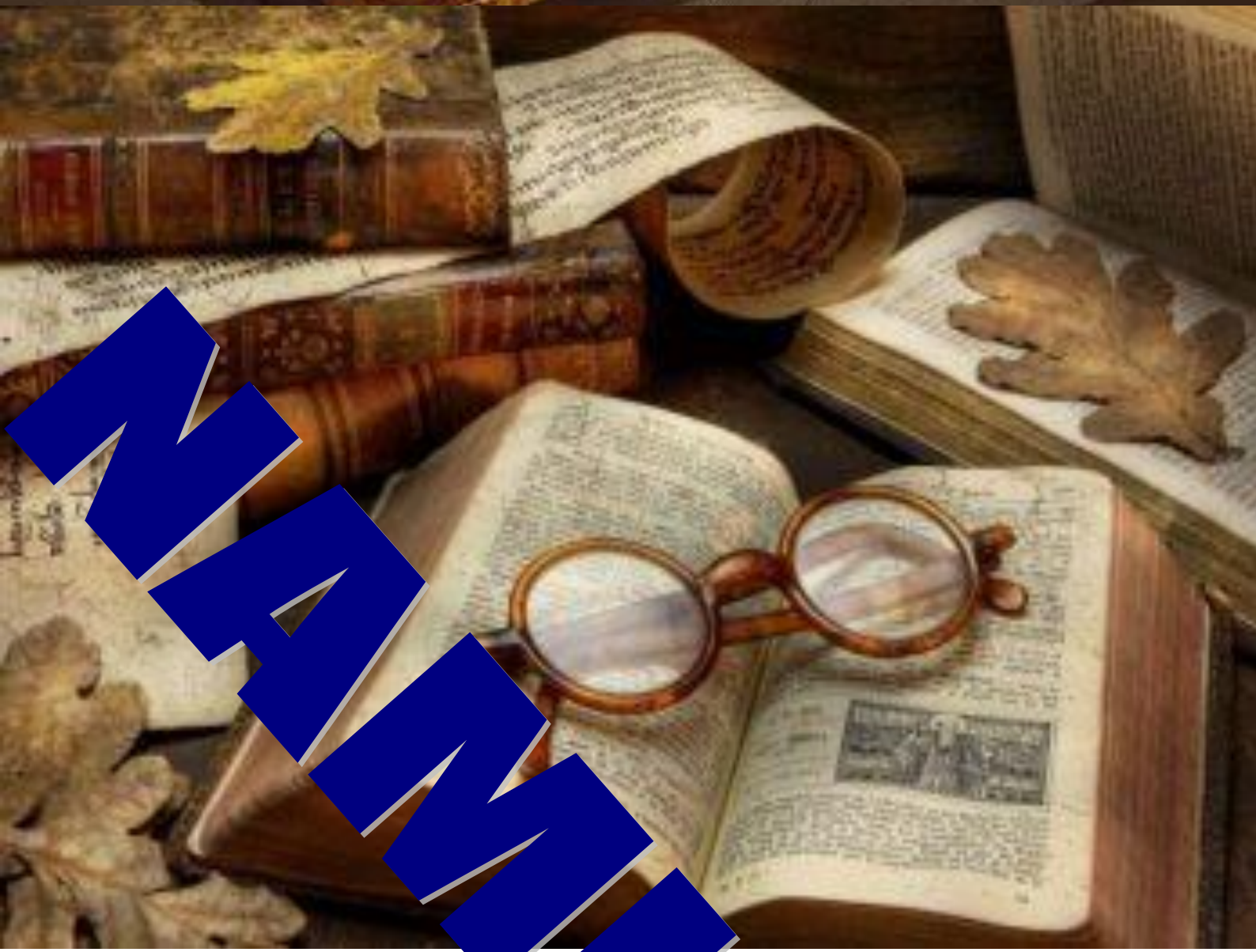

NAMI

Глиняные книги-таблички

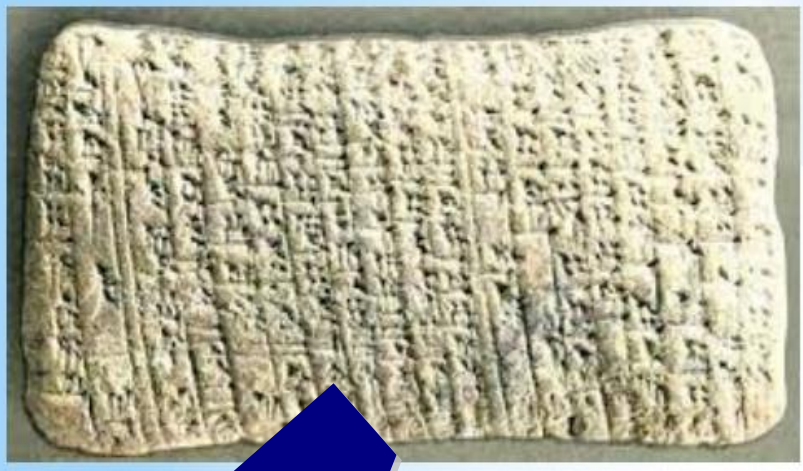

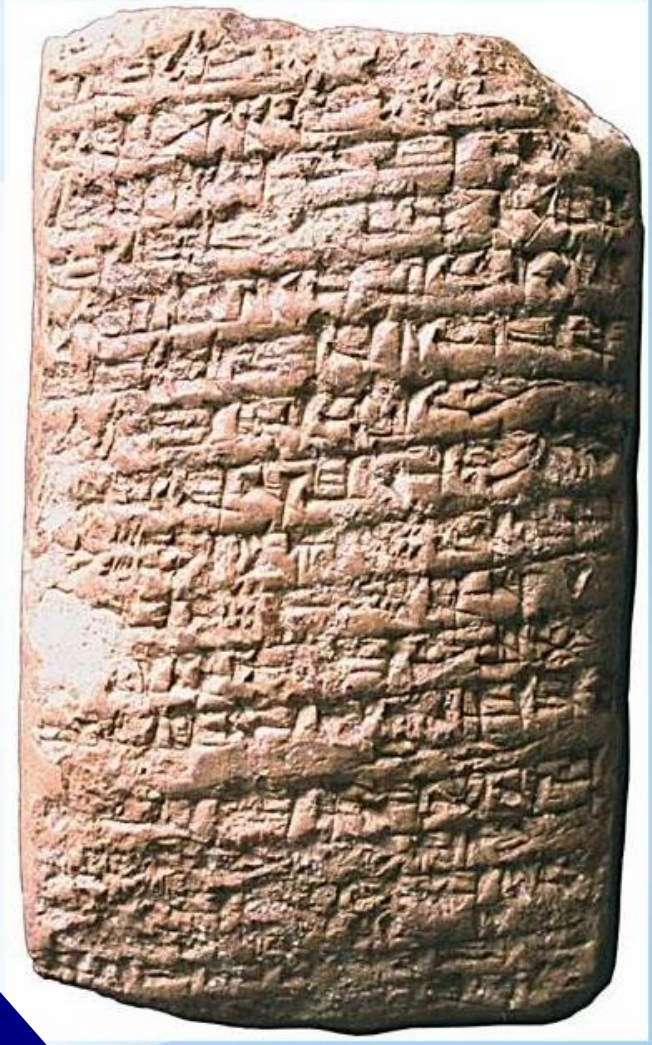

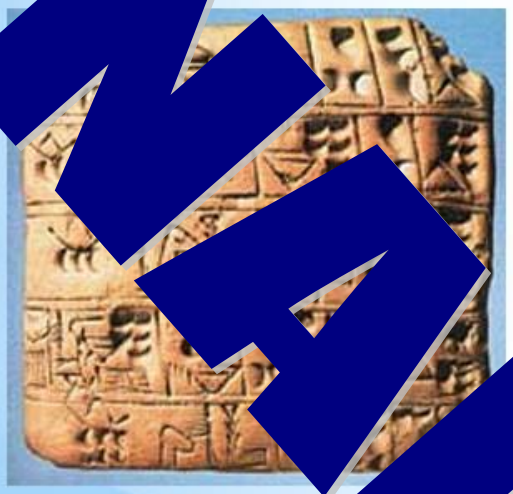

ЛАПИЦА

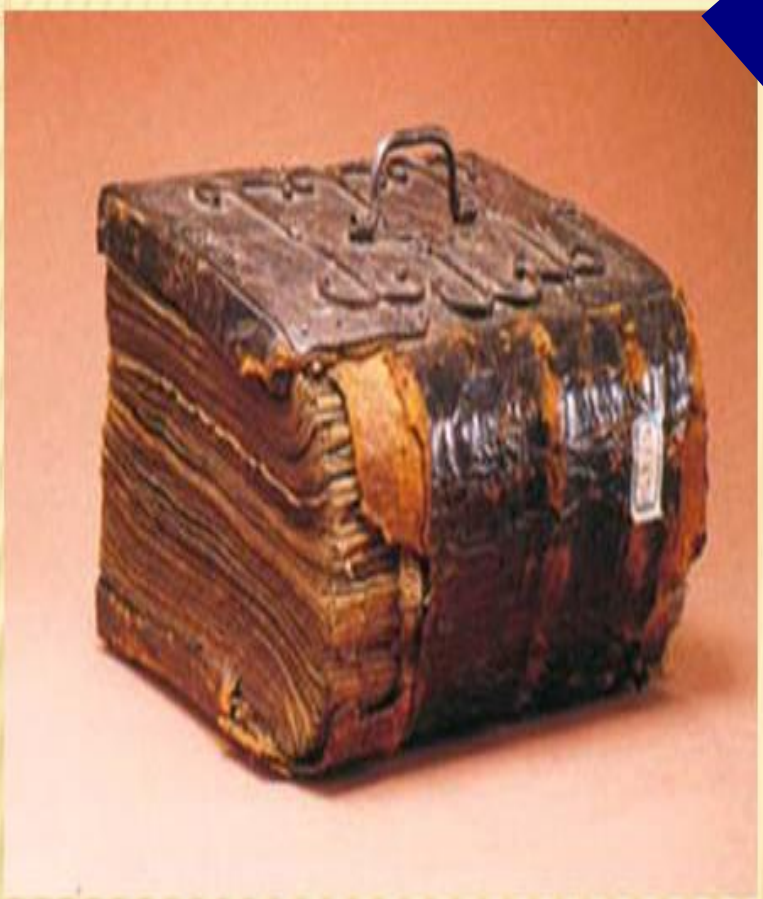

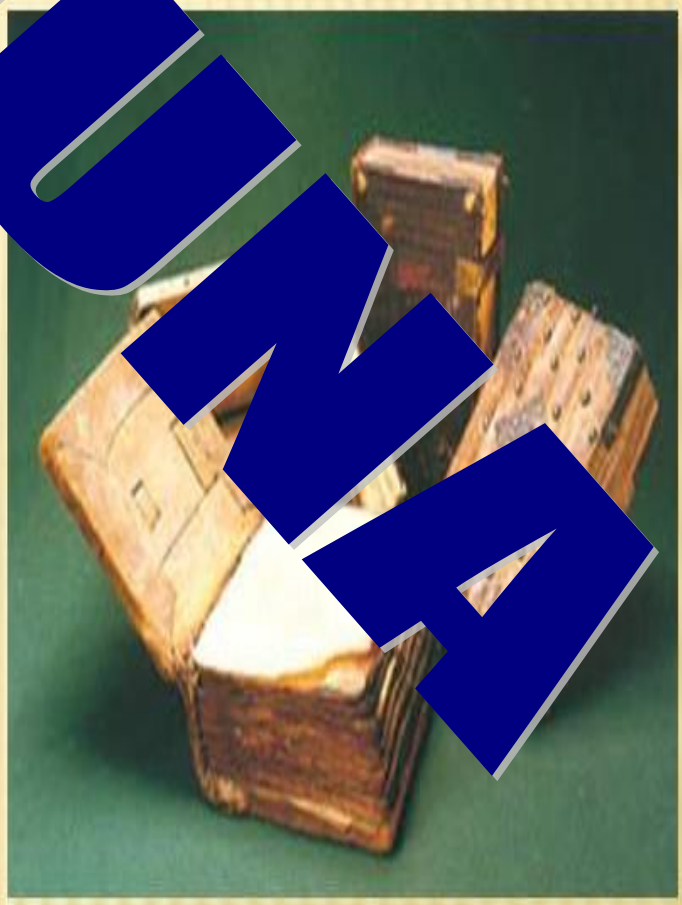

Для рисования

ЖАМИШКА

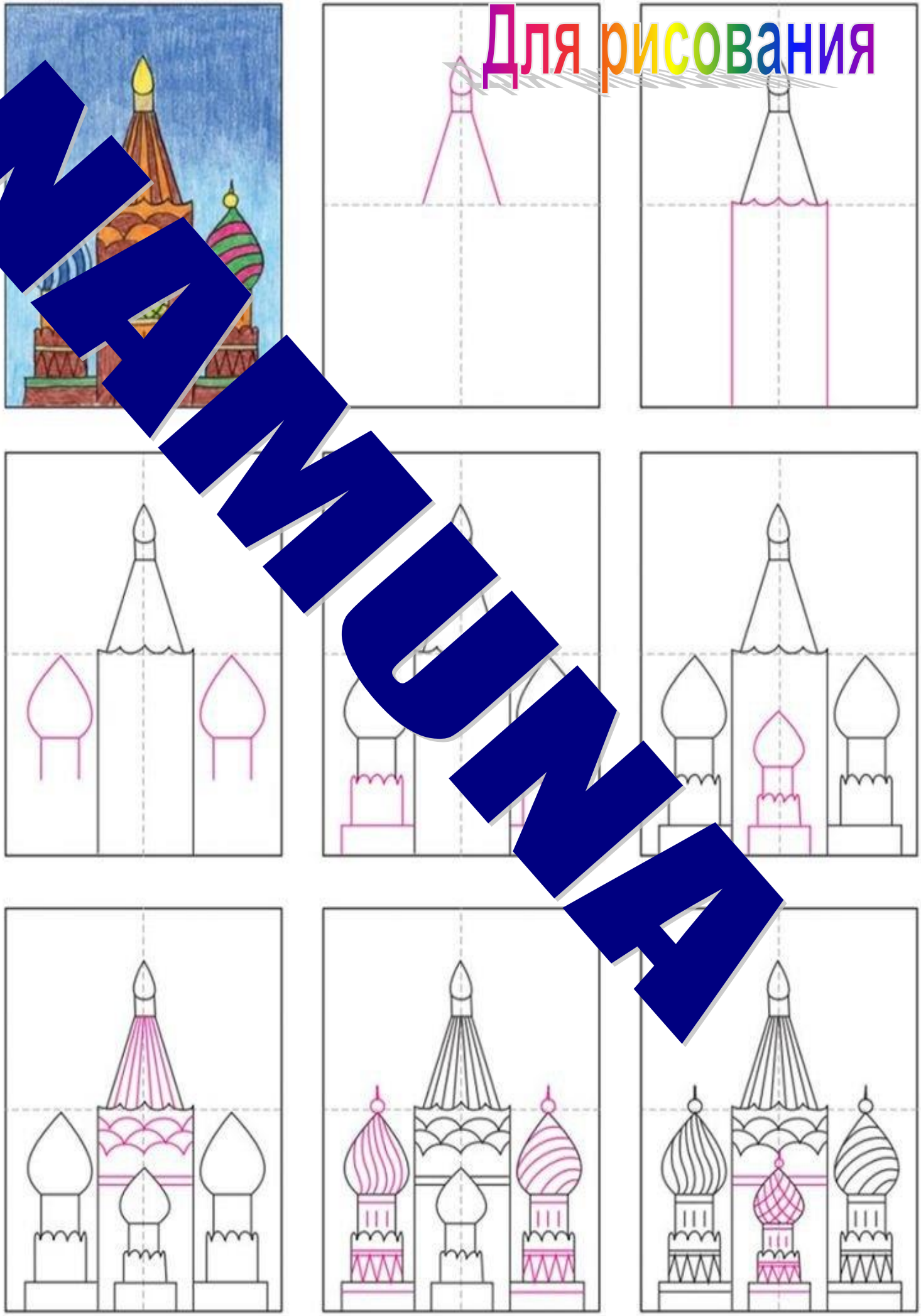

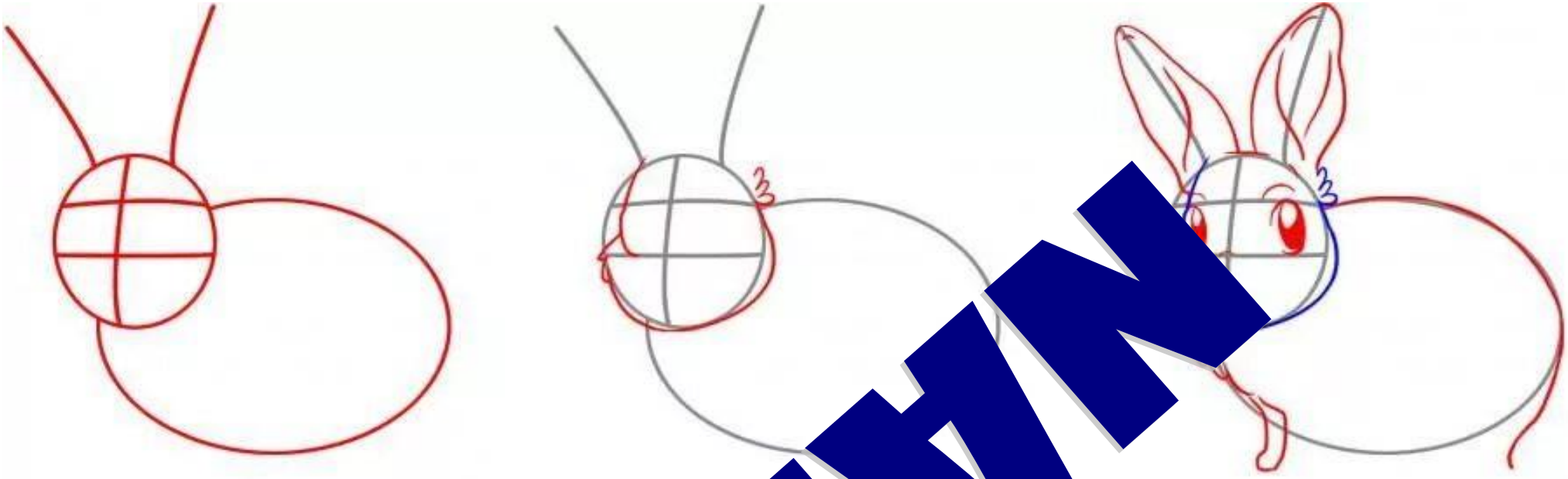

Как нарисовать кр

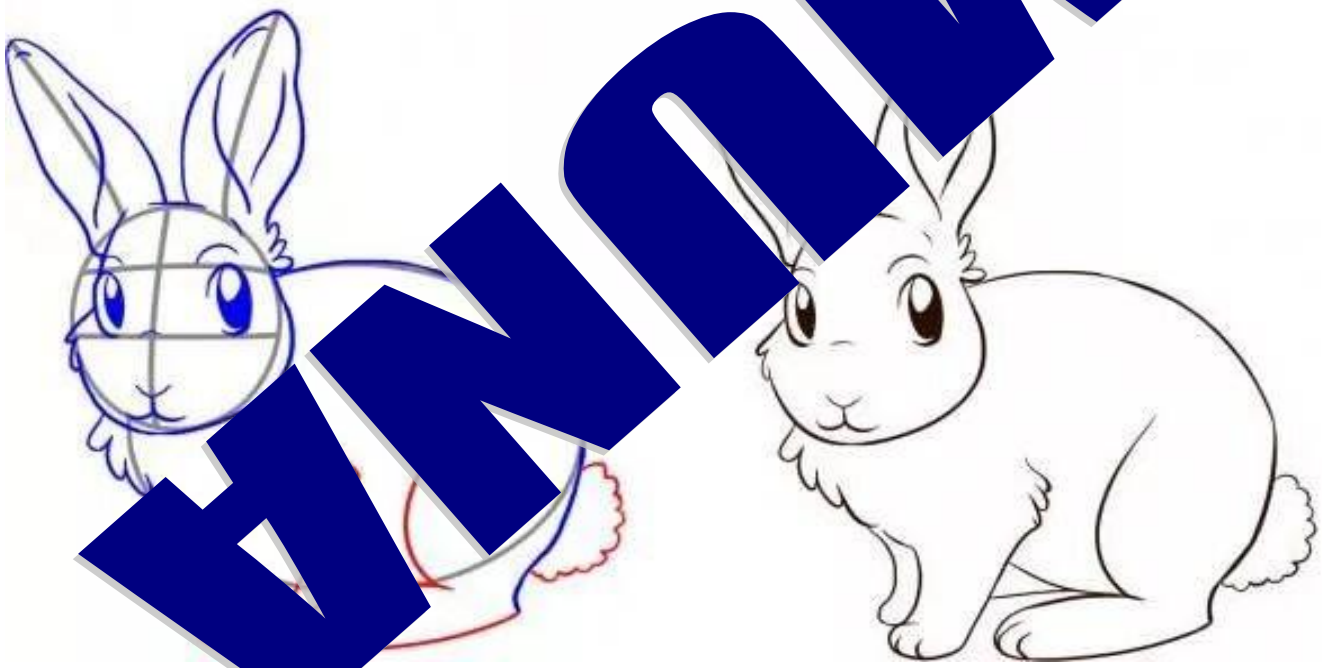

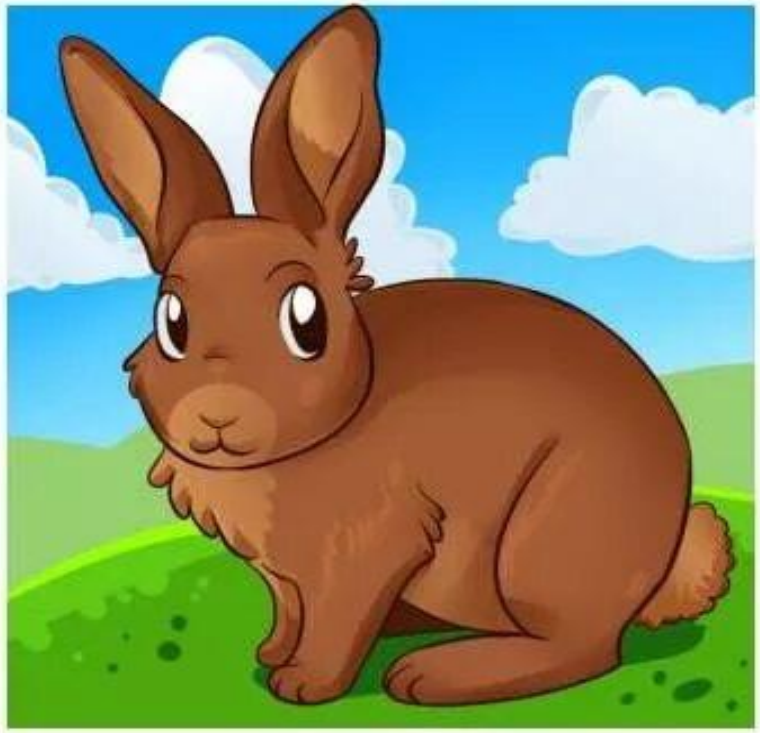

ИНФОУРОК

Для рисования

КАМИНА

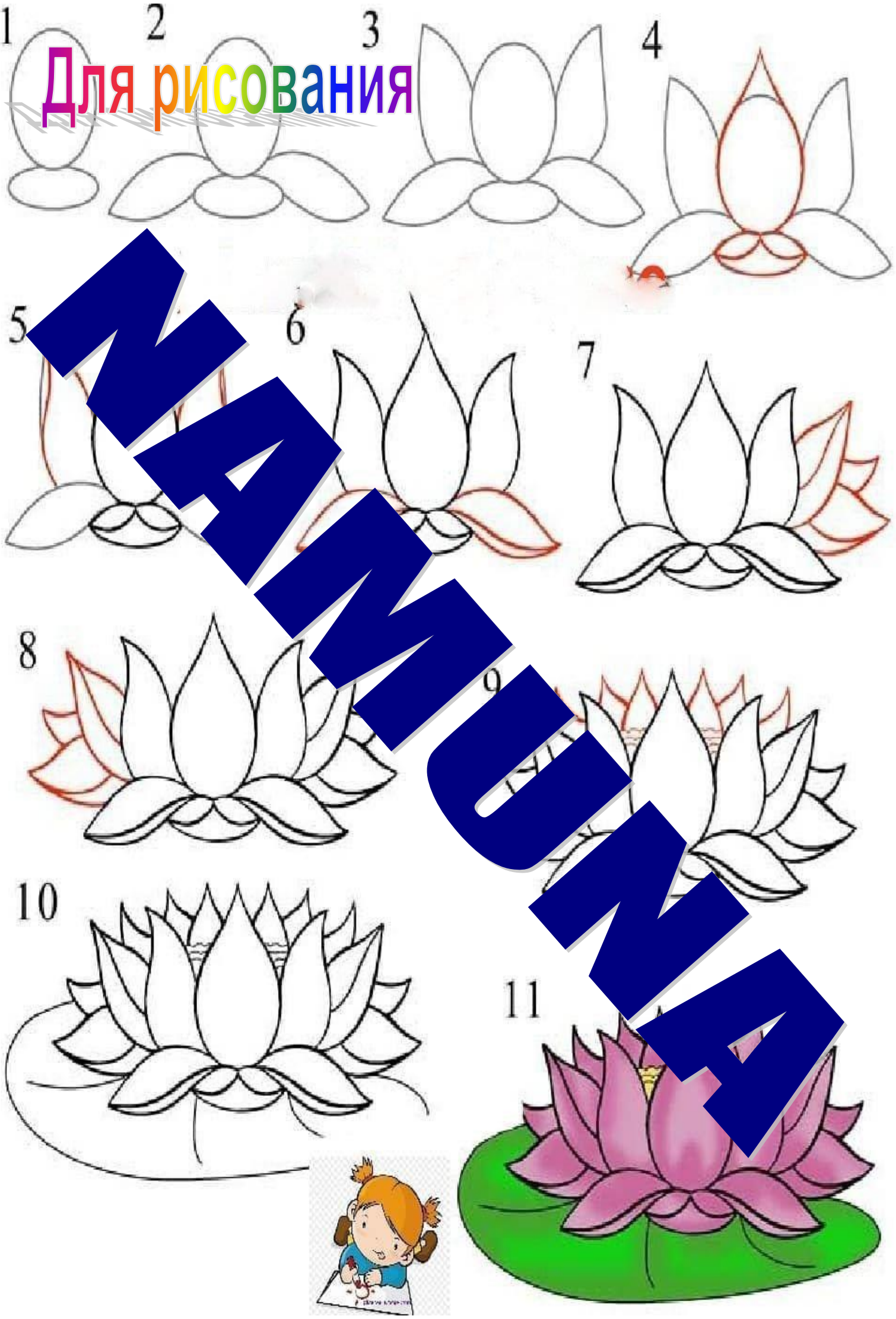

Для рисования

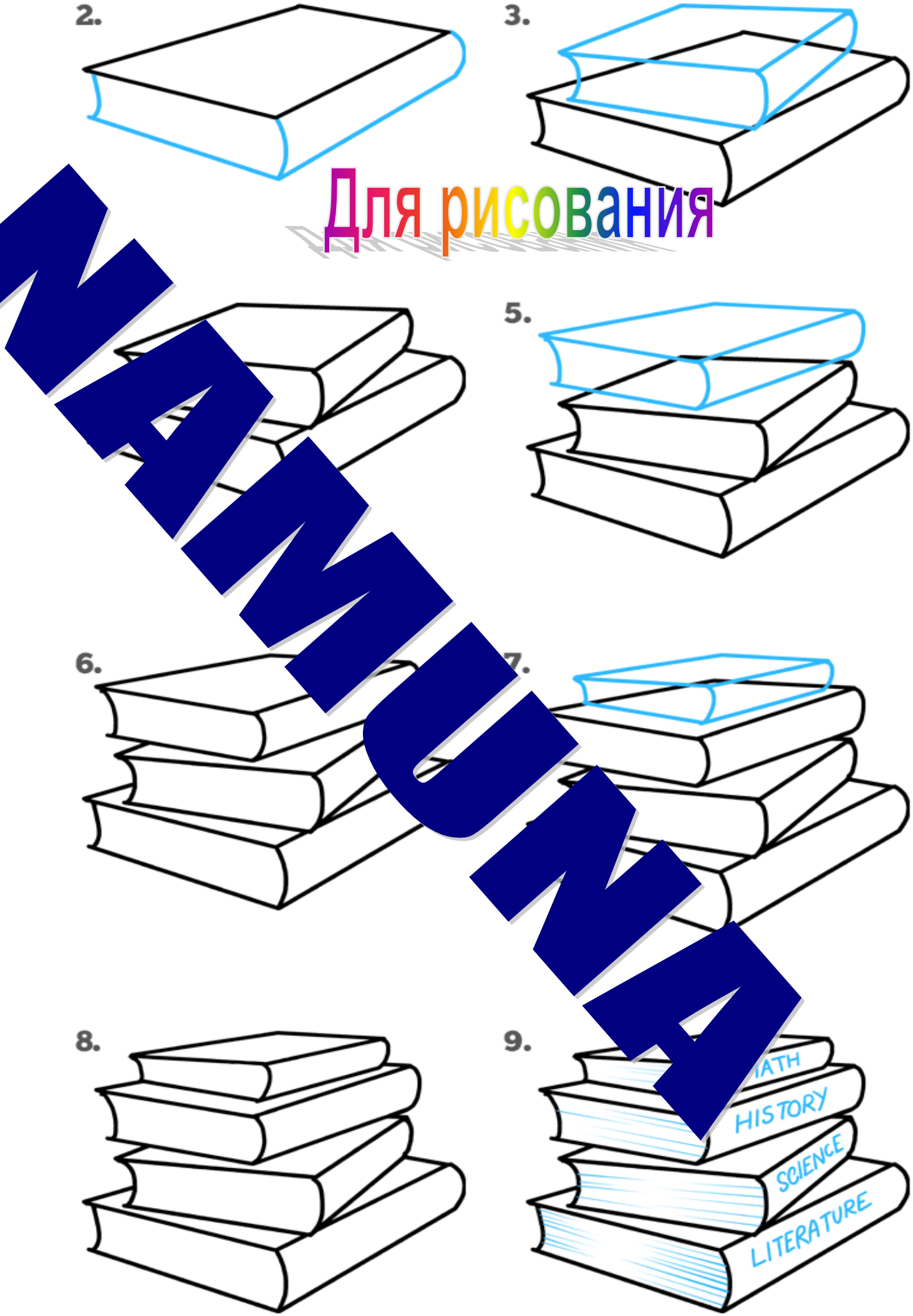

МАМИНА

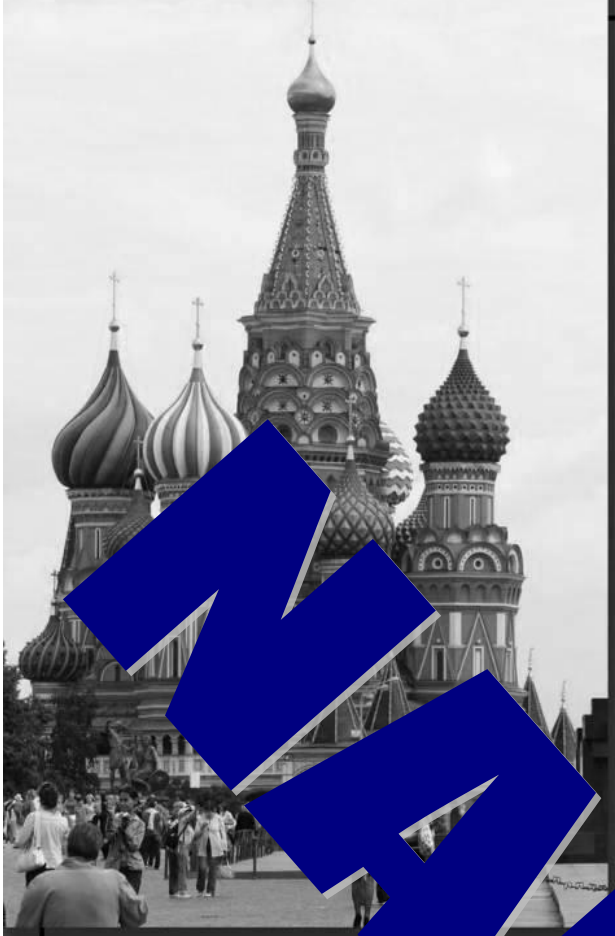

MAMUNA

Для рисования

МАМИНА

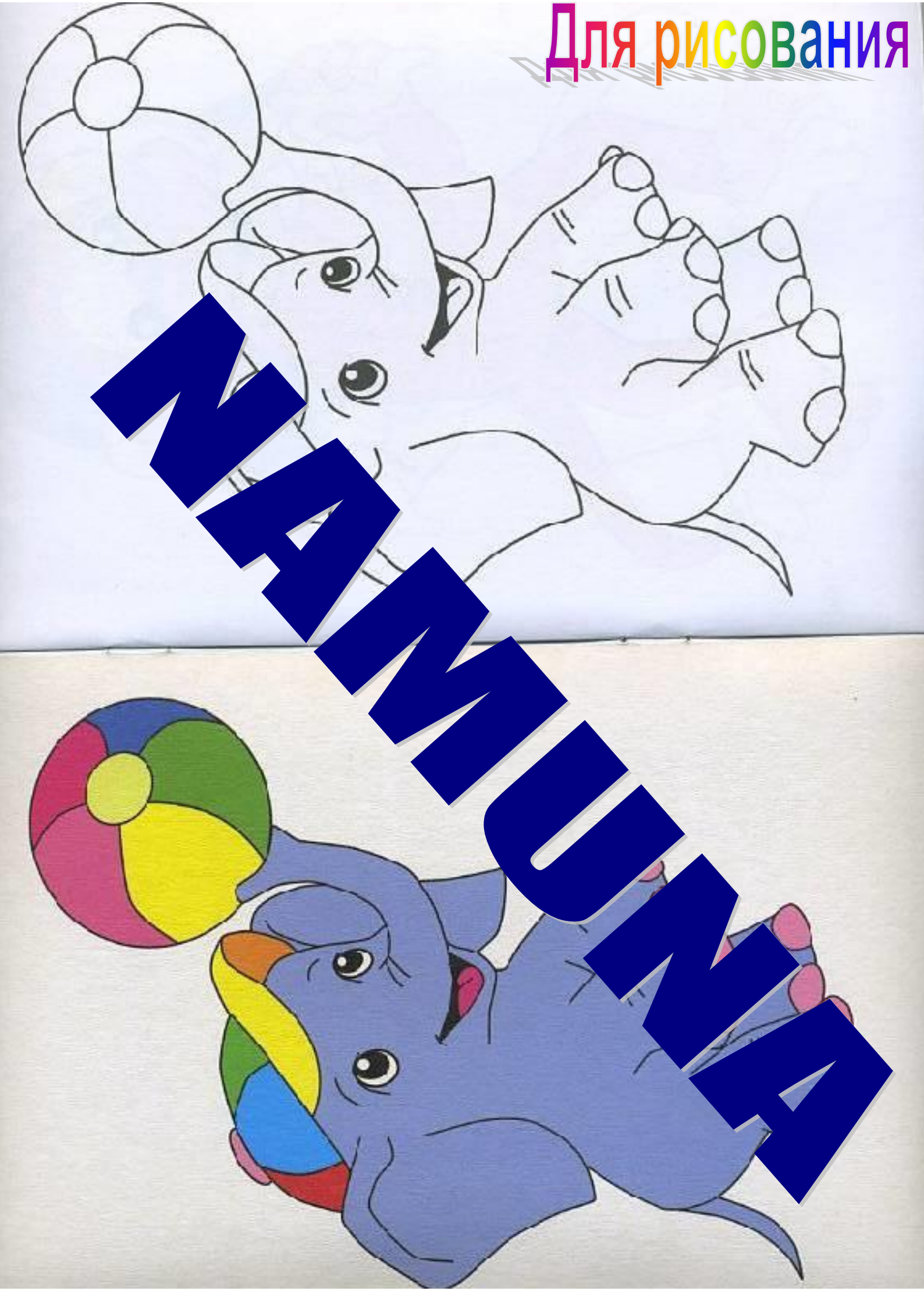

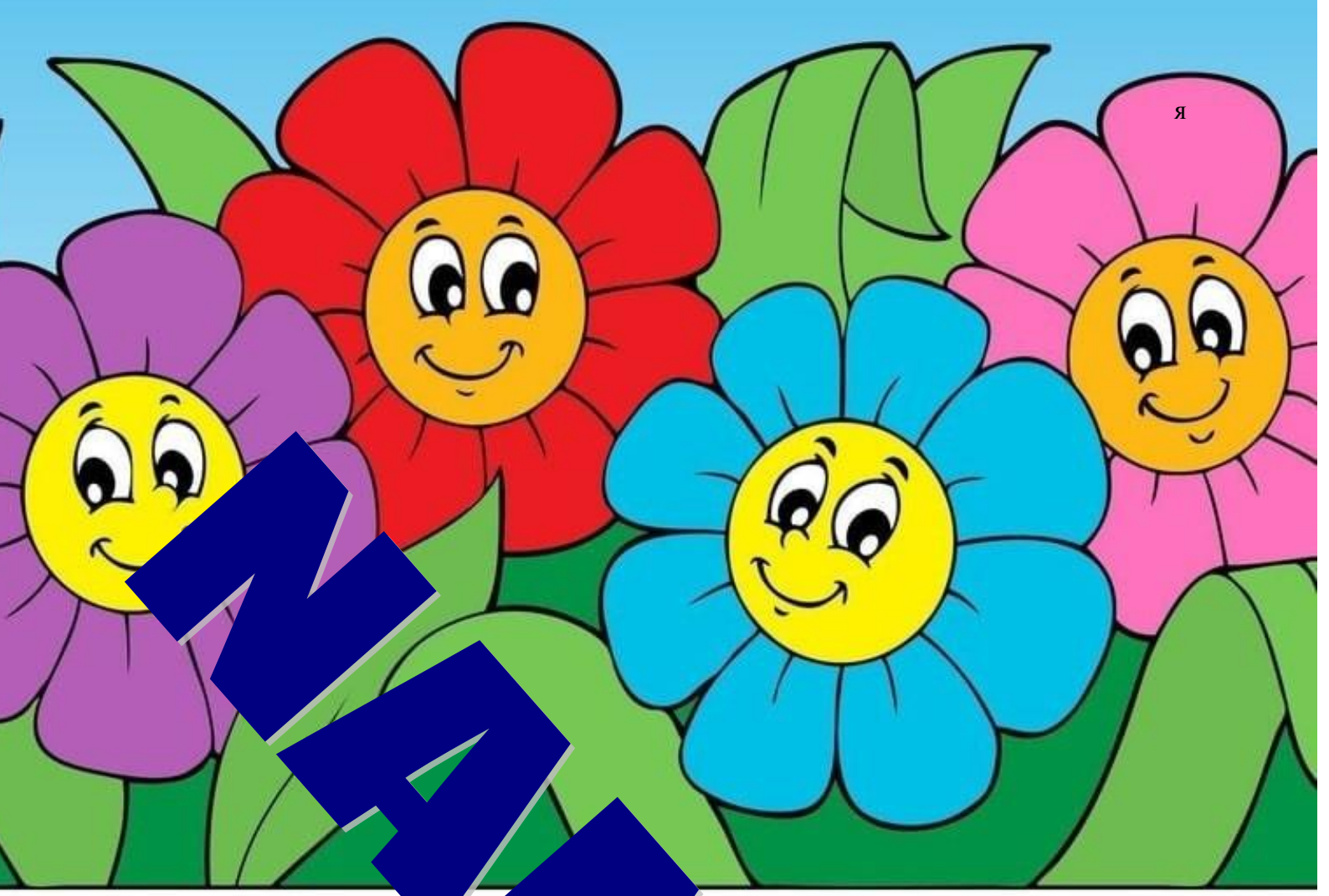

МАМИНА

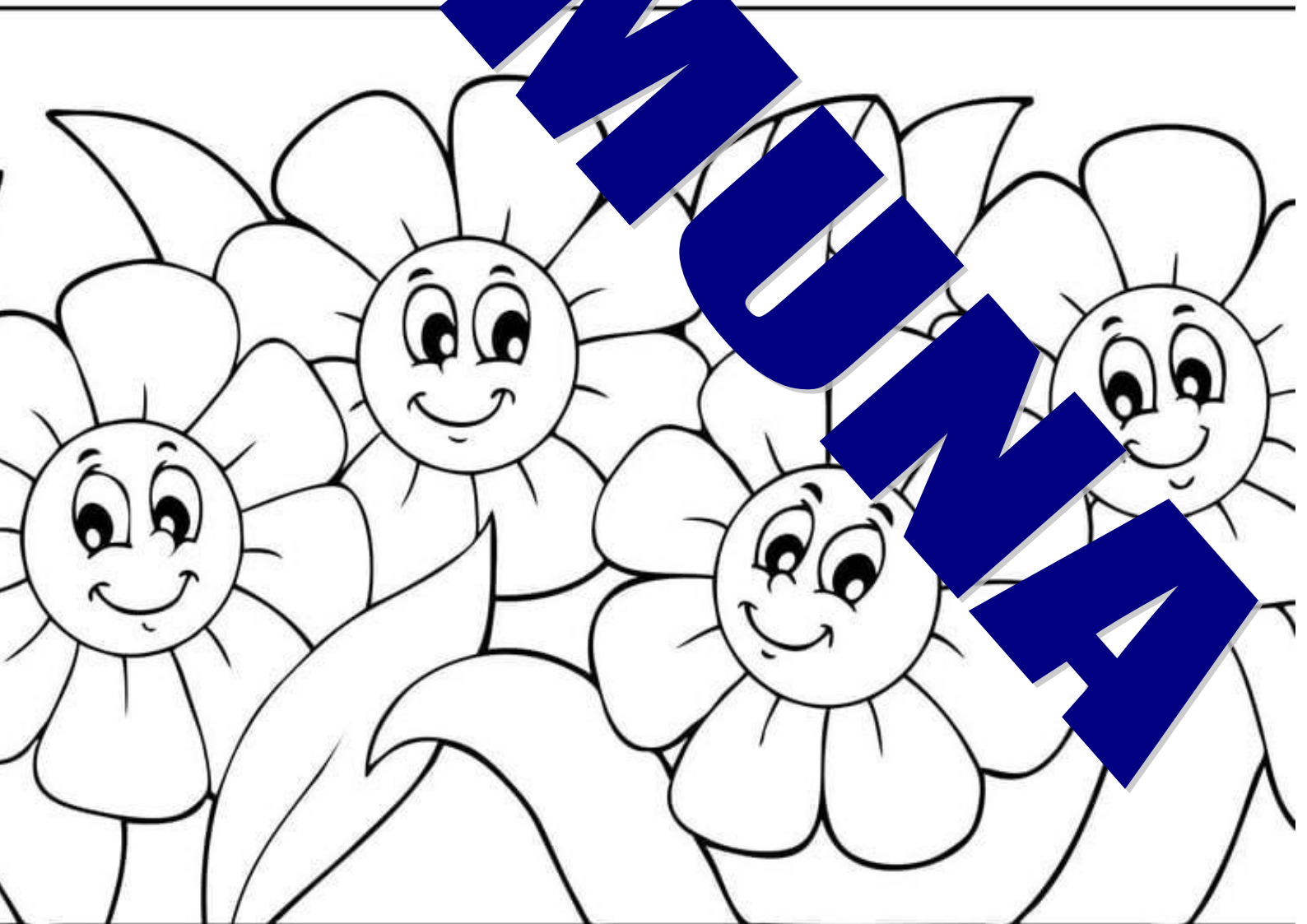

Я

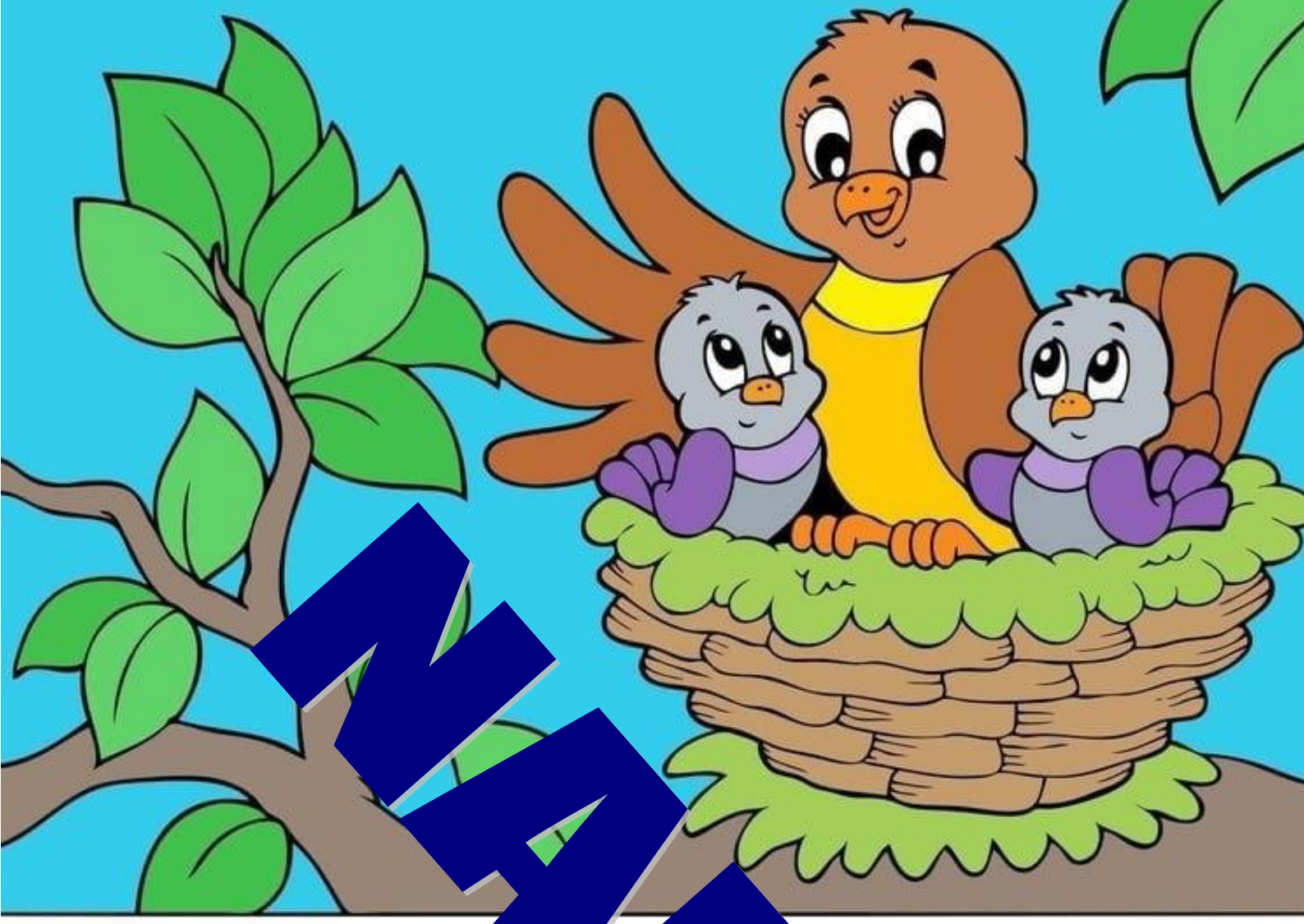

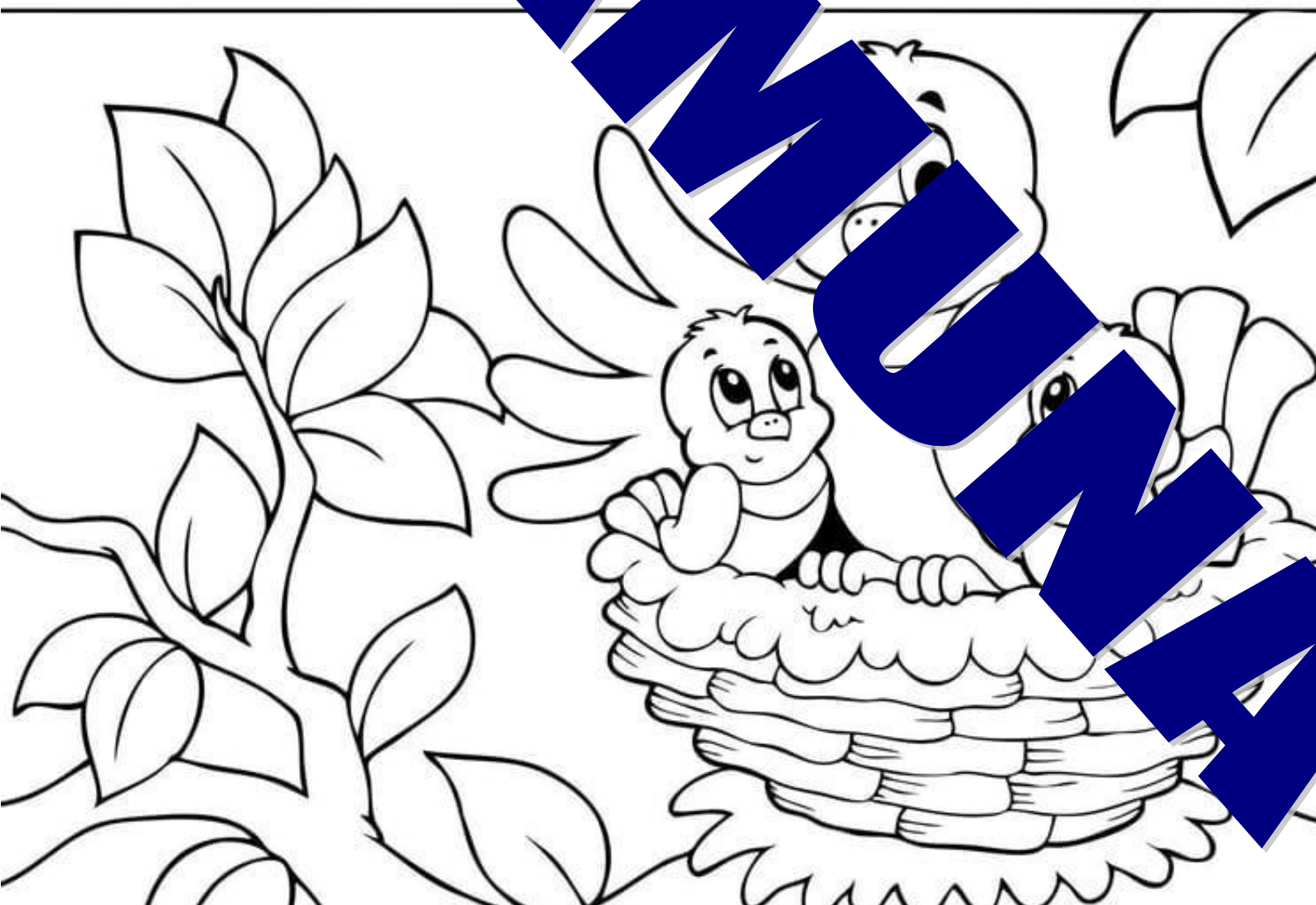

NAMUNA

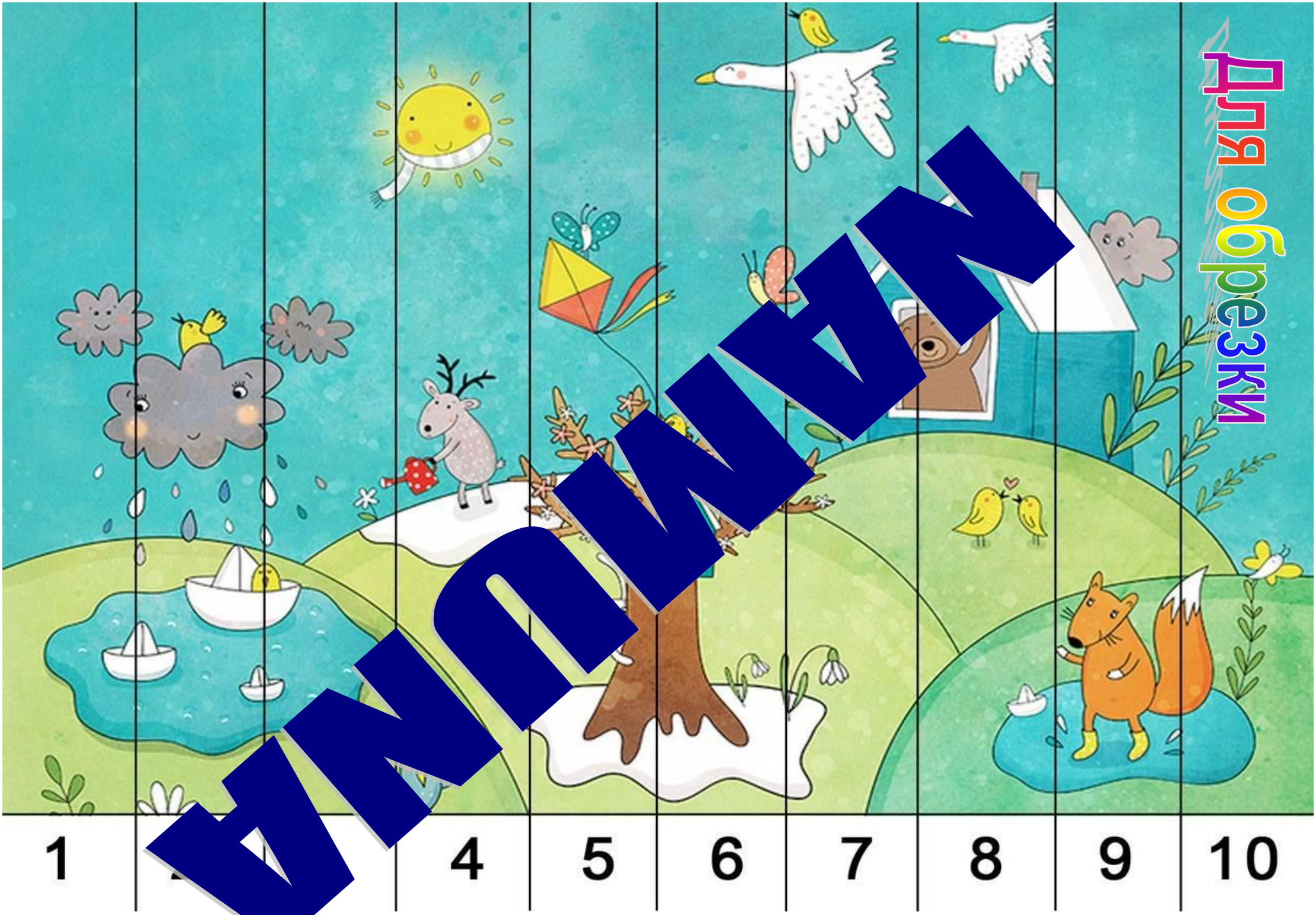

ИНПИМЕМ

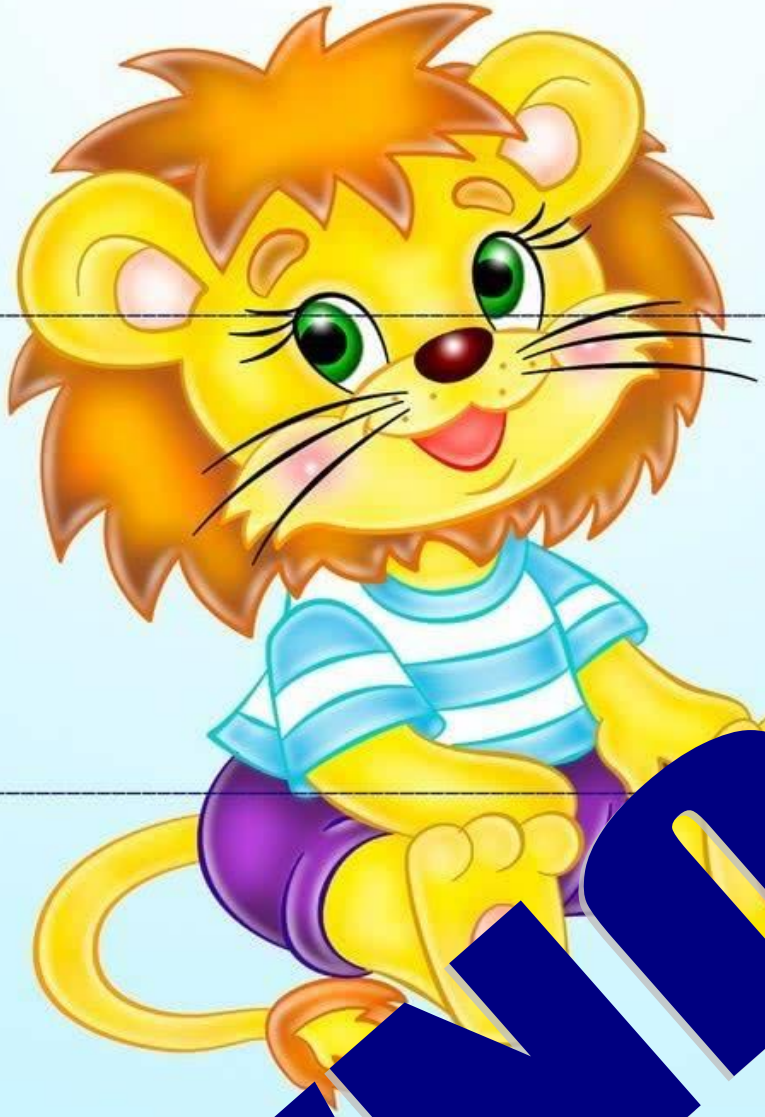

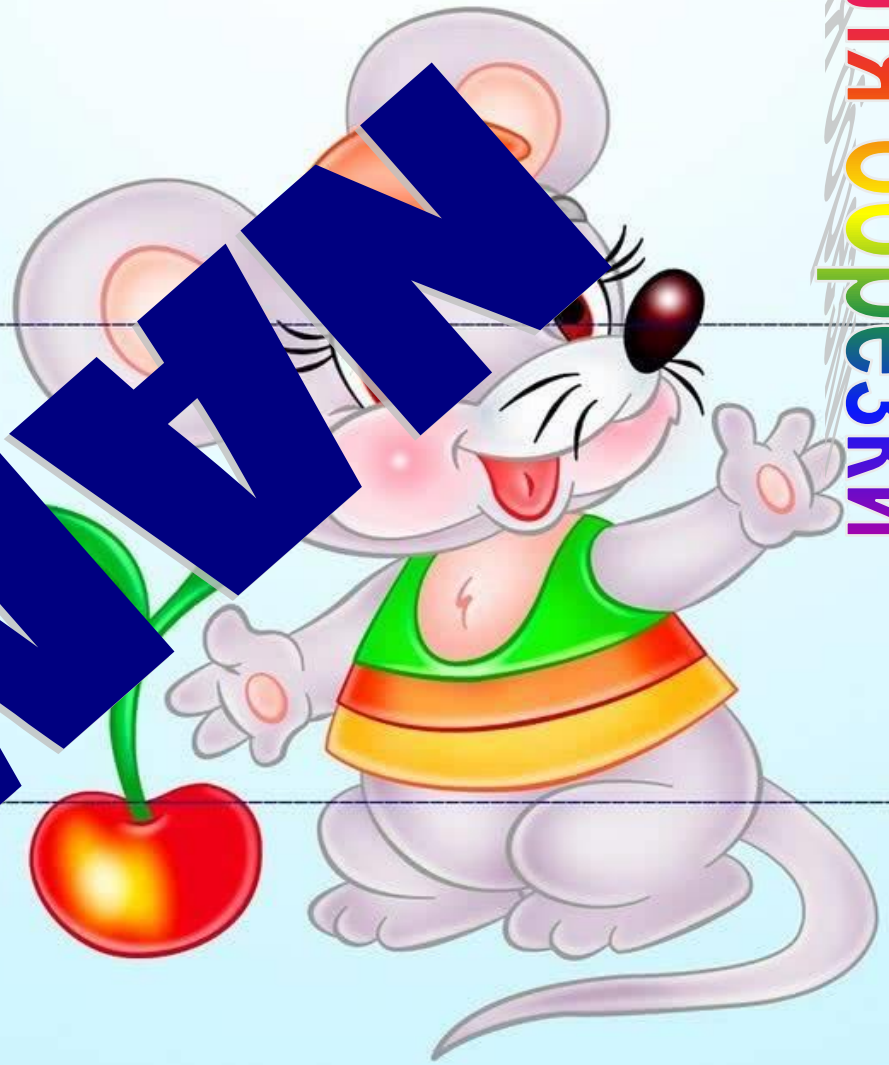

Для обрезки

ИПИМИЕМ

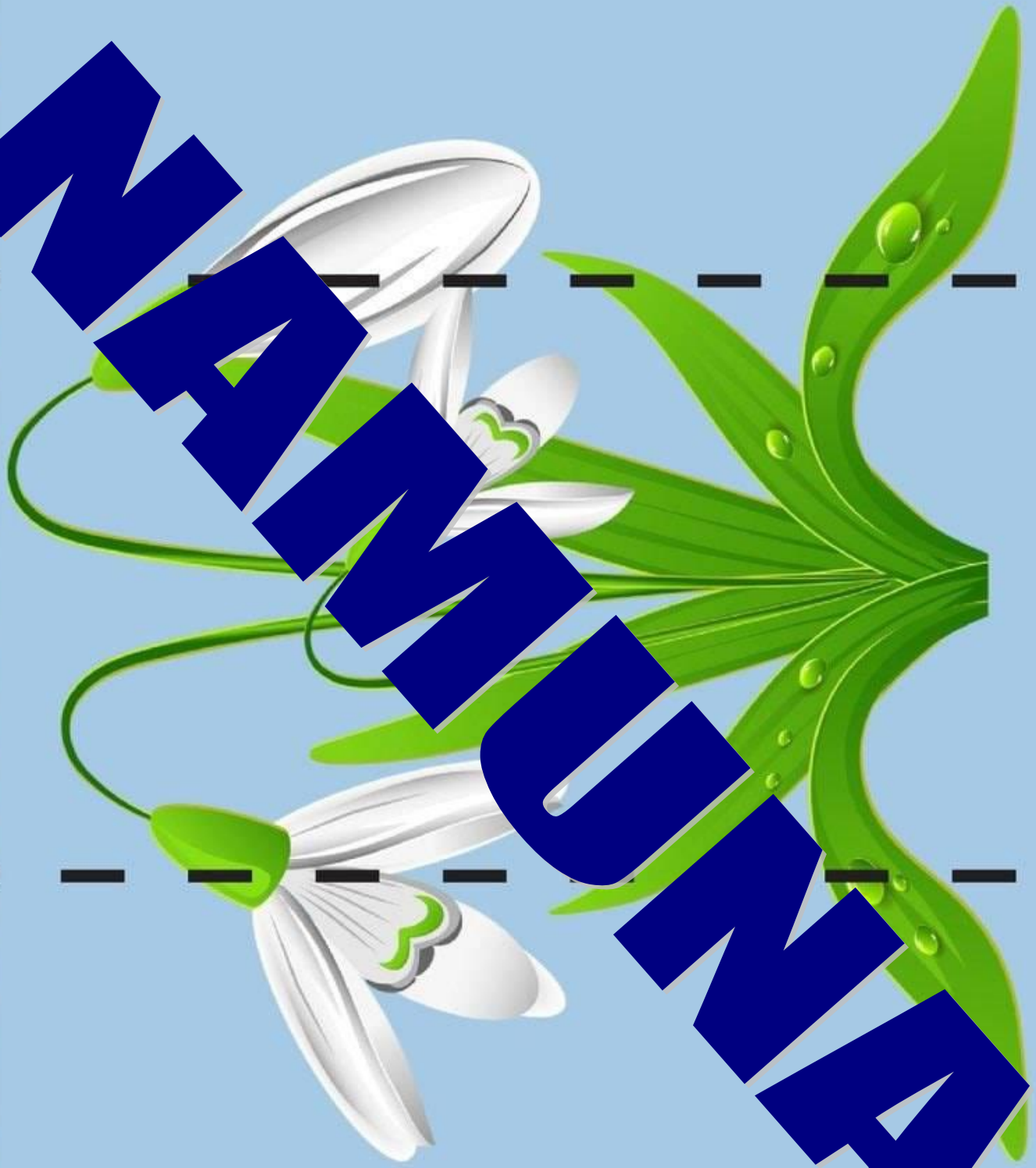

Для обрезки

МАМИНА

Для обрезки

Найти разницу

Найти разницу

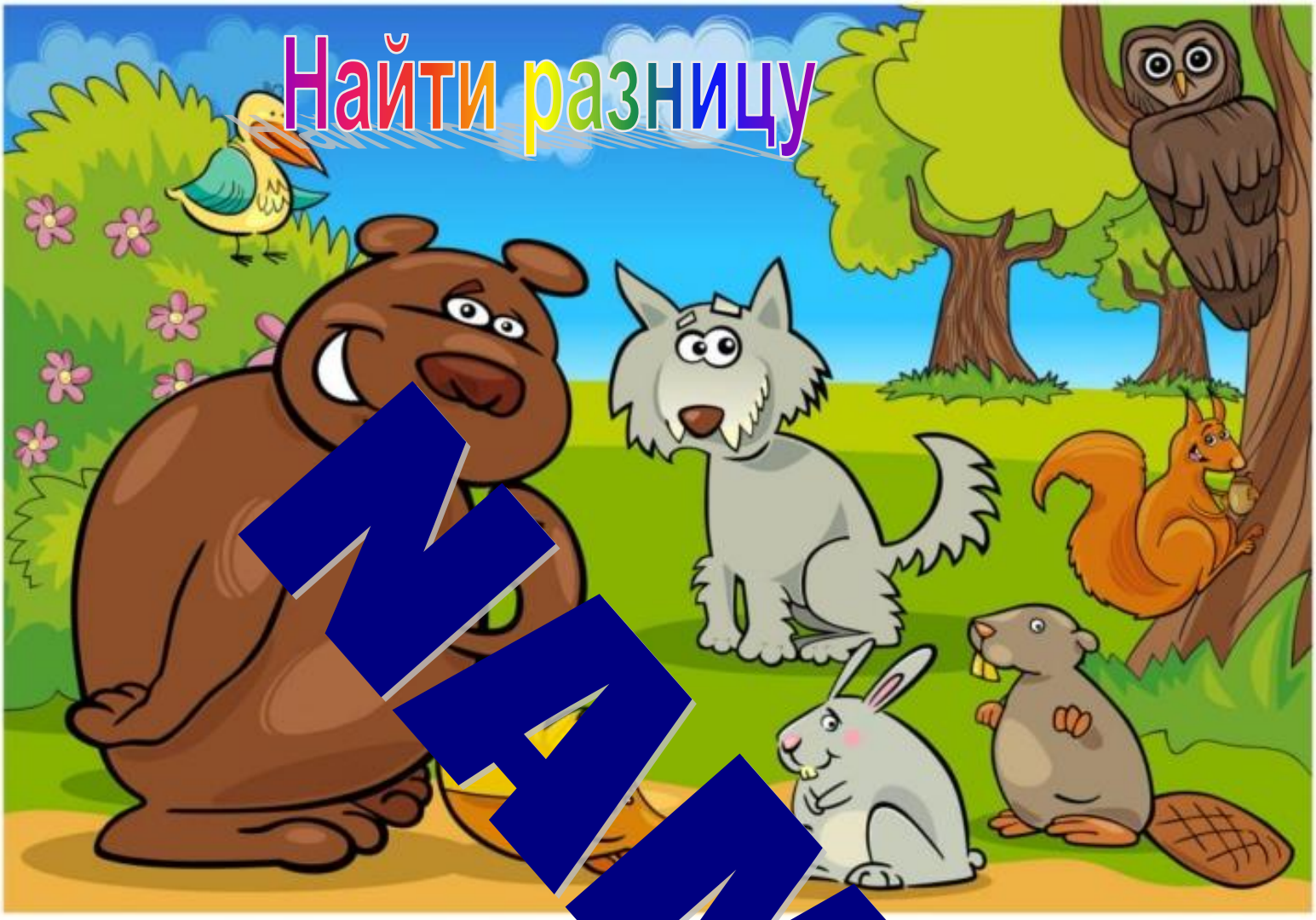

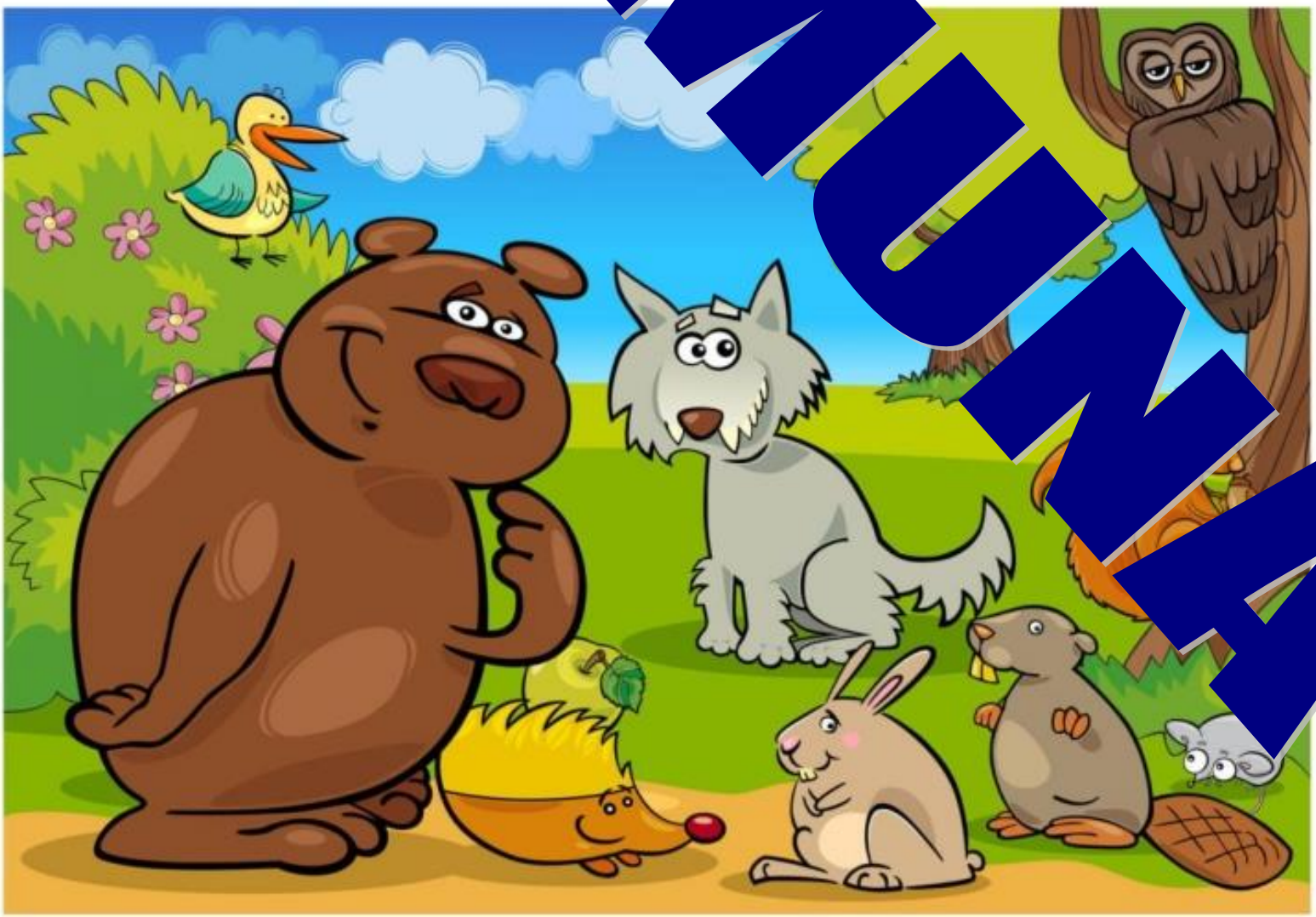

МАЙМИНЕ

Найти разницу

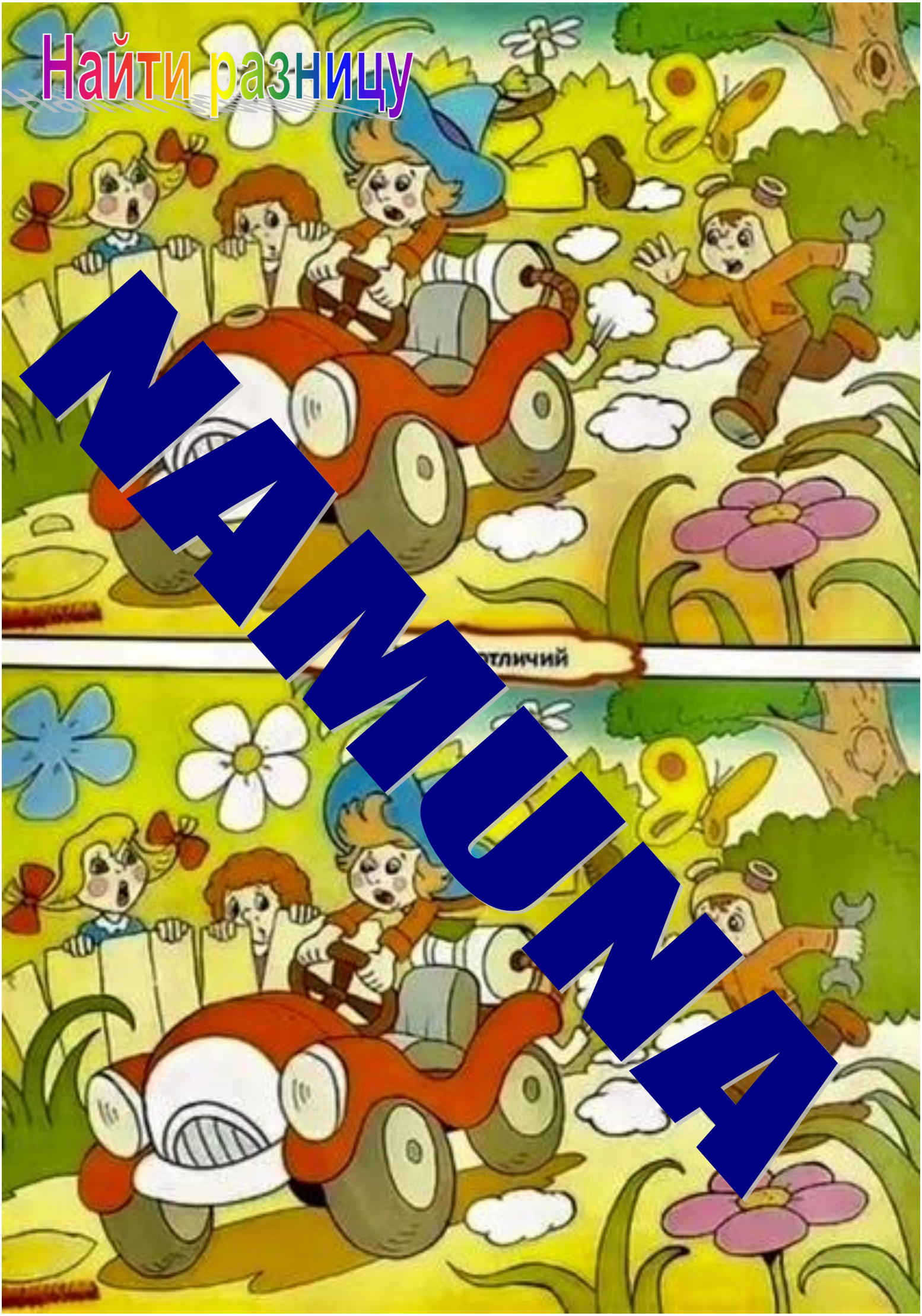

Найти разницу

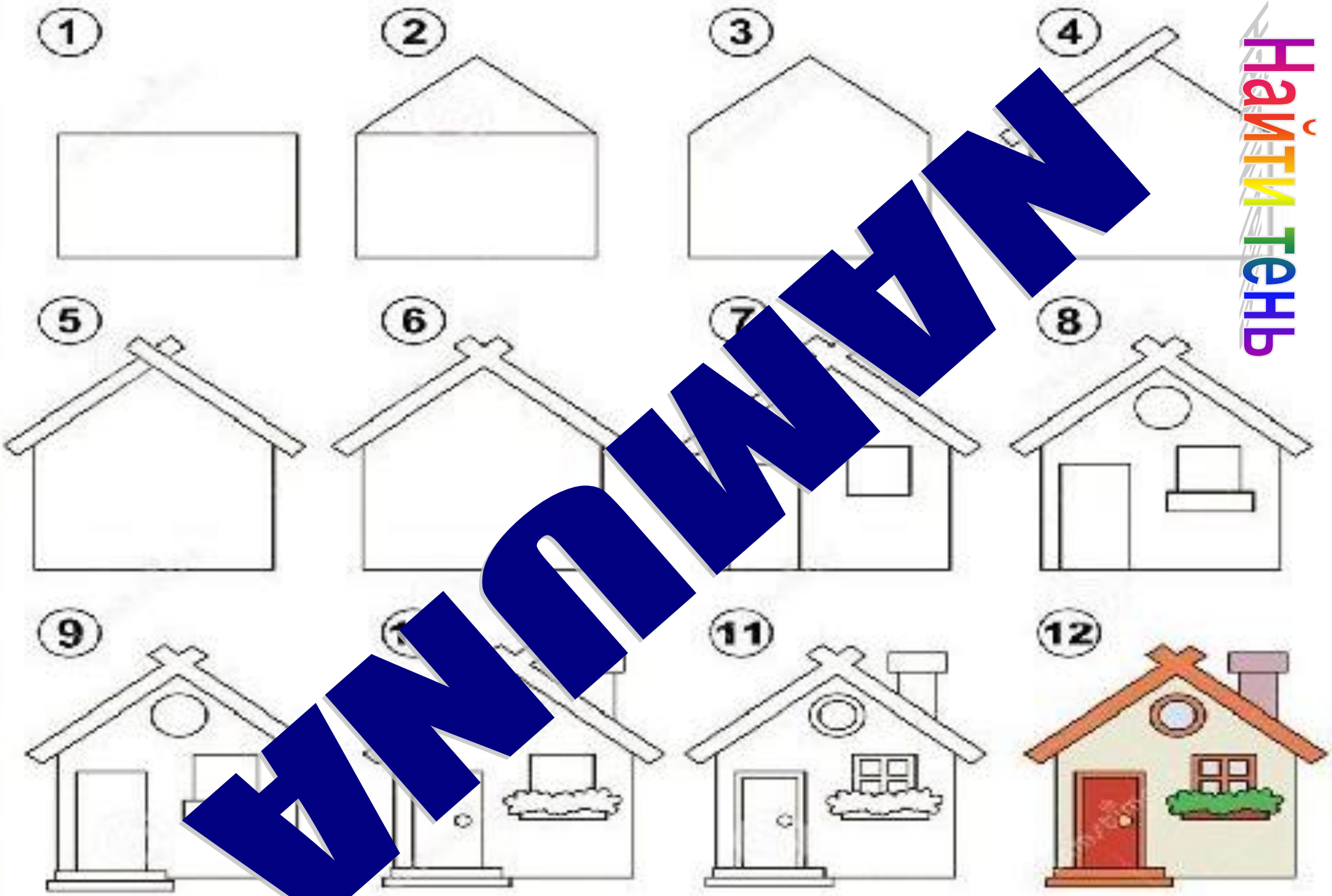

Найти тень

Домики

Найти тень

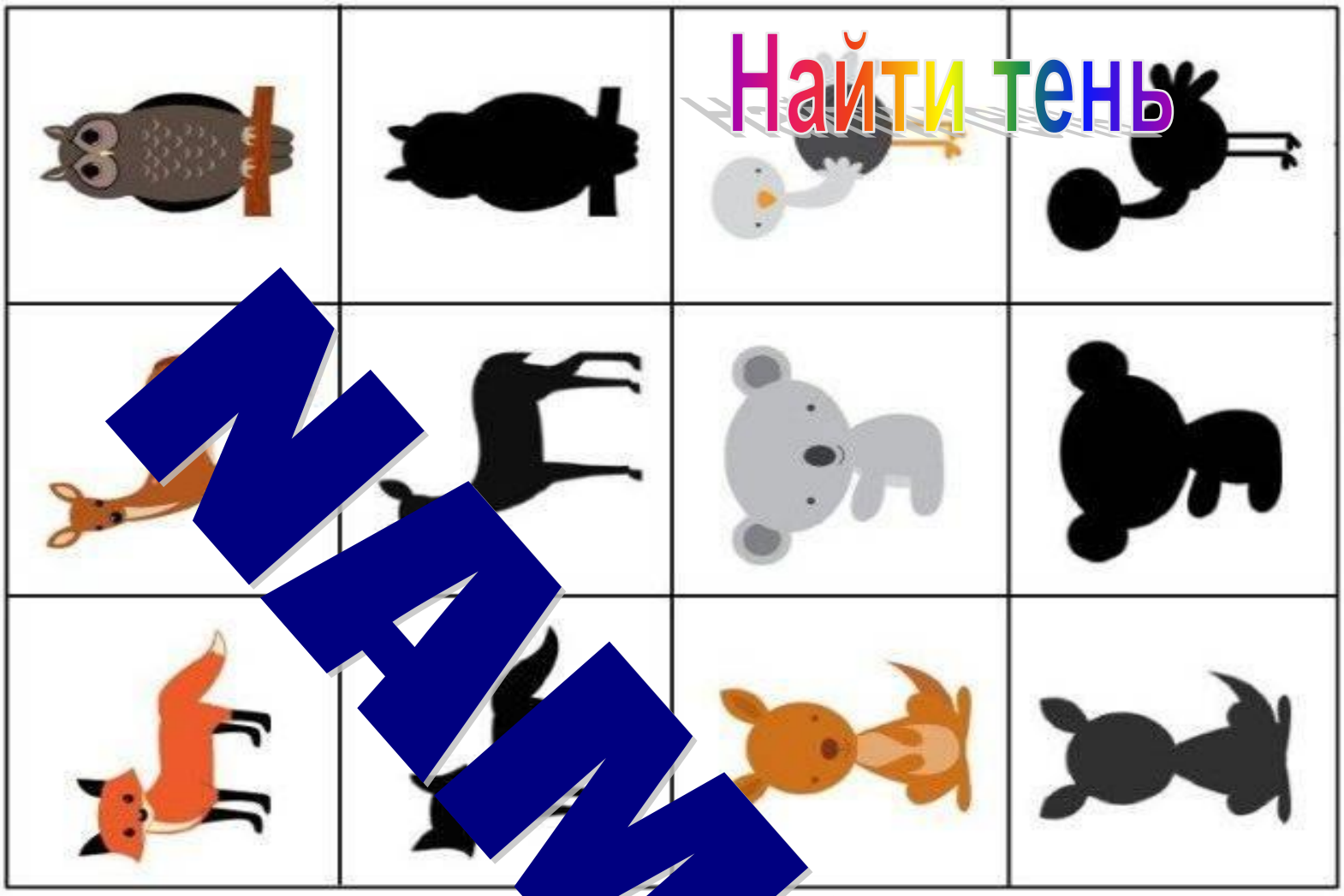

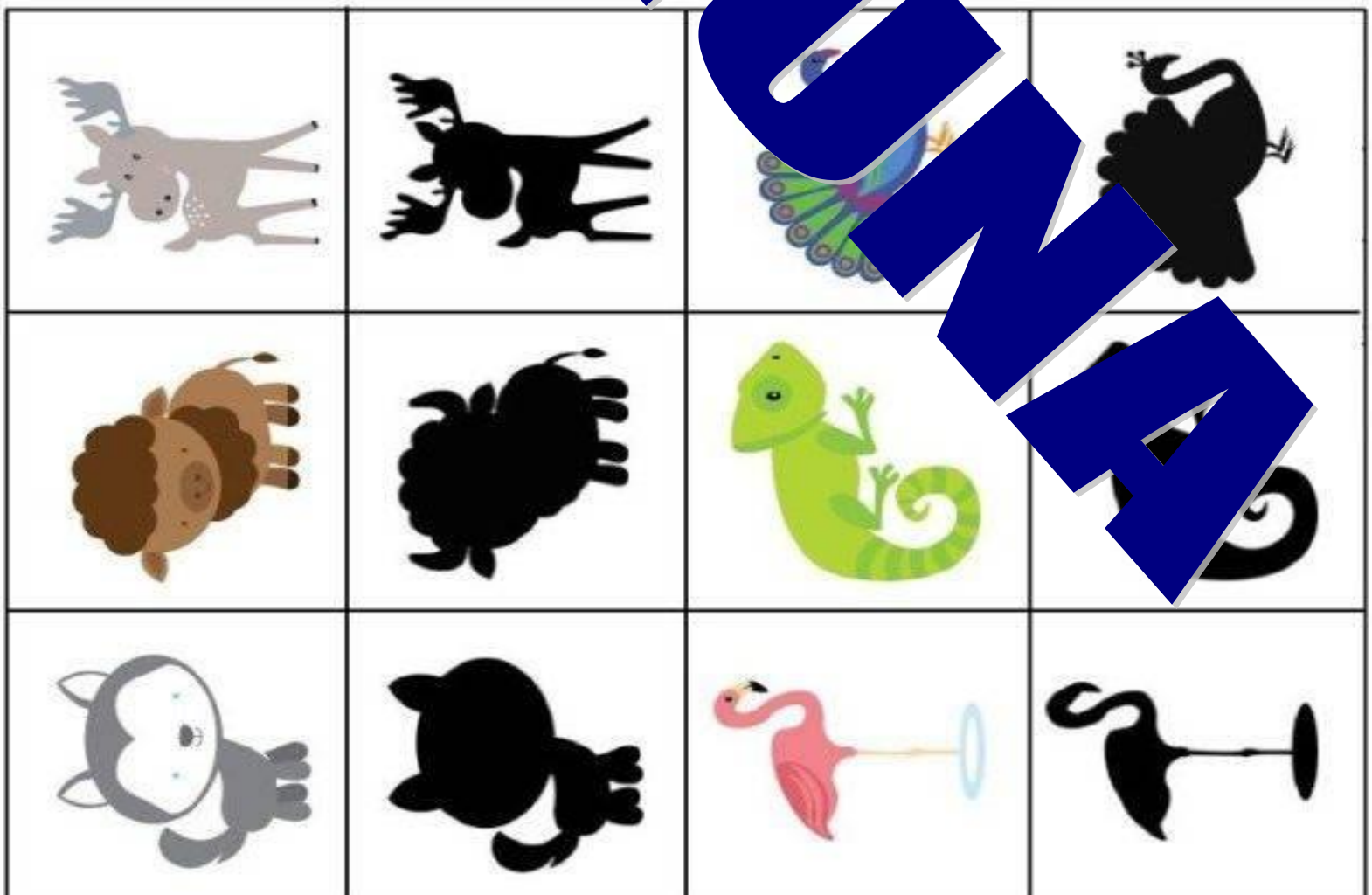

МАМИНА

Найди тень для каждого объекта. Соедини линиями.

Найти тень

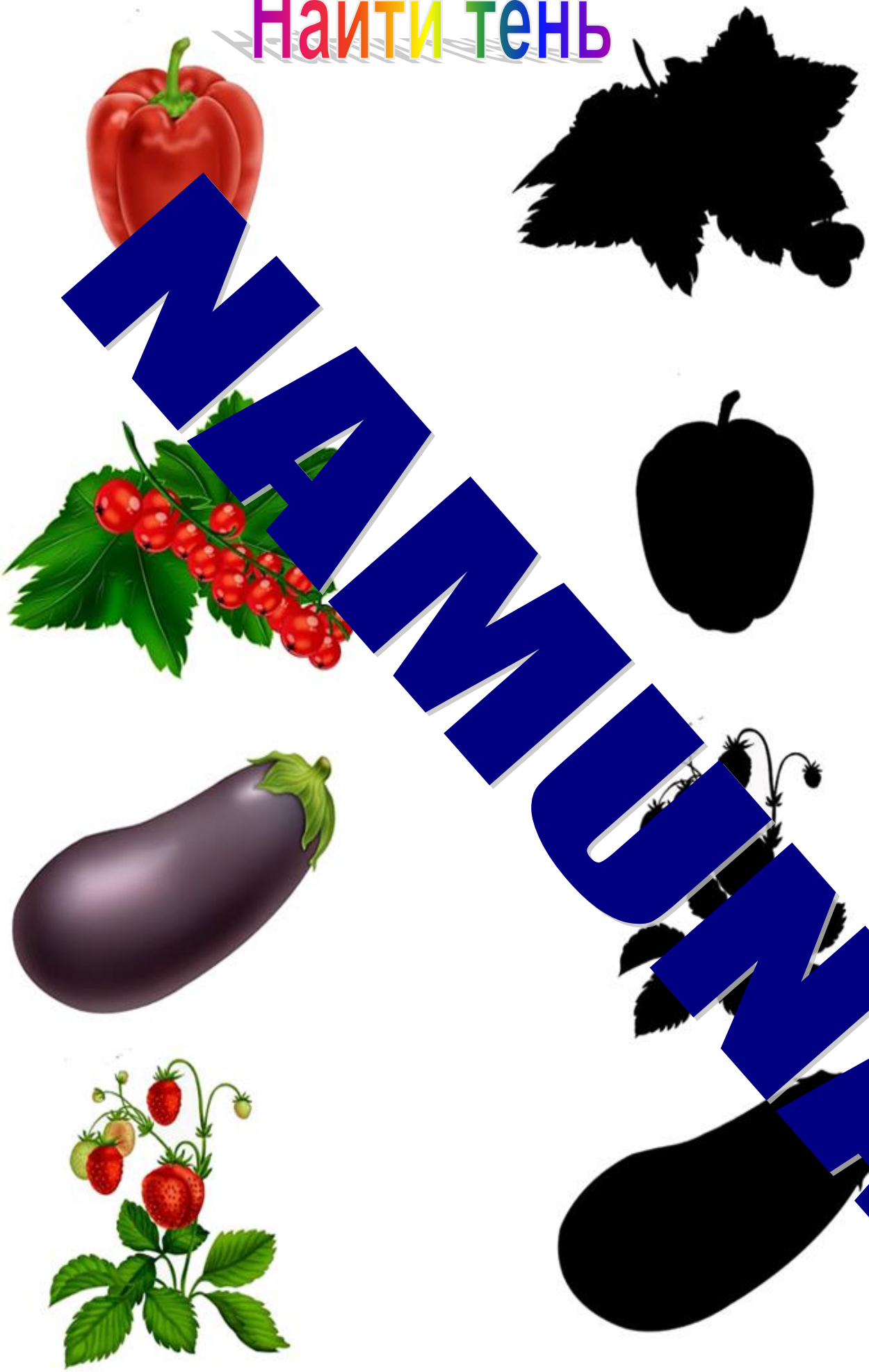

МАМИНА

kindertales.ru

Les ombres

La rentrée

Найти тень

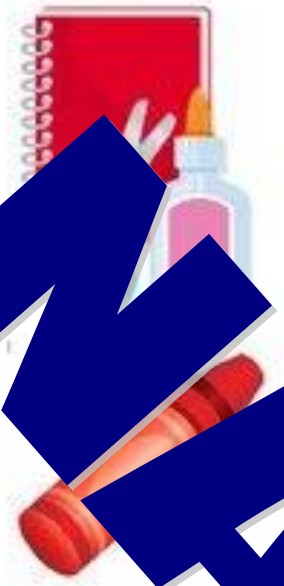

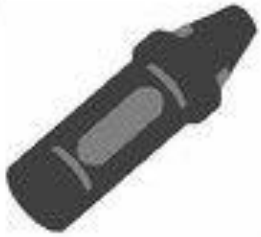

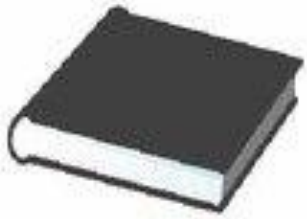

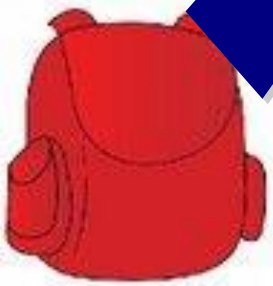

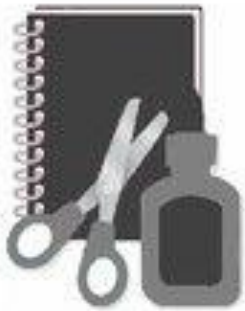

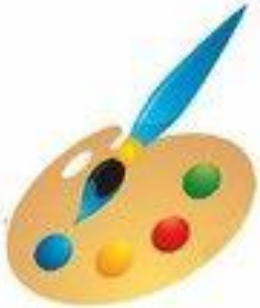

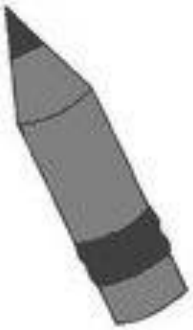

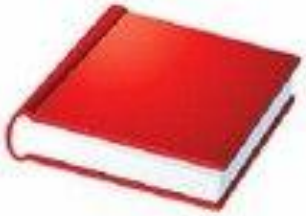

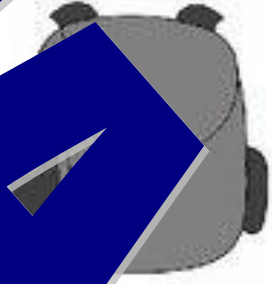

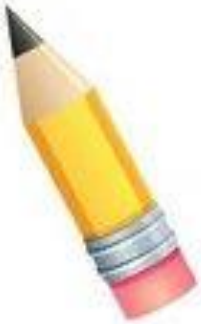

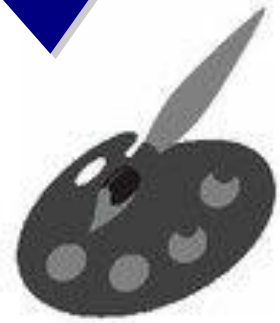

NAMIUNA

Аппликатция

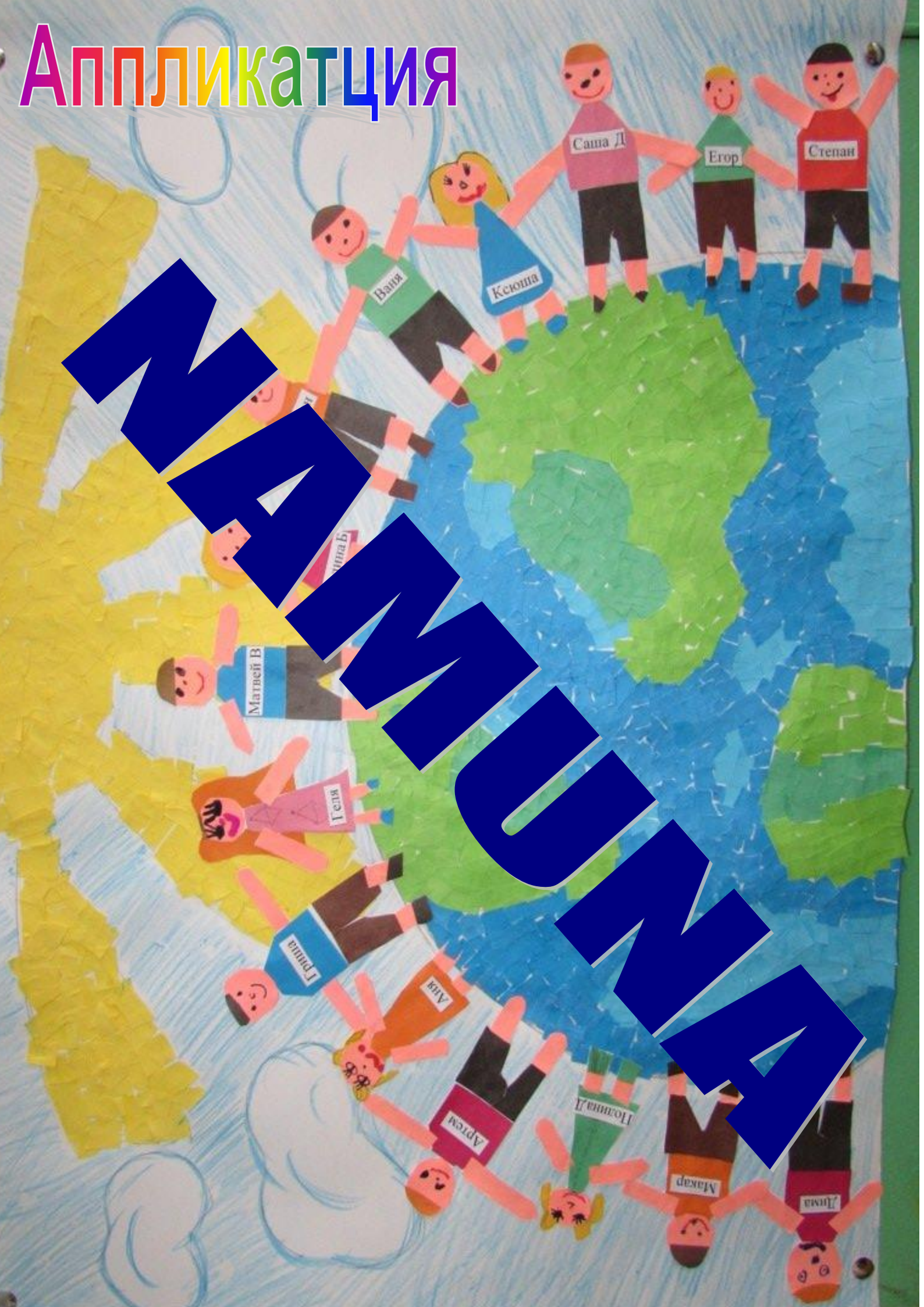

МАШИНА

Аппликатция

ЖАМИНА

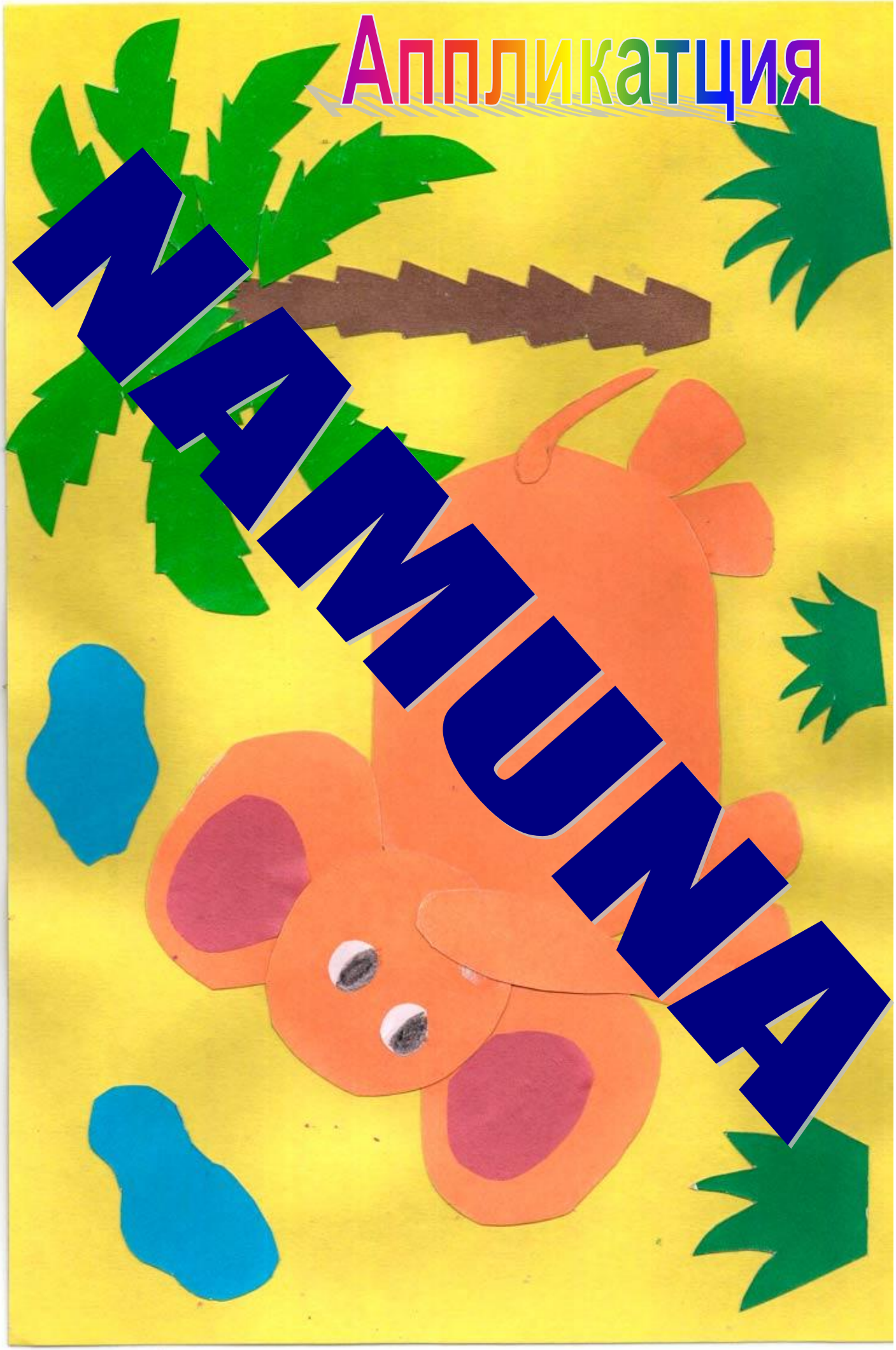

Аппликатция

МАМИНА

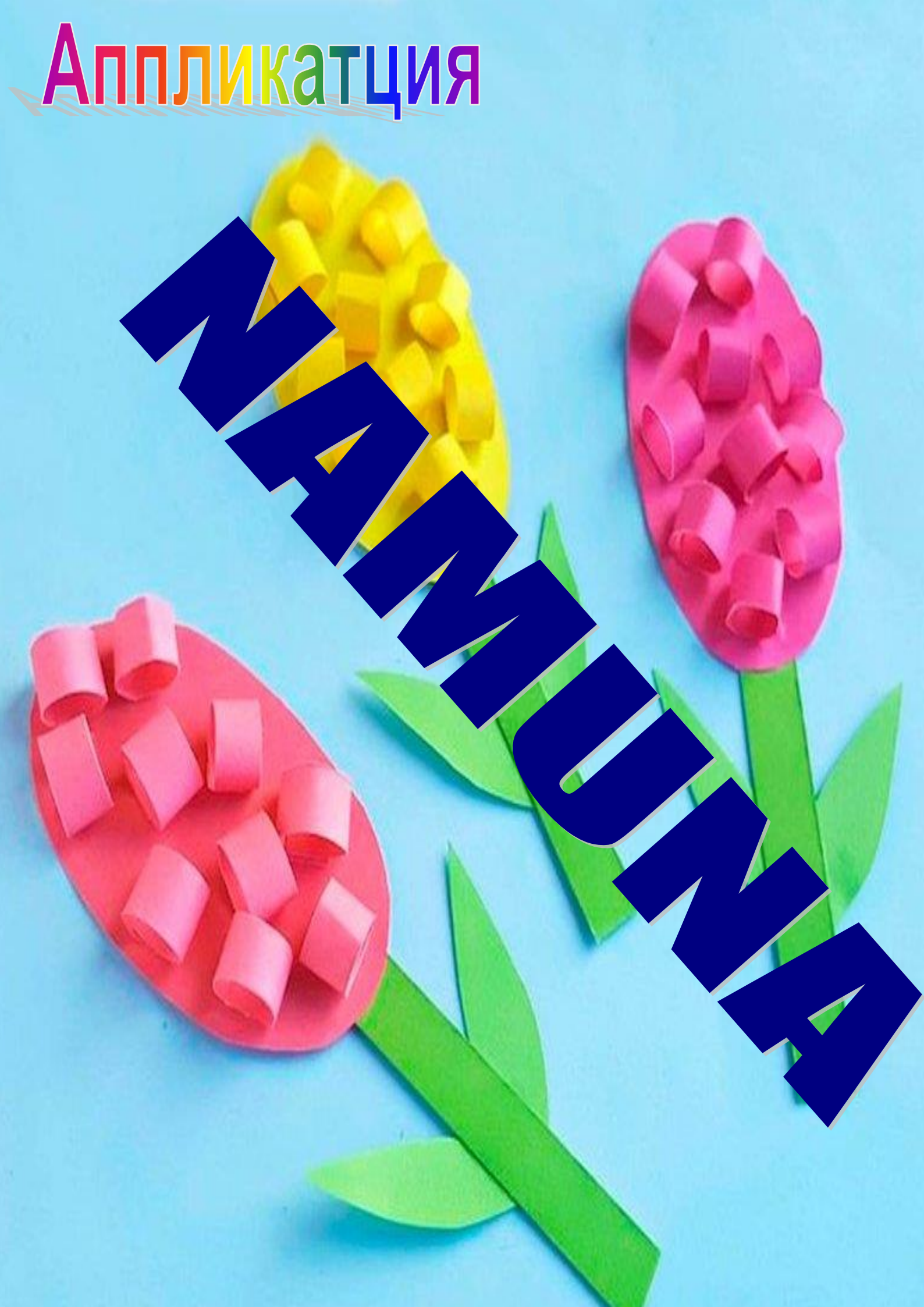

Аппликатция

МАМИНА

ÇIKARMA İŞLEMİ

Математика

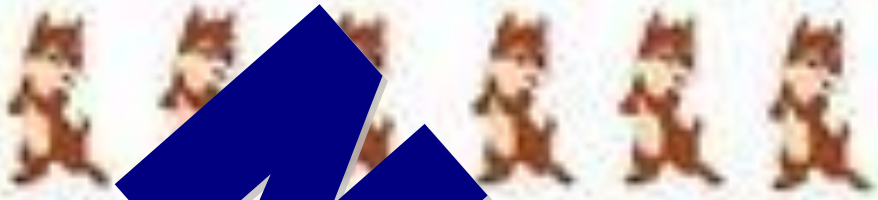

6 – 5 =

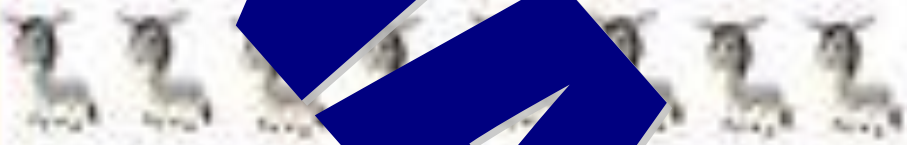

8 – 6 =

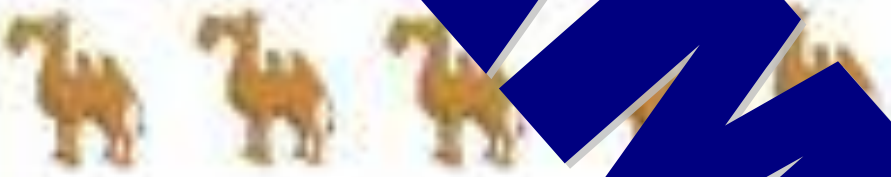

5 – 4 =

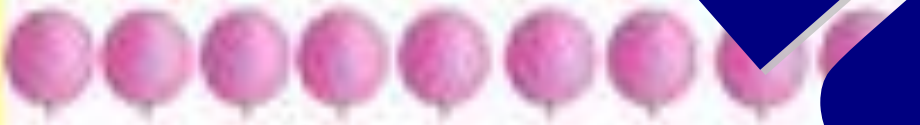

– 7 =

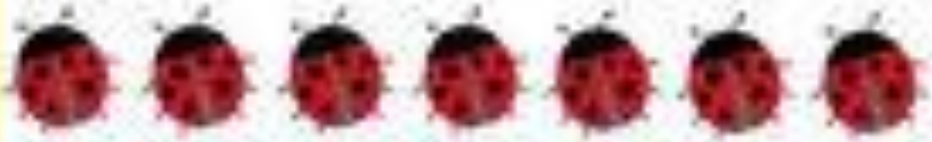

=

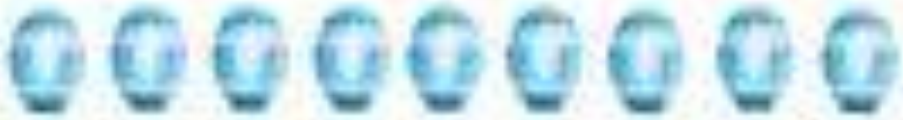

9 – 6

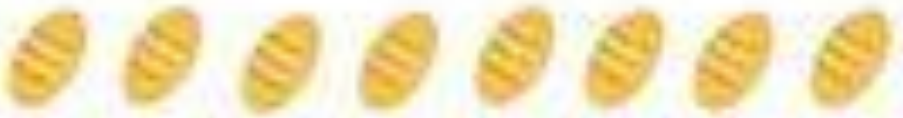

8 – 8 =

NAMUNA

• 그림을 보고 덧셈을 하여 □안에 알맞은 숫자를 쓰세요

Математика

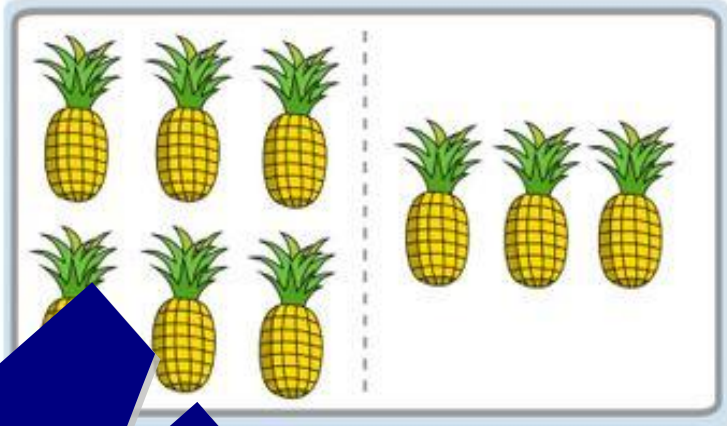

+ 3 = □

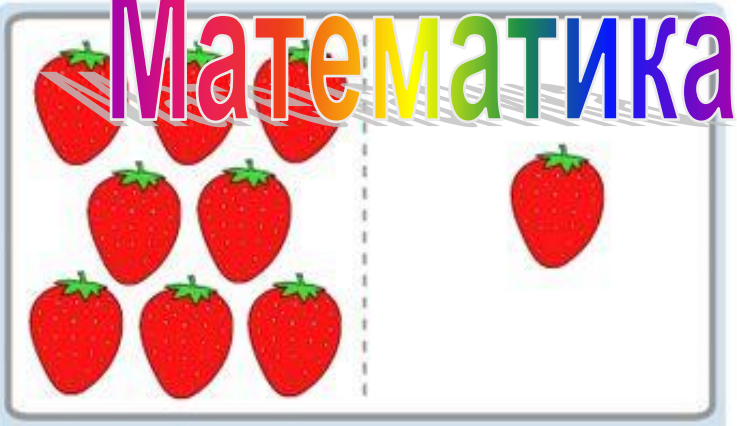

8 + 1 = □

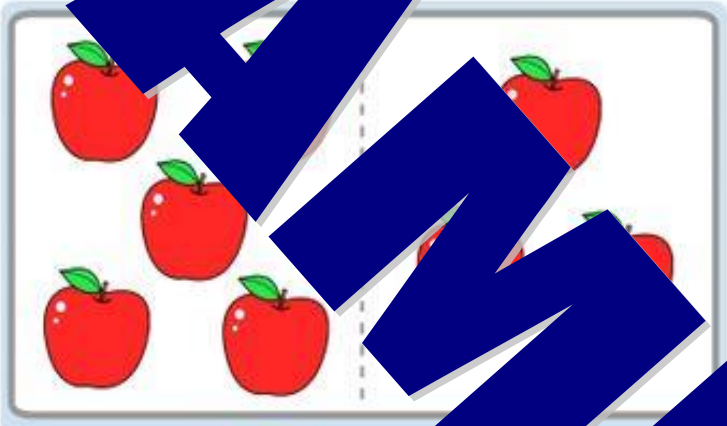

5 + 3 = □

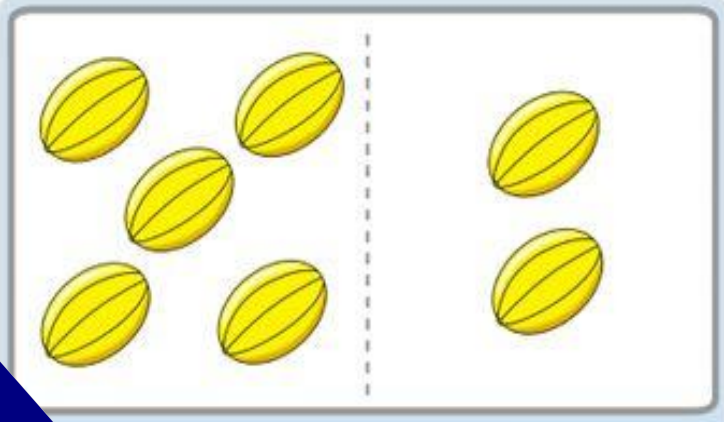

5 + 2 = □

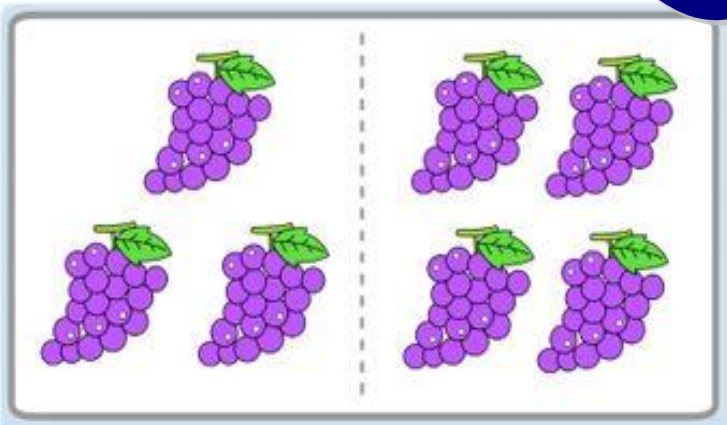

3 + 4 = □

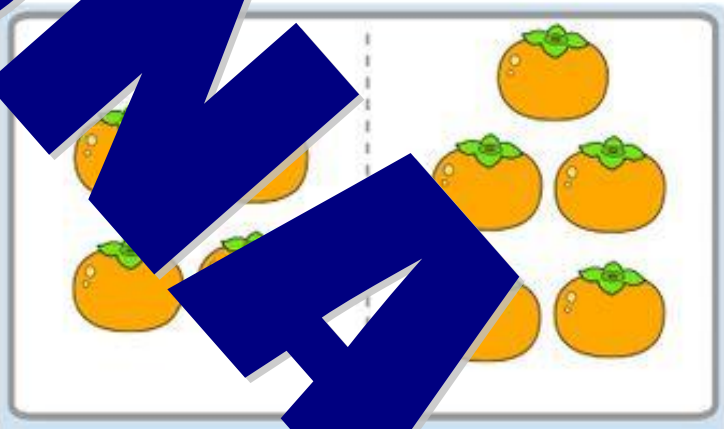

4 + 5 = □

Copyright© 2018. http://funmom.tistory.com/ .All rights reserved by 편맘.

ЛАМИНА

Поощрительные карточки

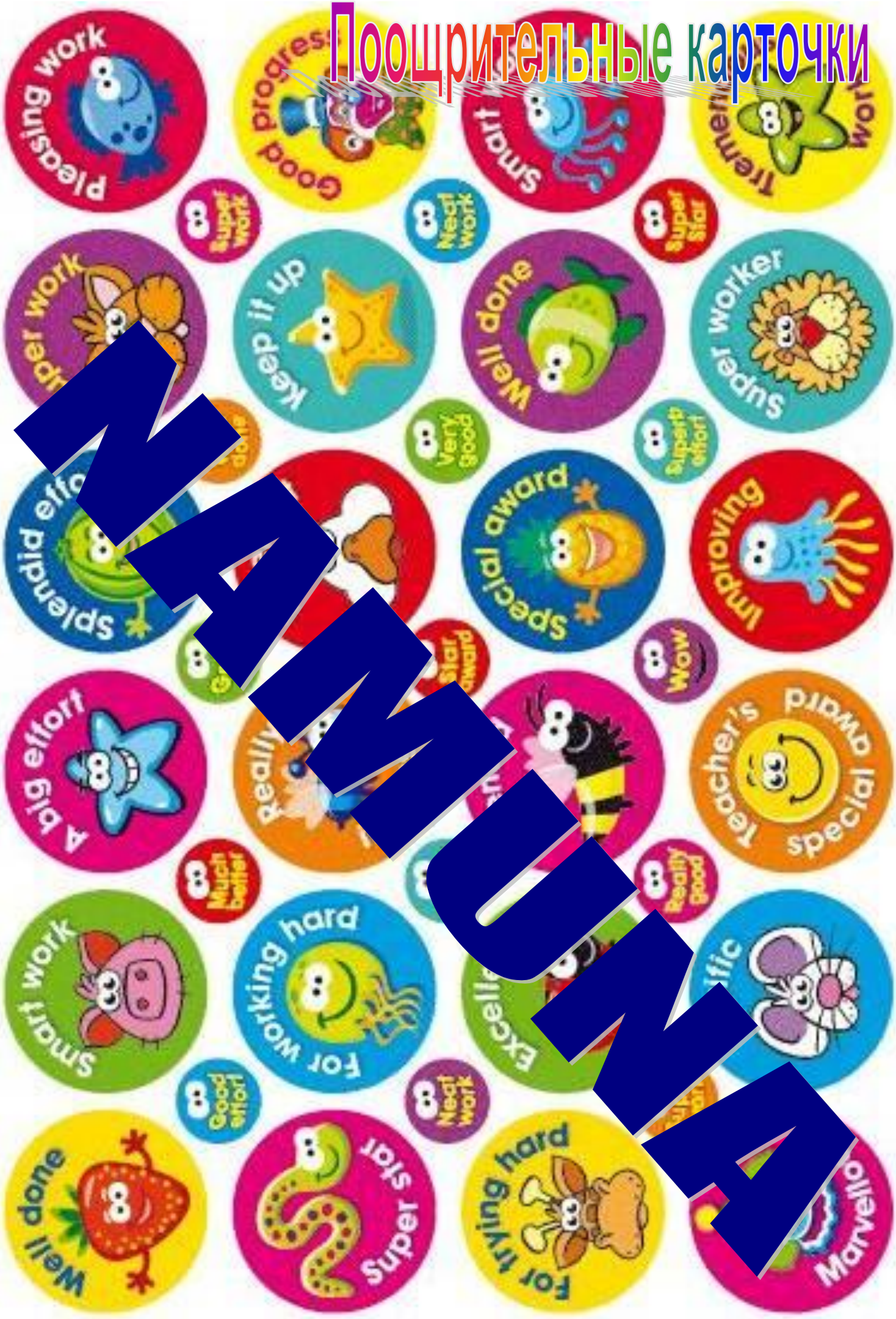

МАМИНА