veb-saytimiz: Zokirjon.com

Zokirjon.com veb-sayti orqali o‘zingiz uchun kerakli ma’lumotlarni yuklab oling.

+99890-530-88-18 nomerga telegramdan yozishingiz yoki telegramdan jek456 izlab telegramga yozishingiz so‘raladi.

Telegramda murojaatingizga o‘z vaqtida javob beriladi.

Hujjat word variant doc formatda beriladi.

O‘rta guruhlarga fevral oyi ko’rgazmani to‘liq holda olish uchun telegramdan yozing.

Telegram kanalimiz:

@maktabgacha_tt

Narxi: 10000

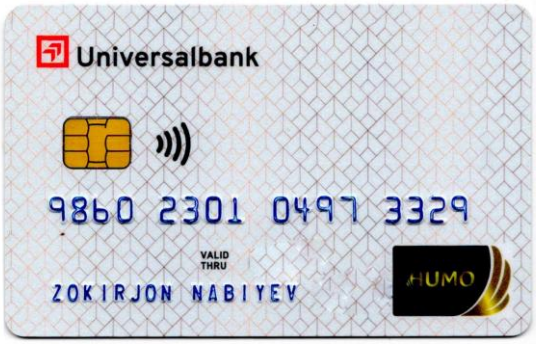

To‘lov uchun: HUMO 9860230104973329

Plastik egasi Nabiyev Zokirjon

DIQQAT!!!

Bu hujjatni hech kimga tarqatmaslik sharti bilan olishingiz mumkin.
Sizga bu OMONAT qilib beriladi.
To‘liq holda olganingizdan so‘ng:
Faqat o‘zingiz uchun foydalaning.
Hech kimga bermang hattoki eng yaqin insoningizga ham.
Internet veb-saytlarga joylamang.
Telegram orqali kanal va gruppalarga tarqatmang.

OMONATGA HIYONAT QILMANG.

Fevral

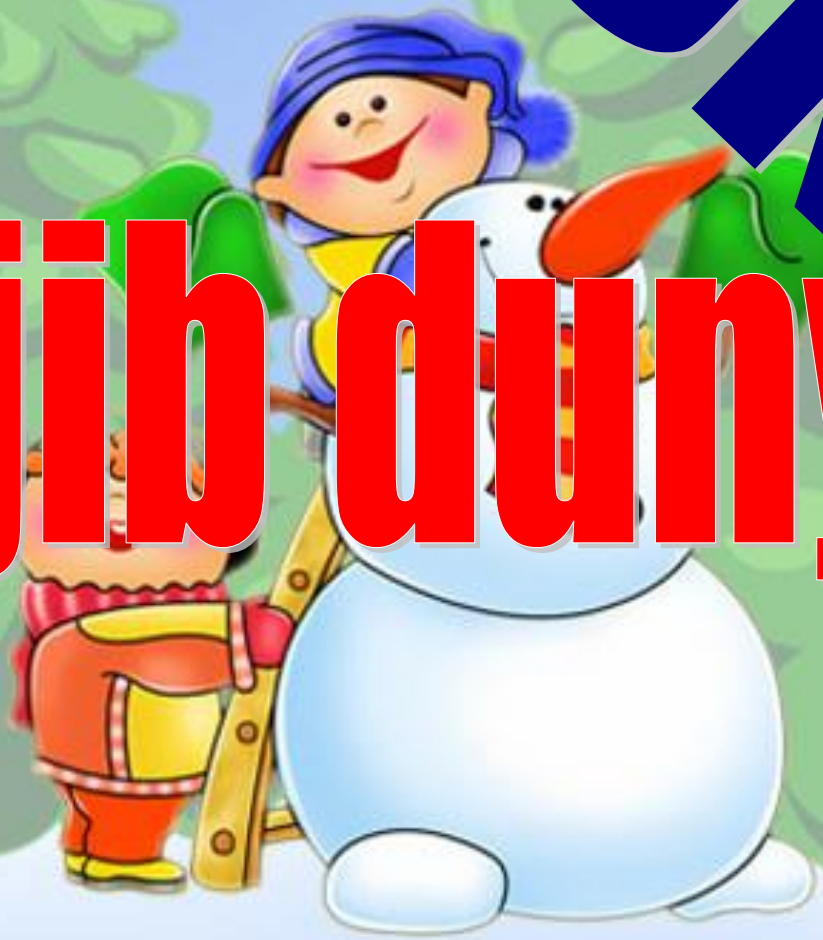

O'RTA GURUH

Oy mavzusi:

Ajib dunyo

NAMUNA

O'RTA GURUH

1-HAFTA

Mamlakatimiz do'stlik va tinchlik mamlakati

NAMUNA

O'RTA GURUH

HAFTA

Hayvonlar va qushlar bilan do'stlashamiz

NAMUNA

O‘RTA GURUH

2 HAFTA

O‘simliklar bilan do‘stlashamiz

NAMUNA

O‘RTA GURUH

4-HAFTA

NAMUNA

Kitob bilan do‘stlashamiz

Fevral oyi

O’rta guruh

Oy mavzusi: Ajib dunyo

1-Hafta Mamlakatimiz - do’stlik va tinchlik mamlakati

2-Hafta Hayvonlar va qushlar bilan do’stlashamiz

3-Hafta O’simliklar bilan do’stlashamiz

4-Hafta Kitob bilan do’stlashamiz

NAMUNA

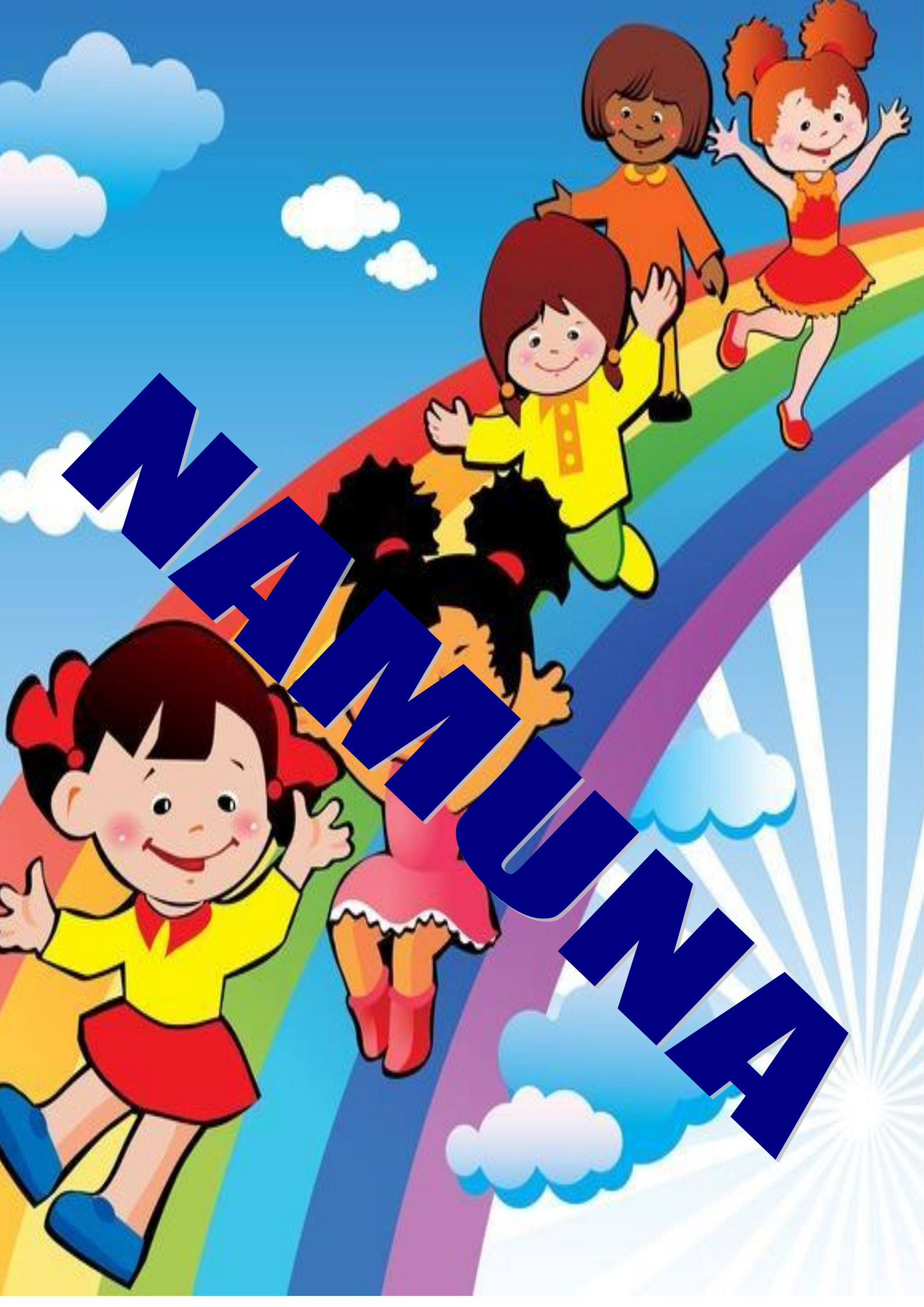

NAMUNA

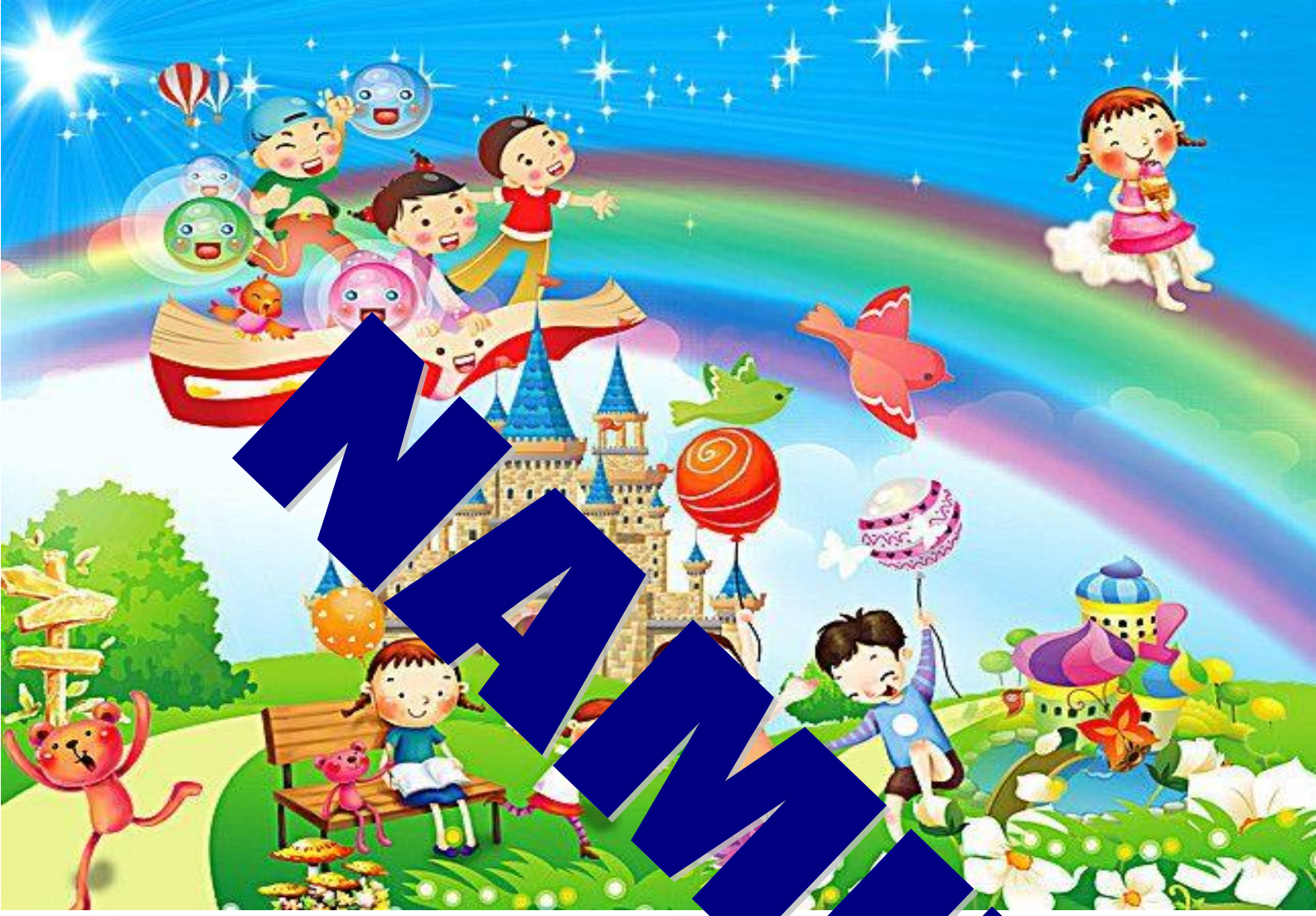

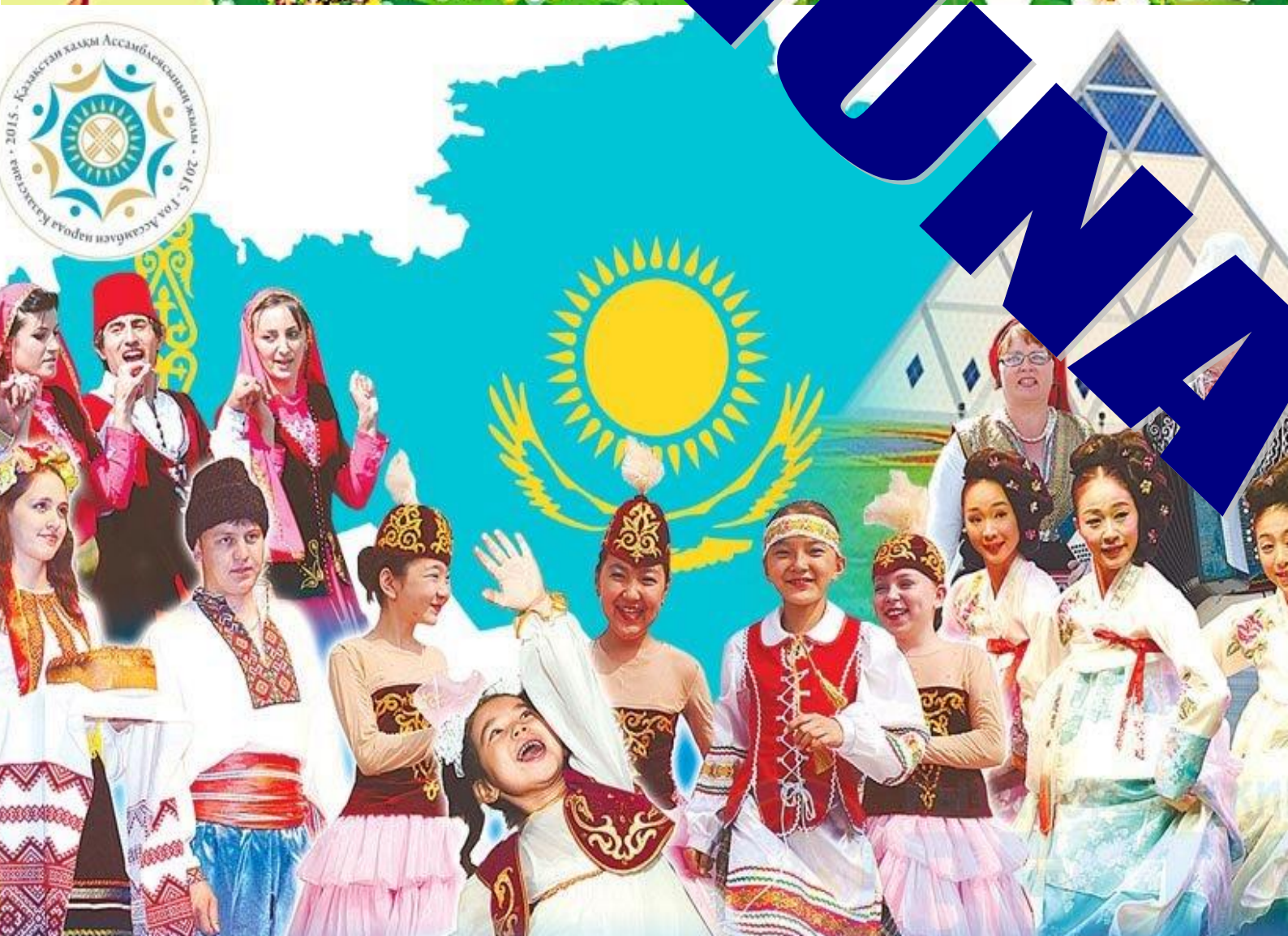
2015 - Қазақстан халқы Ассамблеясының жылы
2015 - Год Ассамблеи народа Казахстана

NAMUNA

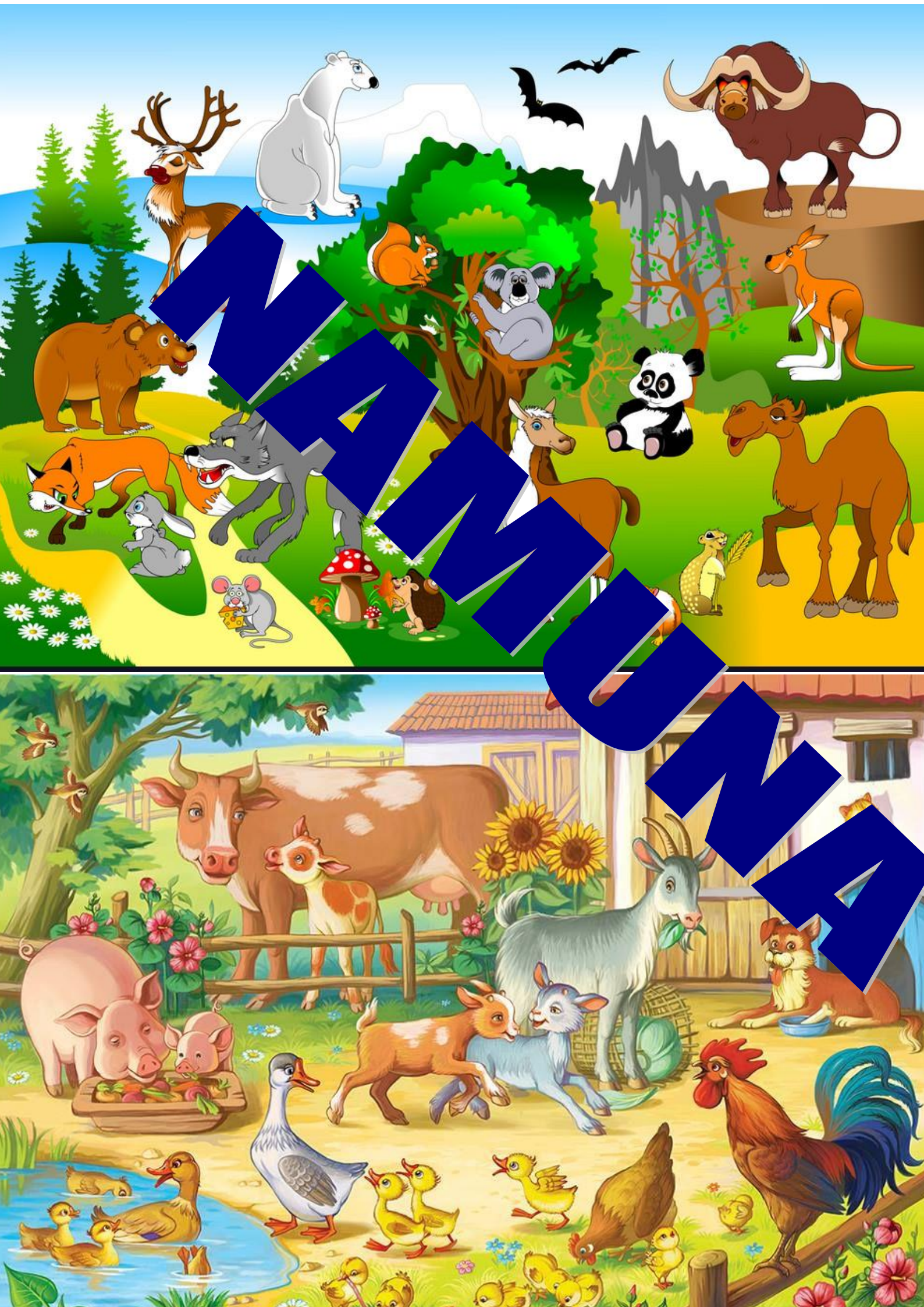
NAMUNA

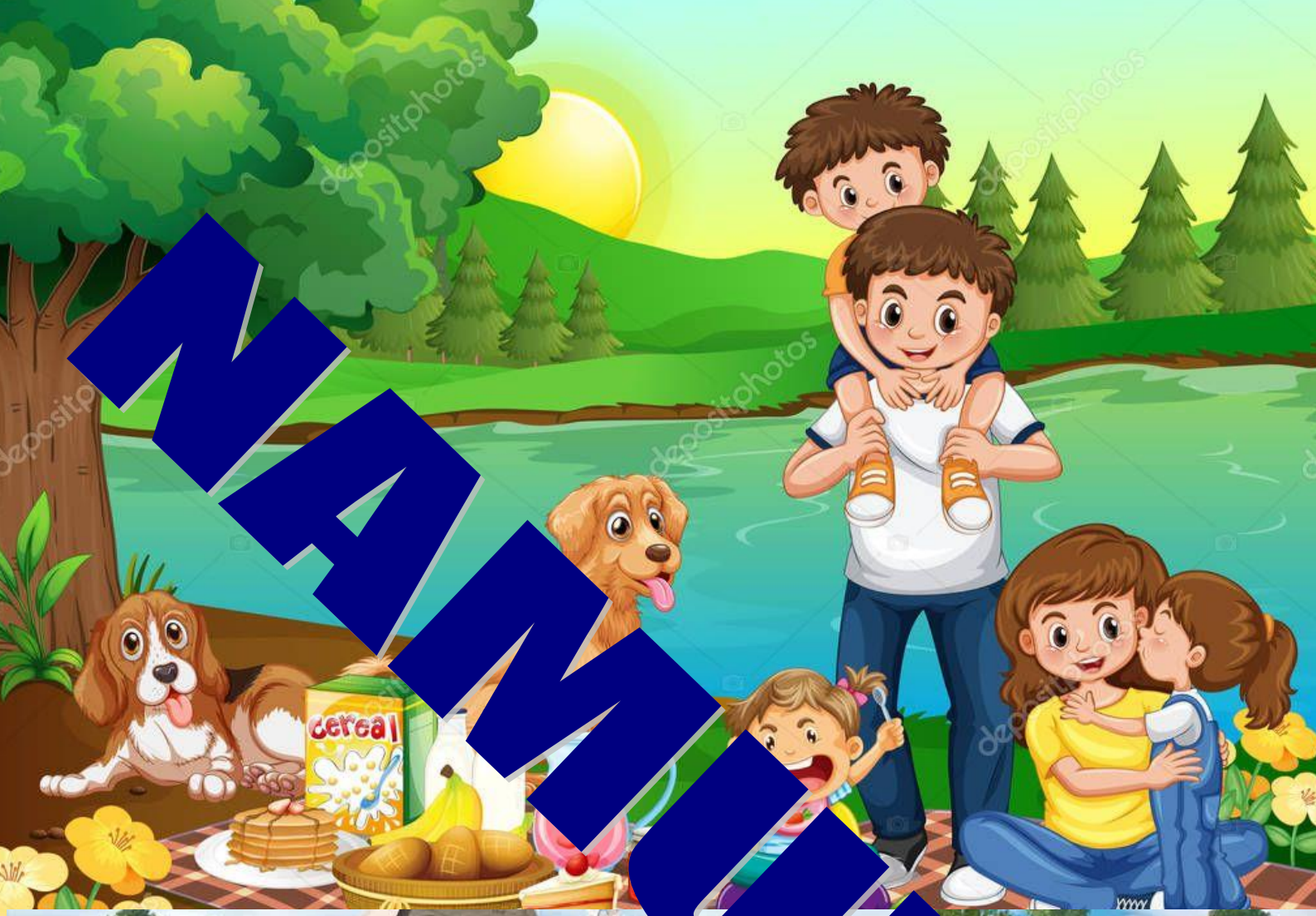

NAMUNA

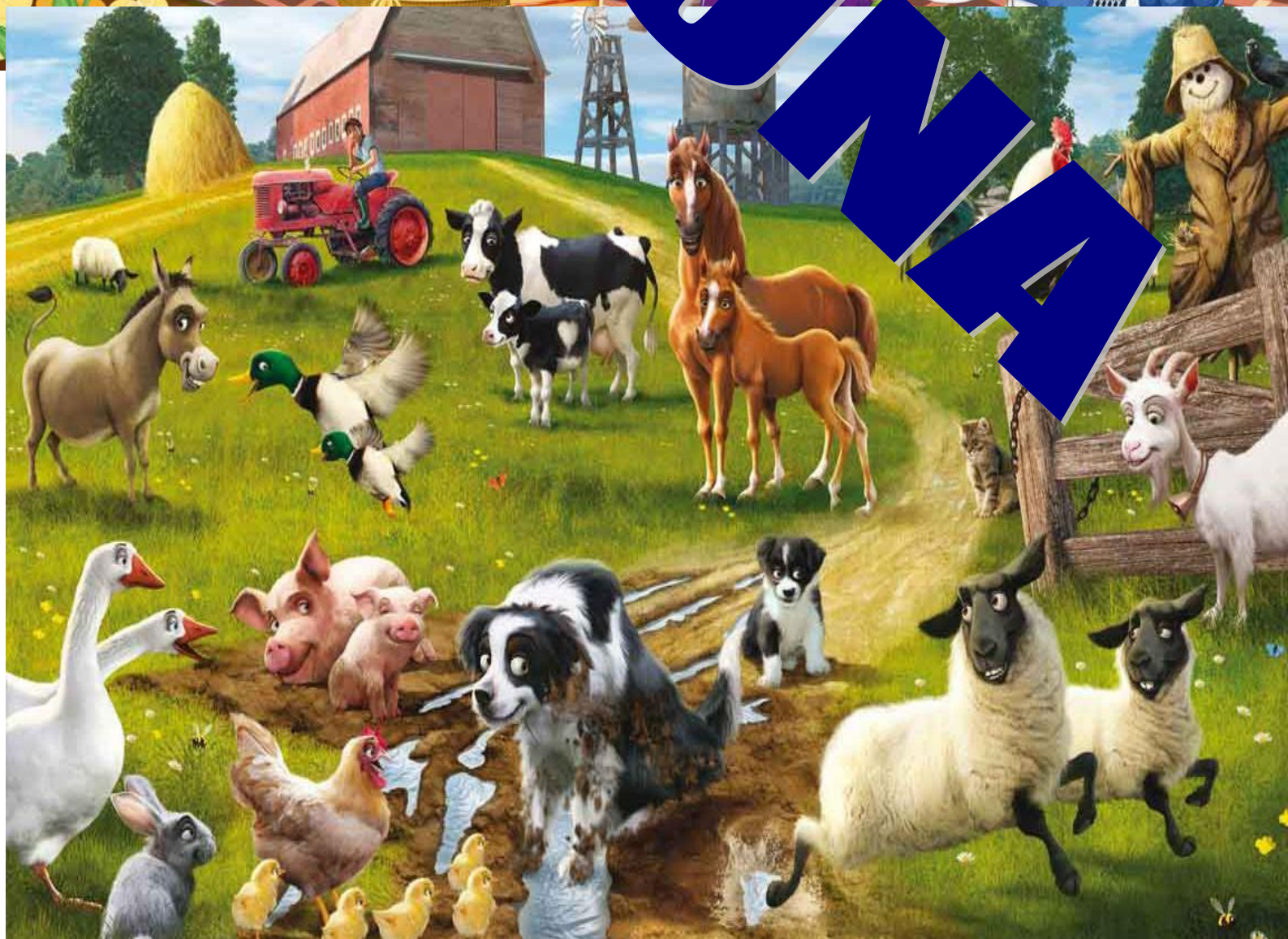

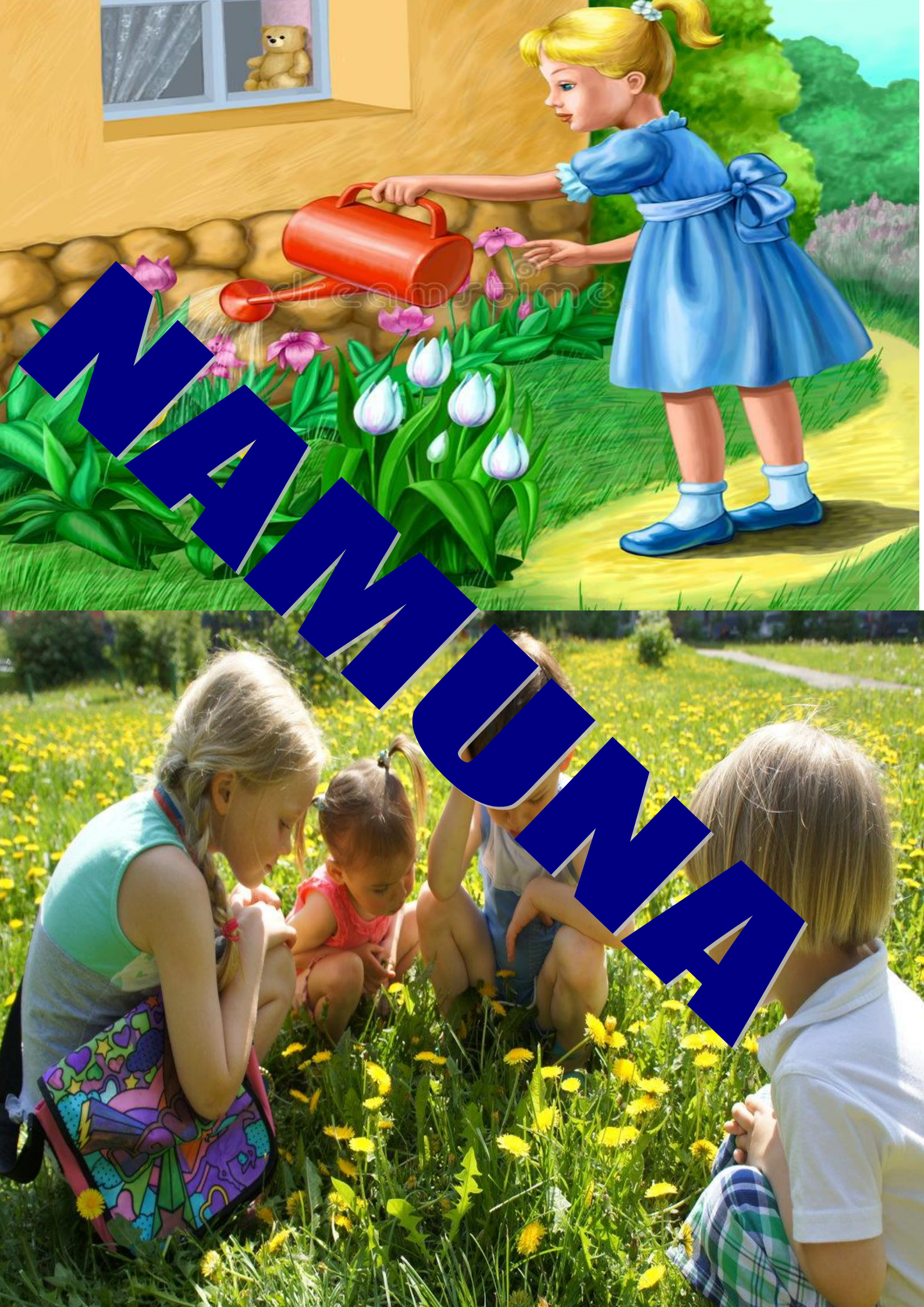
NAMUNA

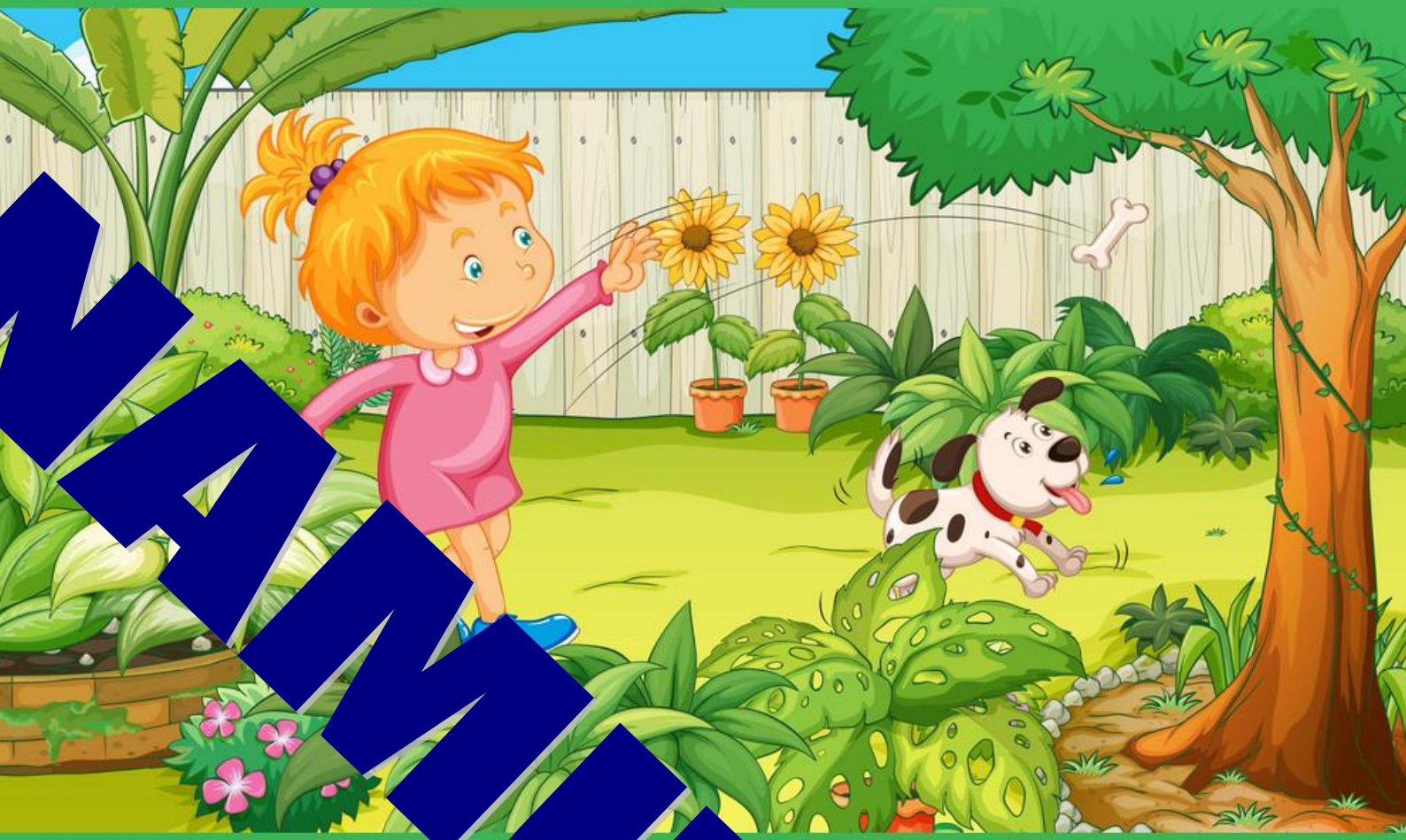

NAMUNA

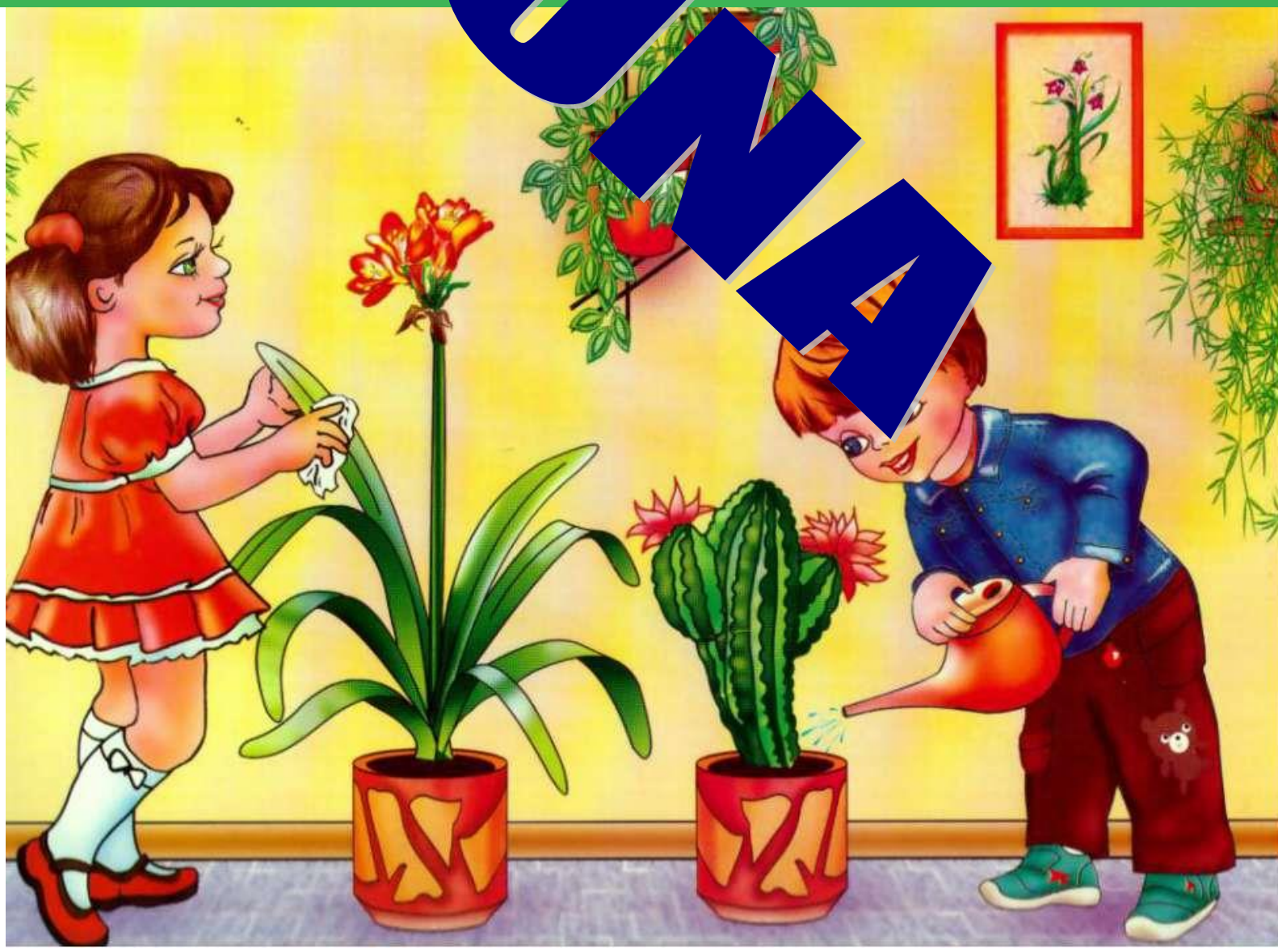

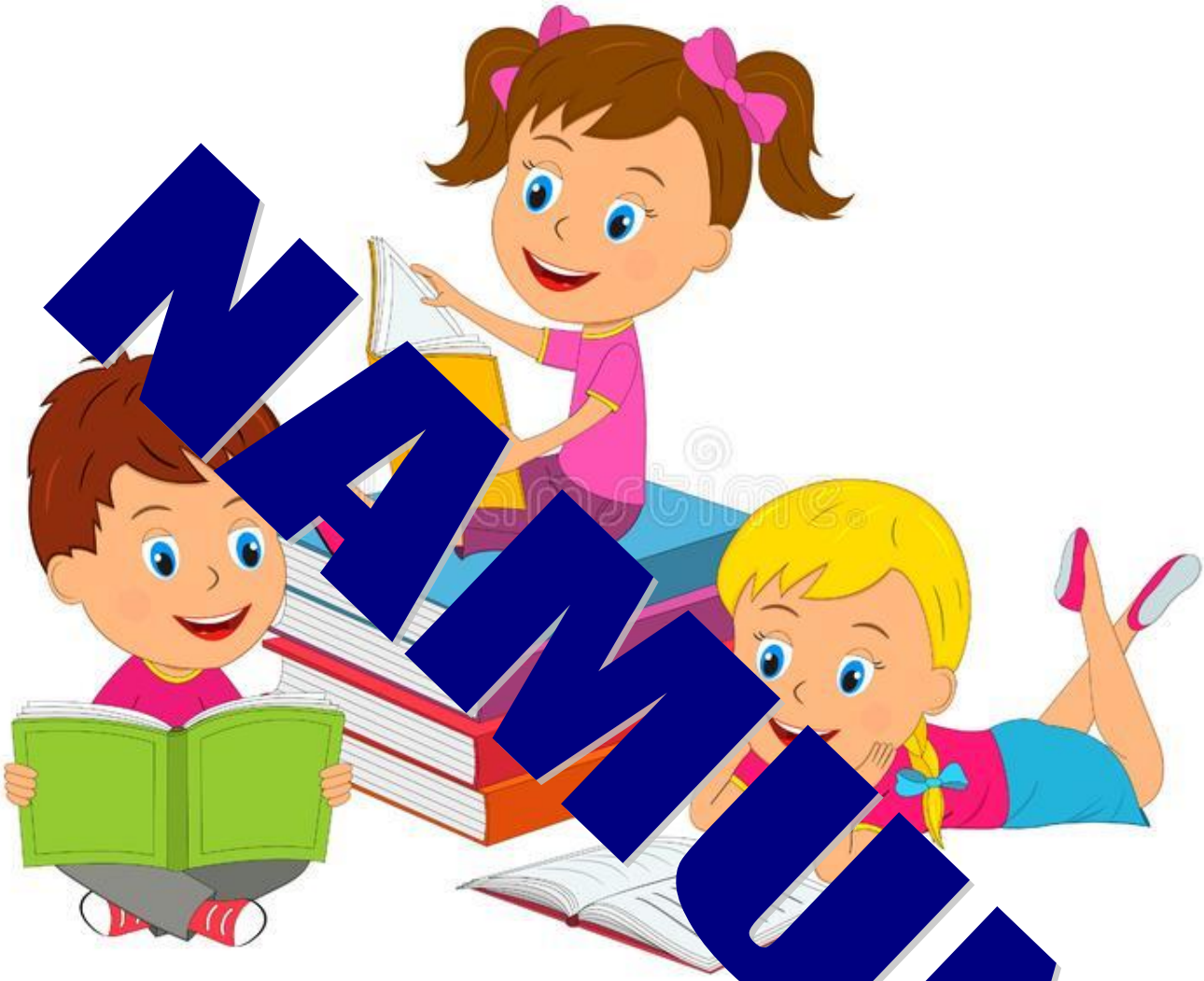

NAMUNA

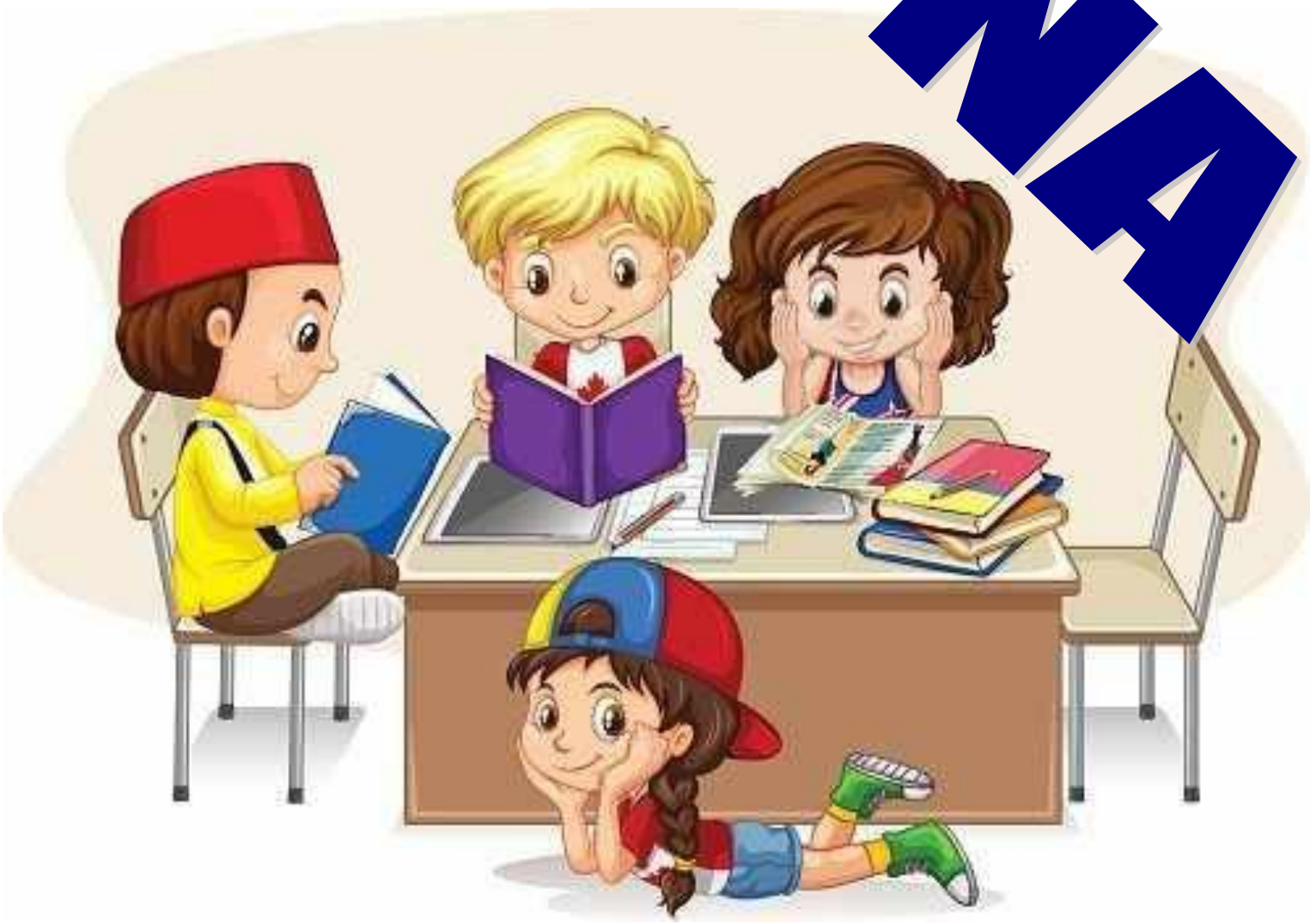

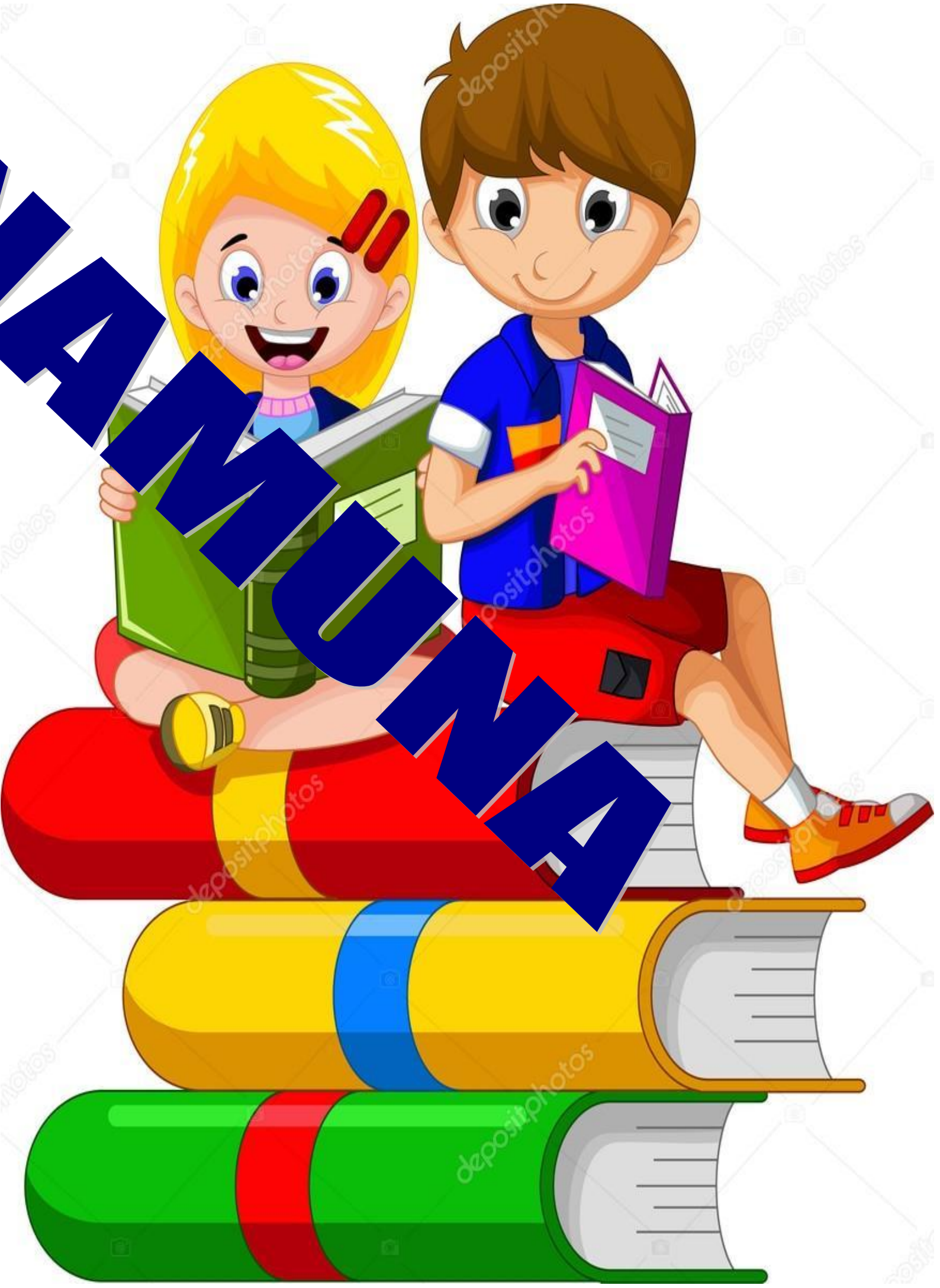
YAMUNA

Tasviriy faoliyat

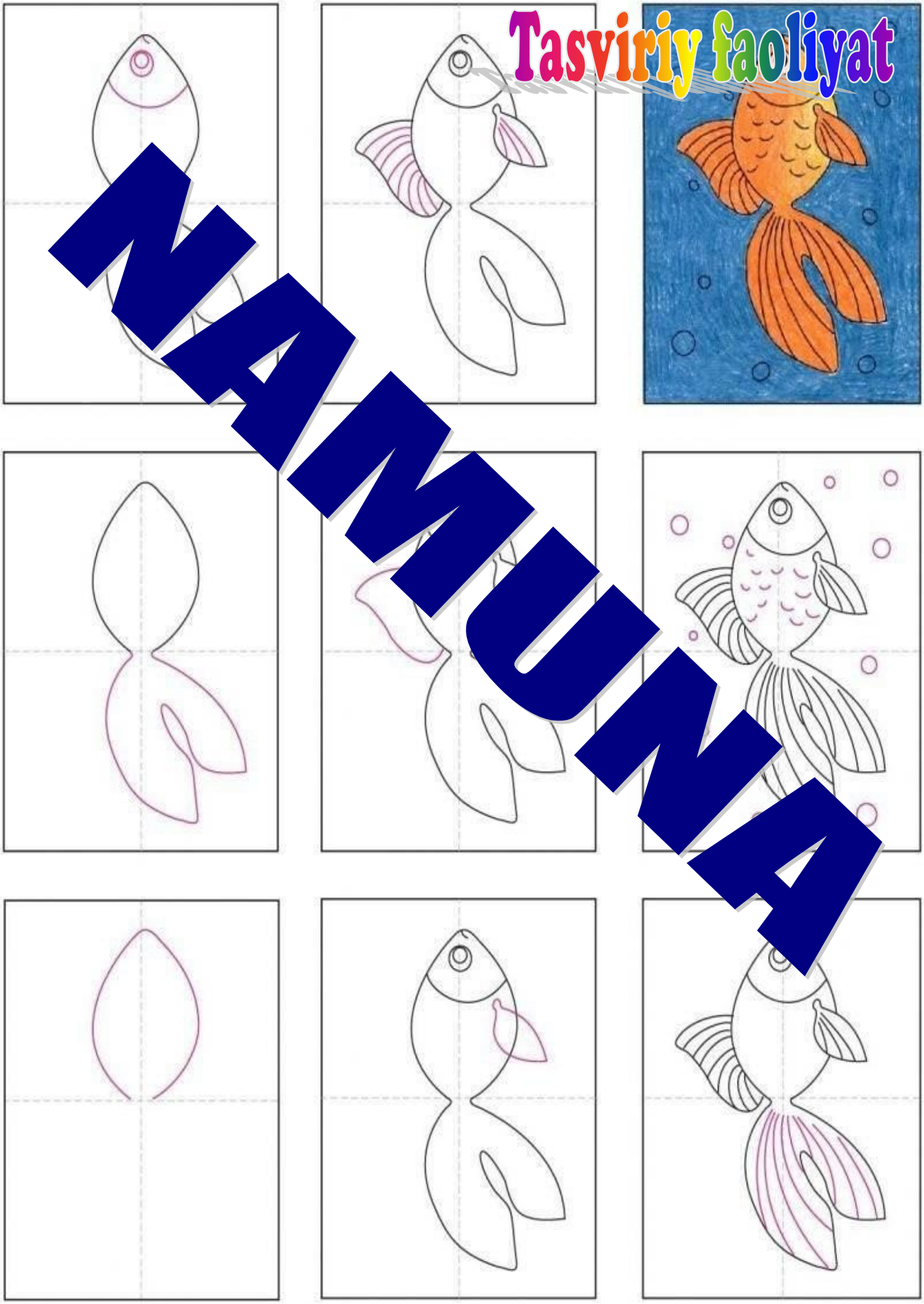

Tasviriy faoliyat

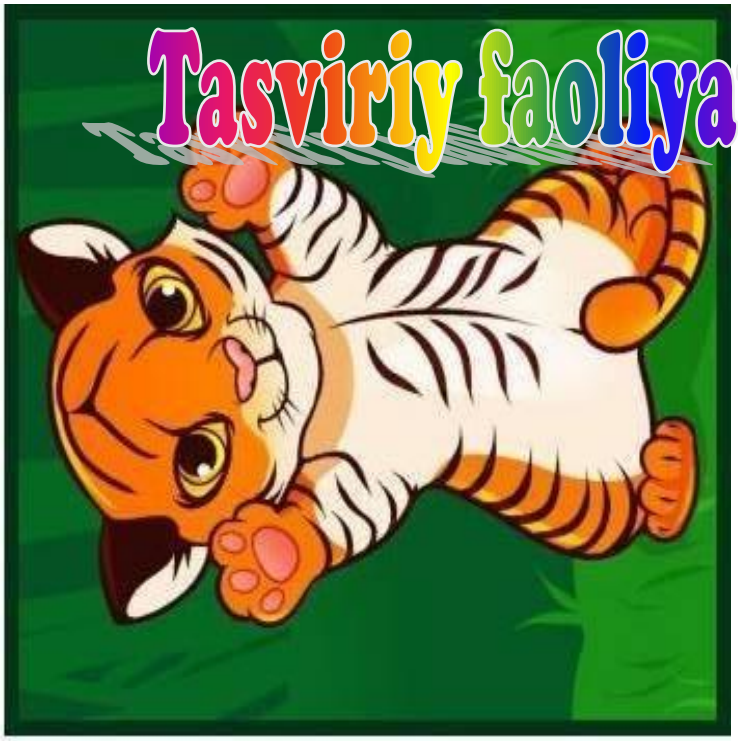

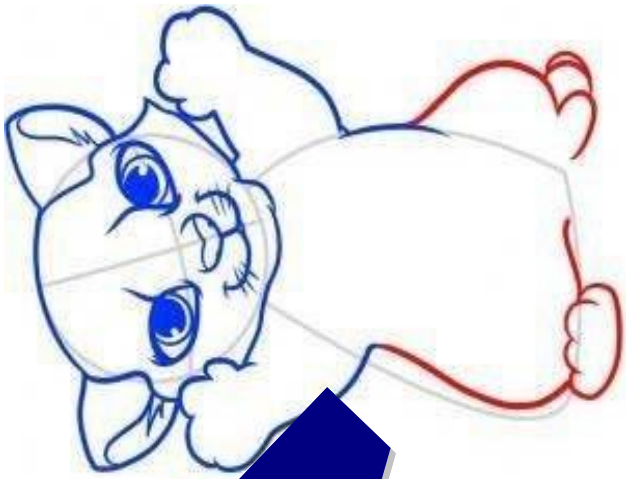

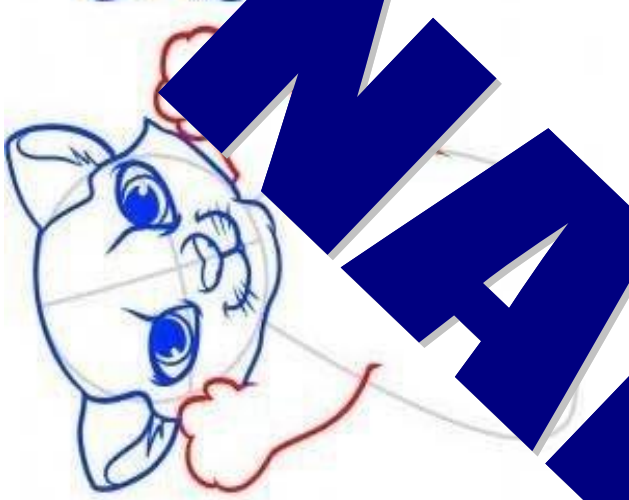

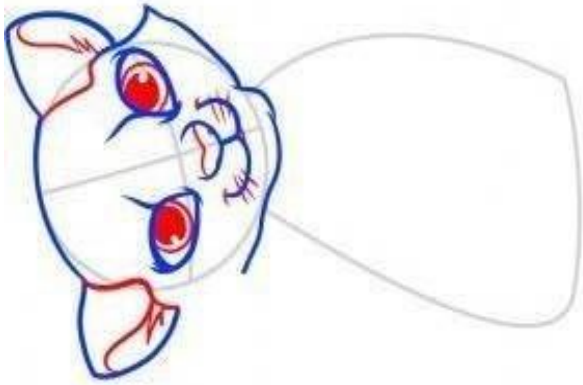

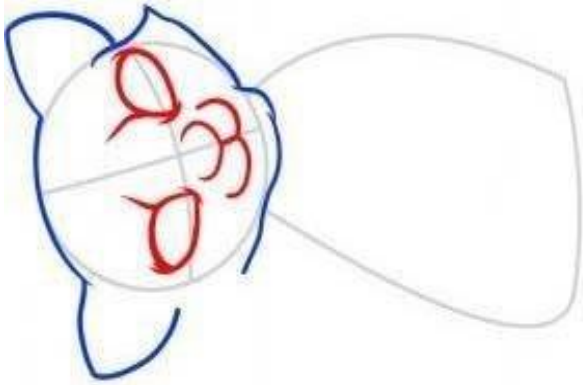

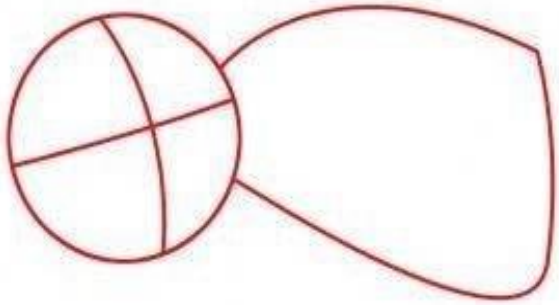

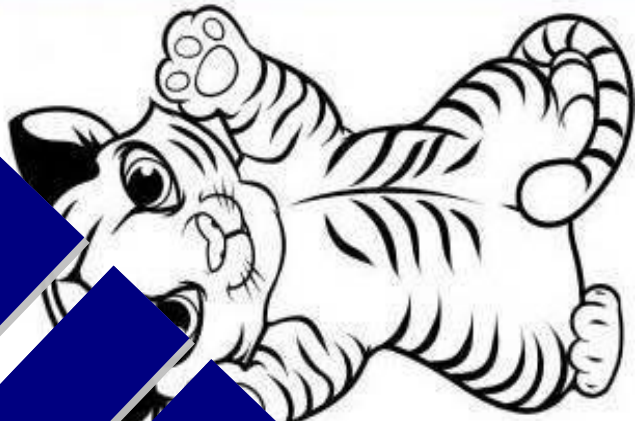

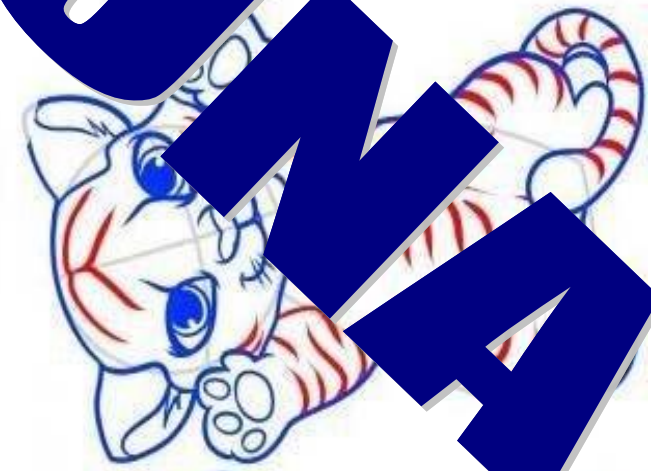

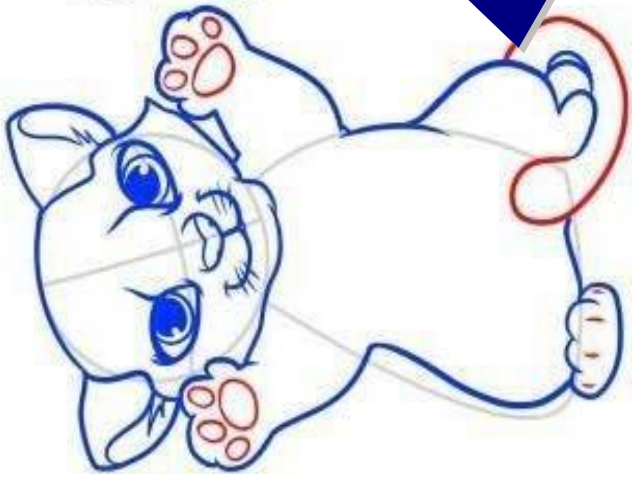

NAMUNA

Tasviriy faoliyat

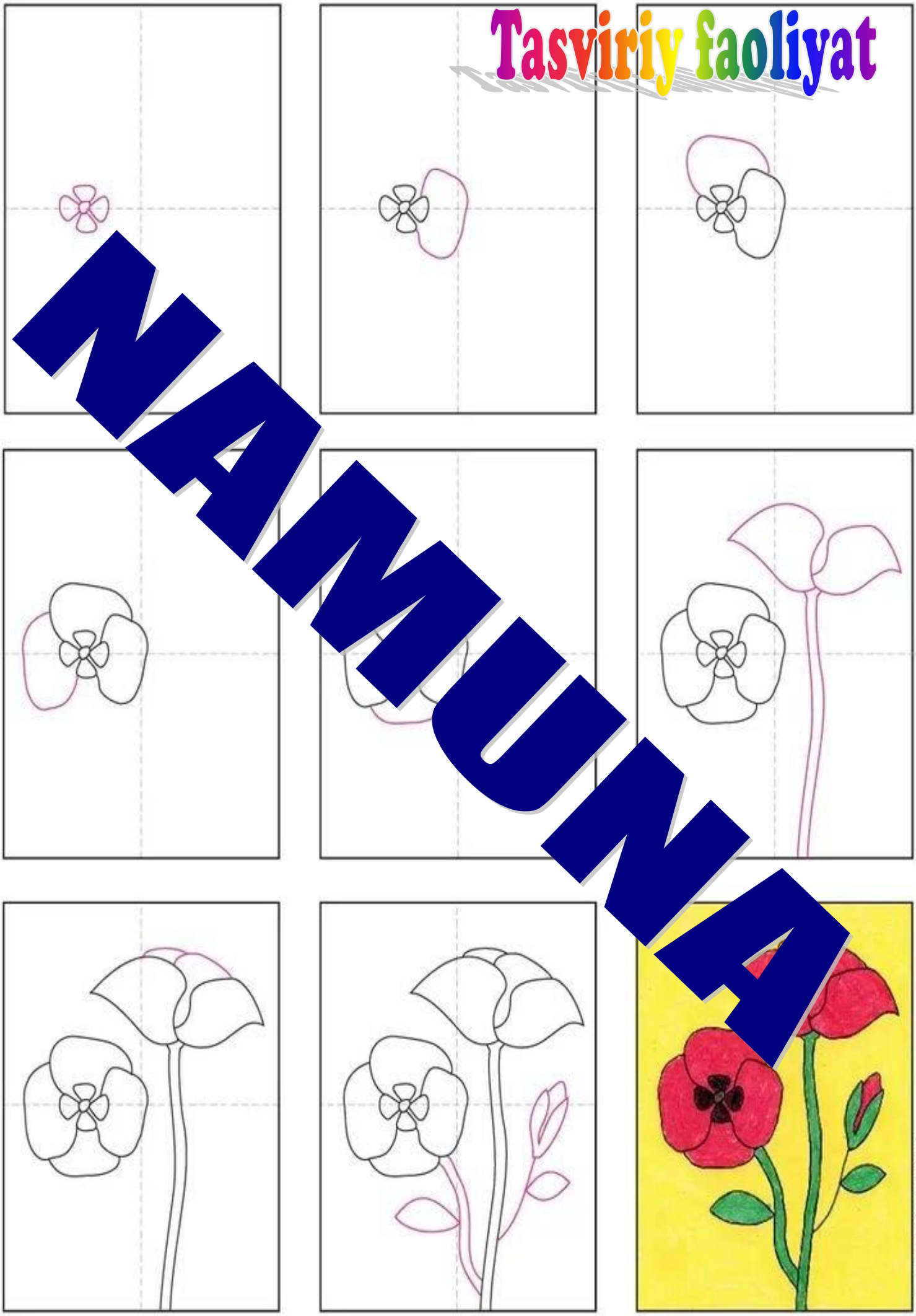

NAMUNA

Tasviriy faoliyat

How to Draw a Book

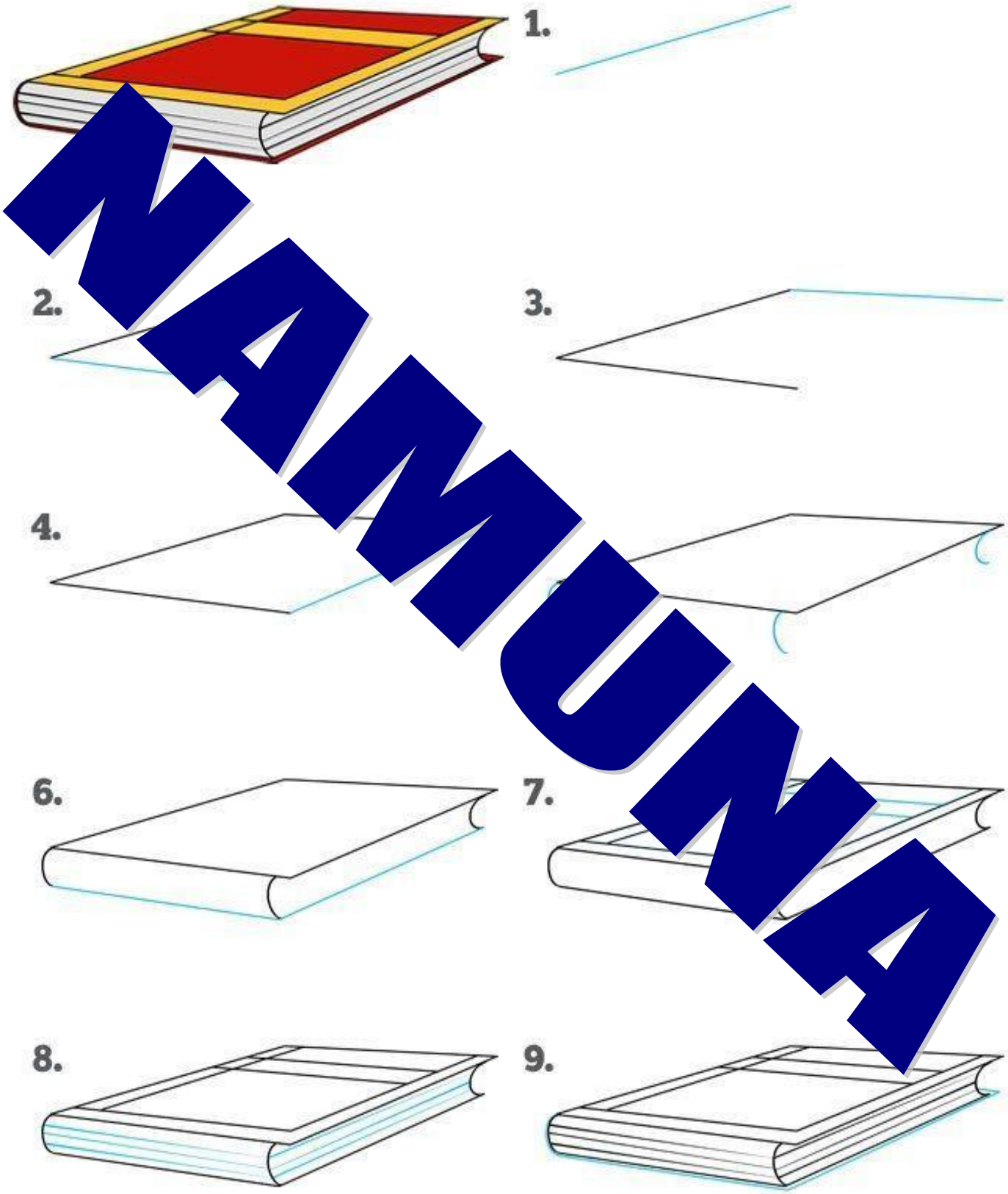

EasyDrawingGuides.com

NAMUNA

Bo'yash uchun

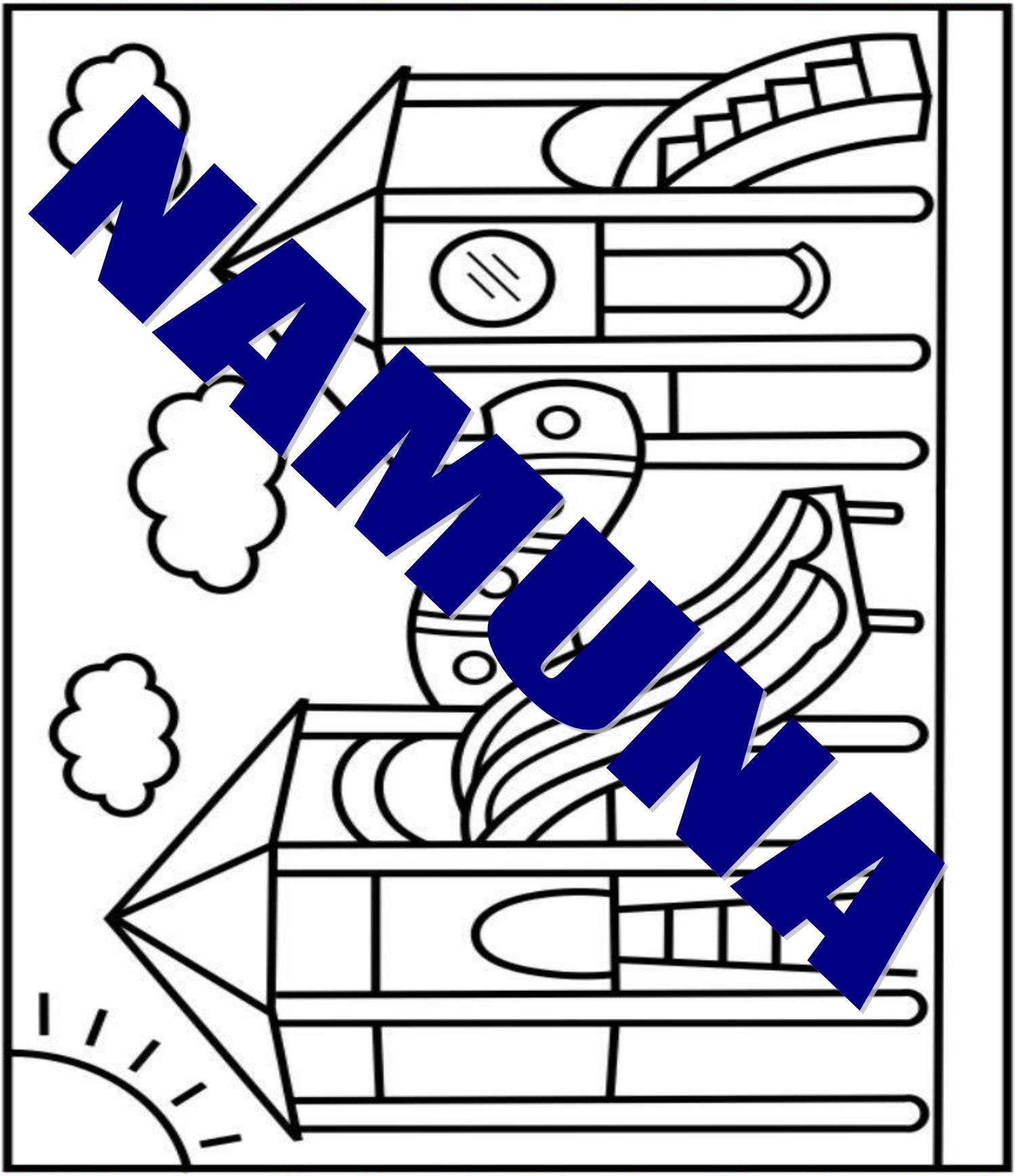

NAMUNA

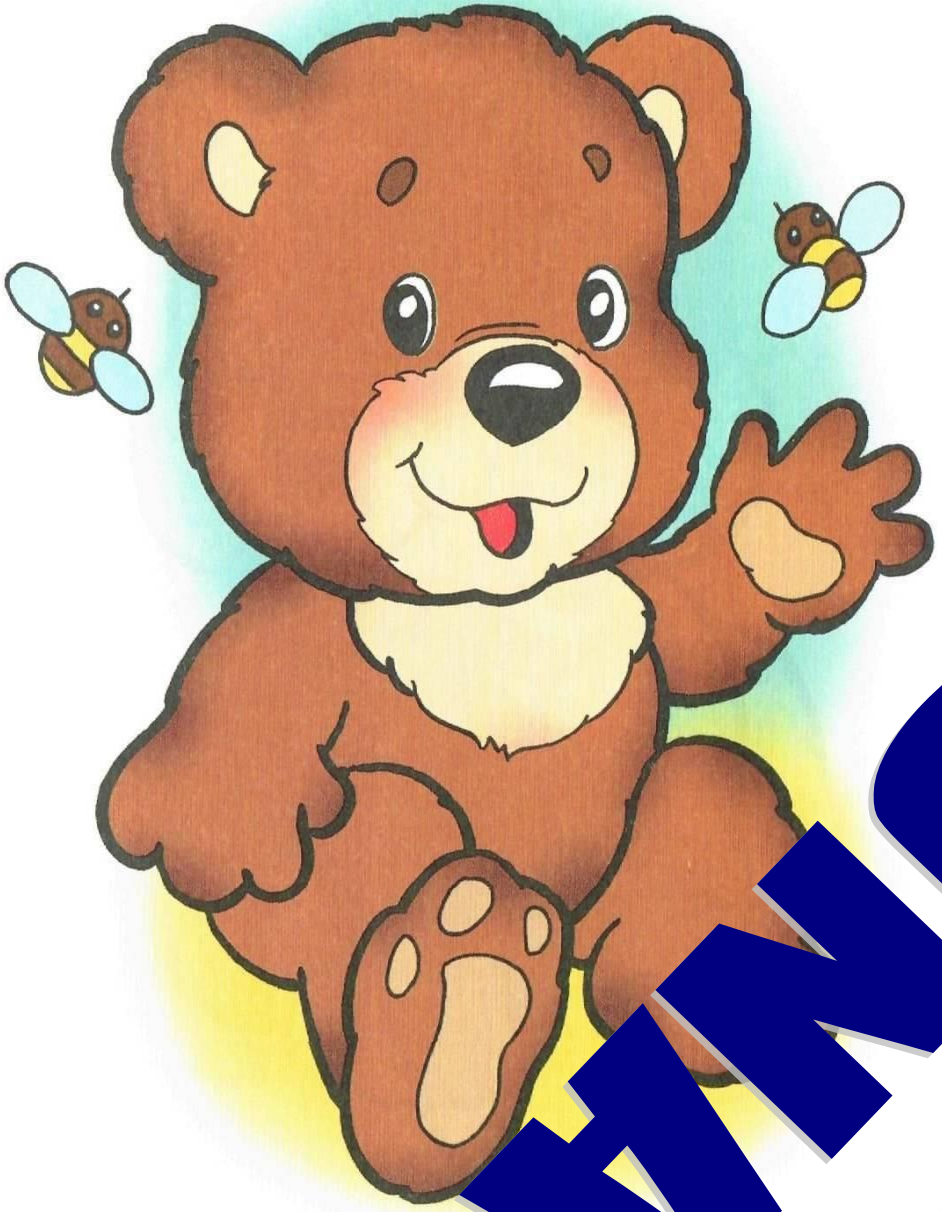

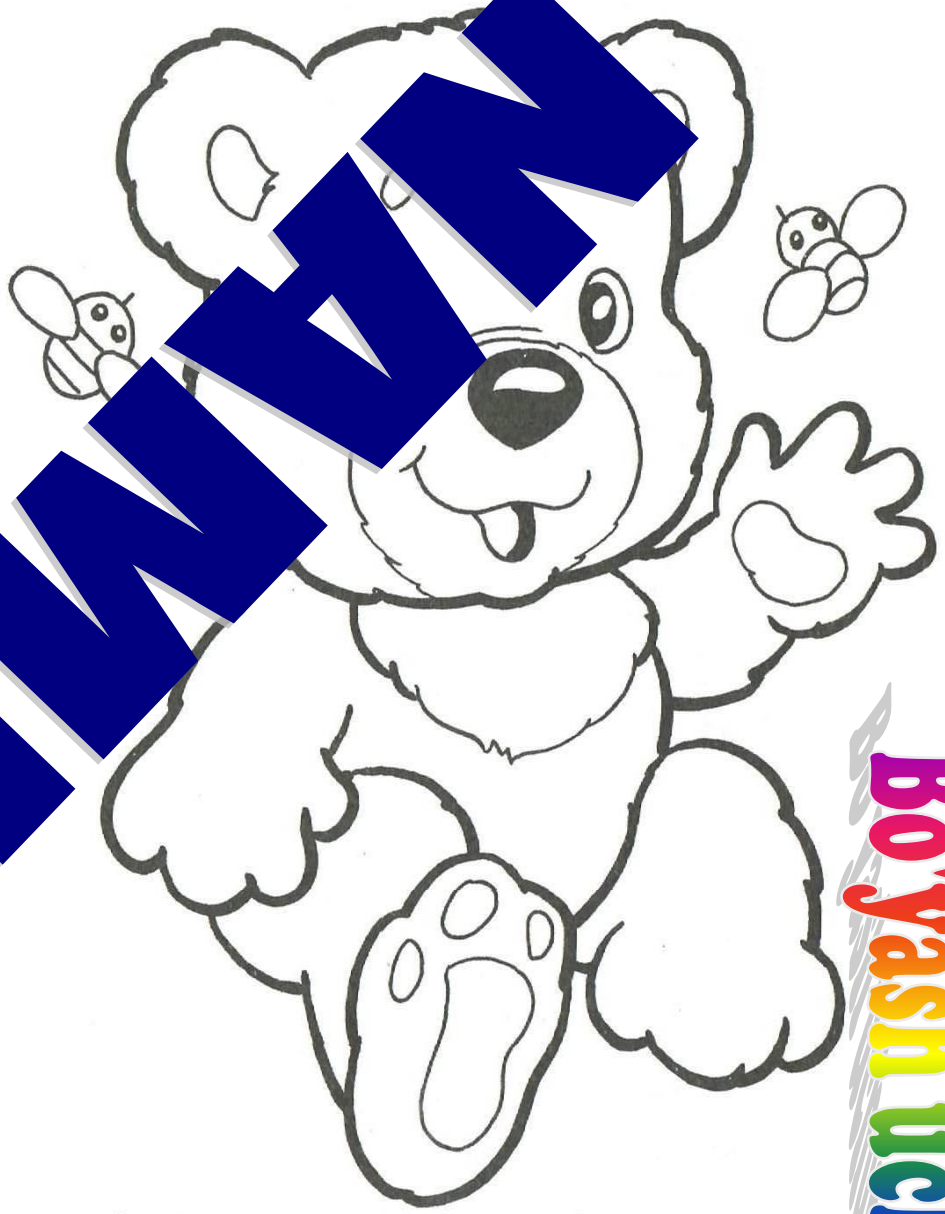

ООО "Л[illegible]тство"

Это мишка-сладкое[illegible]а.

www.bright-childhood.ru

Он очень любит мёд.

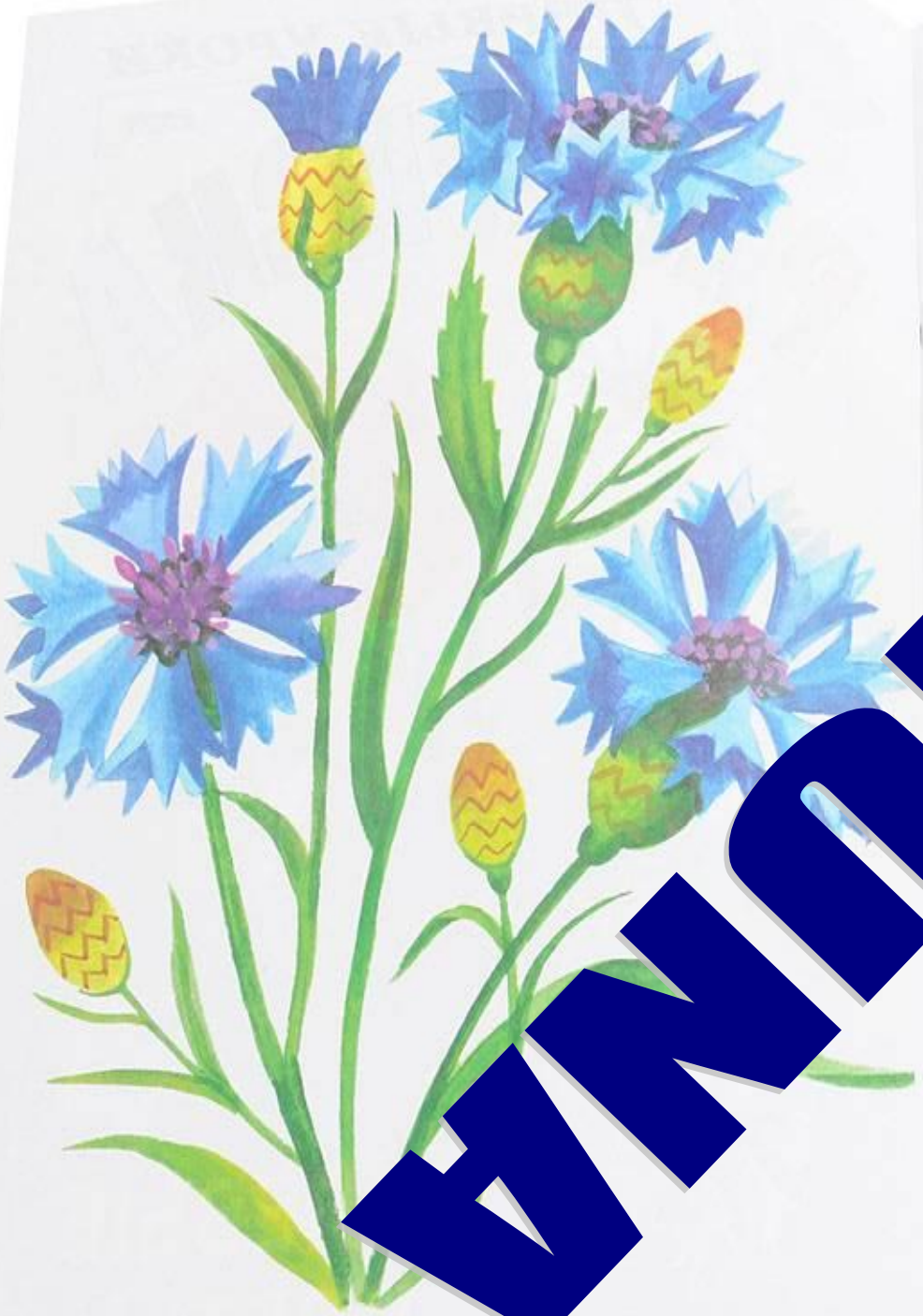

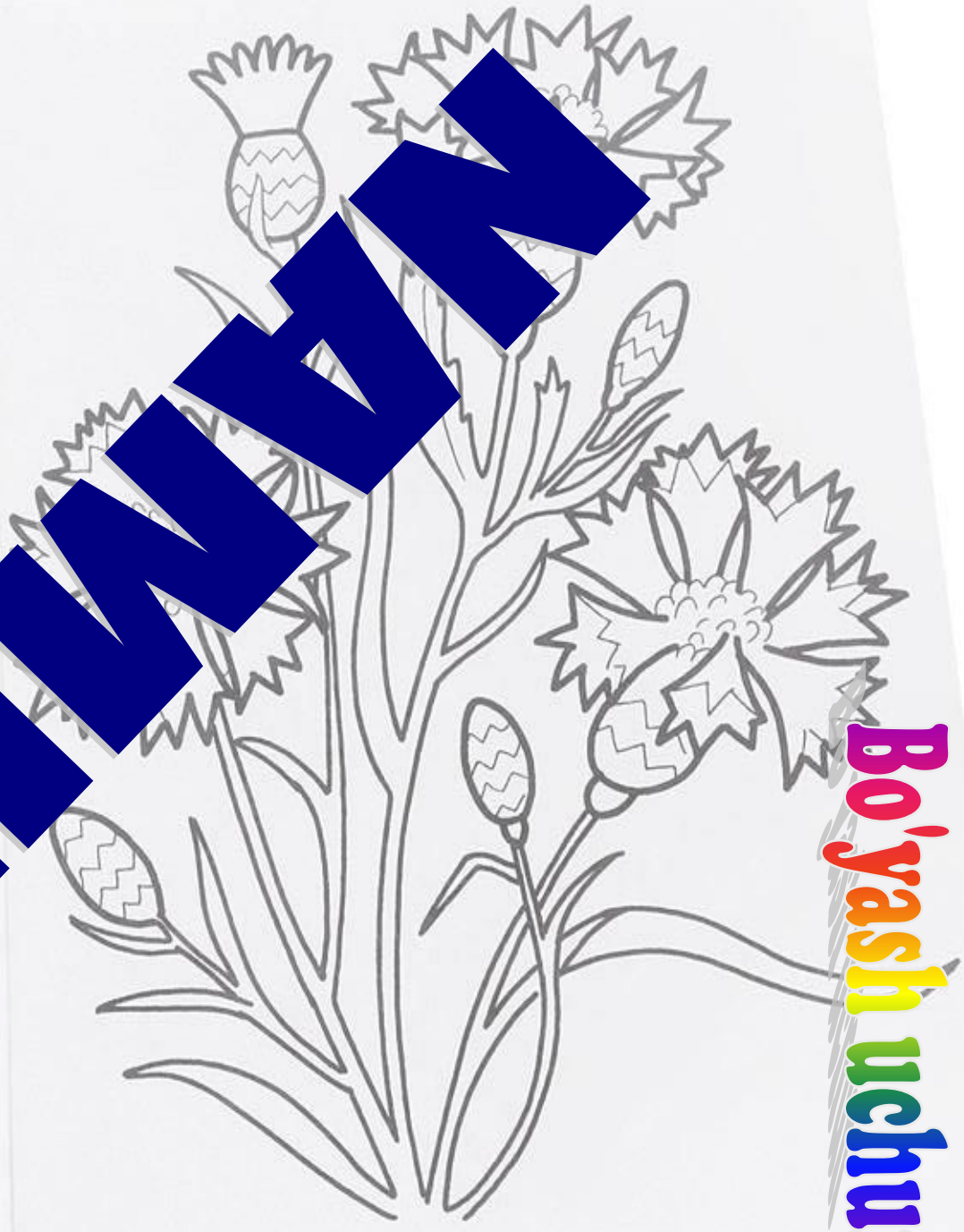

Bo'yash uchun

ИПШИН

Василёк

Bo'yash uchun
NAMUNA

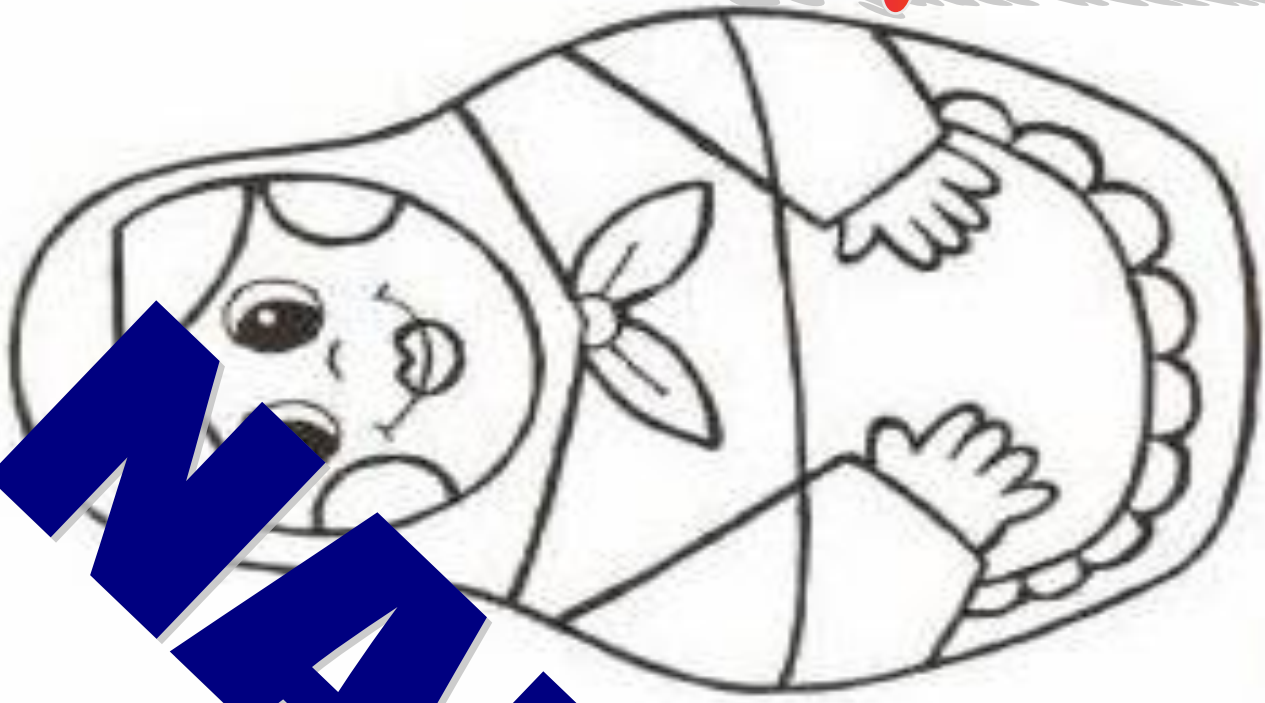

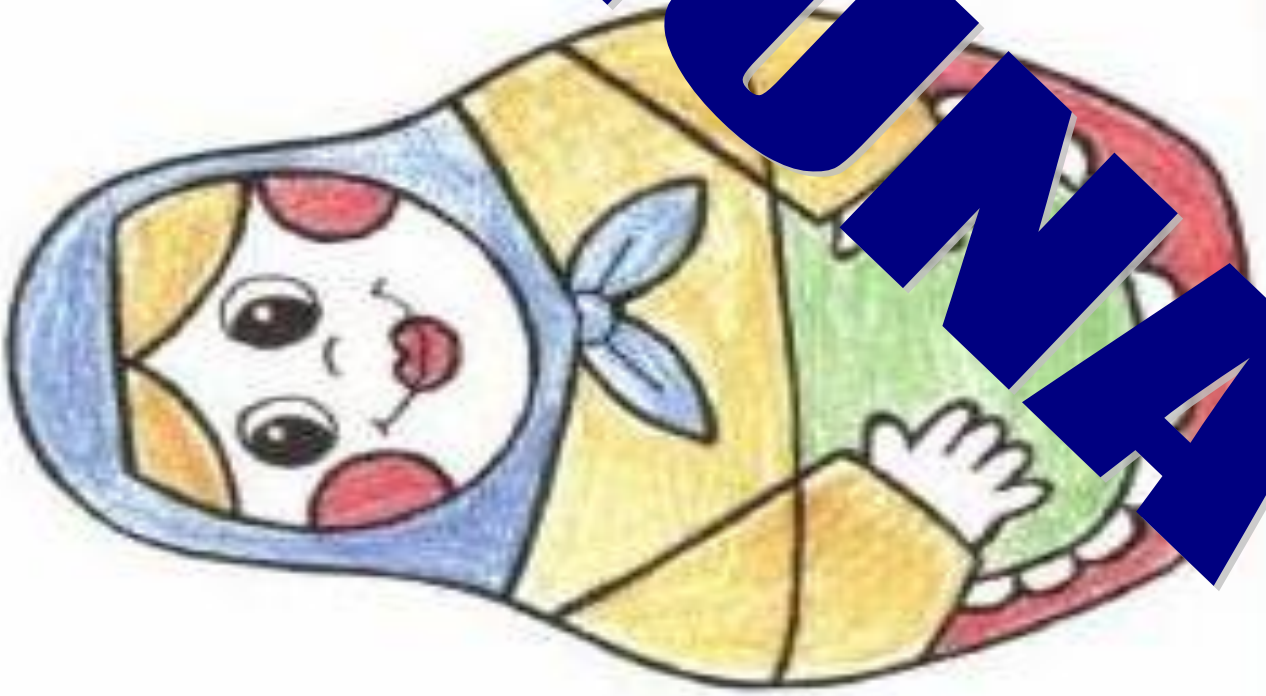

Bo'yash uchun

NAMUNA

Qirqish uchun
NAMUNA

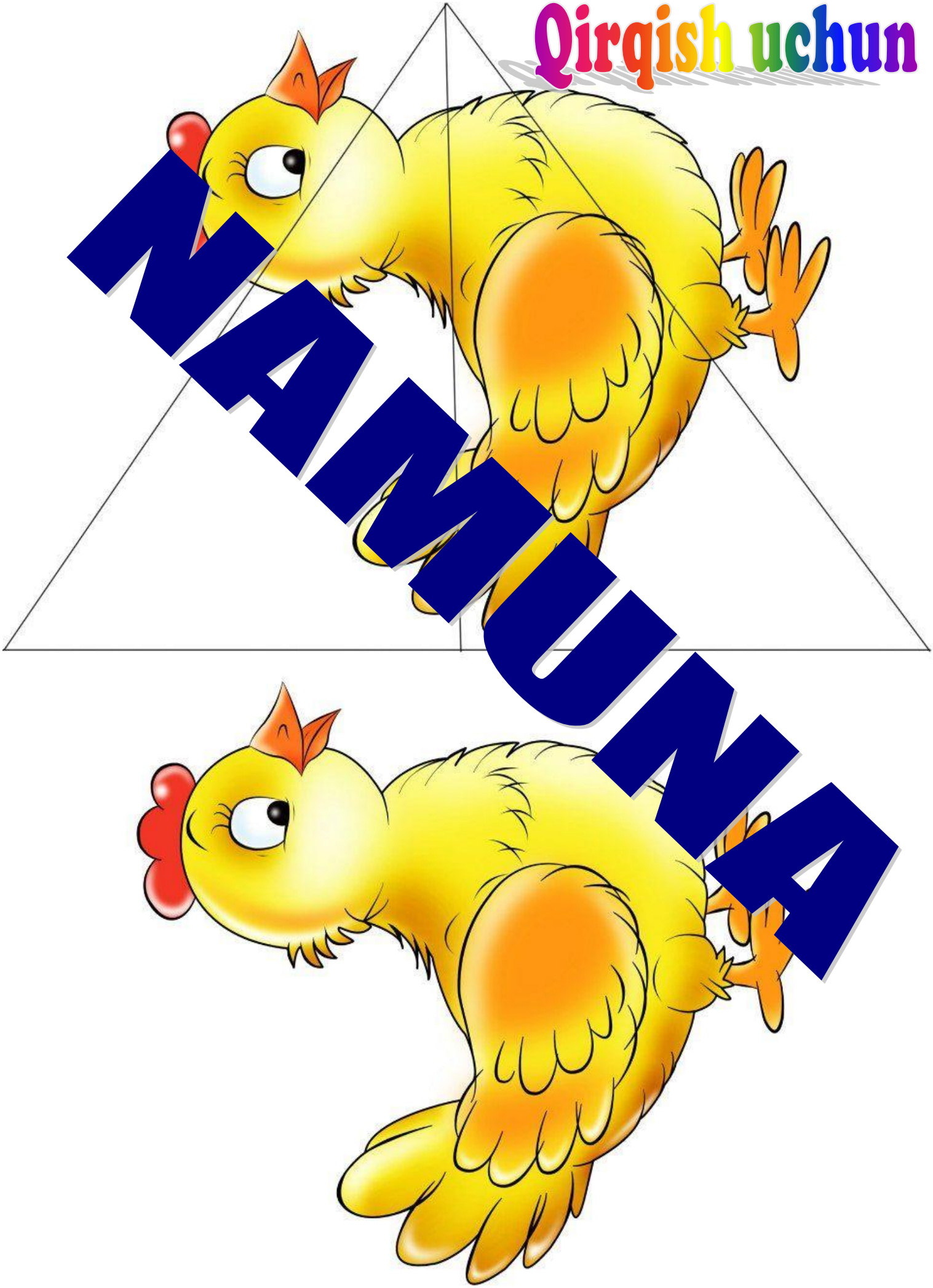

Qirqish uchun

NAMUNA

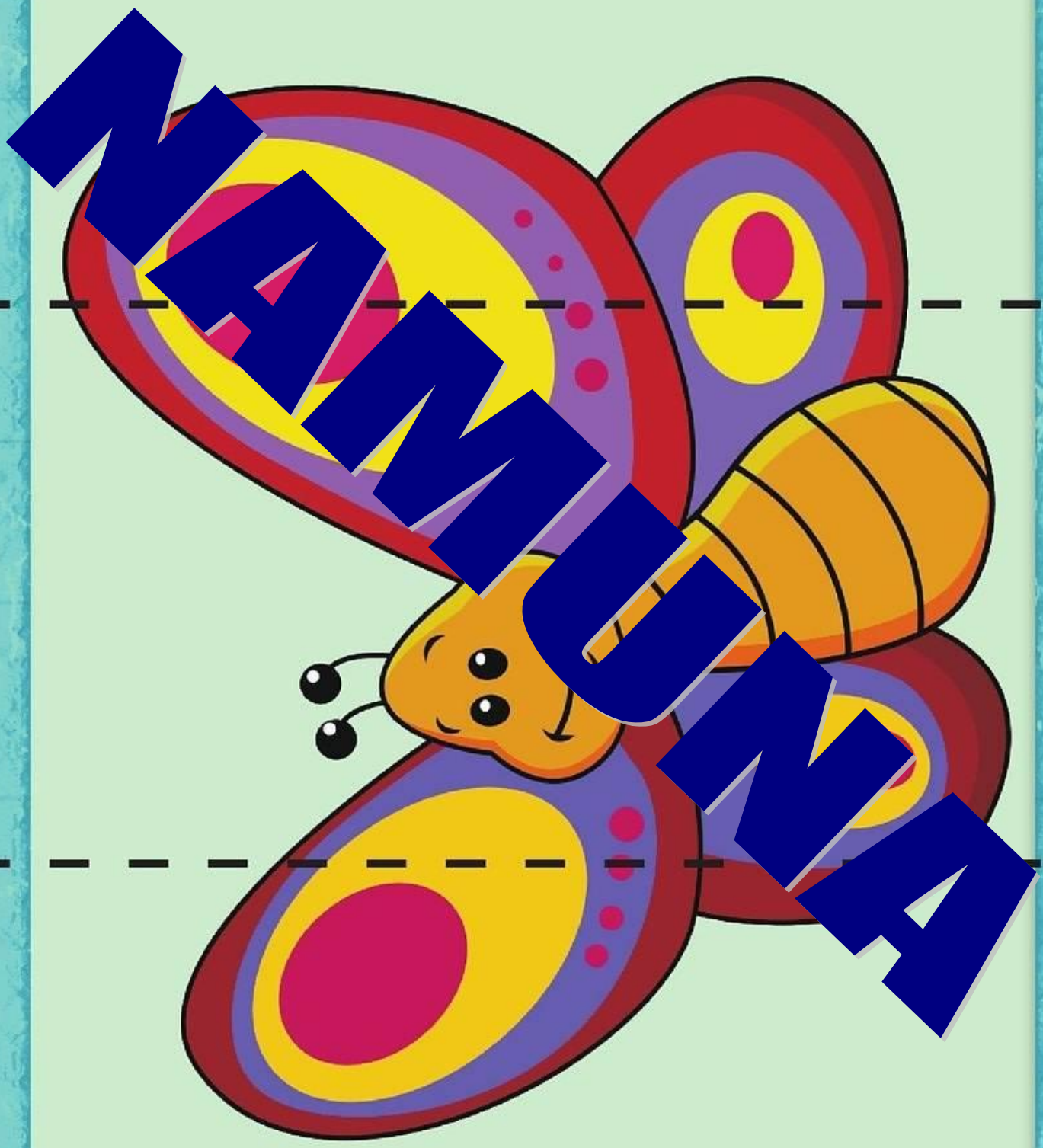

Qirqish uchun

NAMUNA

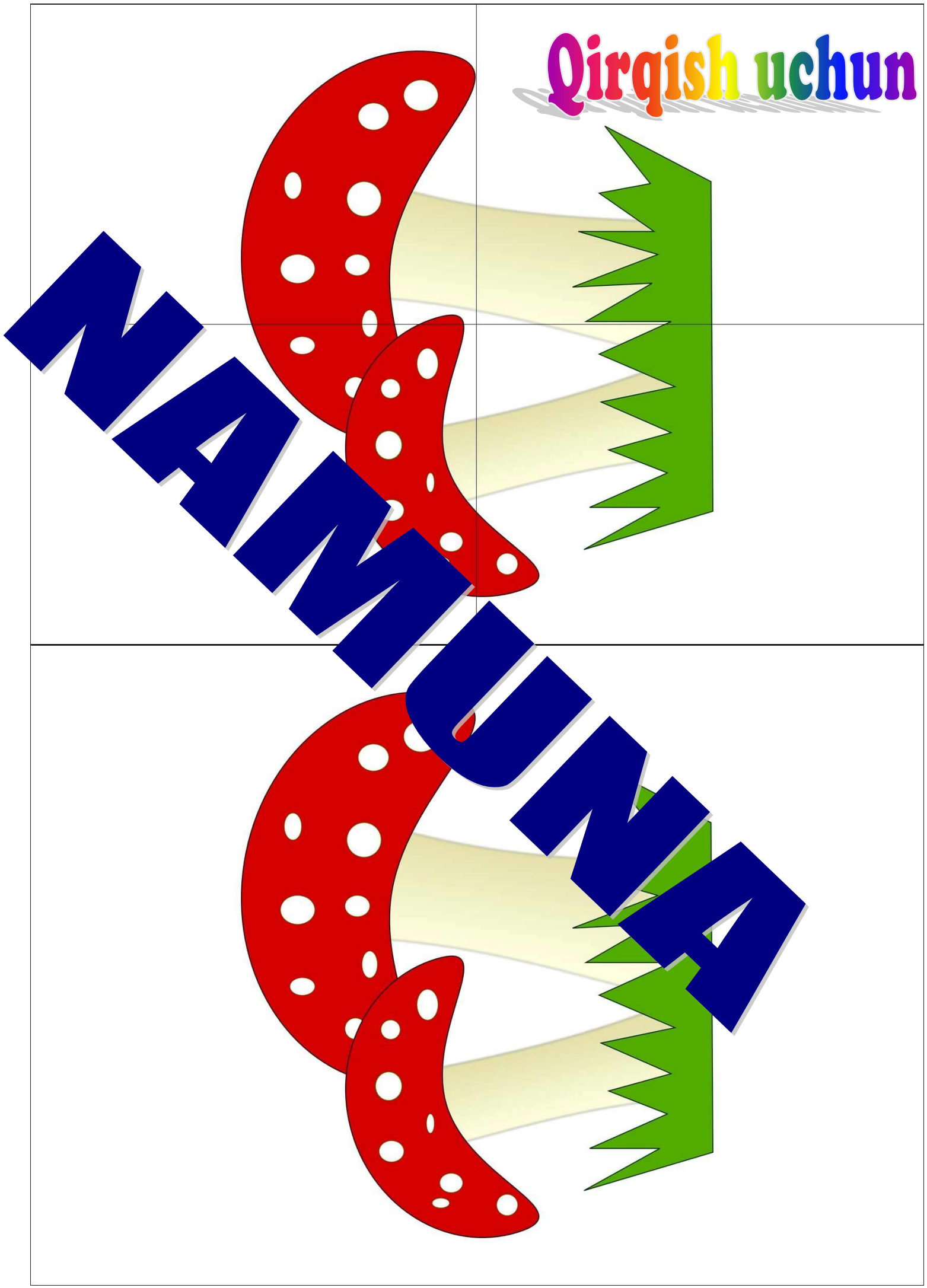

Qirqish uchun

Farqini top

NAMUNA

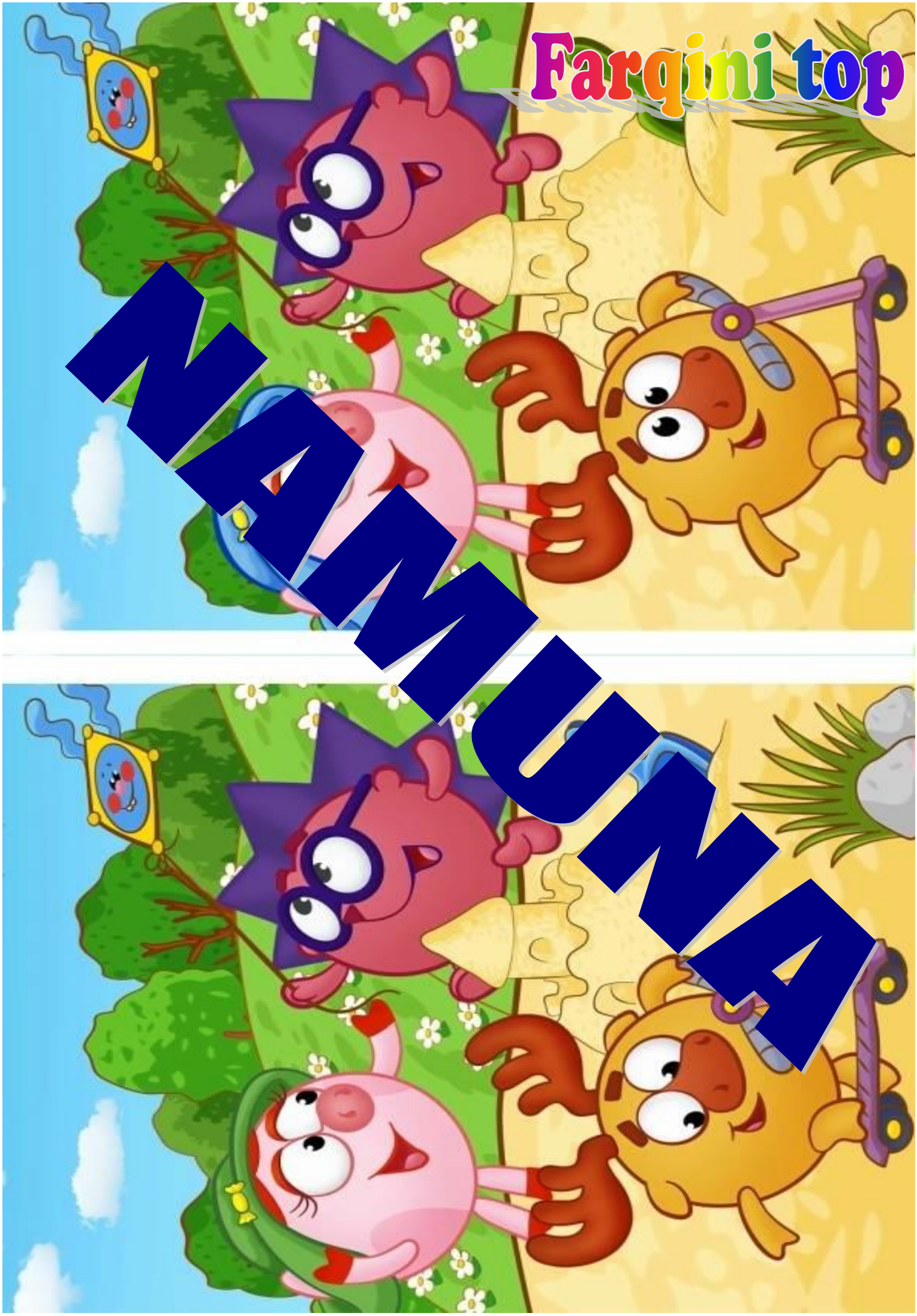
Farqini top
NAMUNA

Farqini top

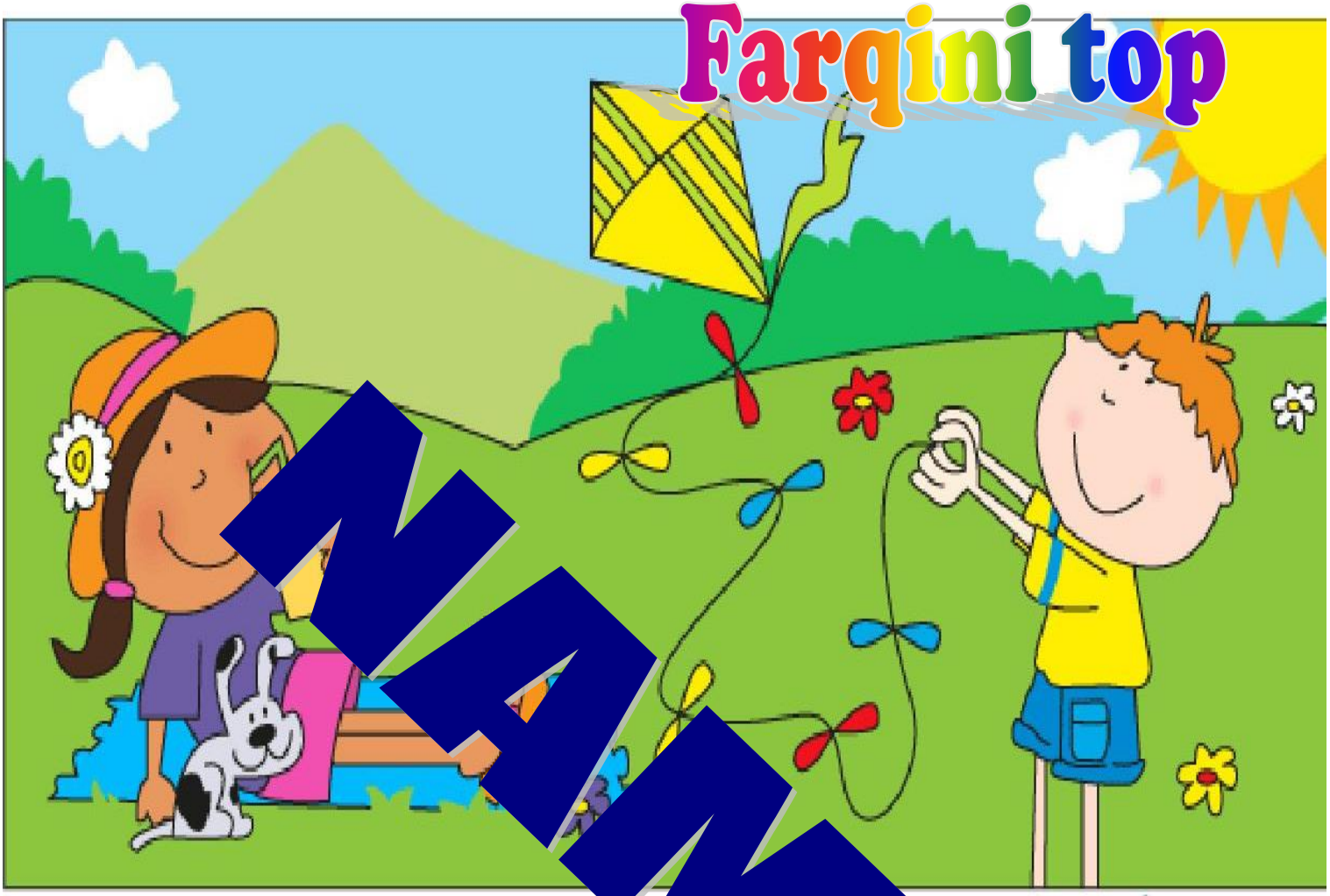

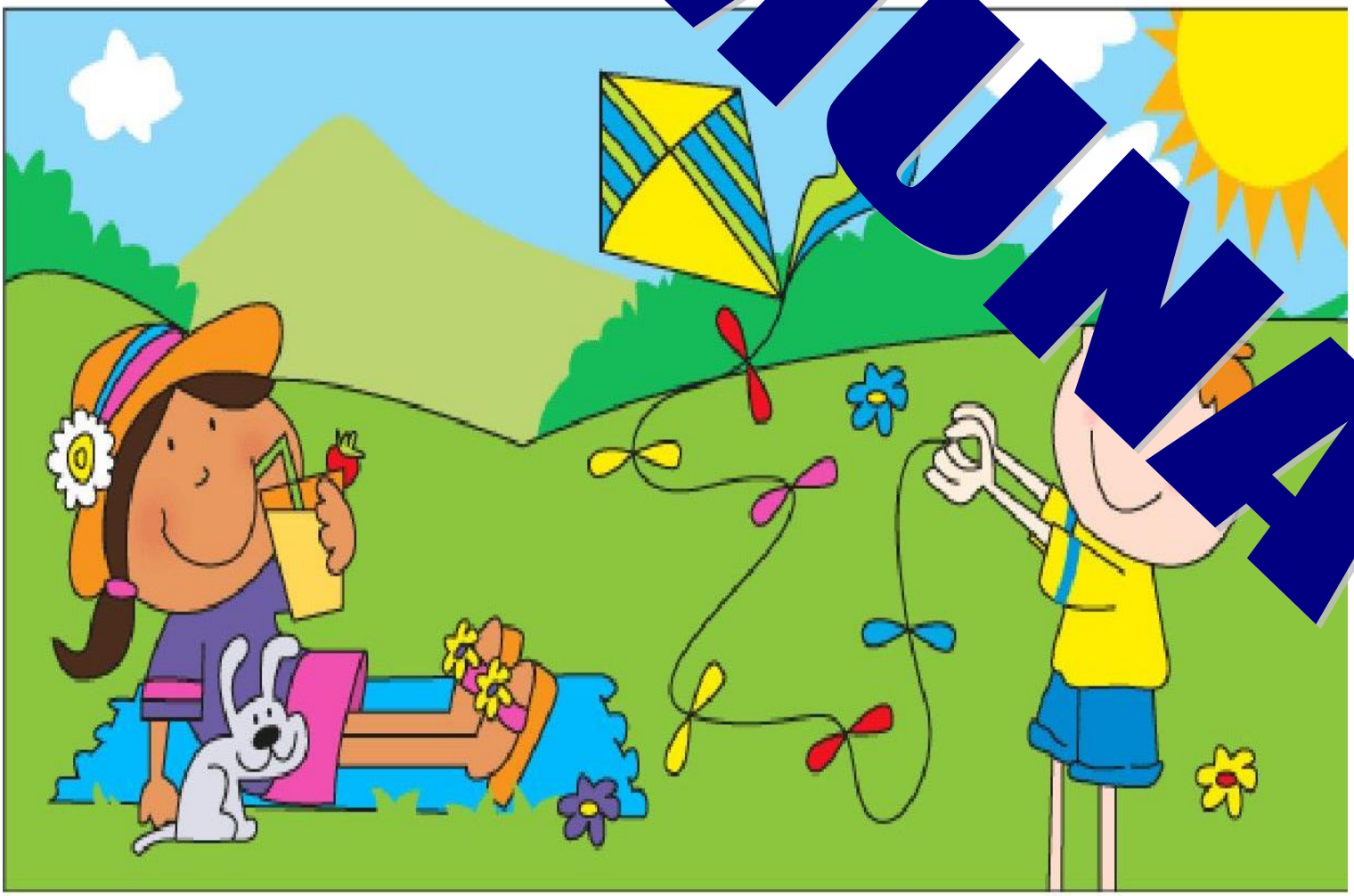

NAMUNA

Найди 10 отличий

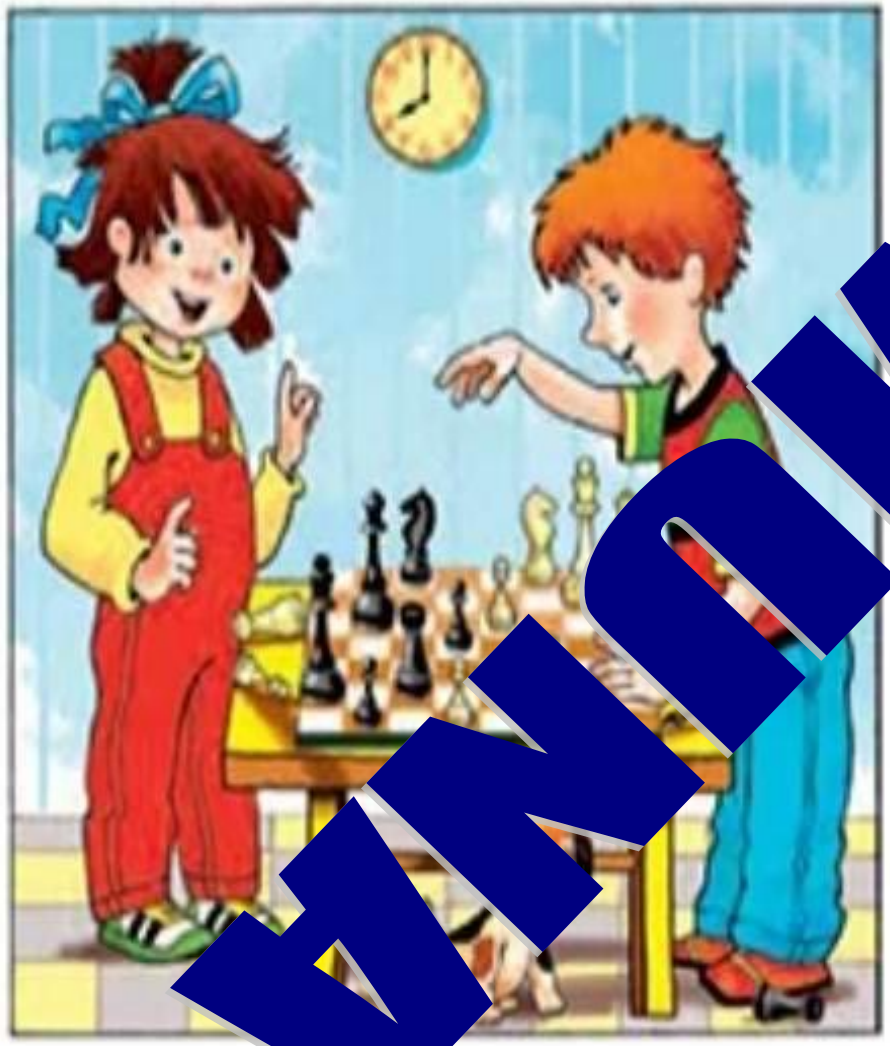

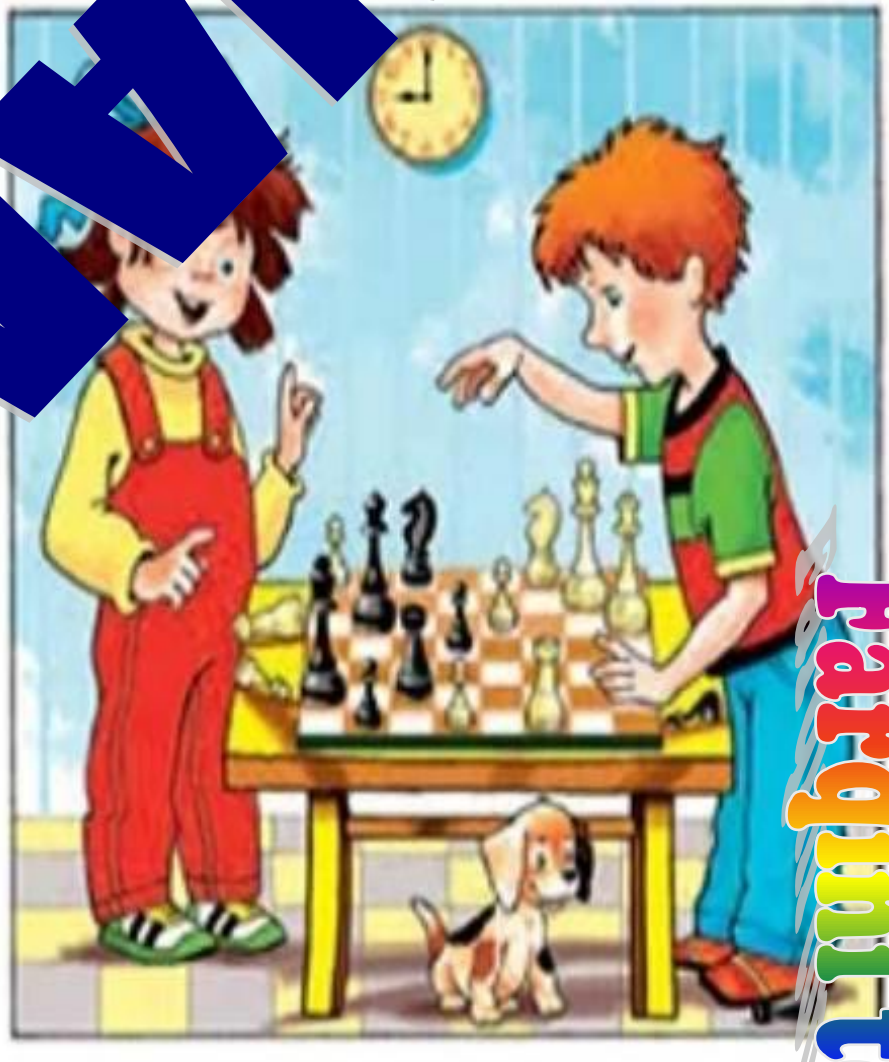

Рис. В. РОДИНА

ИНПИМИН
Fanpiniop

Find the correct shadow.

O'rnini top!

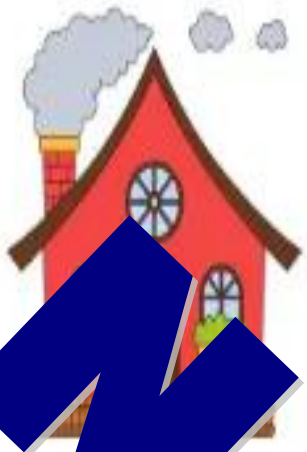

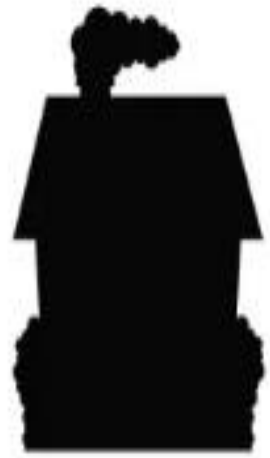

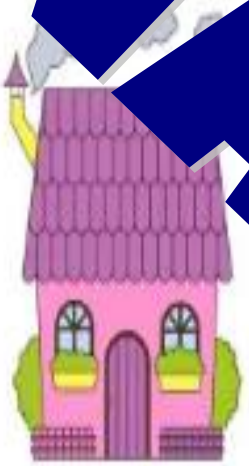

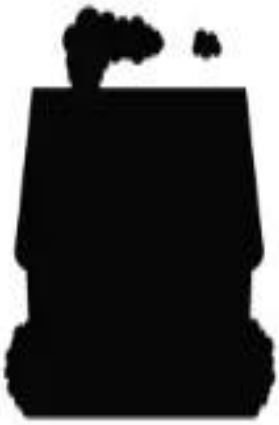

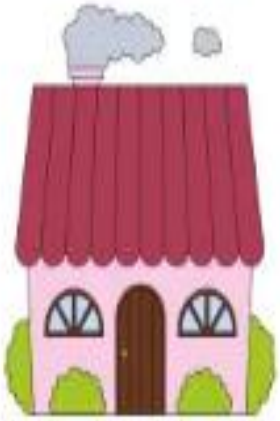

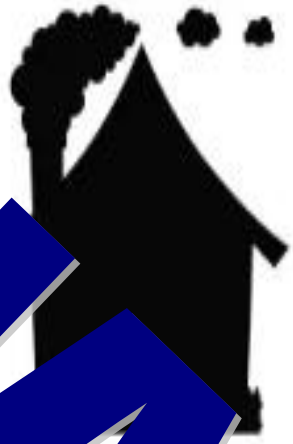

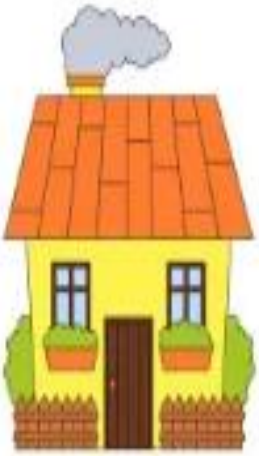

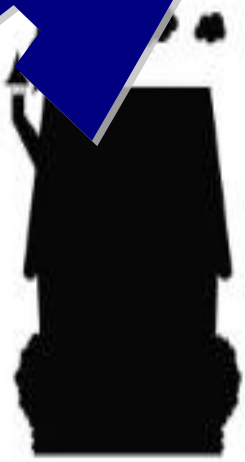

NAMUNA

O'rnini top!

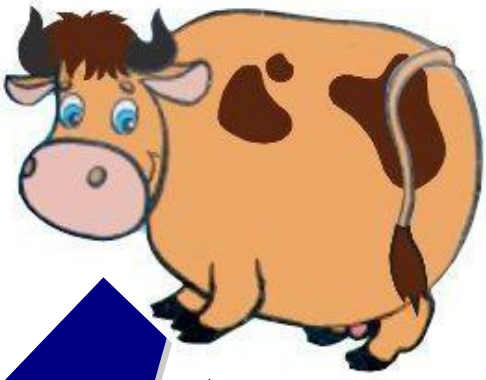

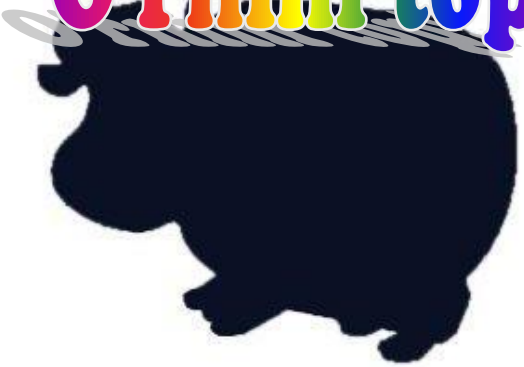

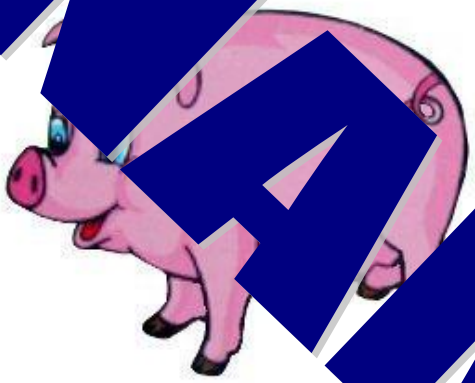

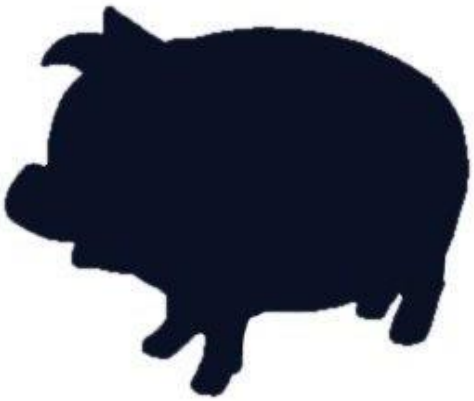

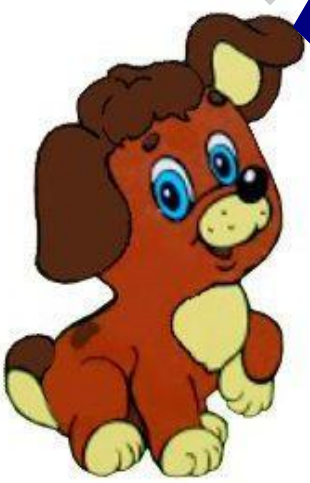

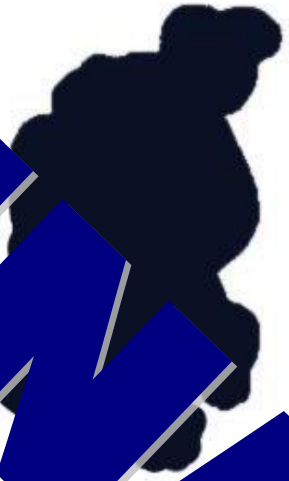

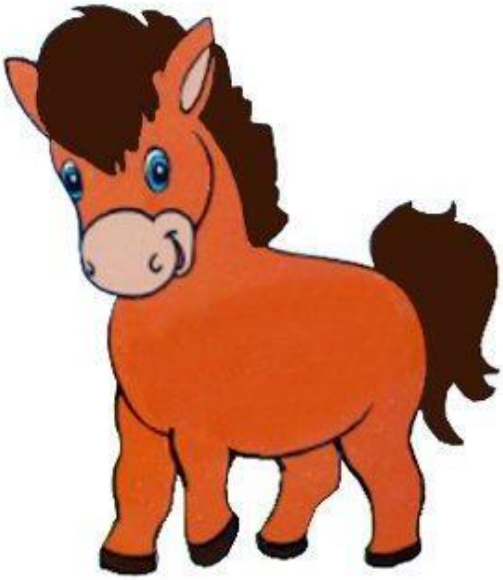

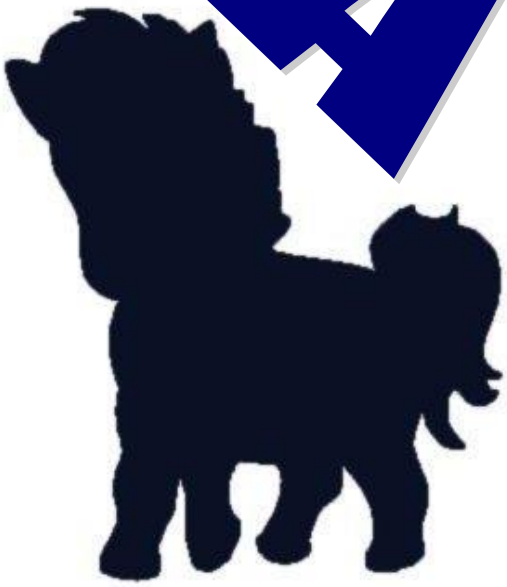

NAMUNA

O'rnini top!

NAMUNA

① 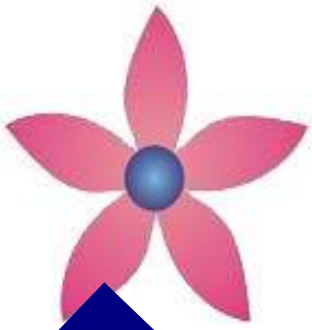

② 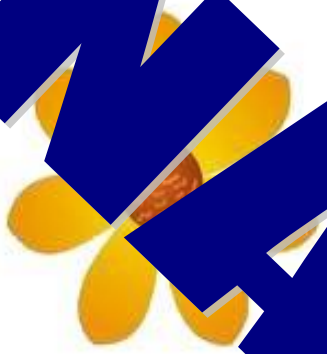

③ 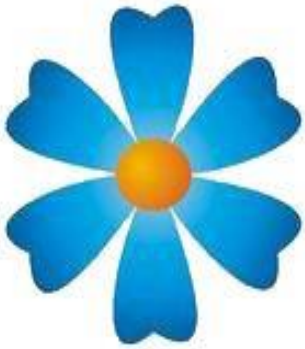

④ 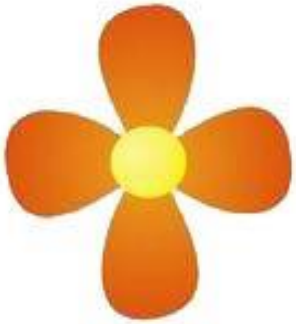

⑤ 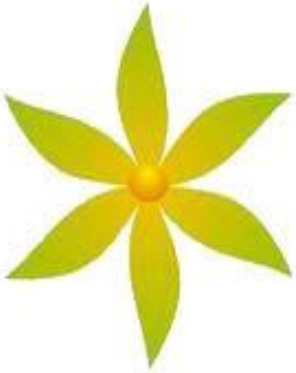

O'rnini top!

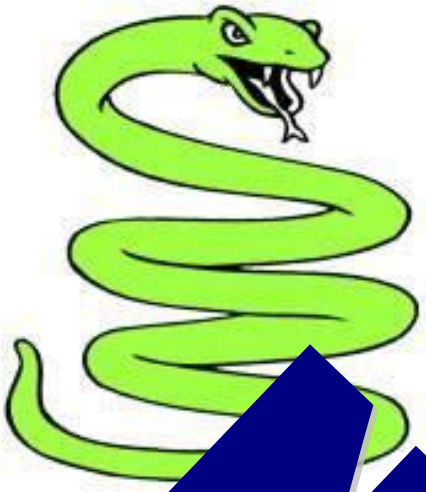

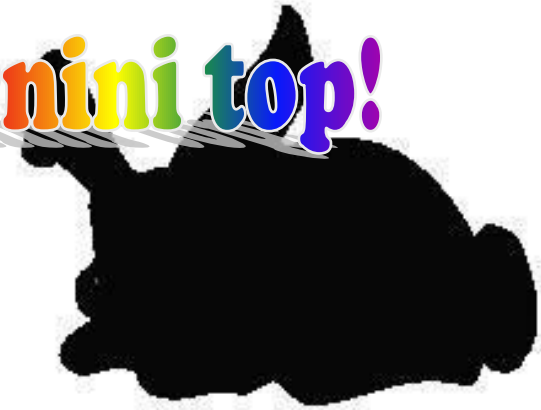

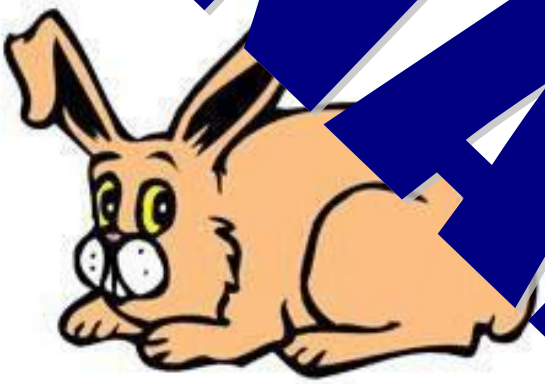

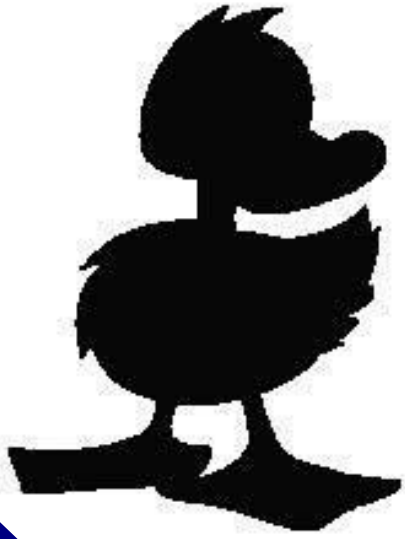

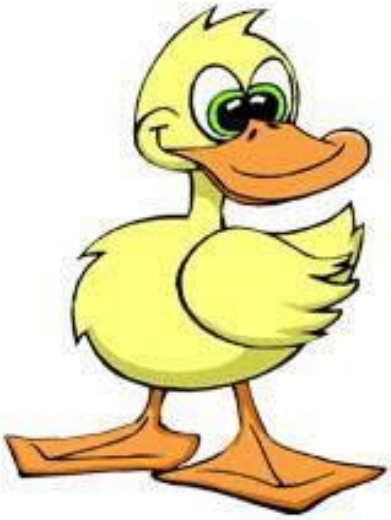

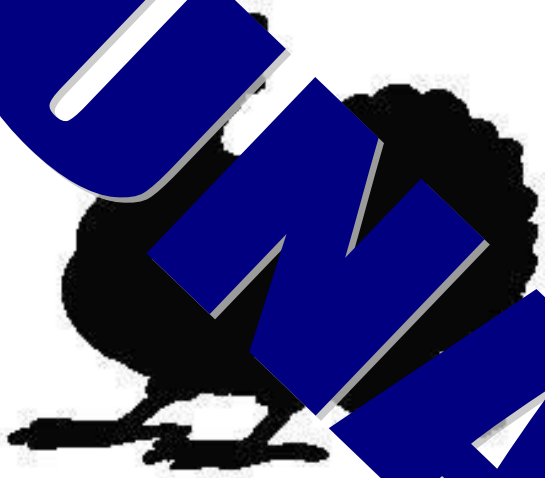

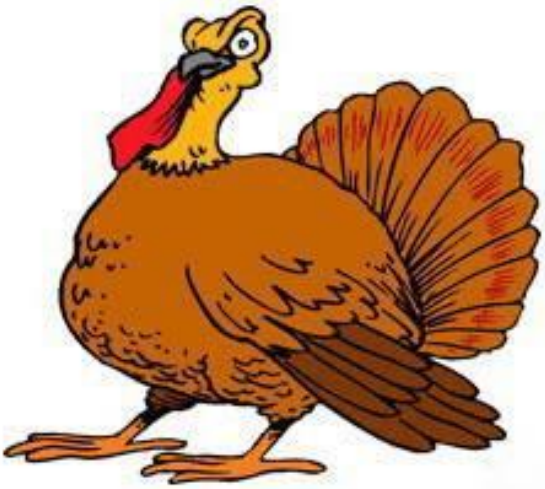

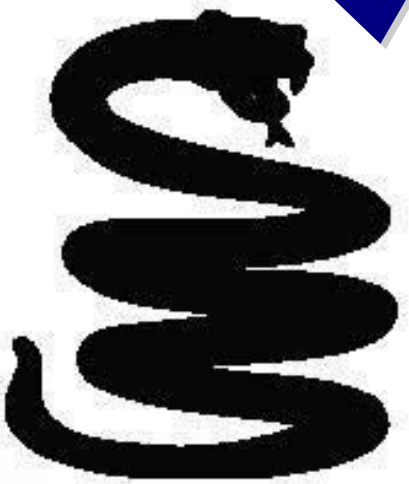

NAMUNA

Applikatsiya

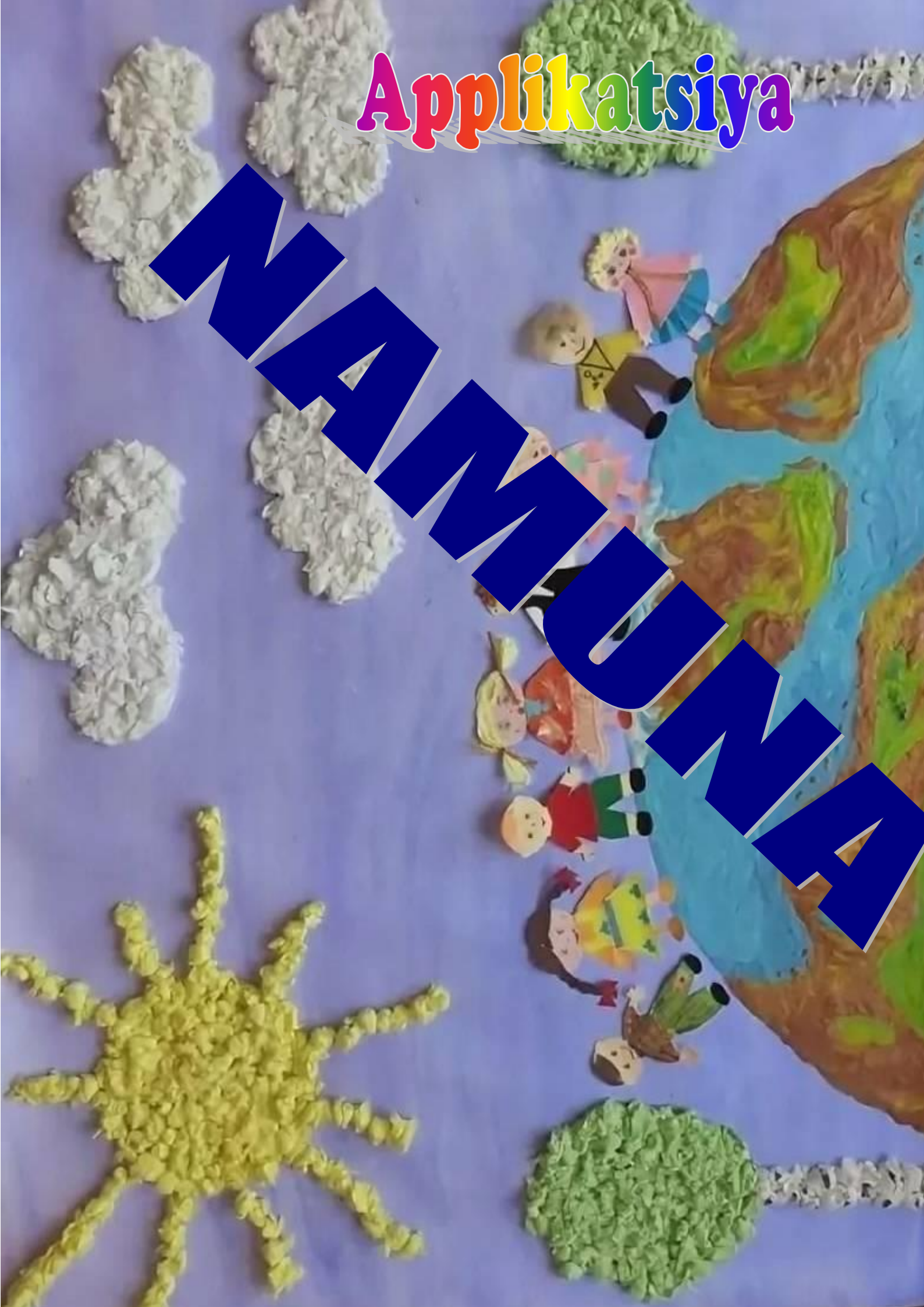

NAMUNA

Applikatsiya

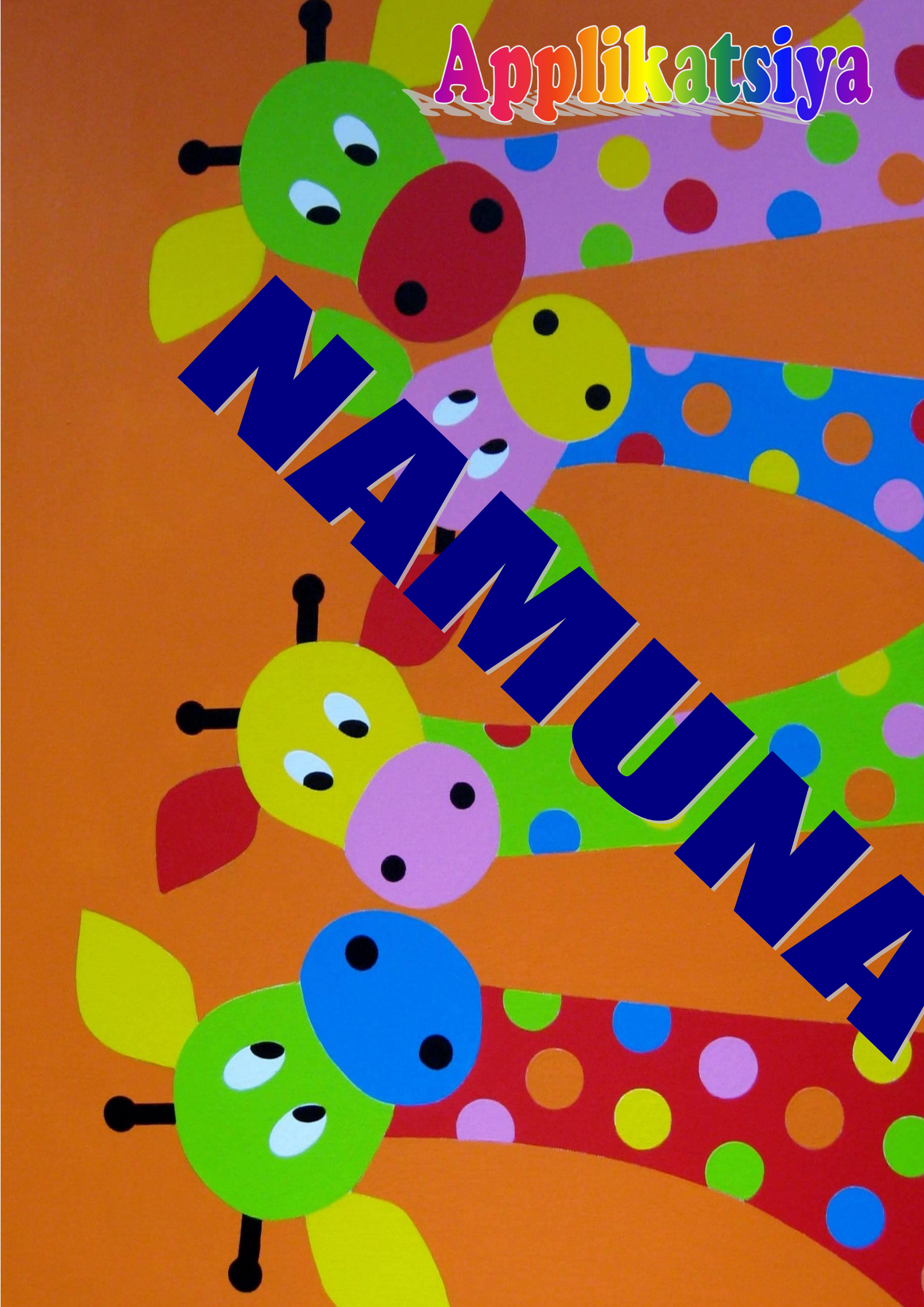

NAMUNA

Applikatsiya

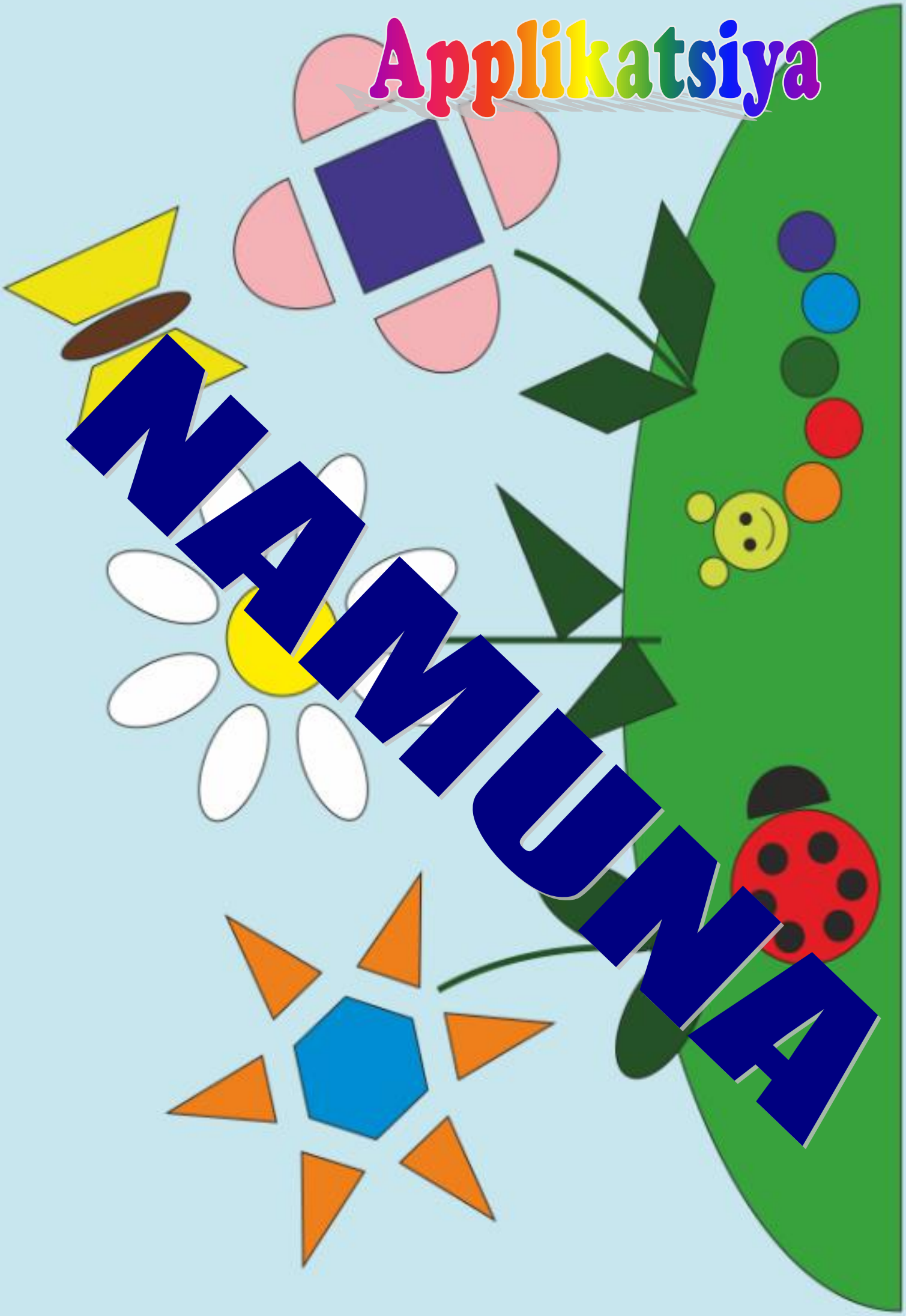

NAMUNA

Applikatsiya

FUN ADDITION

Matematika

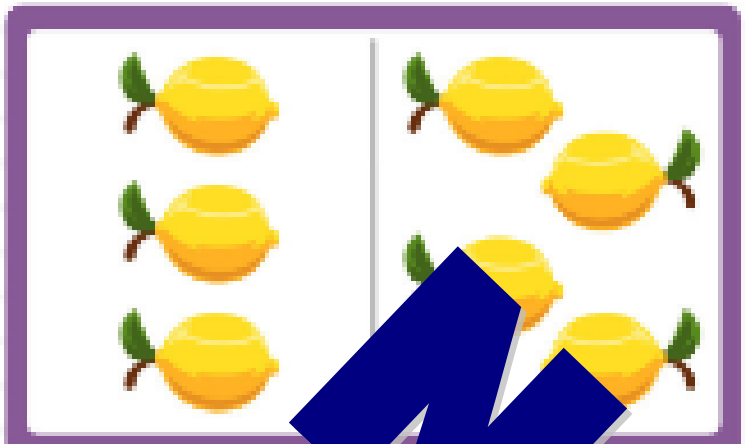

3 + 4 =

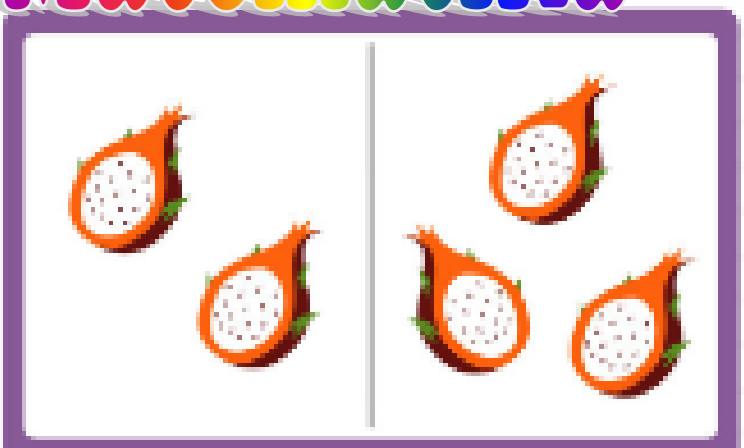

2 + 3 =

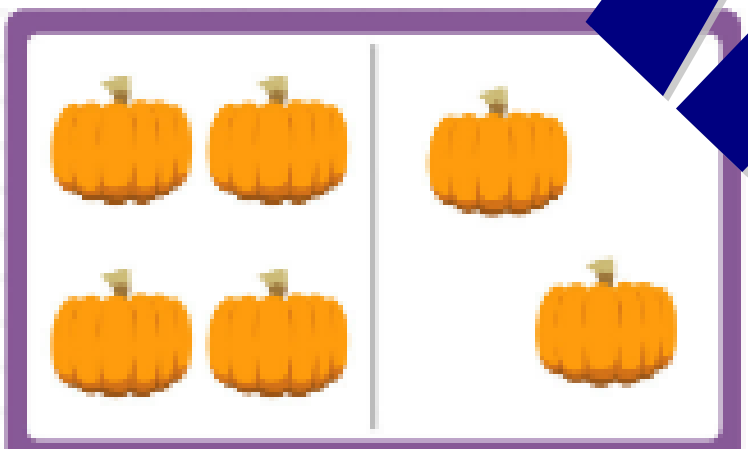

4 + 2 =

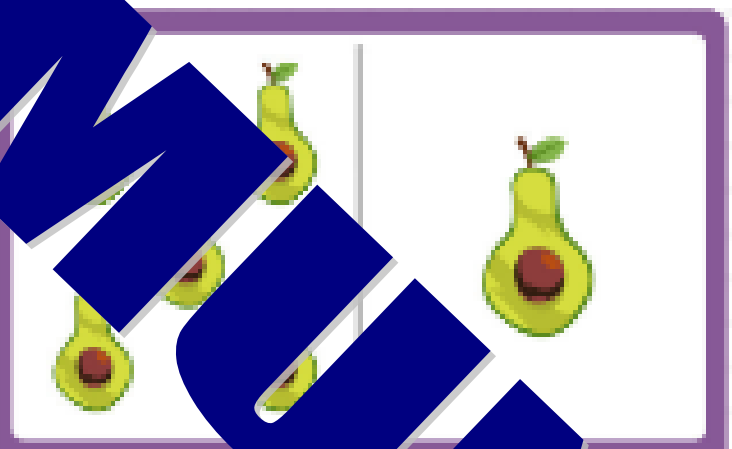

5 + 1 =

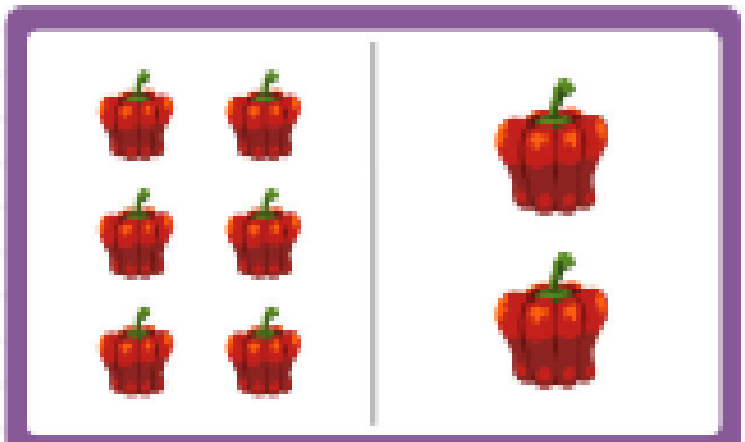

6 + 2 =

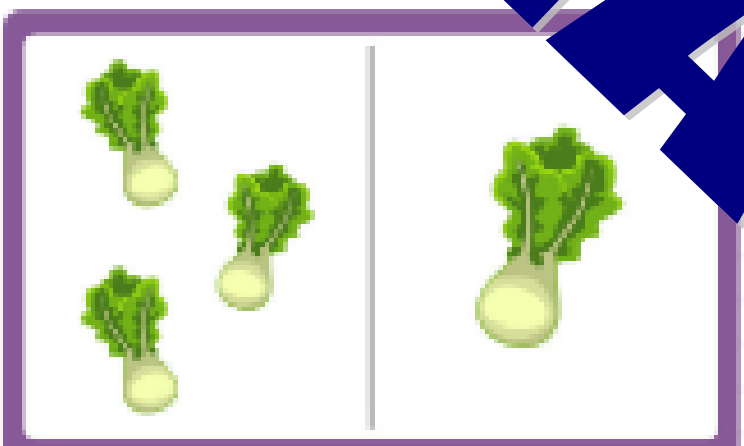

3 + 1 =

NAMUNE

Matematika

HOW MANY?

6 10 3 1

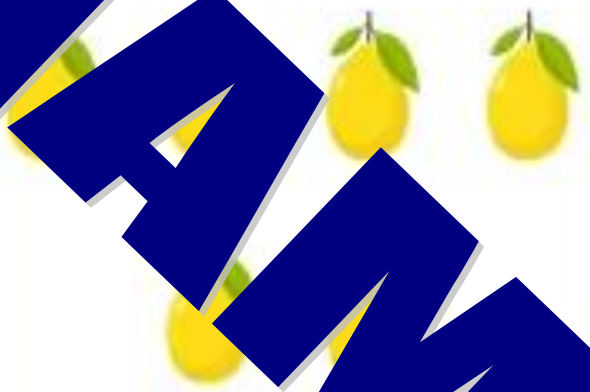

5 2 6 1

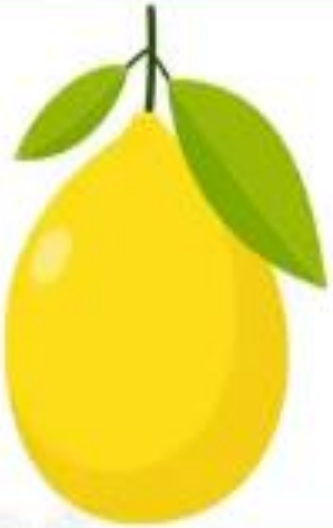

8 11 1 4

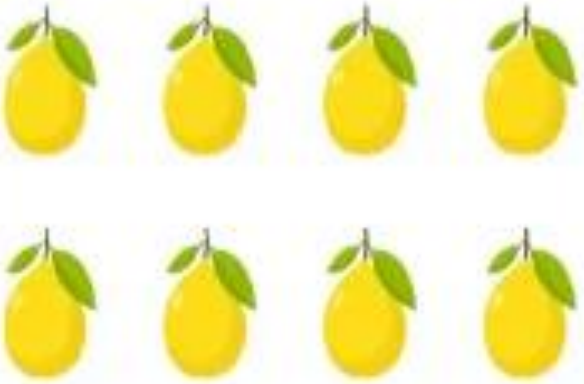

4 8 2 11

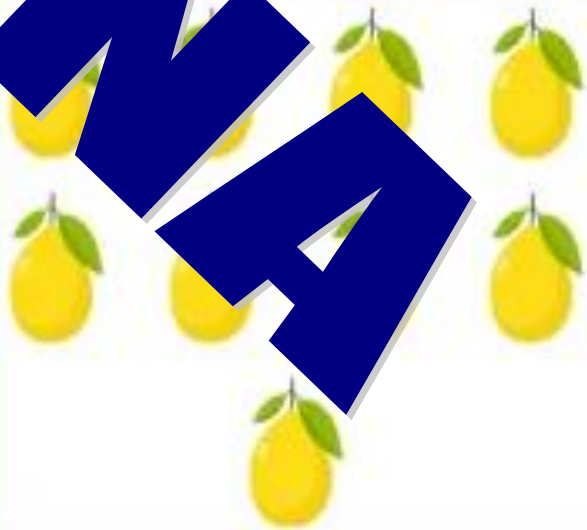

Name: Date:

NAMUNA

Rag'bat kartochkalari

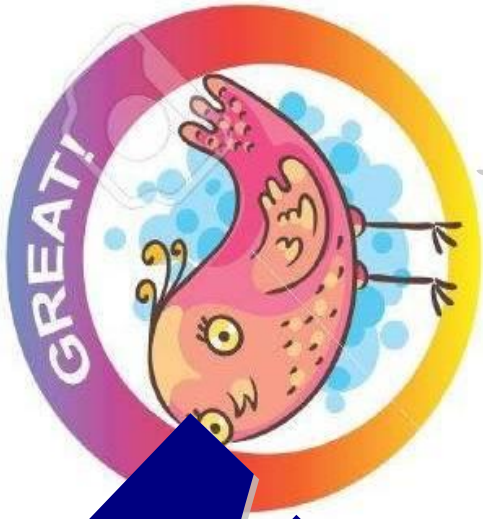

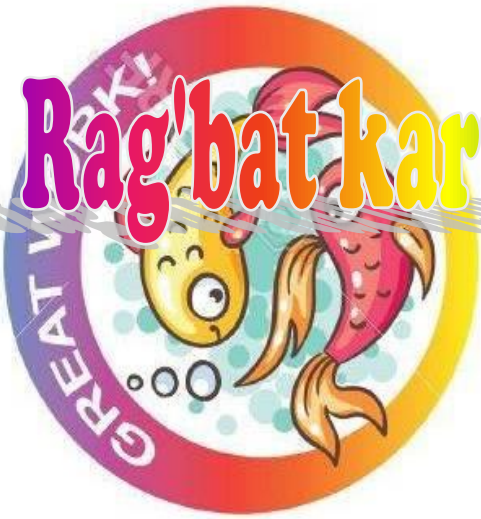

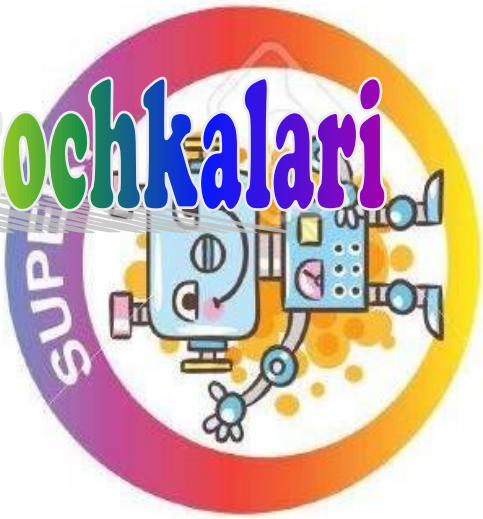

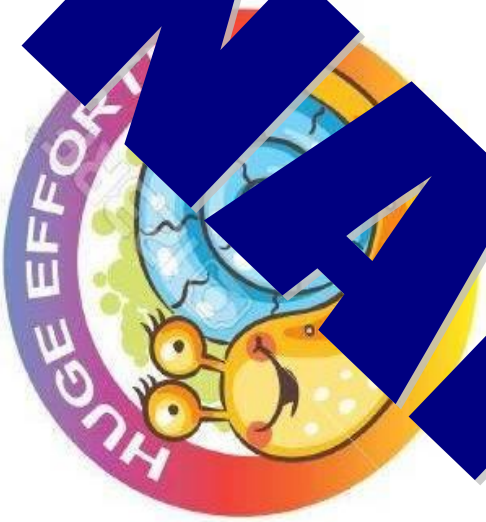

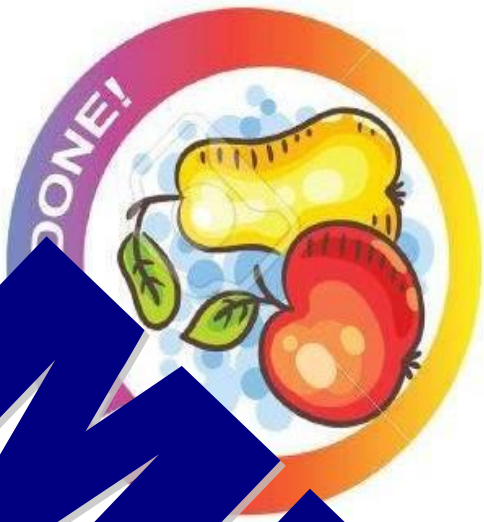

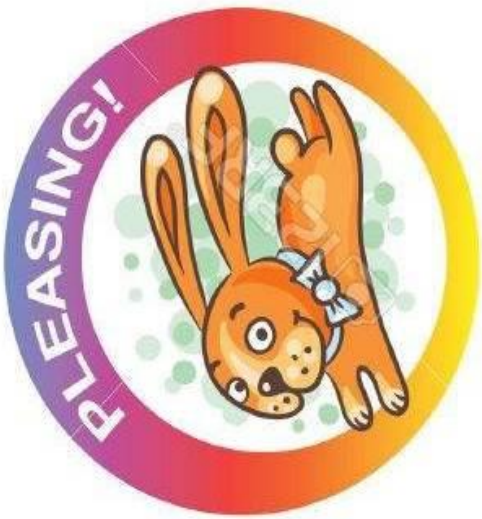

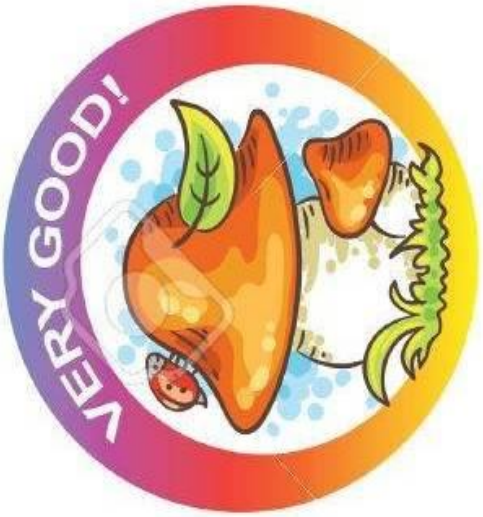

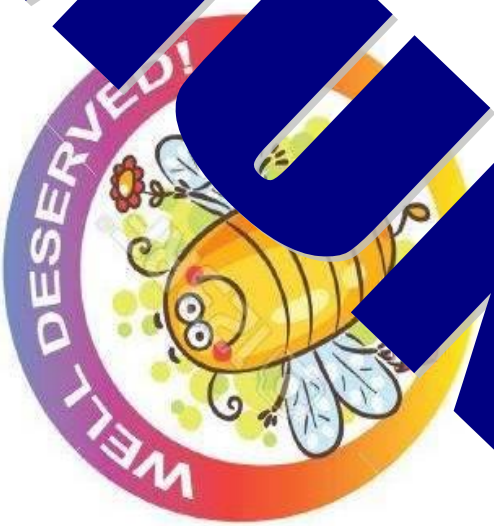

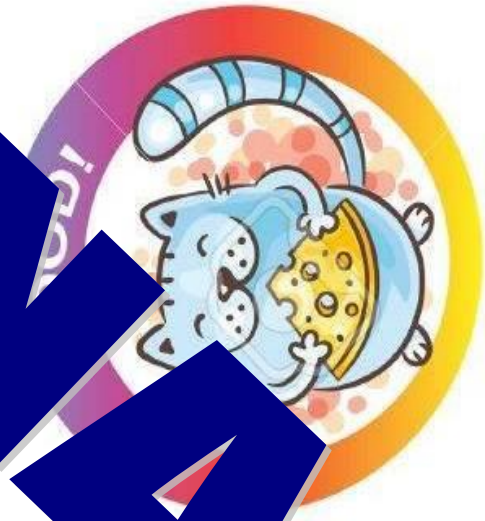

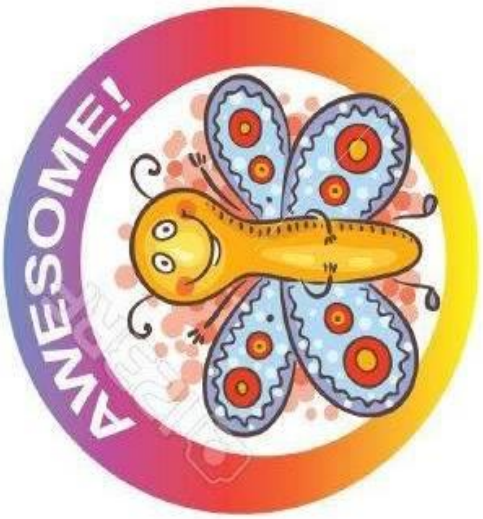

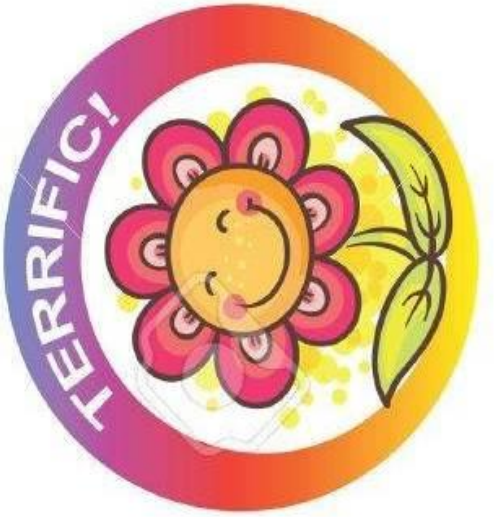

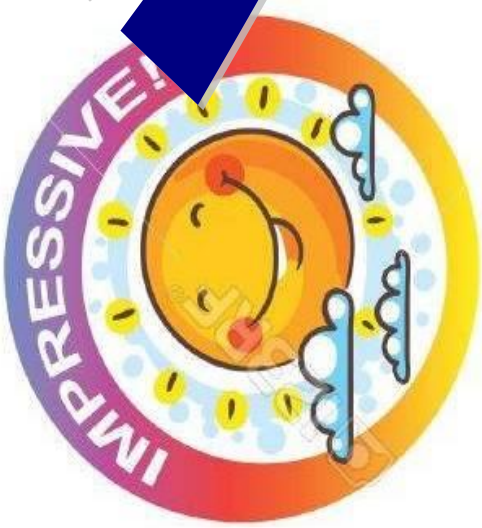

NAMUNA