veb-saytimiz: Zokirjon.com

Zokirjon.com veb-sayti orqali o‘zingiz uchun kerakli ma’lumotlarni yuklab oling.

+99890-530-88-18 nomerga telegramdan yozishingiz yoki jek456 izlab telegramga yozishingiz so‘raladi.

Telegramda murojaatingizga o‘z vaqtida javob beriladi.

Hujjat word variant dos. formatda beriladi.

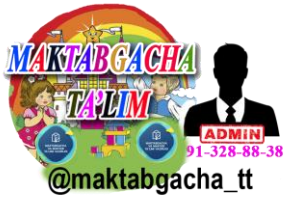

Majburiy bepul bir yillik tayyorlov guruh iyul oyi 3-hafta ko‘rgazmani to‘liq holda olish uchun telegramdan yozing.

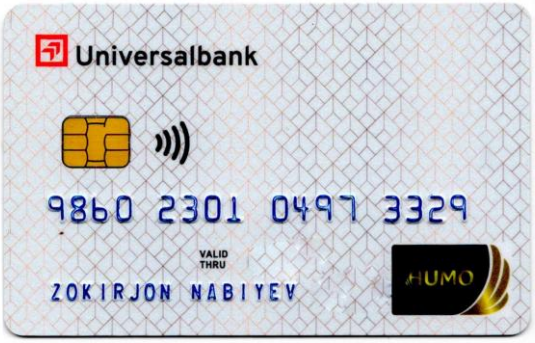

Telegram kanalimiz:

@maktabgacha_tt

Narxi: 5000

To‘lov uchun: HUMO 9860230104973329

Plastik egasi Nabiyev Zokirjon

DIQQAT!!!

Bu hujjatni hech kimga tarqatmaslik sharti bilan olishingiz mumkin.
Sizga bu OMONAT qilib beriladi.
To‘liq holda olganingizdan so‘ng:
Faqat o‘zingiz uchun foydalaning.
Hech kimga bermang hattoki eng yaqin insoningizga ham.
Internet veb-saytlarga joylamang.
Telegram orqali kanal va gruppalarga tarqatmang.
OMONATGA HIYONAT

QILMANG.

MAKTABGACHA VA MAKTAB TA'LIMI VAZIRLIGI

Mayul

OY MAVZUSI:

Quyosh, havo va suv-bizning eng yaxshi do'stlarimiz!

Majburiy bepul bir yillik tayyorlov guruhi

3-HAFTA

Havo

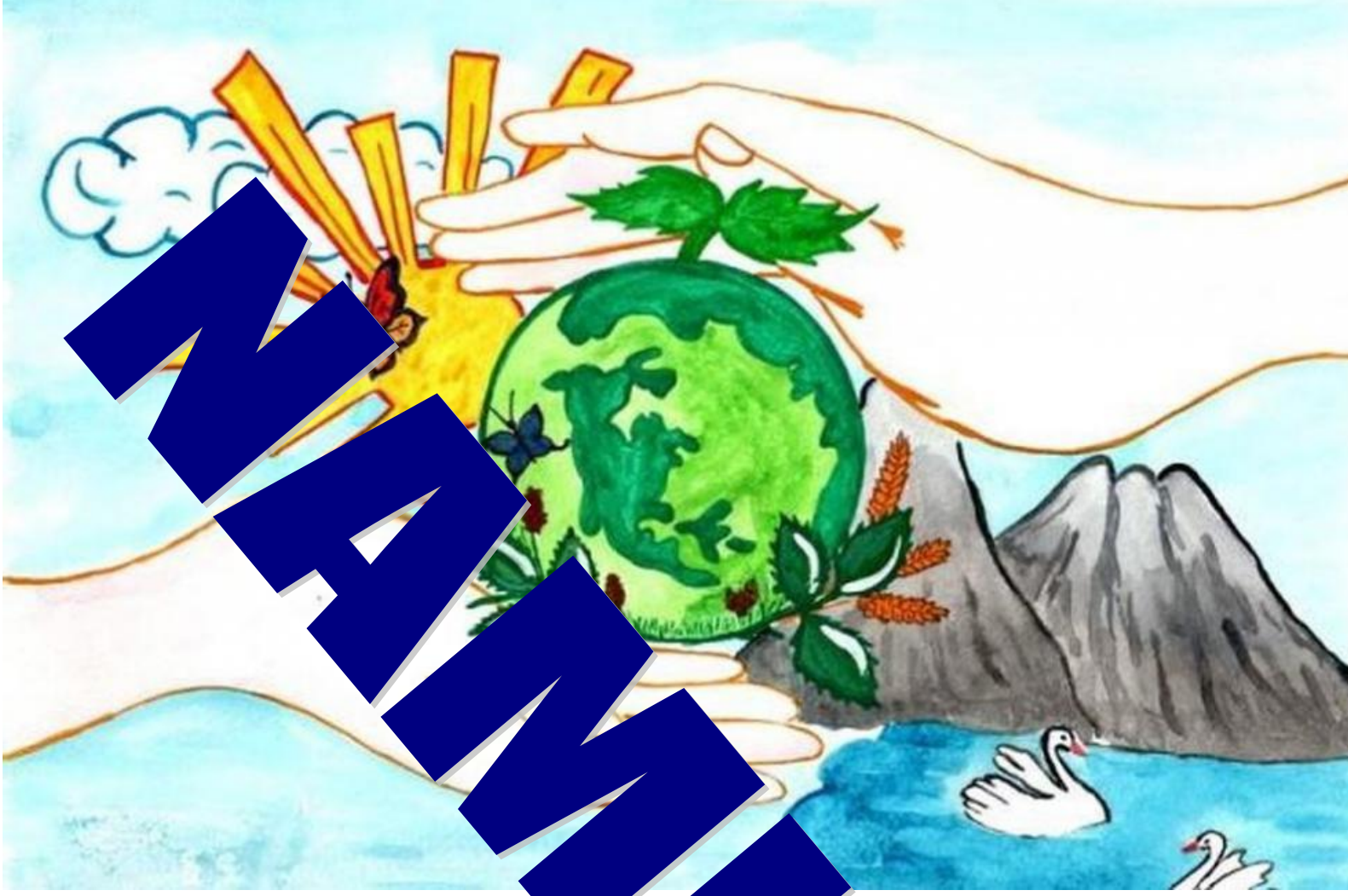

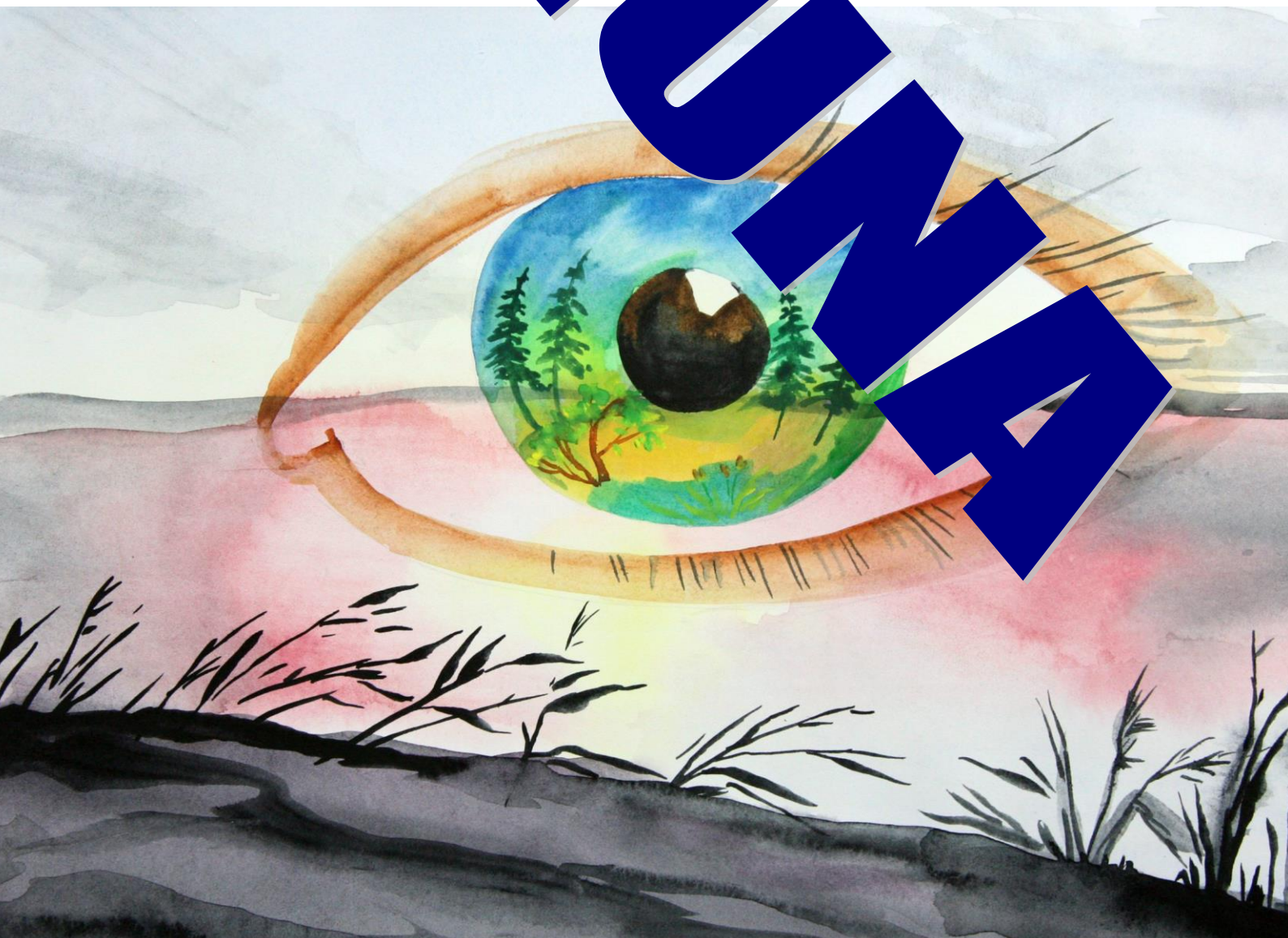

NAMUNA

NAMUNA

NAMUNA

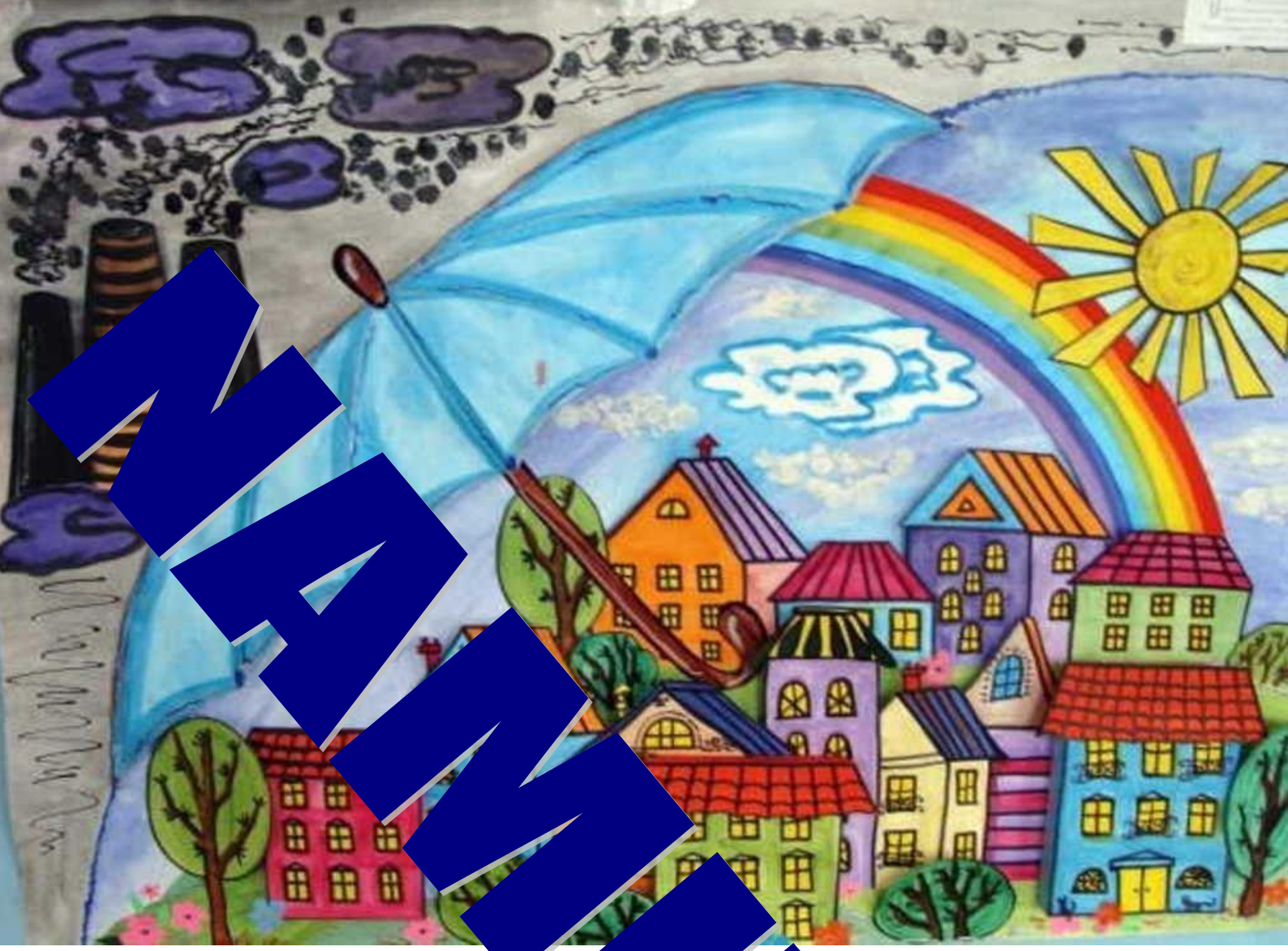

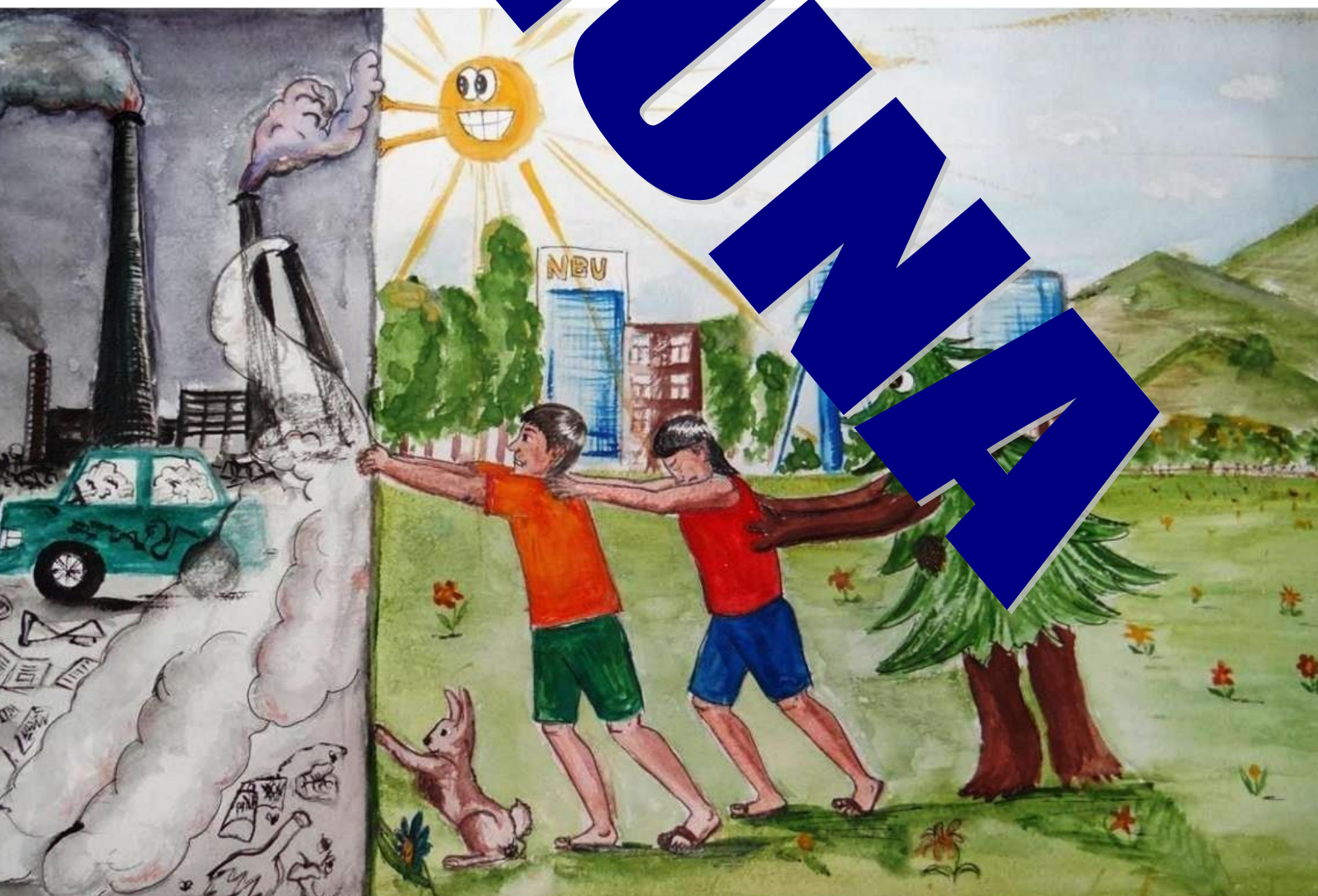

NAMMUNA

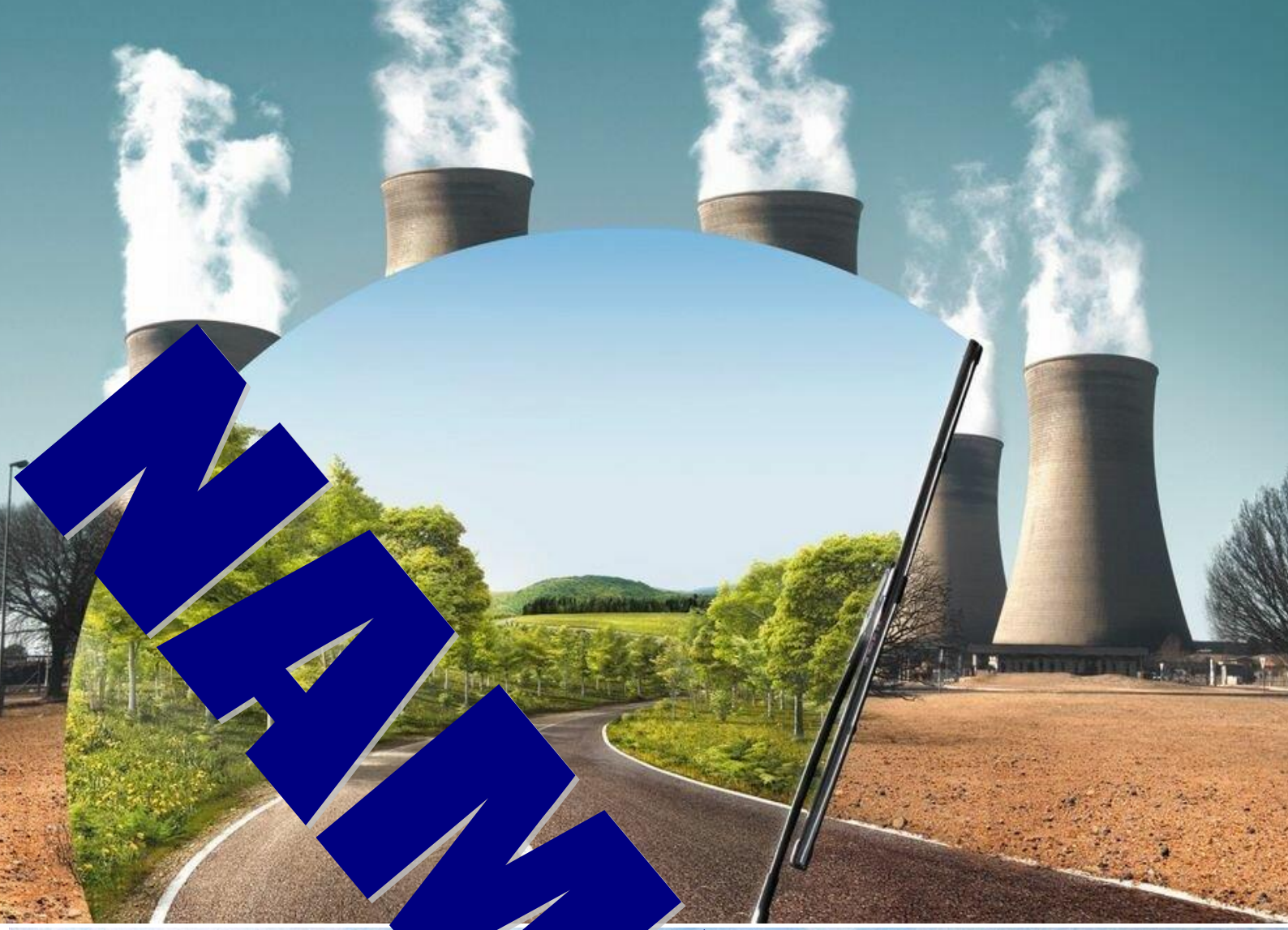

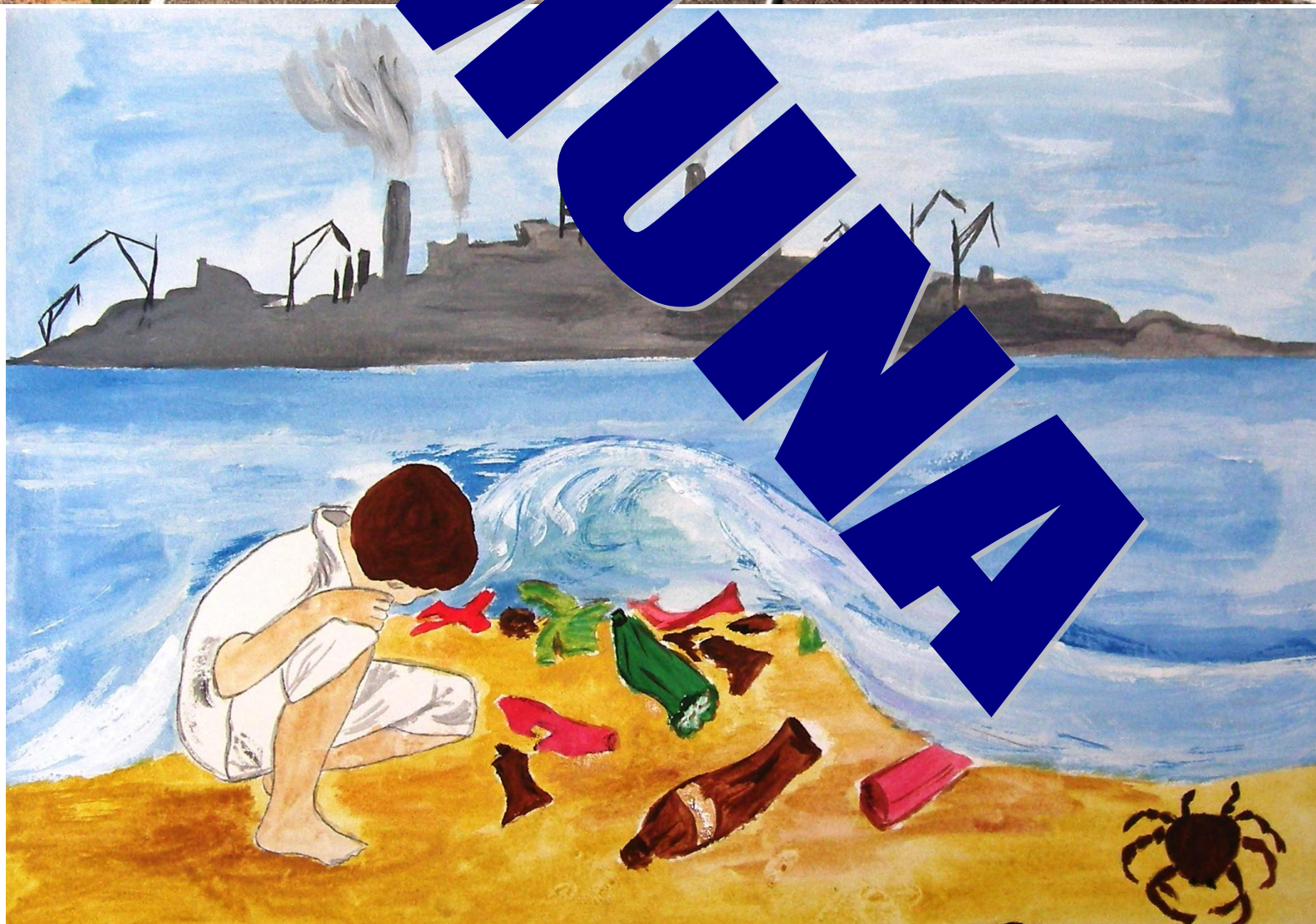

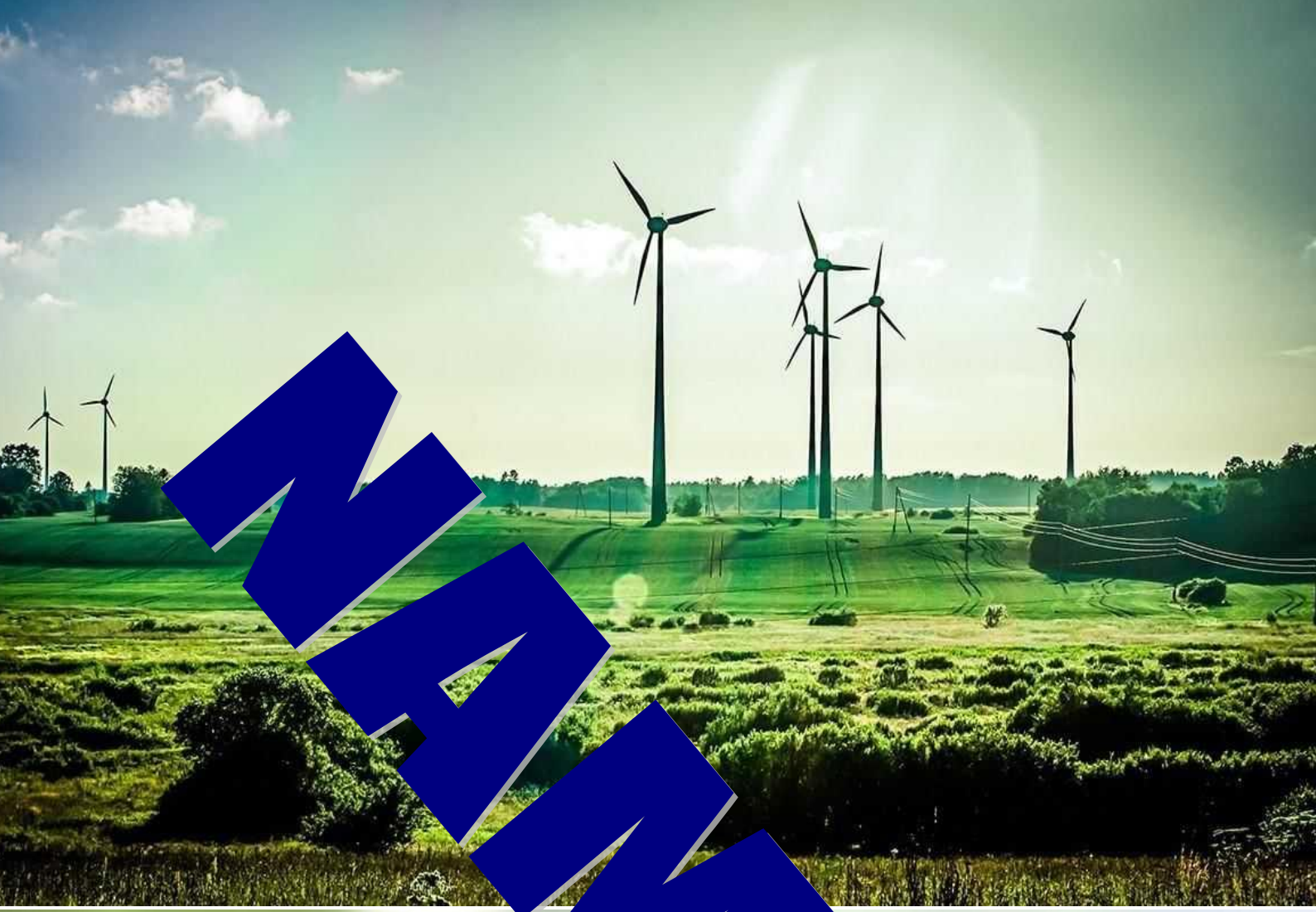

NAMUNA

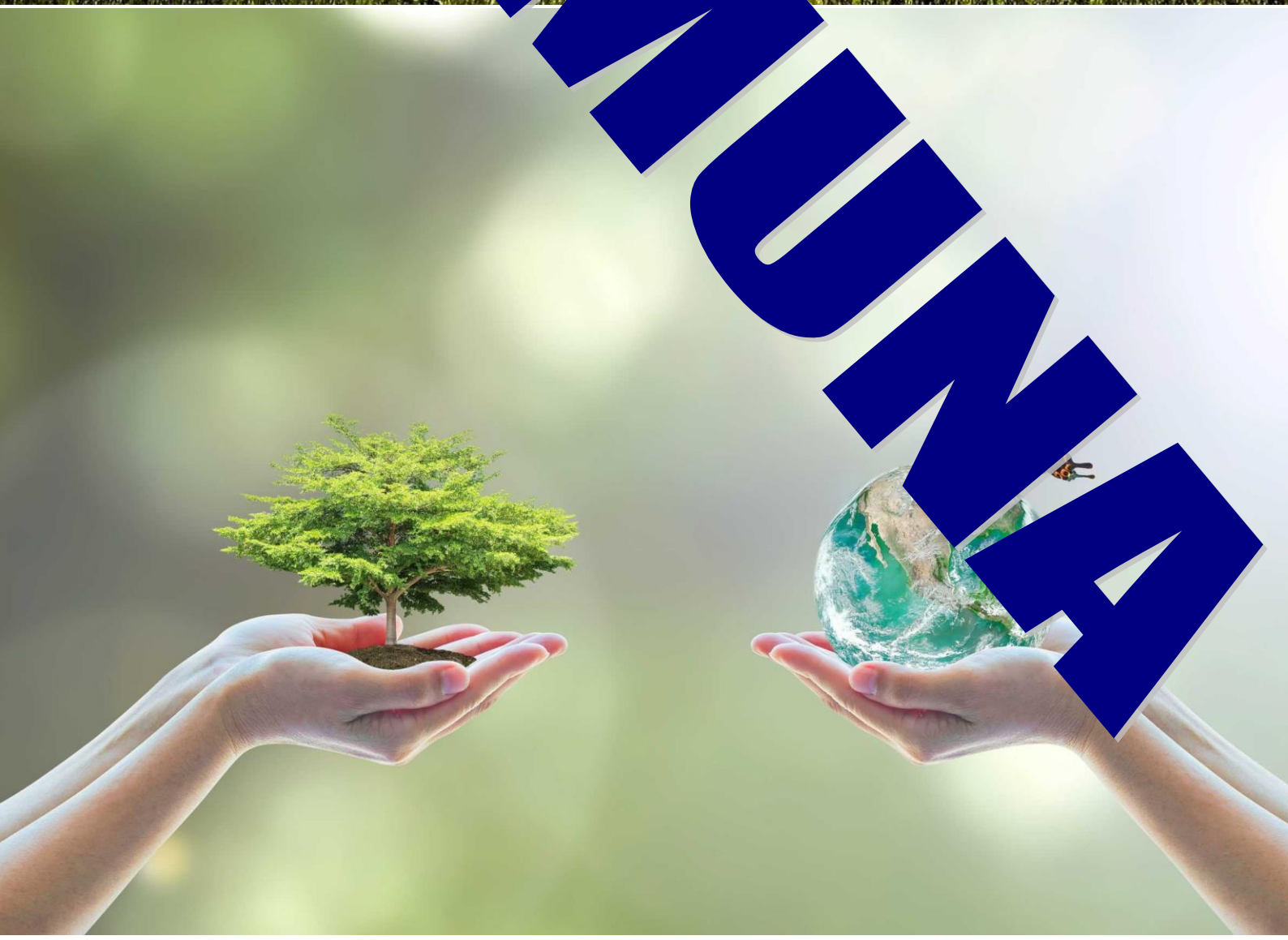

Tasviriy faoliyat

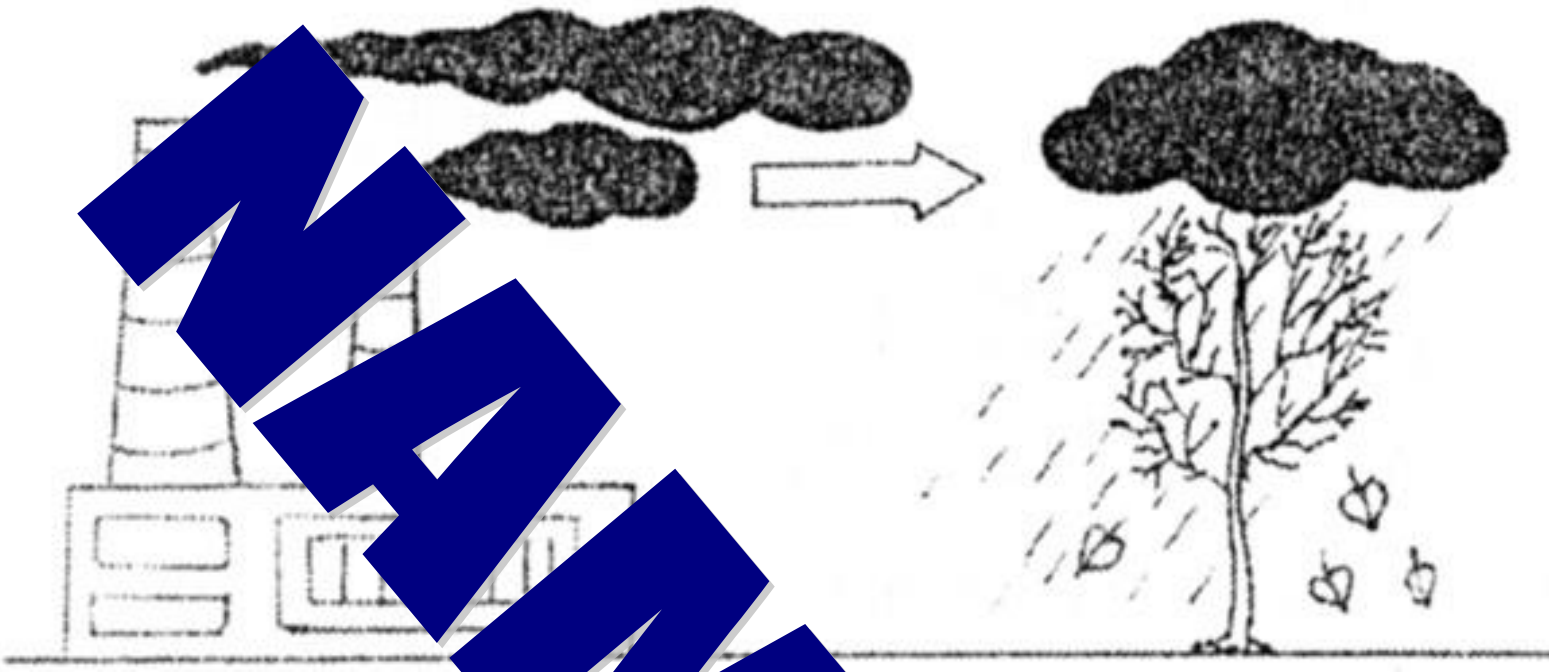

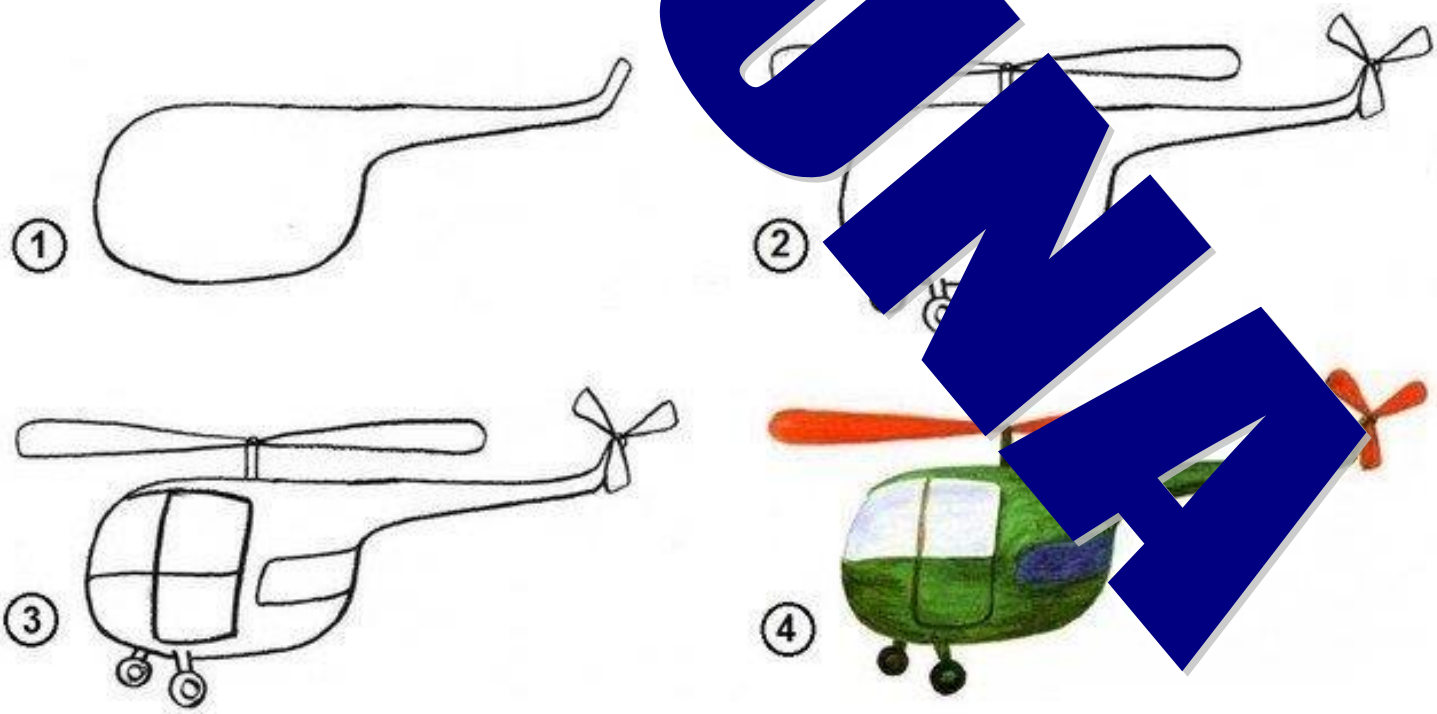

NAMUNA

Tasviriy faoliyat

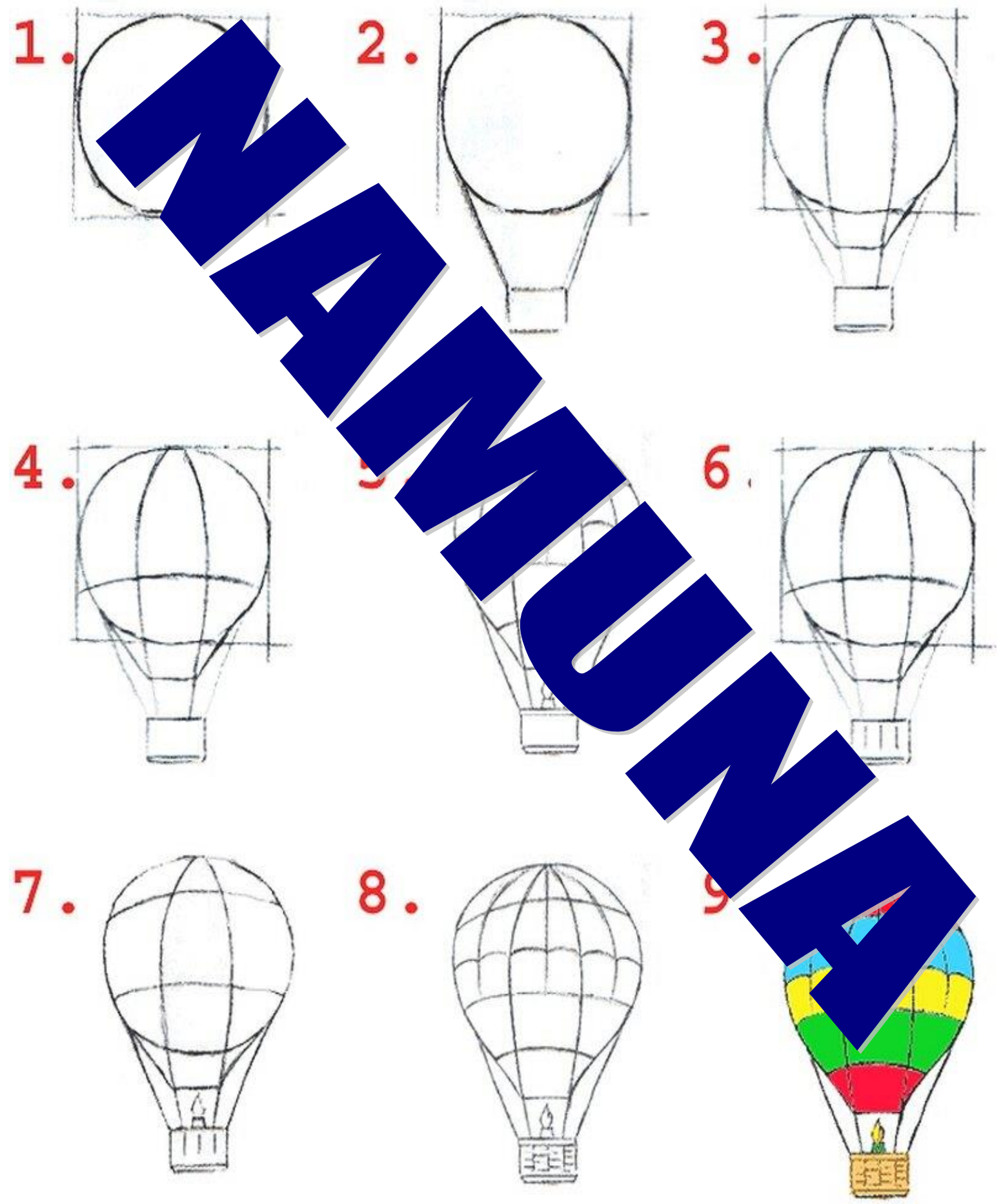

NAMUNA

Bo'yash uchun

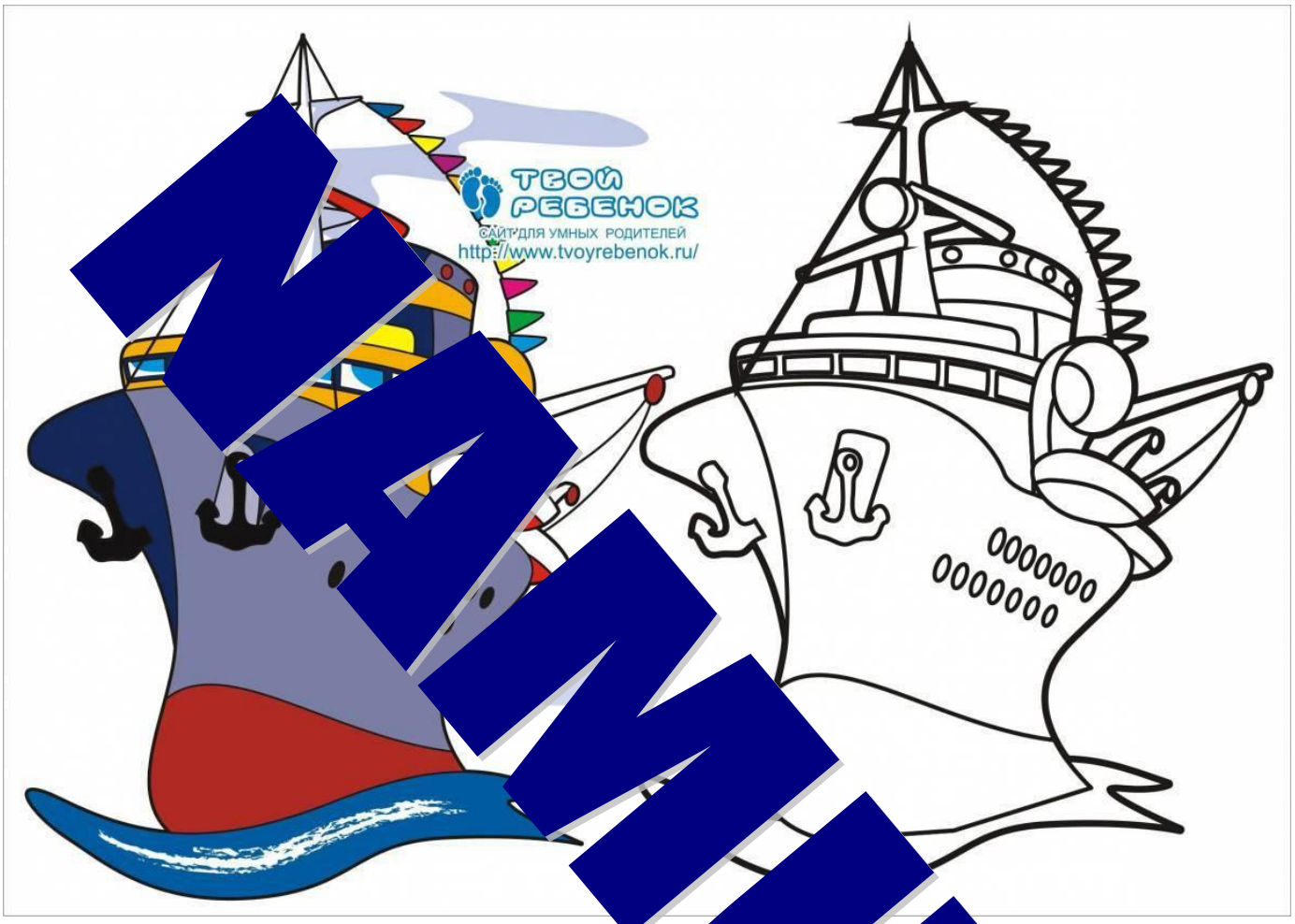

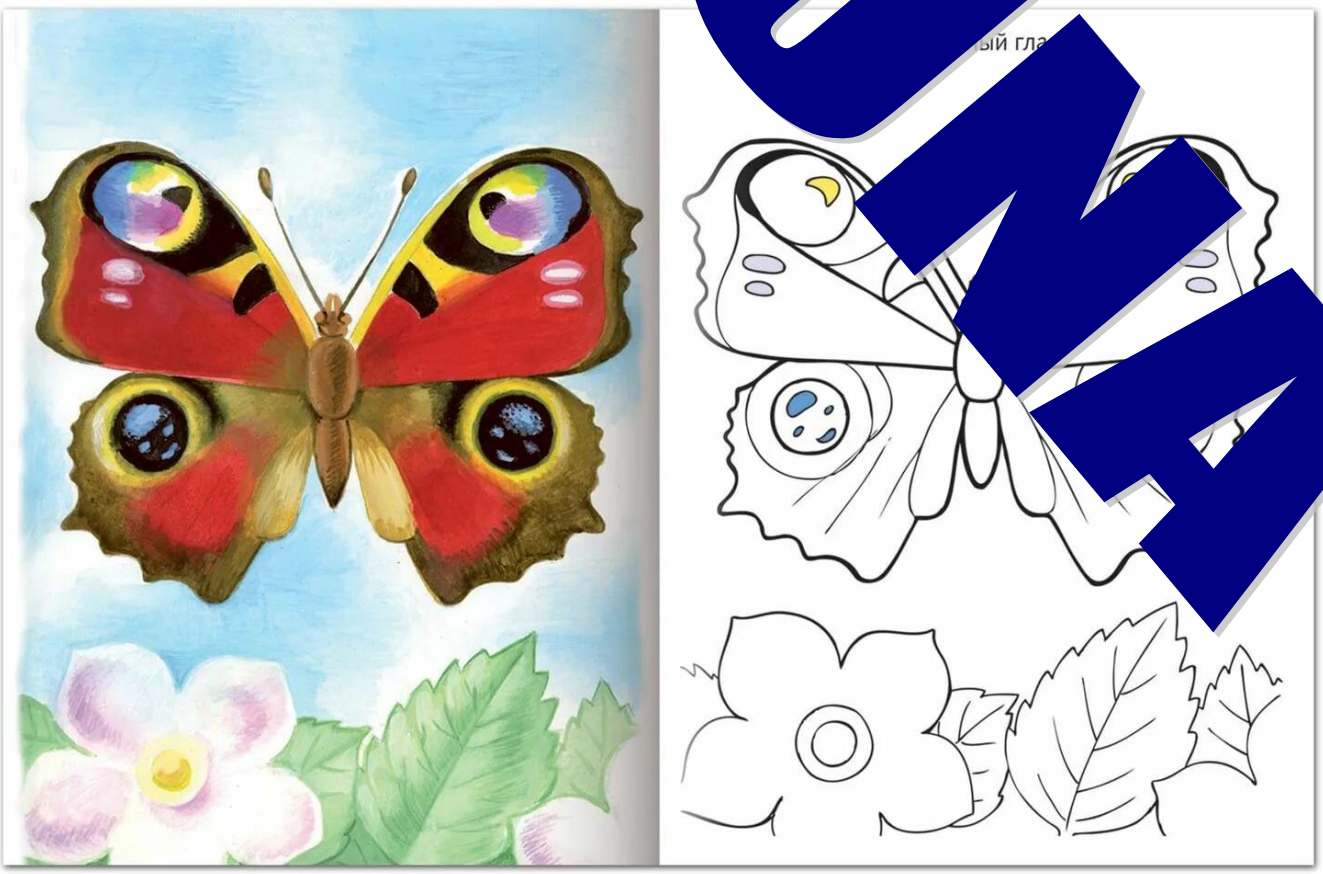

NAMUNA

Bo'yash uchun

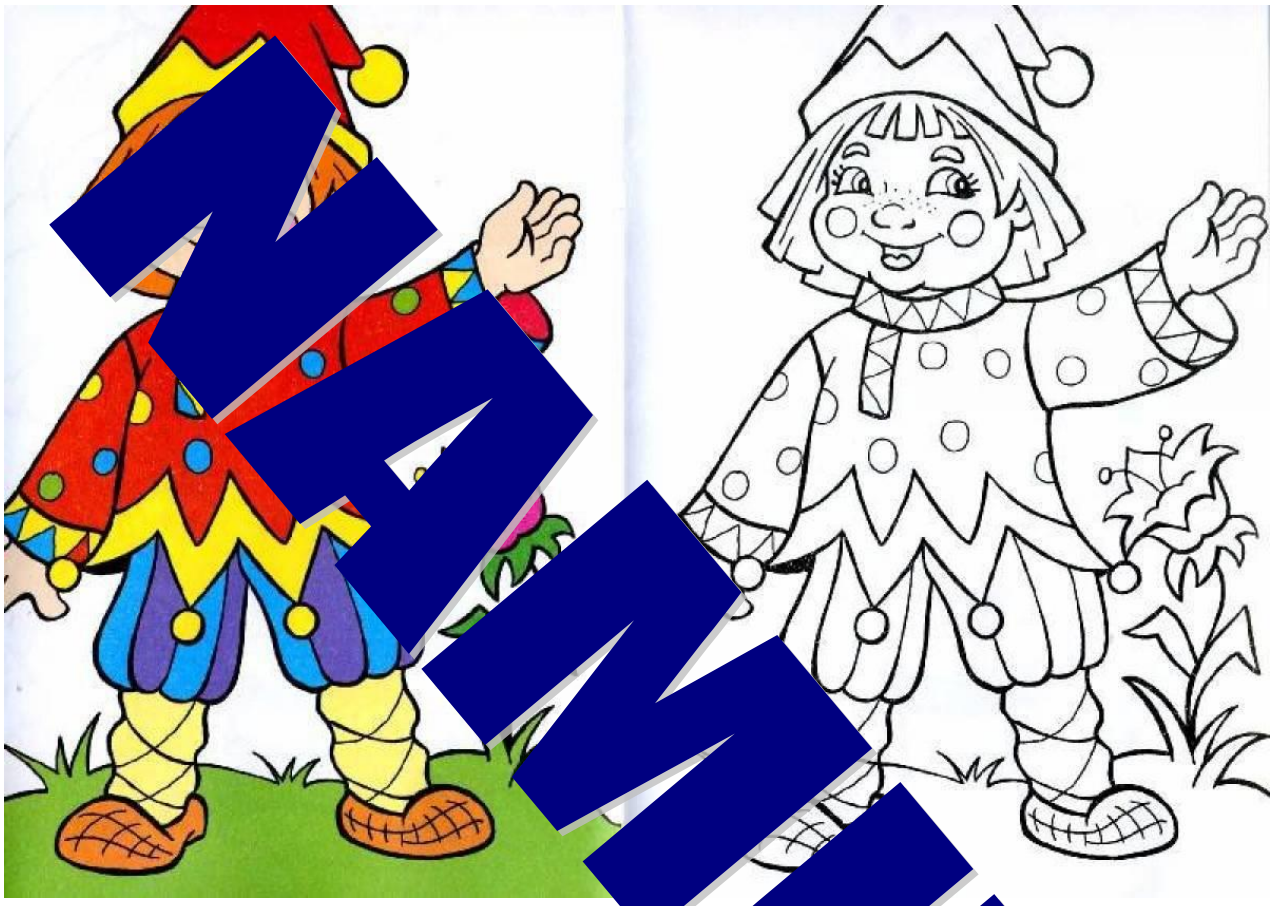

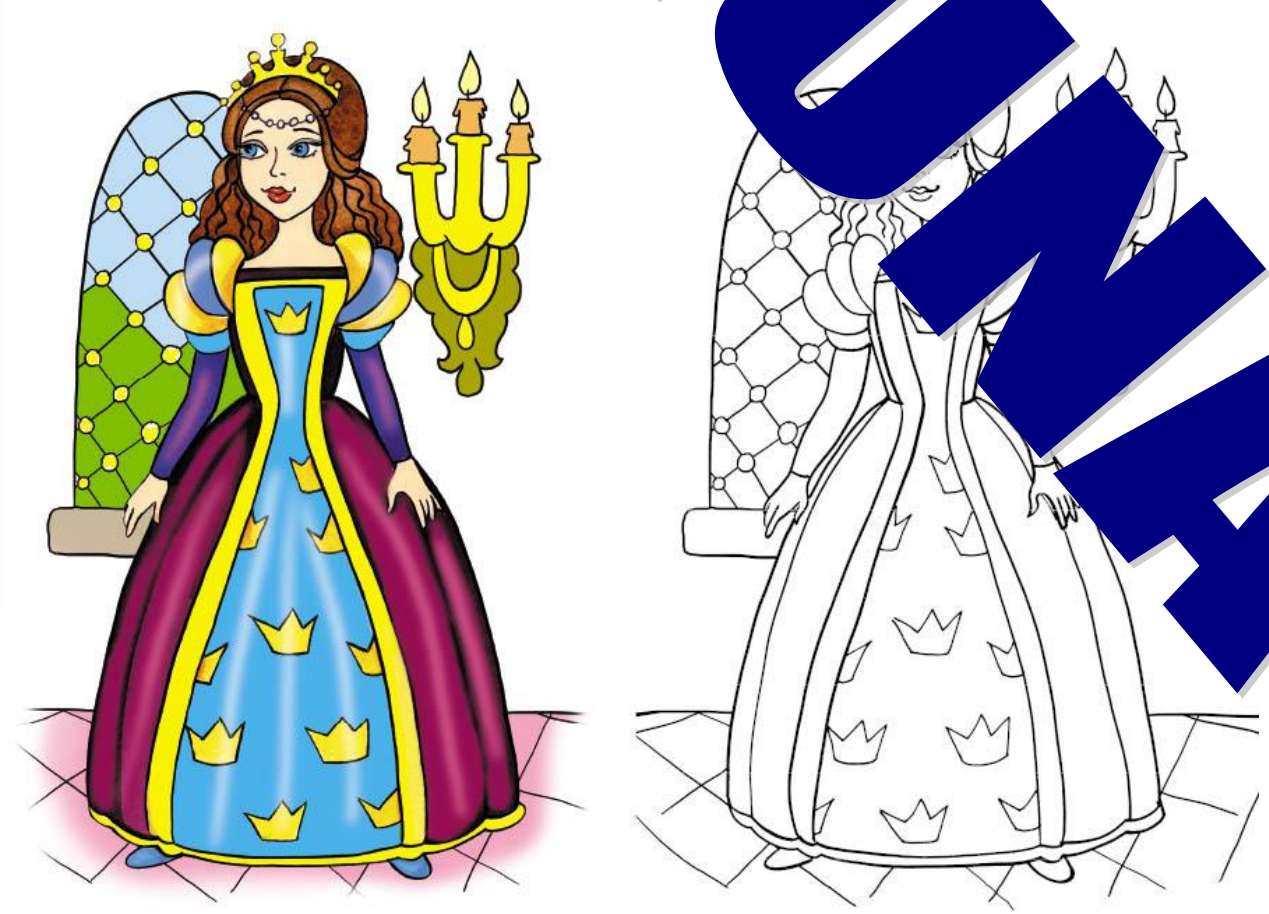

NAMUNA

Matematika

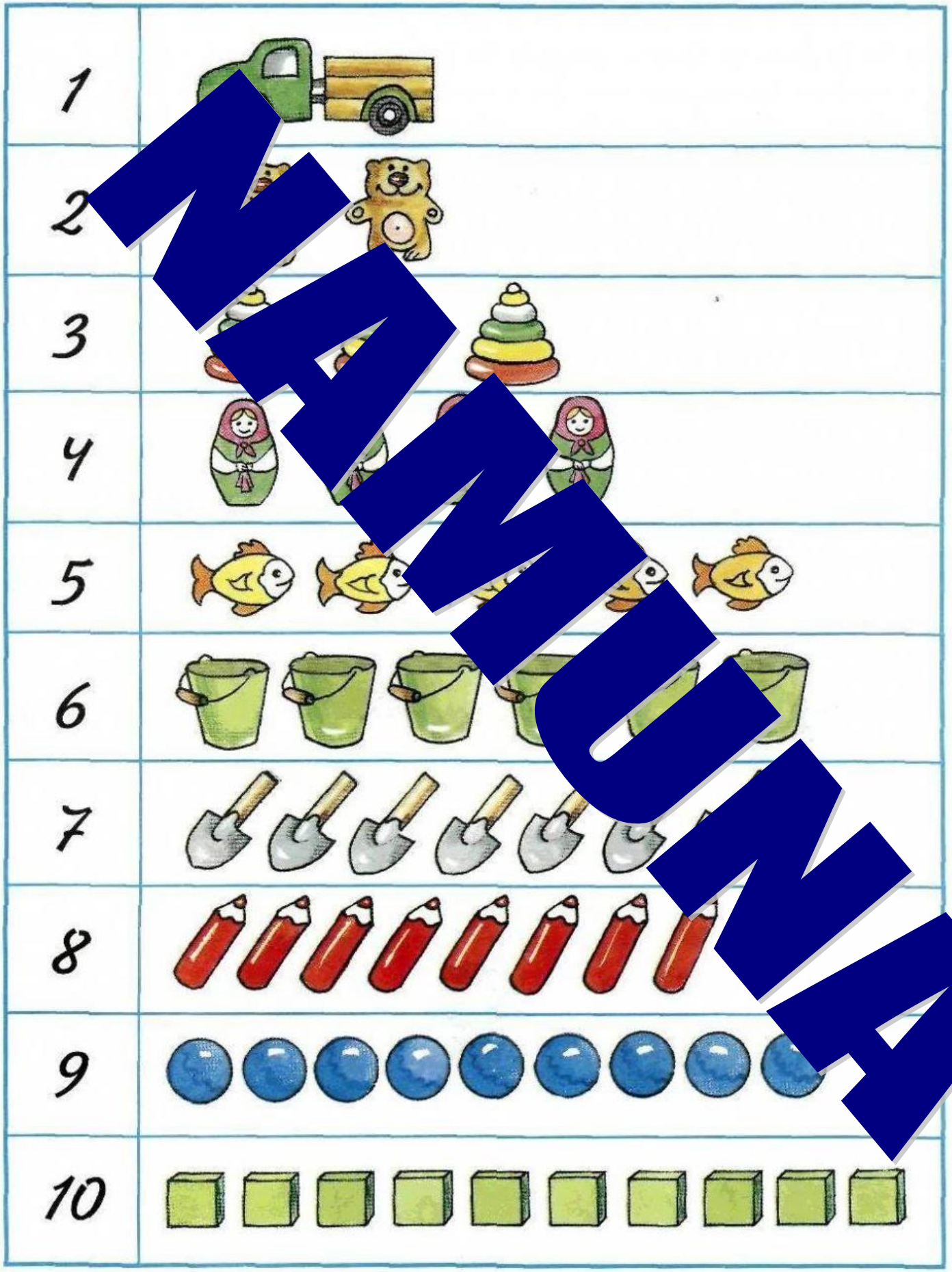

NAMUNA

Matematika

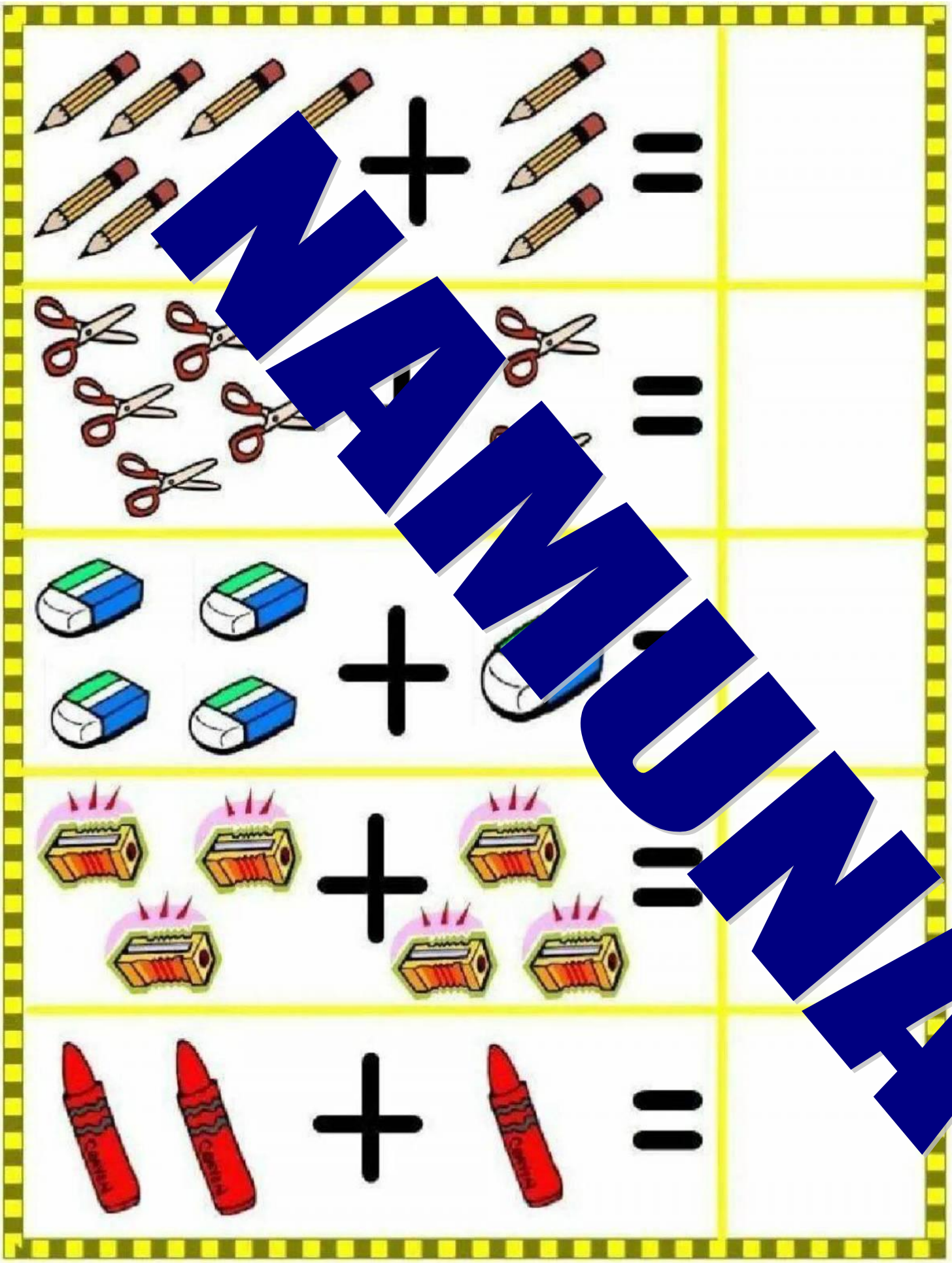

NAMUNA

Matematika

2	+	4	=	
7				
4	+	3		
5	+	3	=	

2	+	5	=	
1	+	4	=	
3	+	2	=	
	+	2	=	

Реши примери на [illegible]

5	-	3	=	
7	-	6	=	
7	-	5	=	
9	-	4	=	

4	[illegible]			
6	-	[illegible]		
8	-	5	=	
8	-	2	=	

MAMUNA

Qirqish uchun

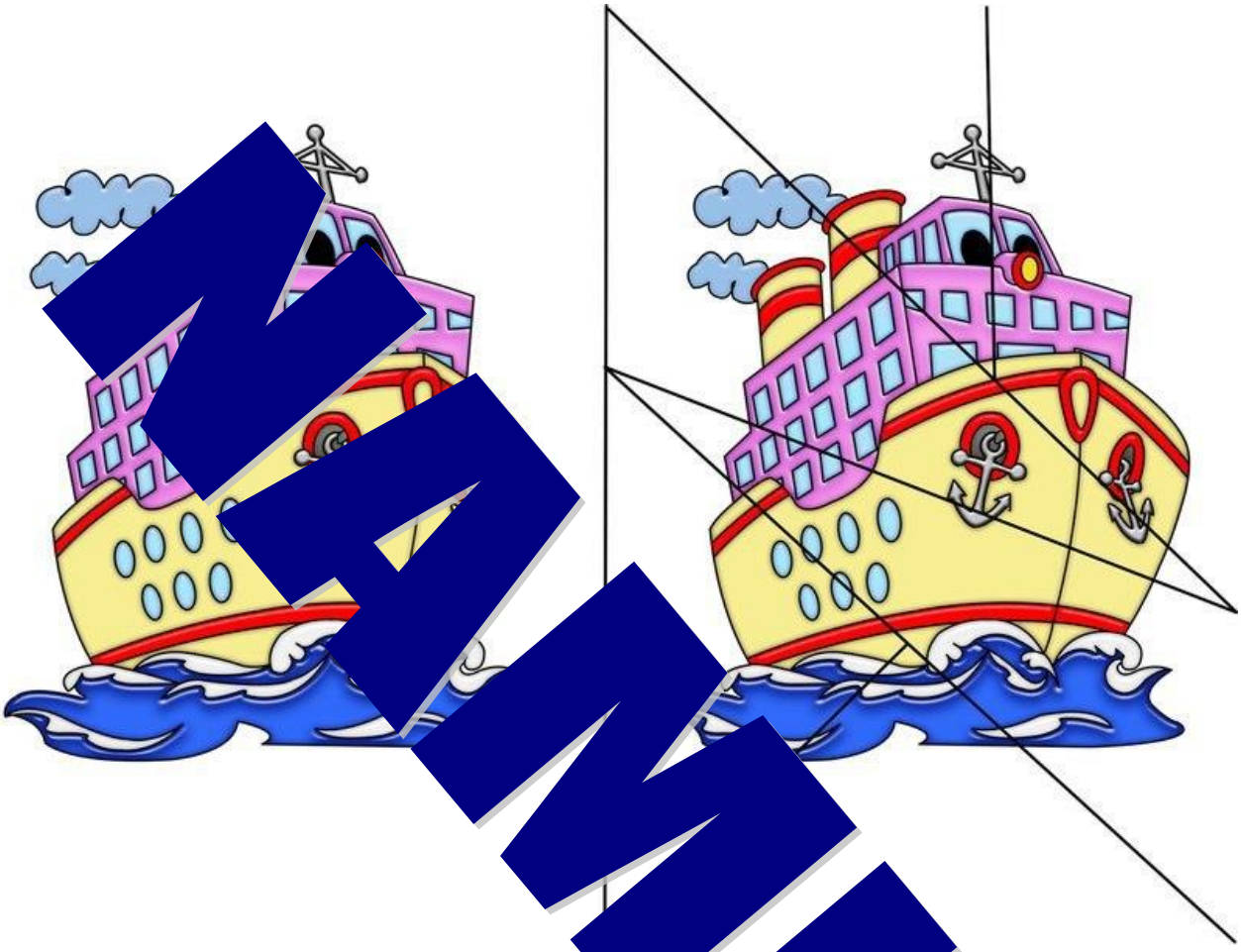

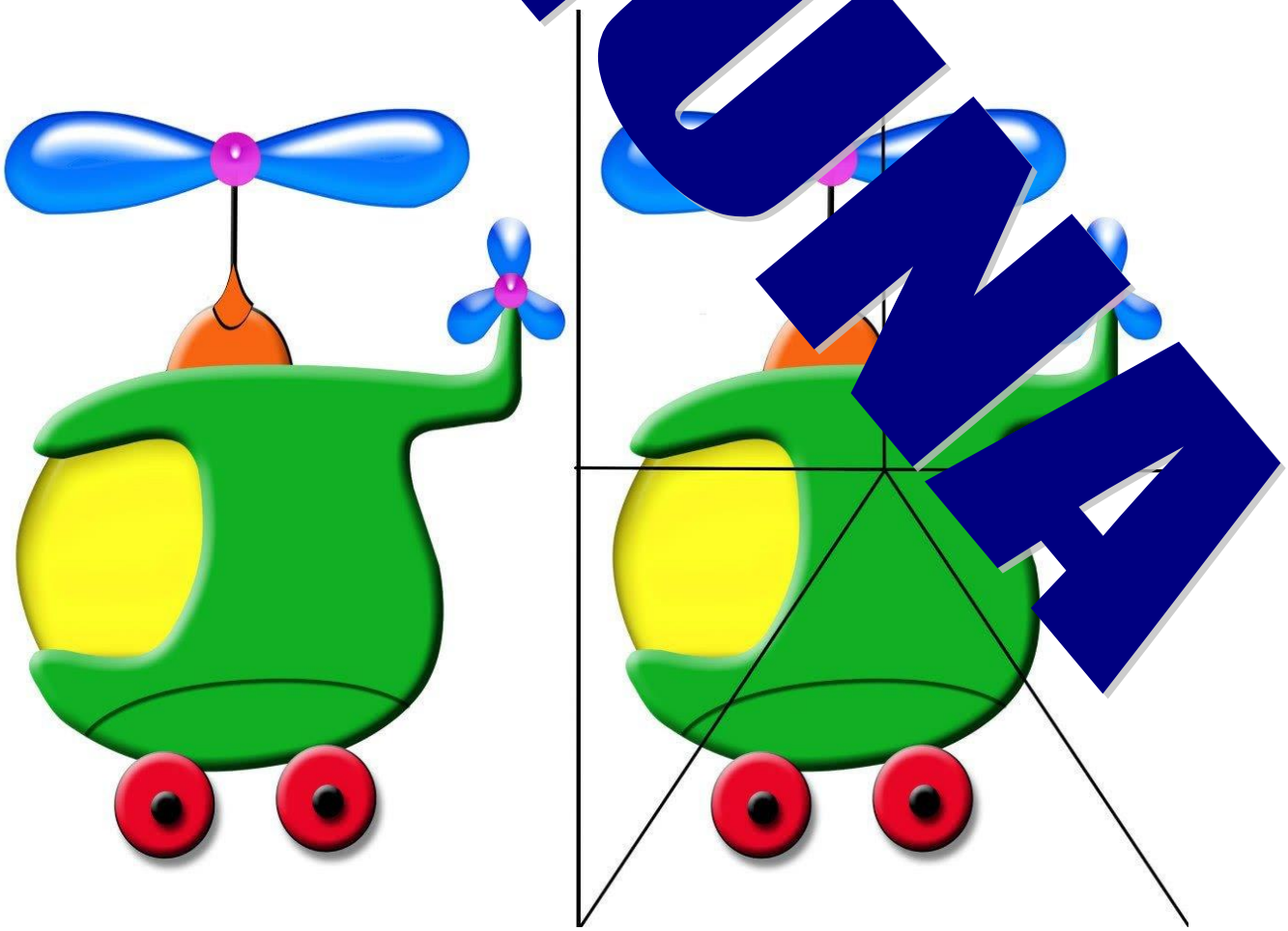

NAMUNA

Qirqish uchun

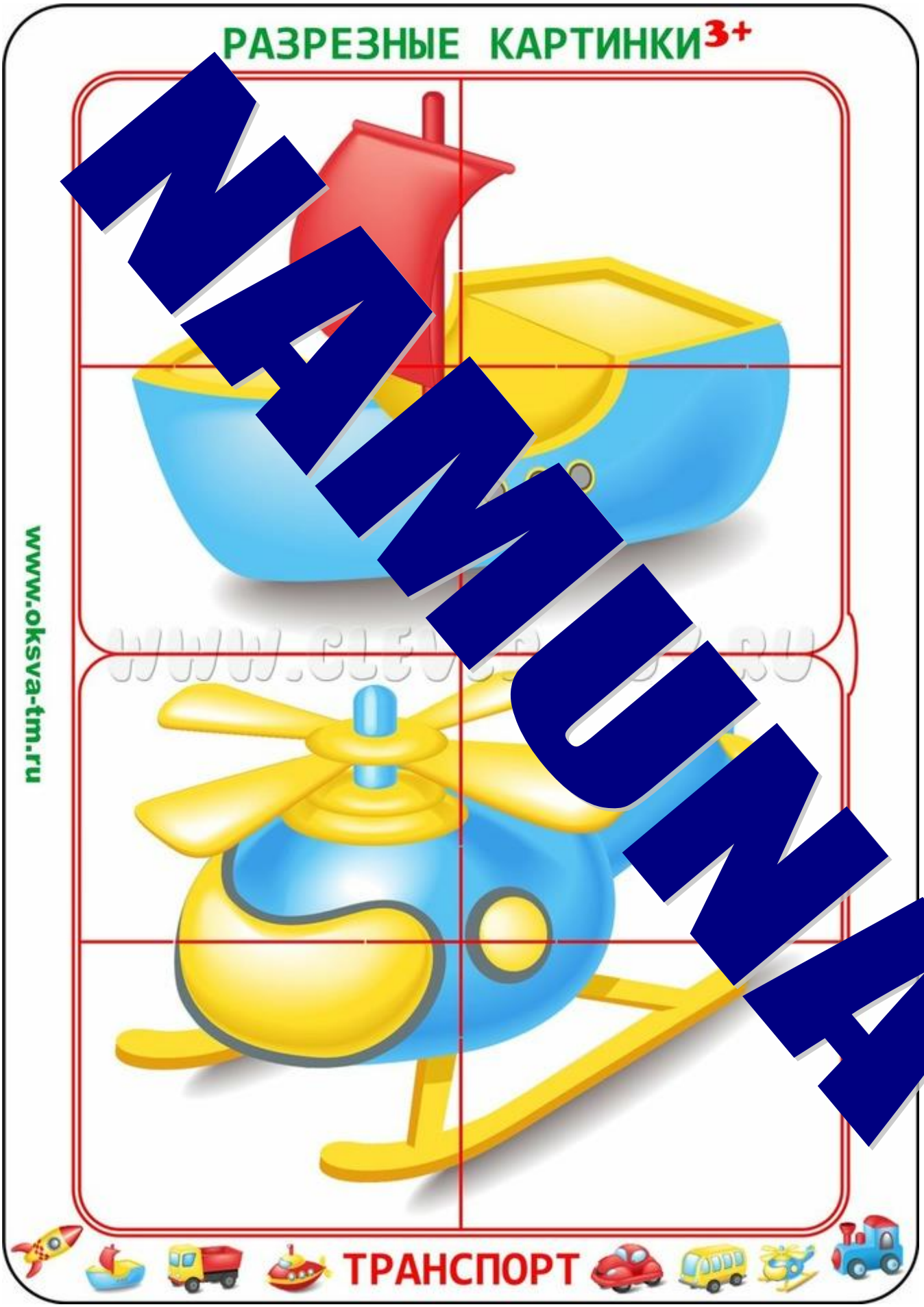

MAMUMA

Farqini top

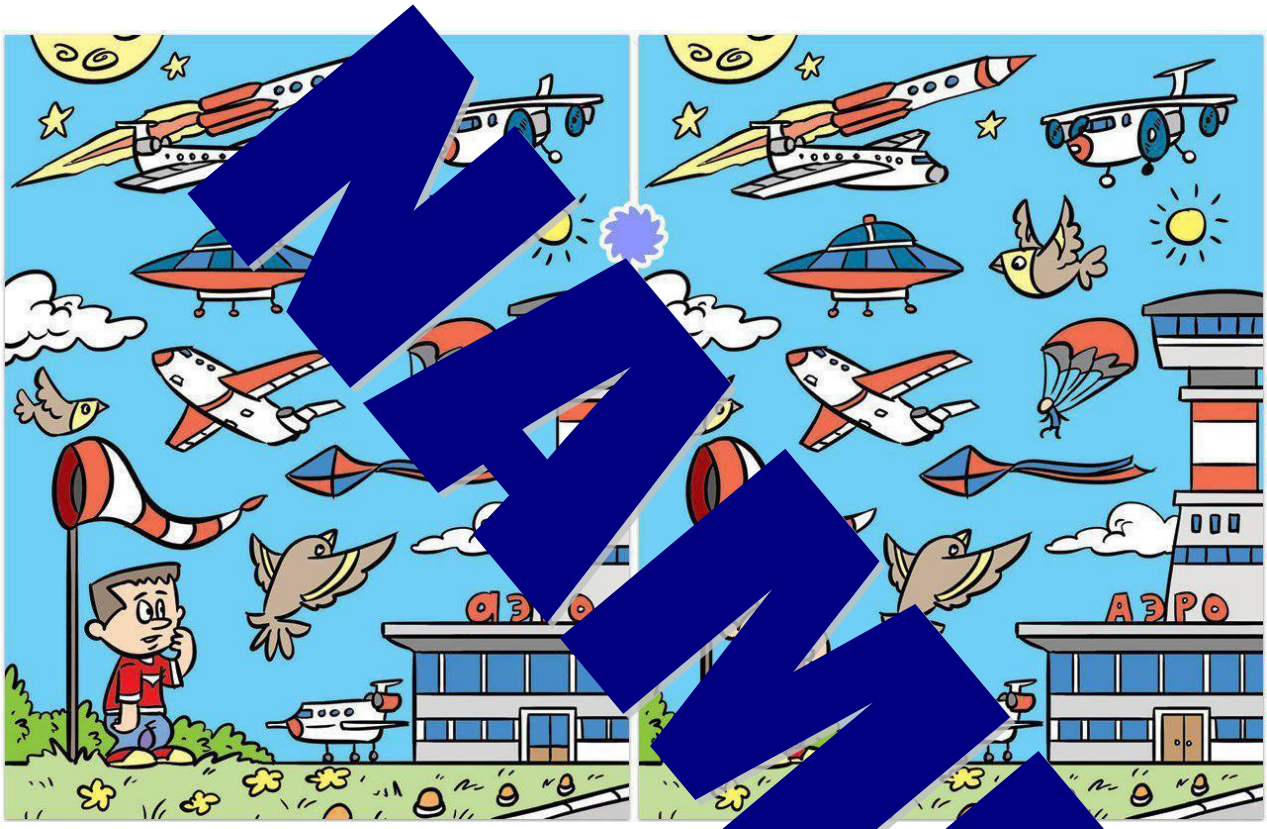

Найди 5 отличий.

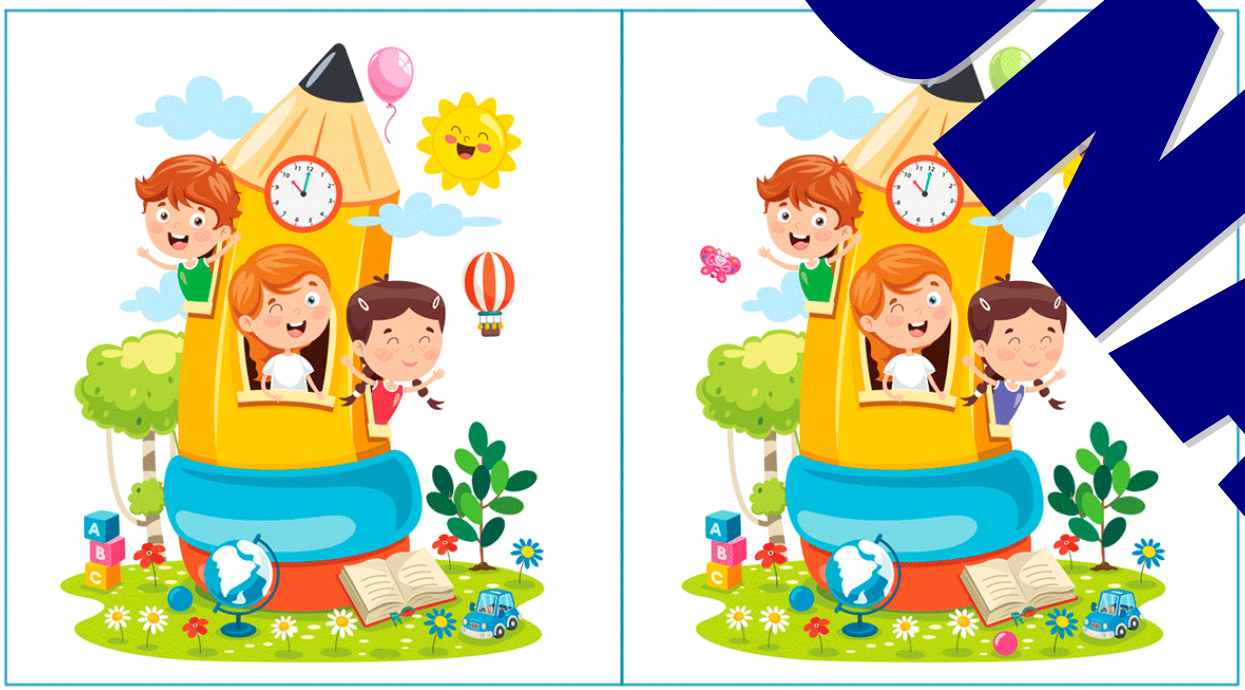

NAMUNA

Иллюстрации: @yusufdemirci

Farqini top

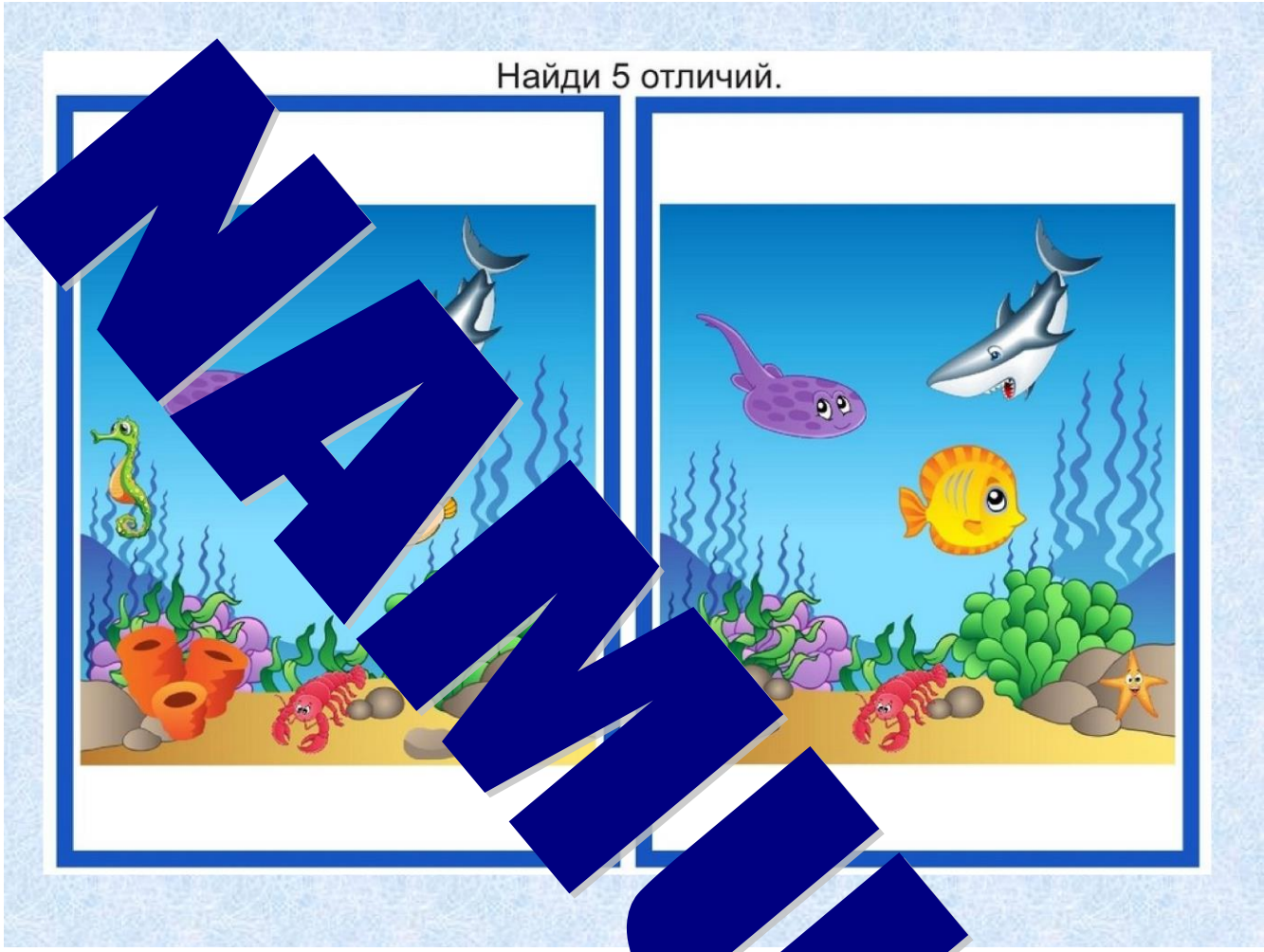

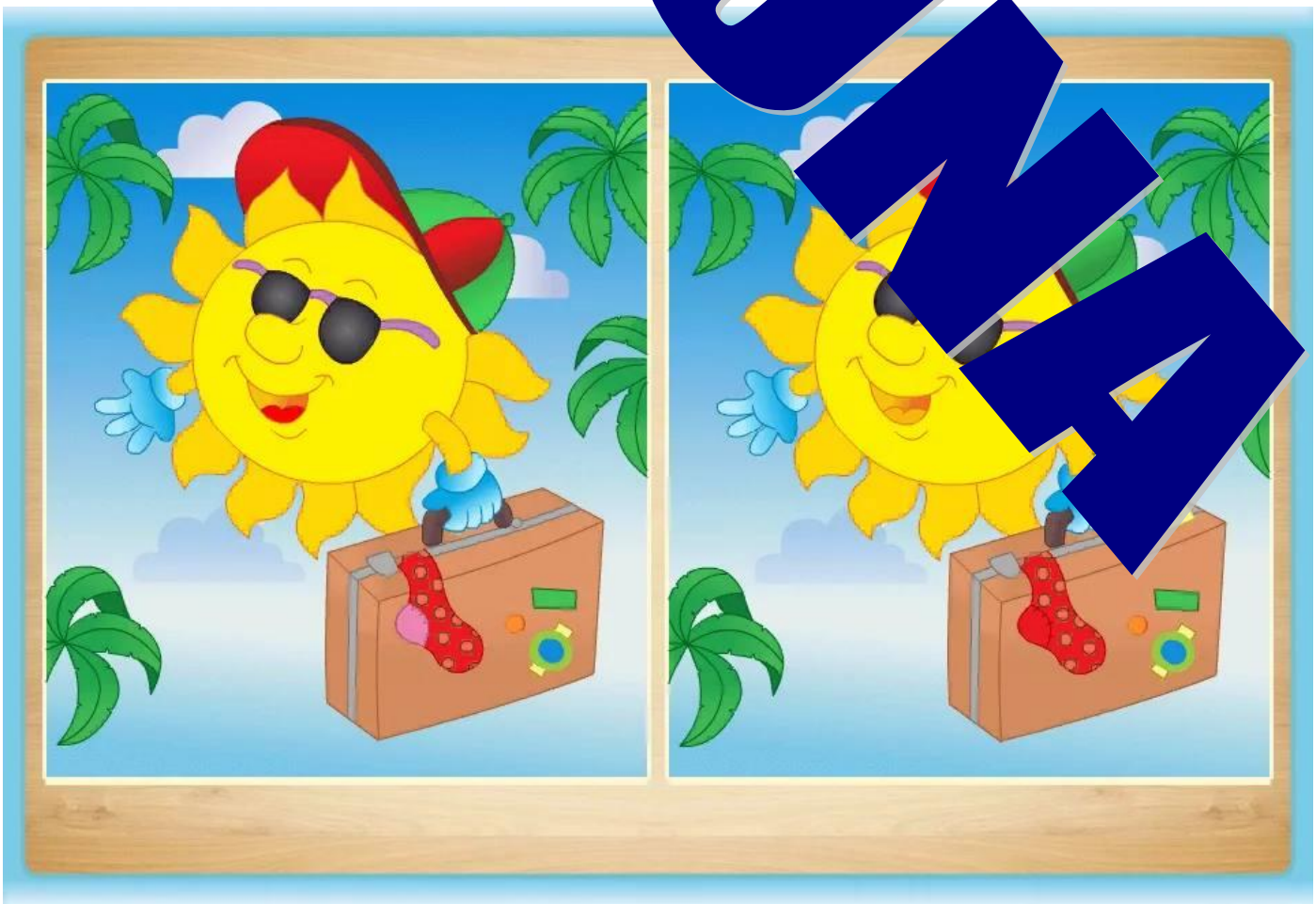

NAMUNA

O'rnini top!

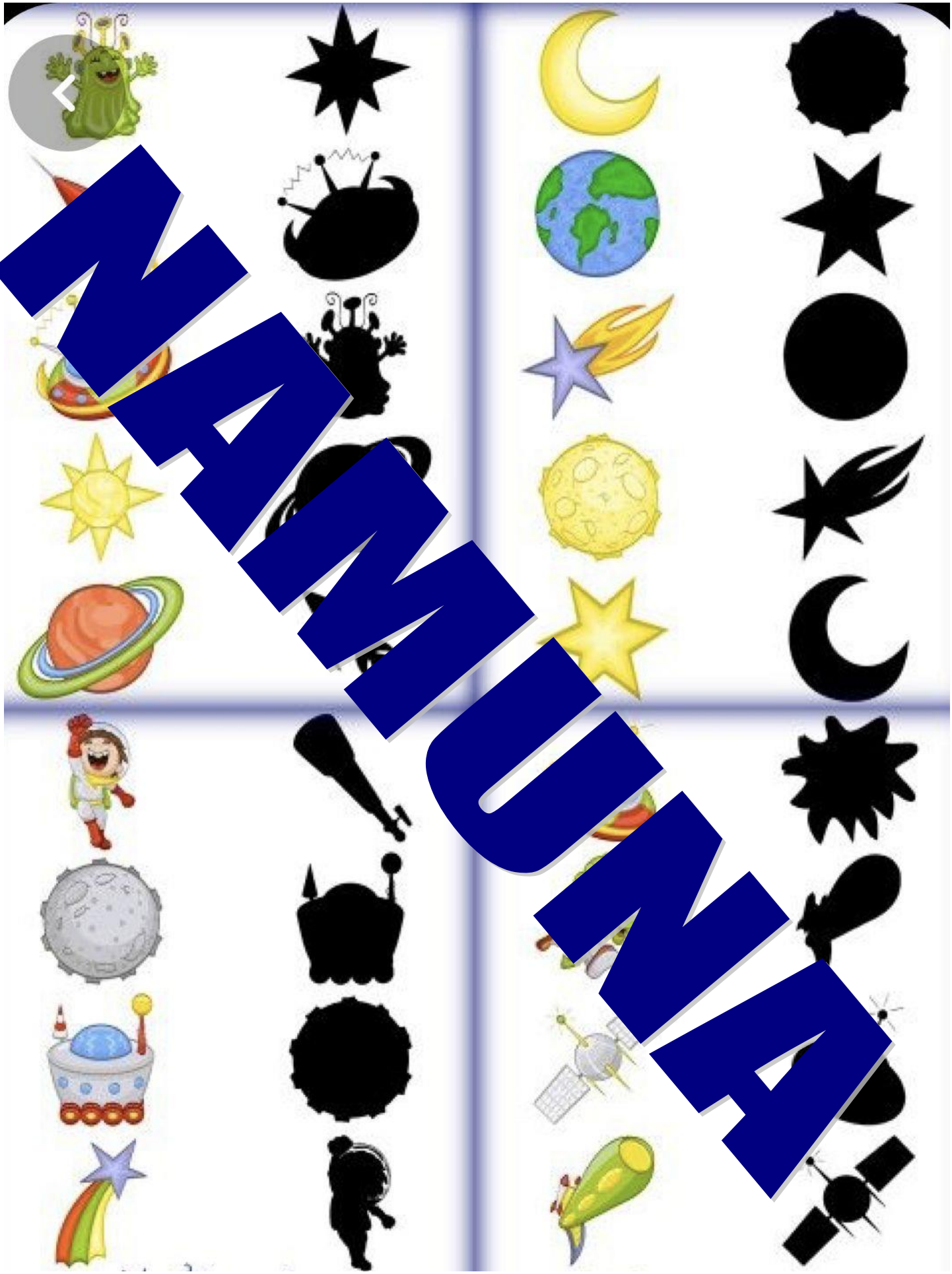

NAMUNA

O'rnini top!

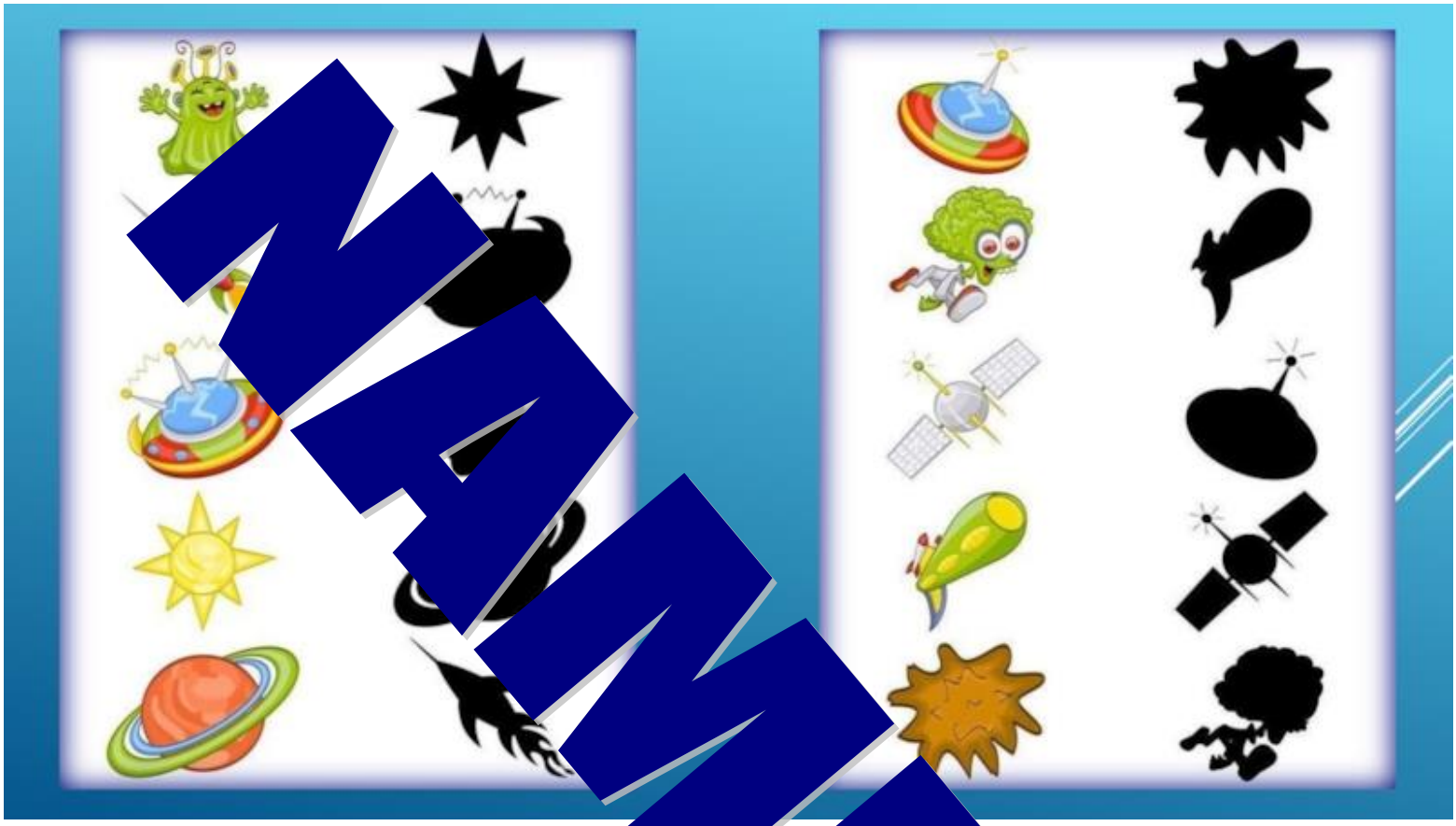

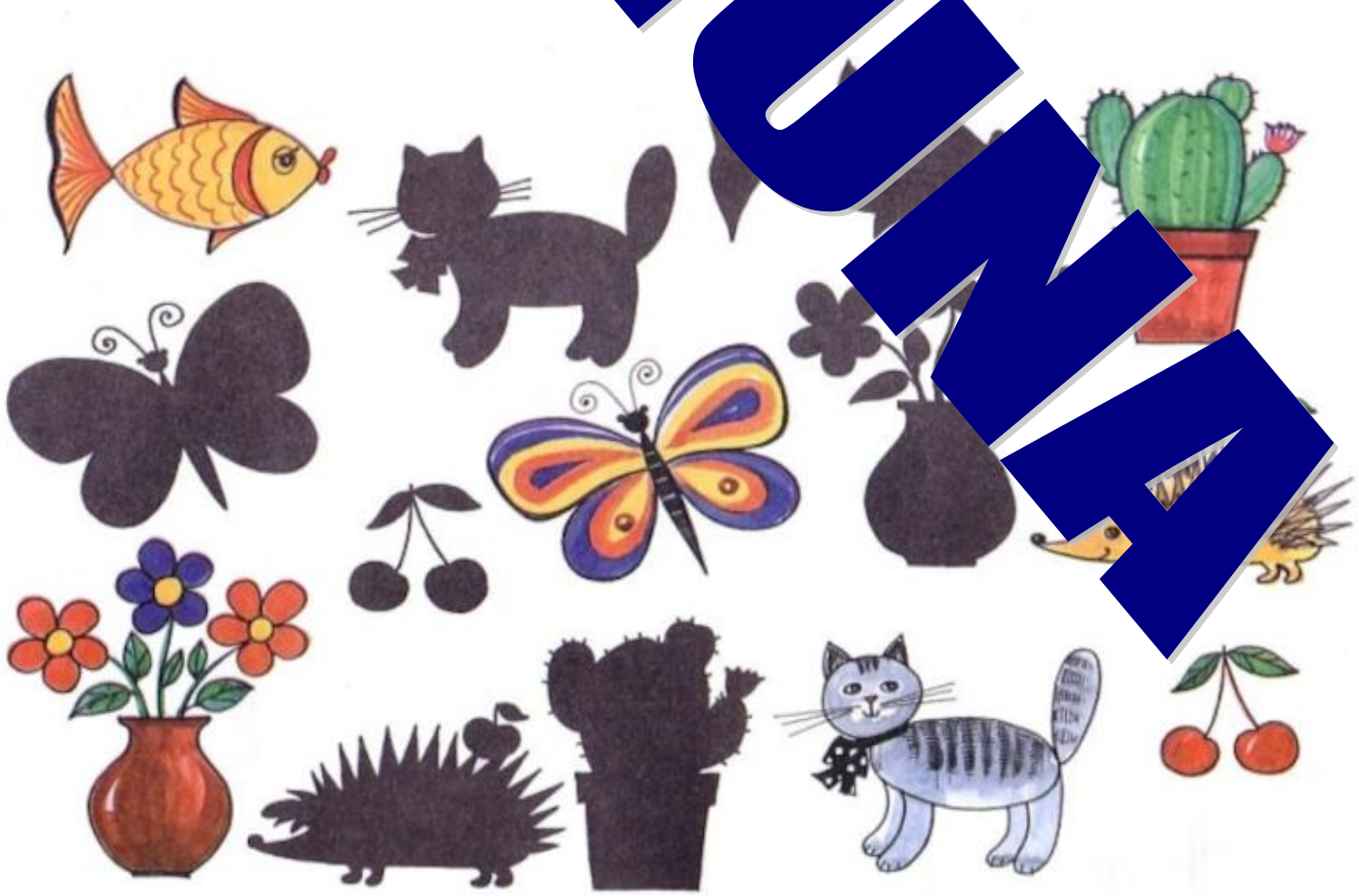

NAMUNA

Applikatsiya

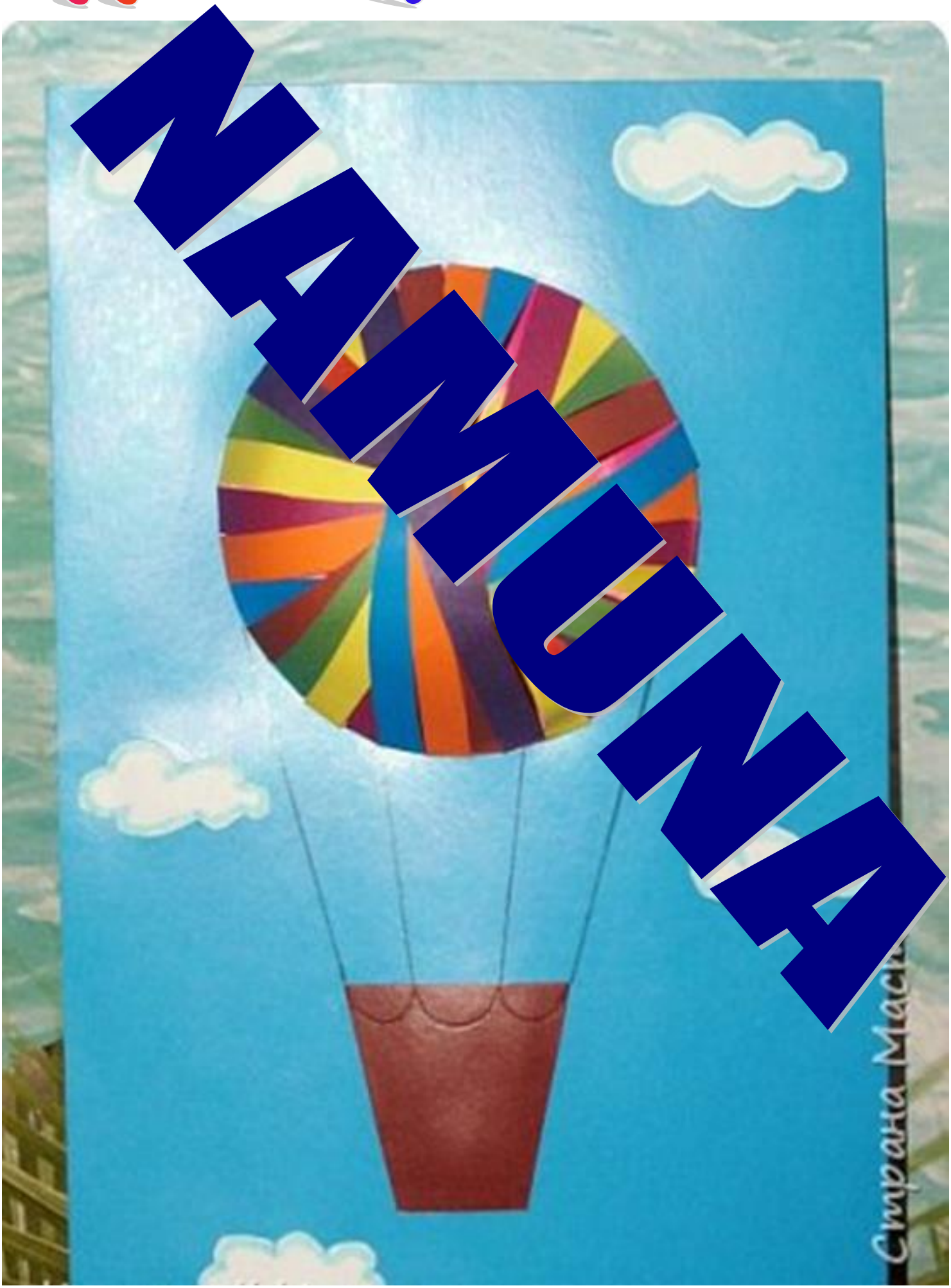

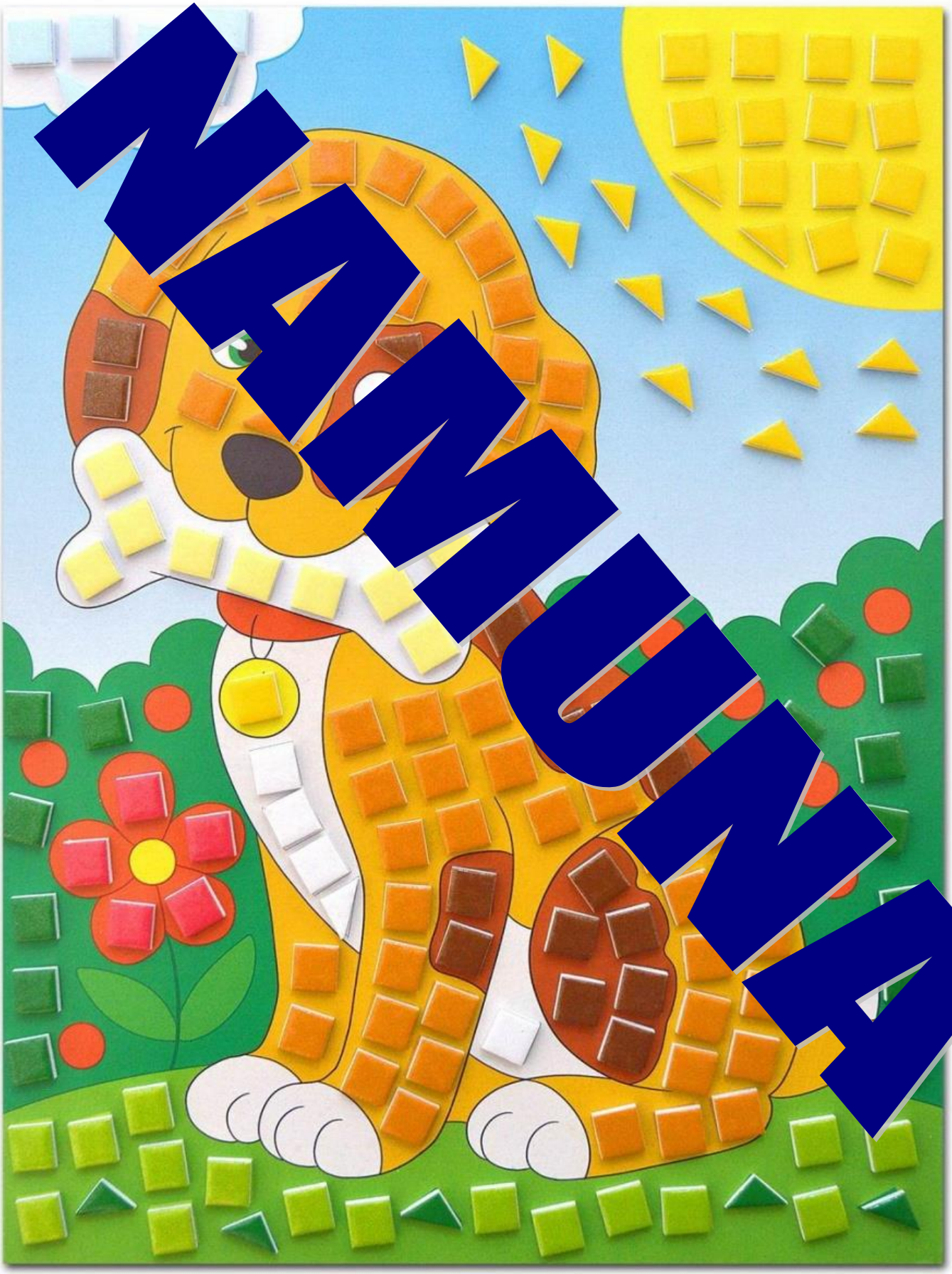

Applikatsiya

Rag'bat kartochkalari

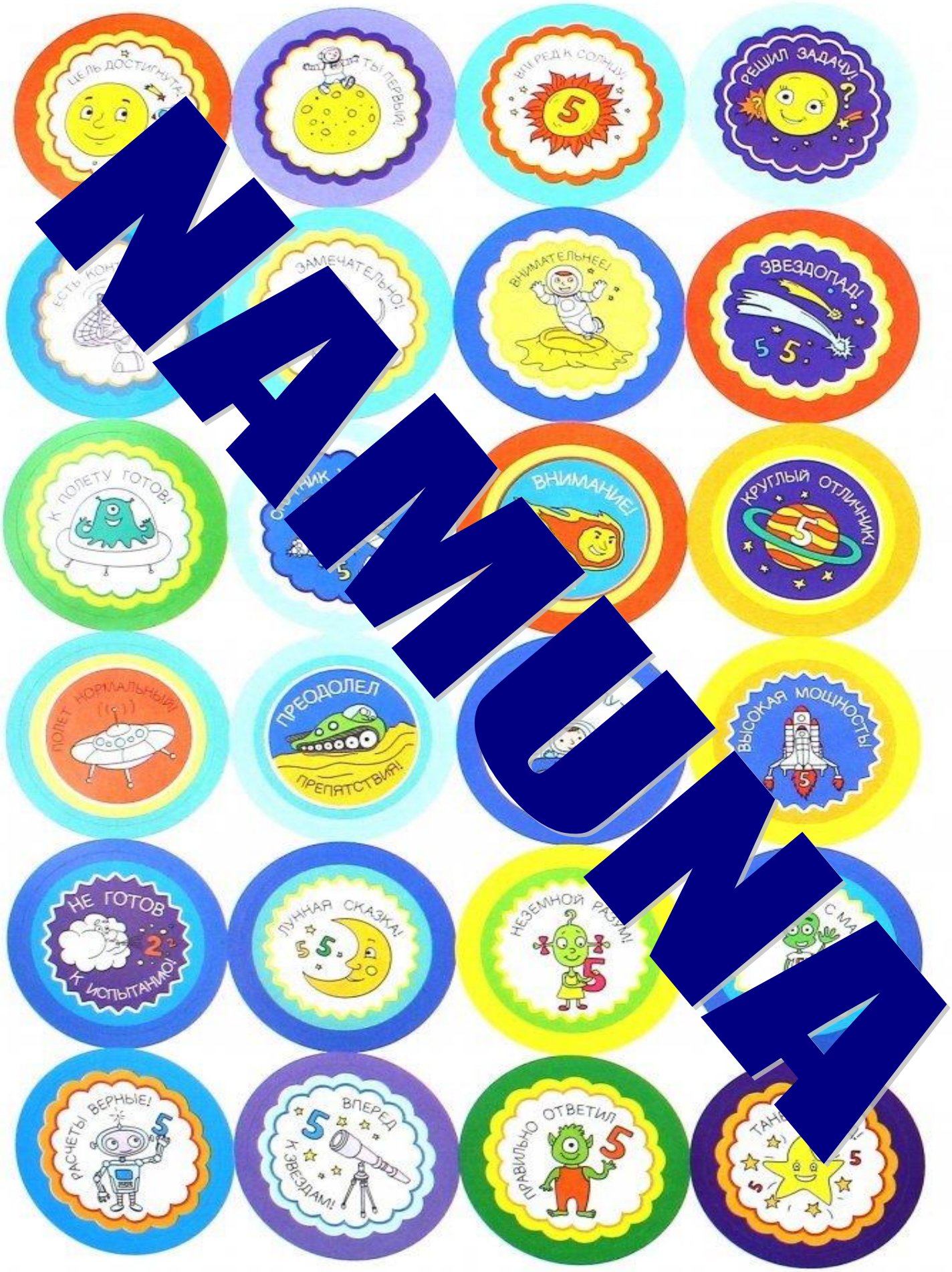

MAMUNA