veb-saytimiz: Zokirjon.com

Hujjat Word variantda beriladi.

Zokirjon Admin bilan

+99890-530-88-18 nomerga murojaat qilishingiz jek456 izlab telegramga yozishingiz yoki shu nomerdagi telegram orqali bog‘lanishingiz so‘raladi.

Telegramda murojaatingizga o‘z vaqtida javob beriladi

Tayyorlov guruhlarga iyun oyi 2-hafta “Gulzordagi gullar” mavzusida tayyorlangan ko‘rgazmani to‘liq holda olish uchun telegramdan yozing.

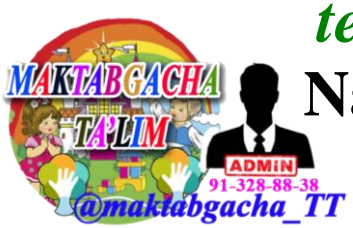

Narxi: 5 ming so‘m

Telegram kanalimiz:

@maktabgacha_tt

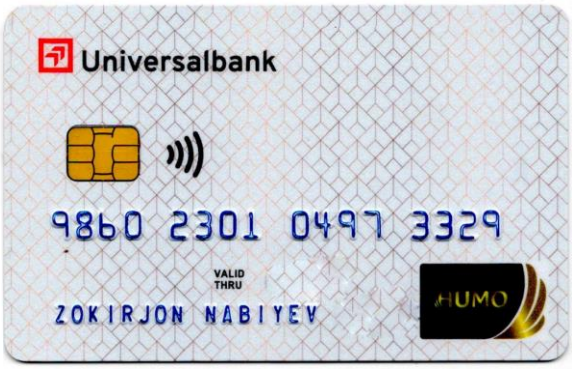

To‘lov uchun: UZCARD *880*9860230104973329*summa#

Nabiyev Zokirjon plastik egasi

DIQQAT!!!

Sizga bu OMONAT qilib beriladi.
To‘liq holda olganingizdan so‘ng:
Faqat o‘zingiz uchun foydalaning.
Hech kimga bermang hattoki eng yaqin insoningizga ham.
Internet orqali veb-saytlarga joylamang.
Kanal va gruppalarga tarqatmang.

OMONATGA HIYONAT QILMANG.

Iyun

OY MAVZUSI:

BAXTLI BOLALIK

TAYYORLOV GURUH

2-HAFTA

Gulzordagi gullar

NAMUNA

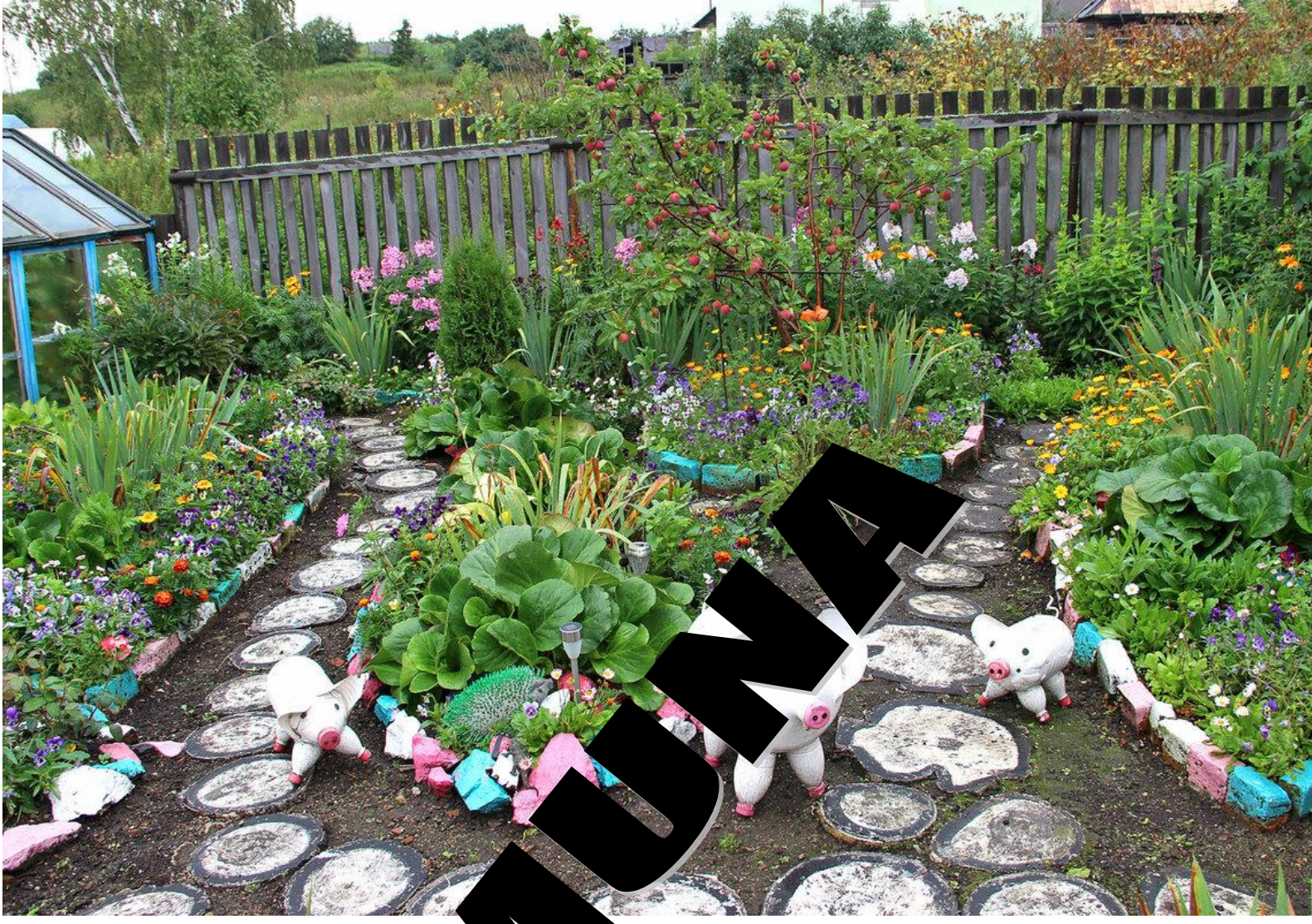

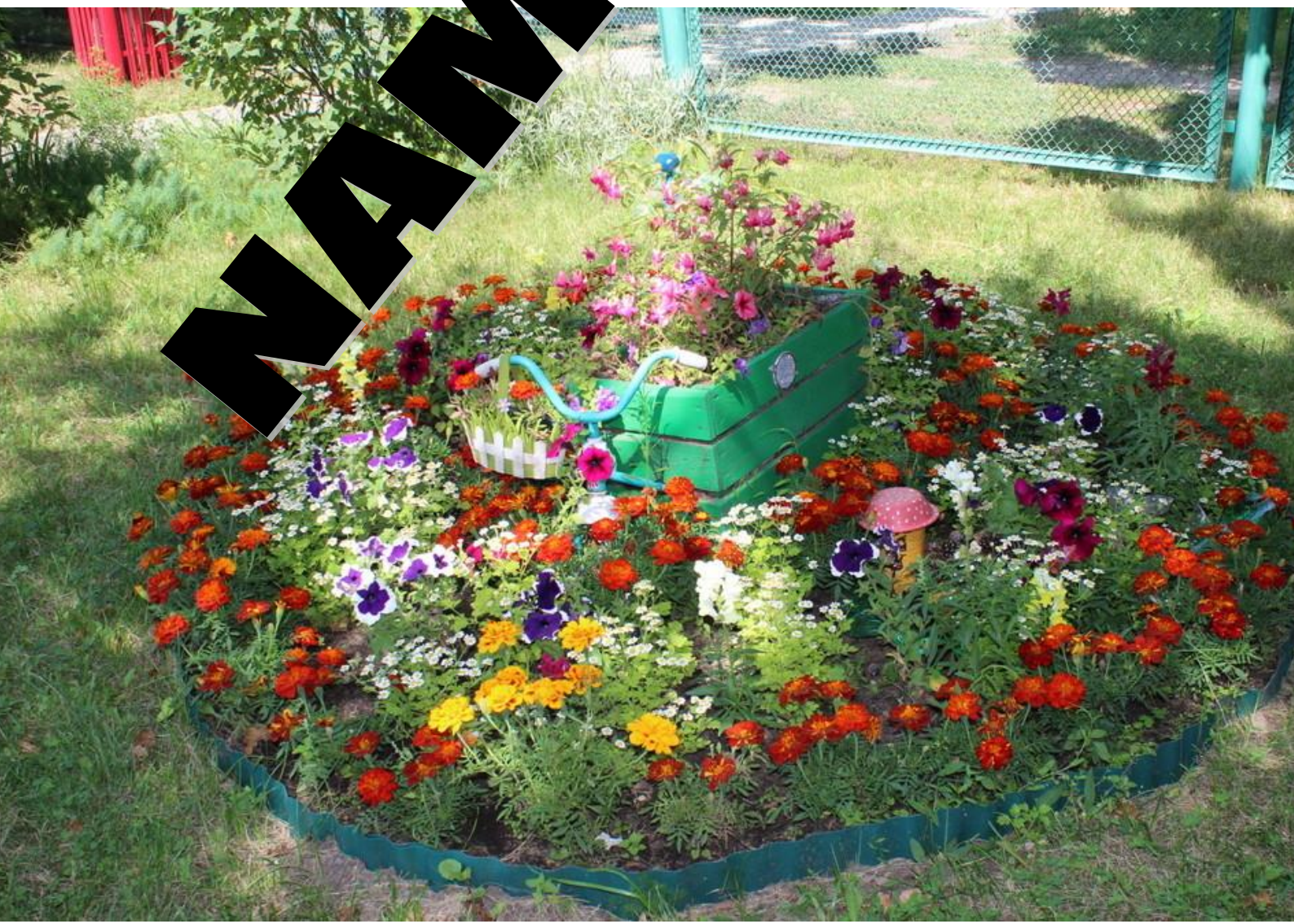

NAMUNA

NAMUNA

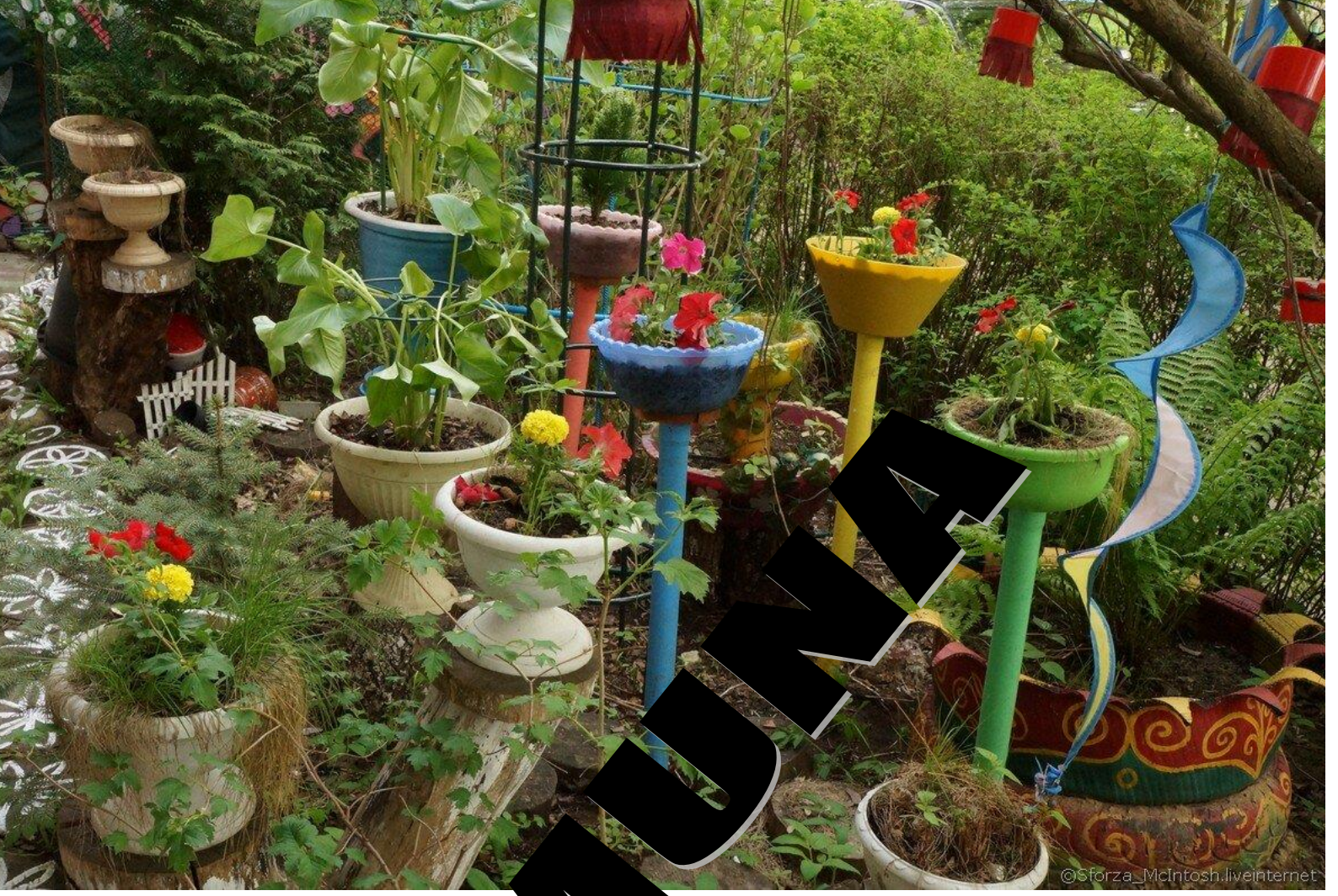

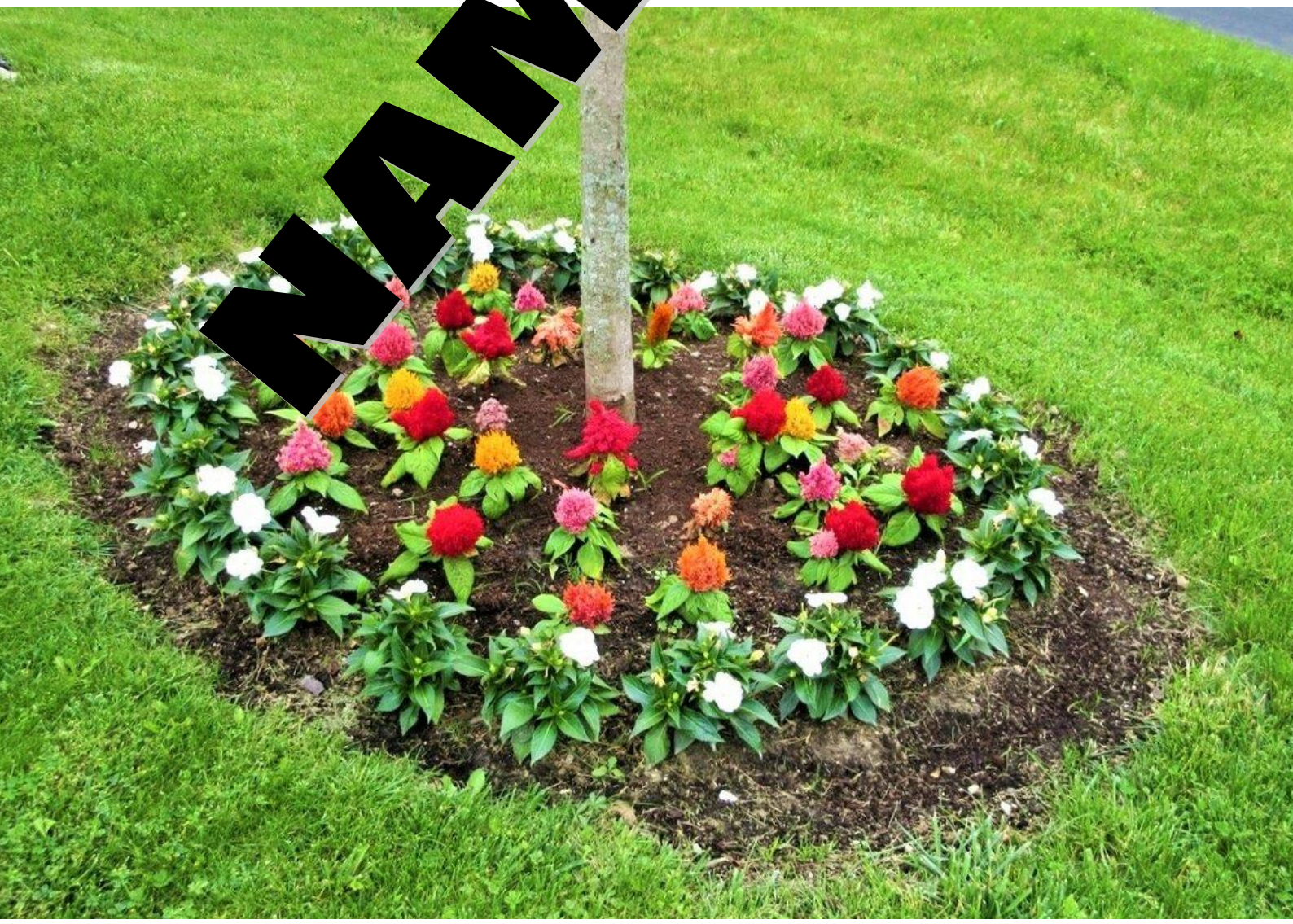

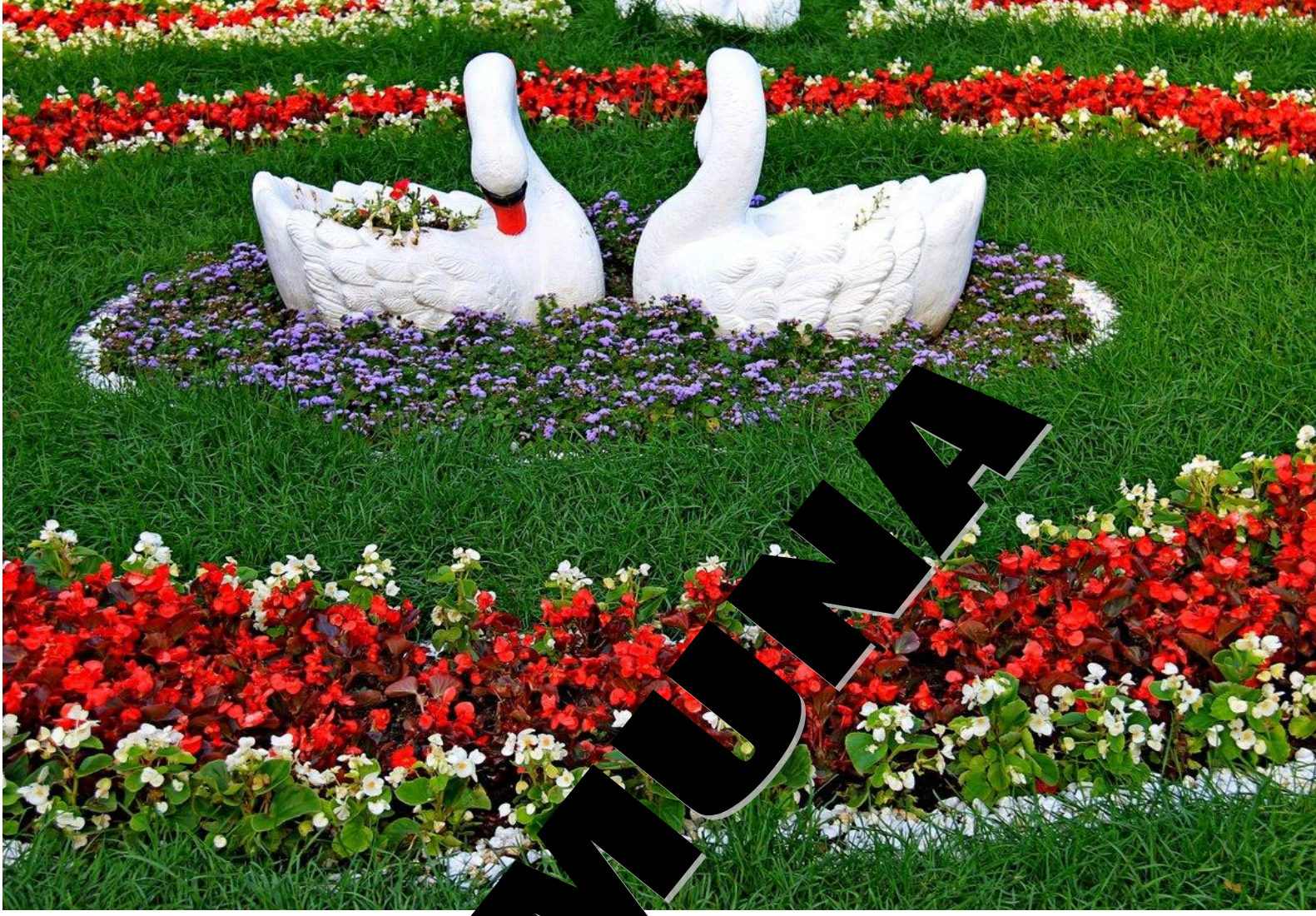

NAMUNA

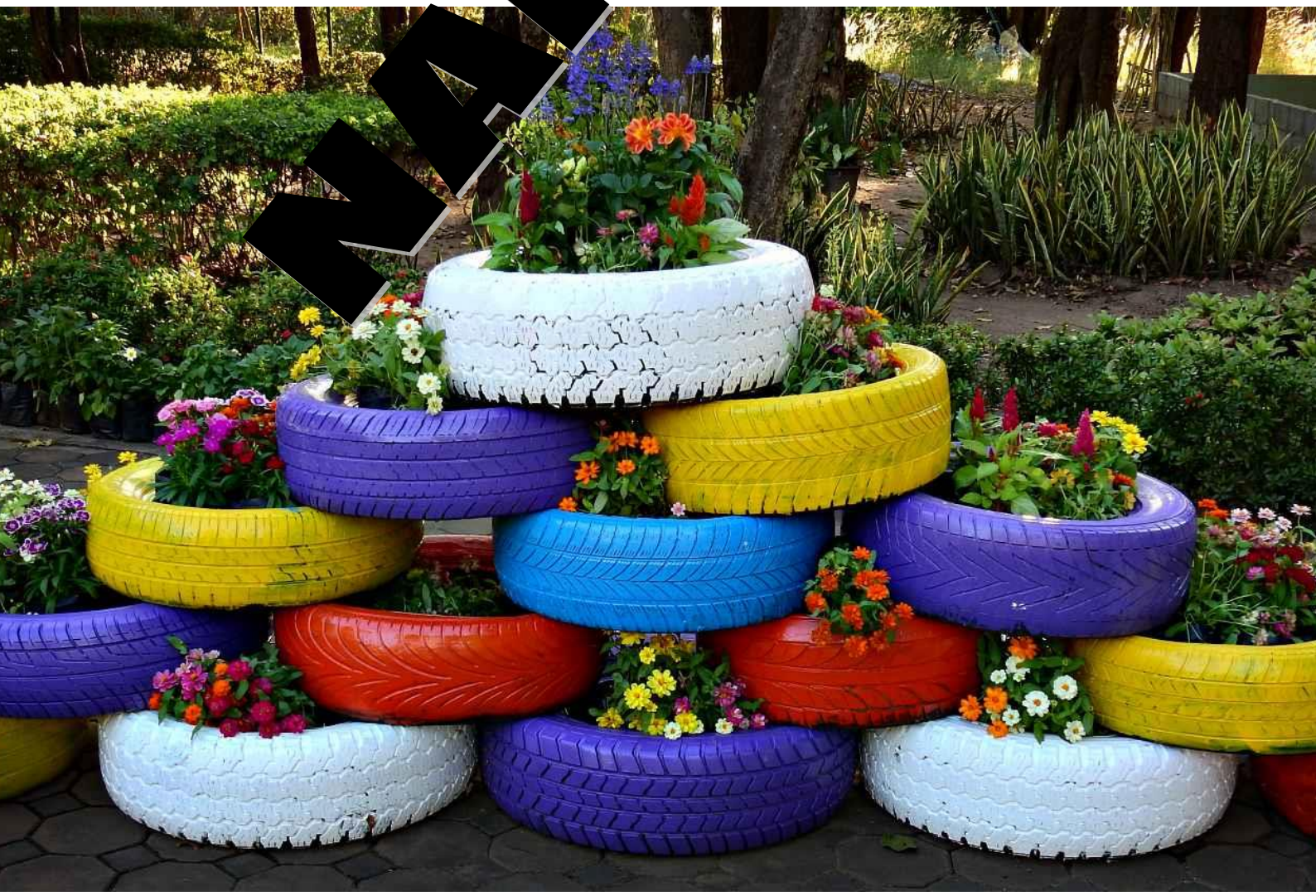

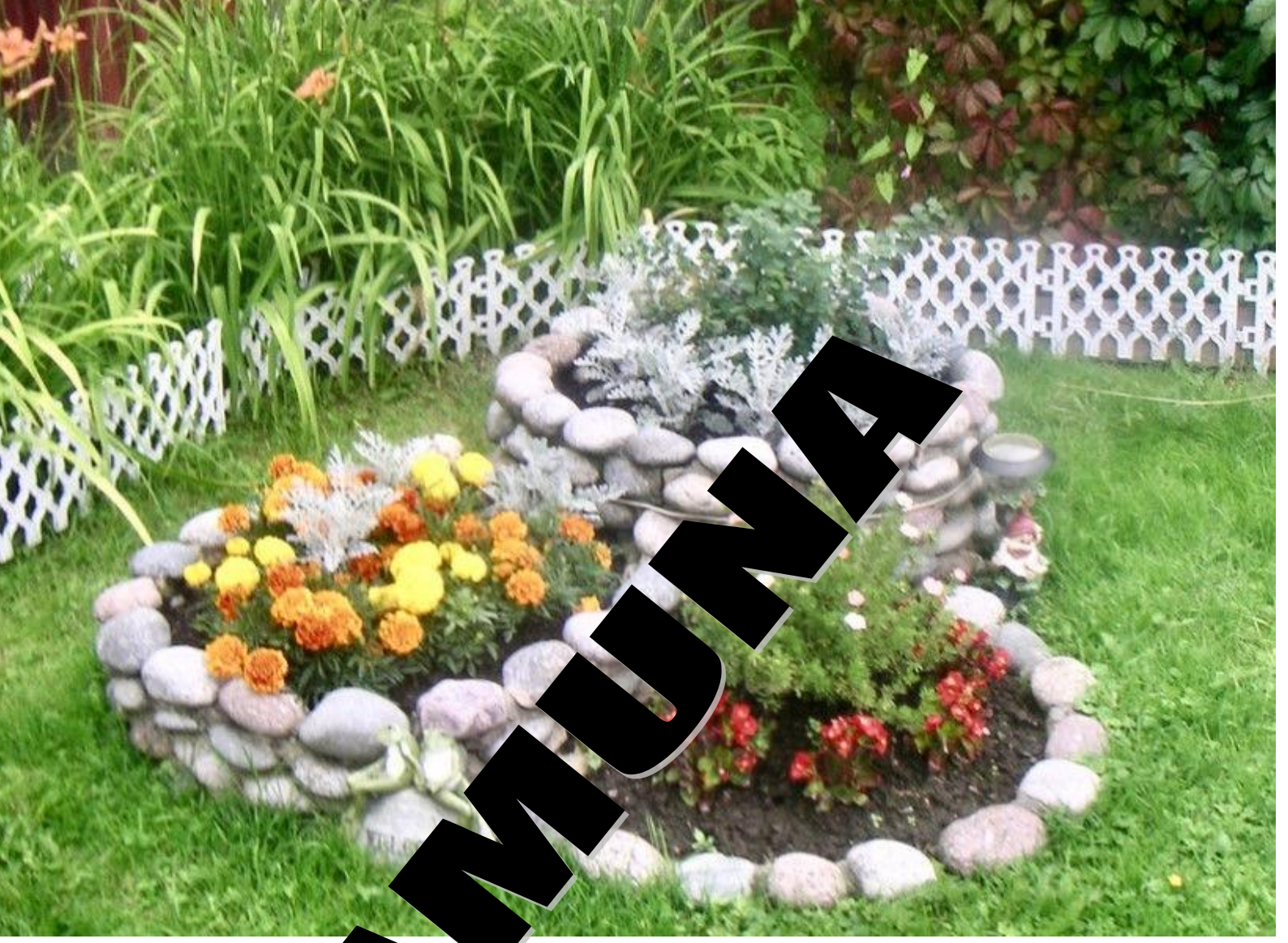
NAMUNA

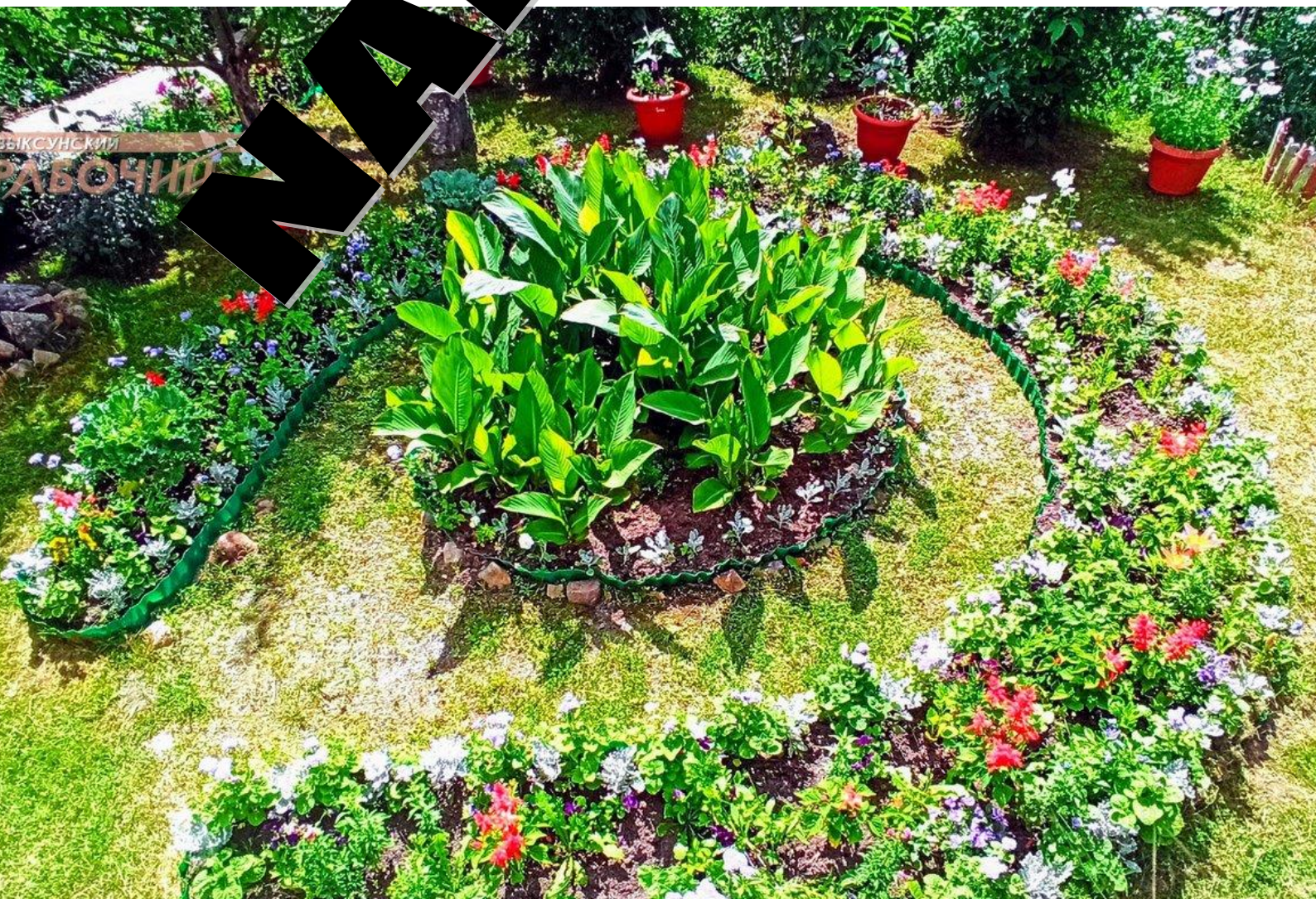

Tasviriy faoliyat

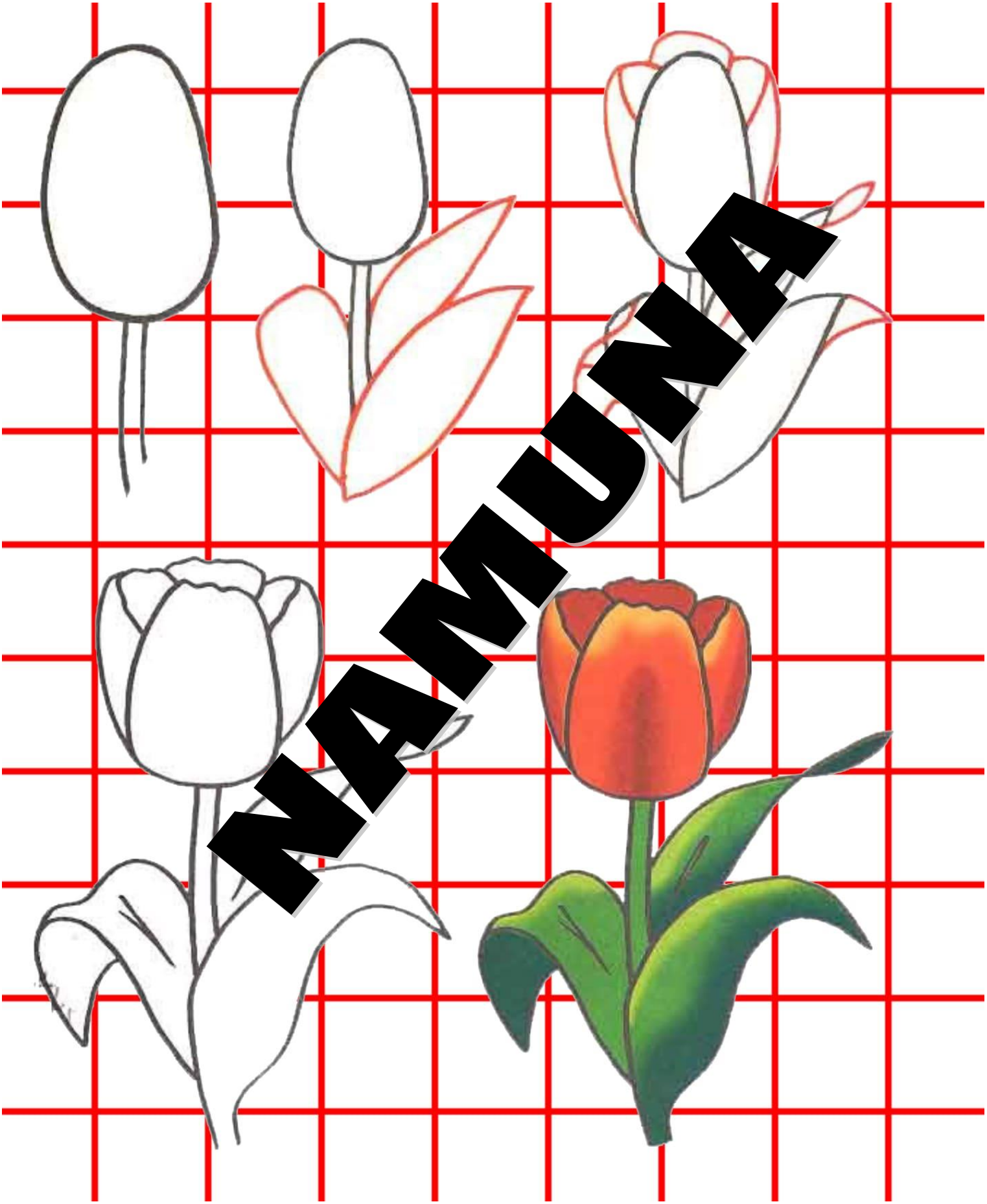

Tasviriy faoliyat

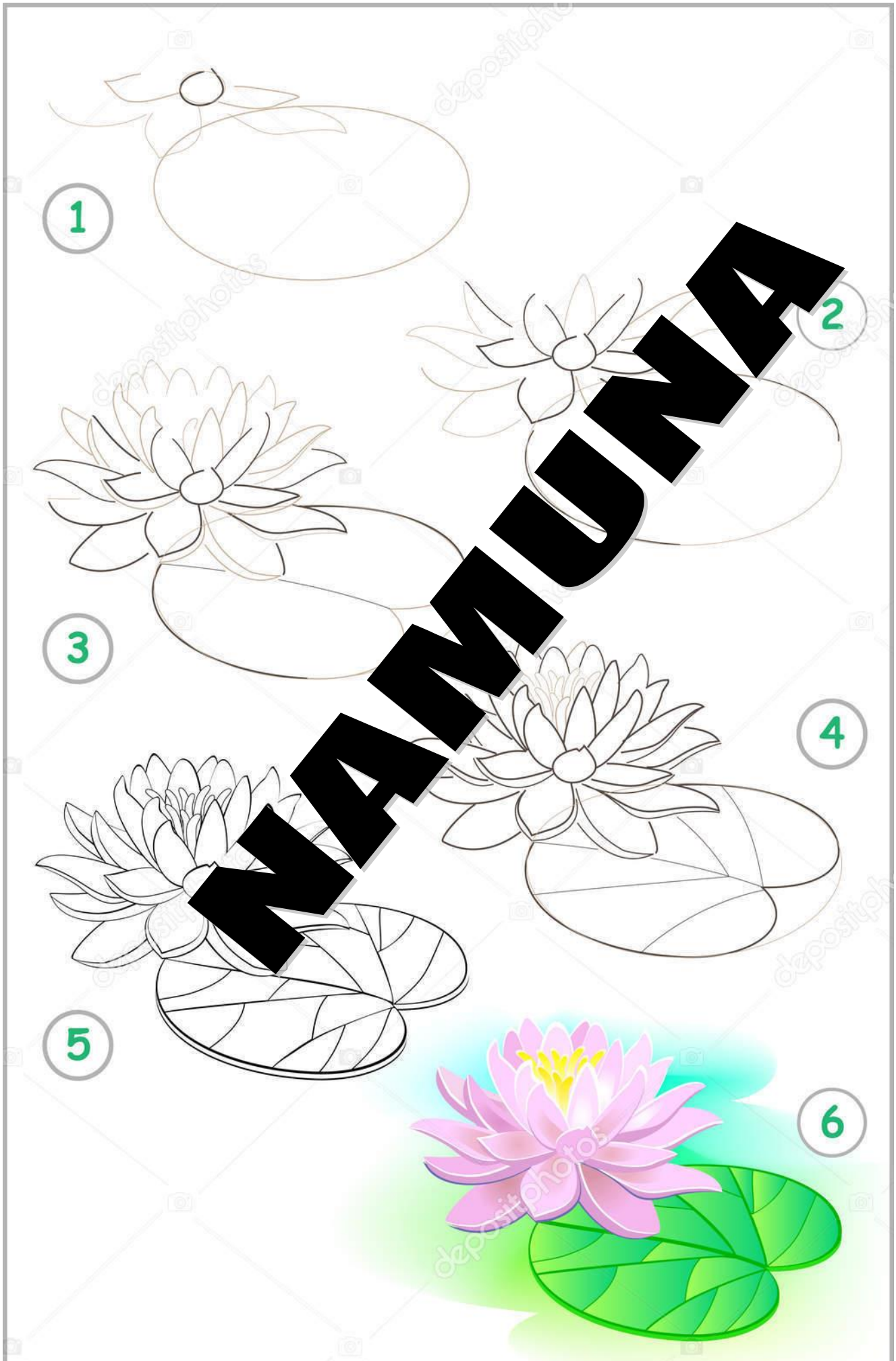

Bo'yash uchun

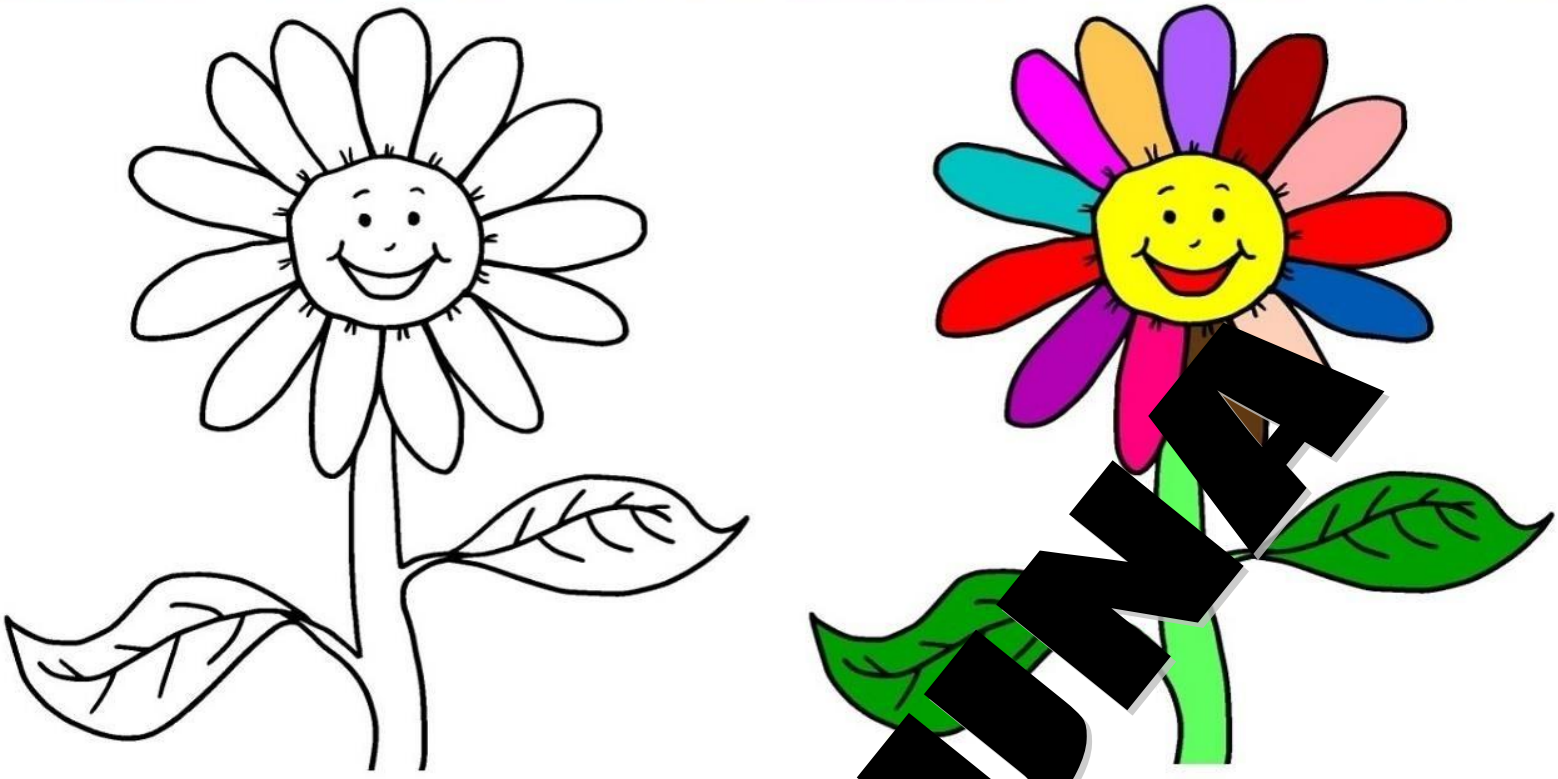

raskraski-razukrazhki.blogspot.co

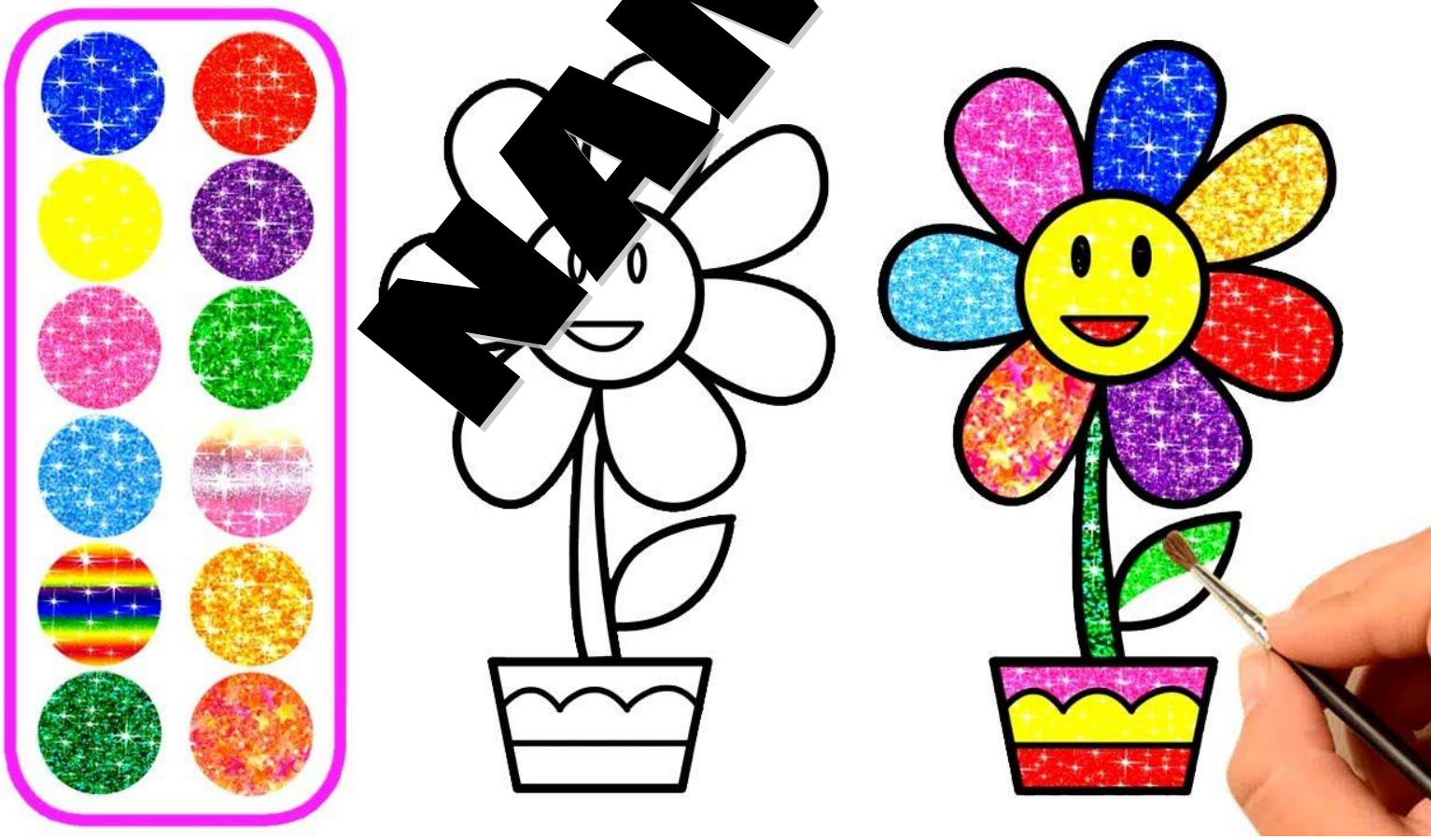

NAMUNA

Bo'yash uchun

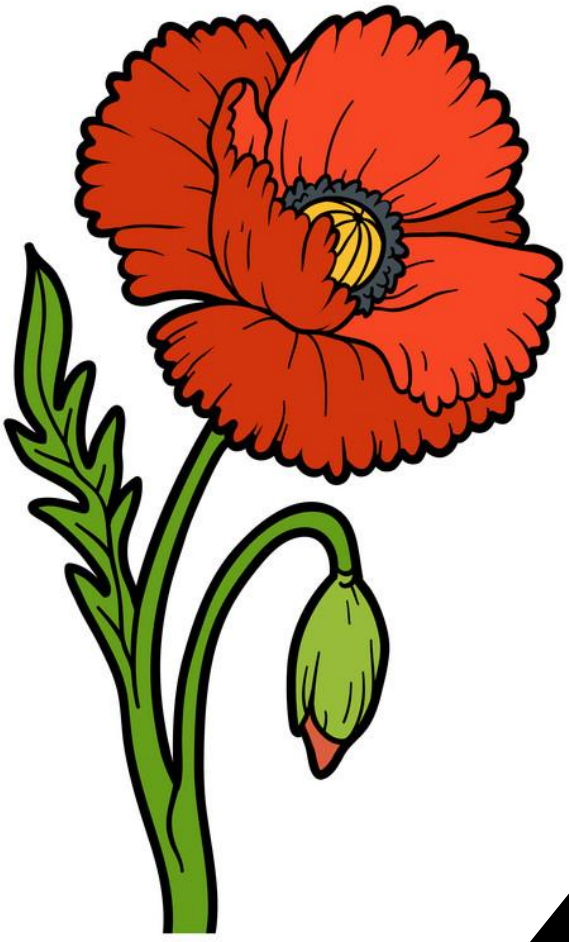

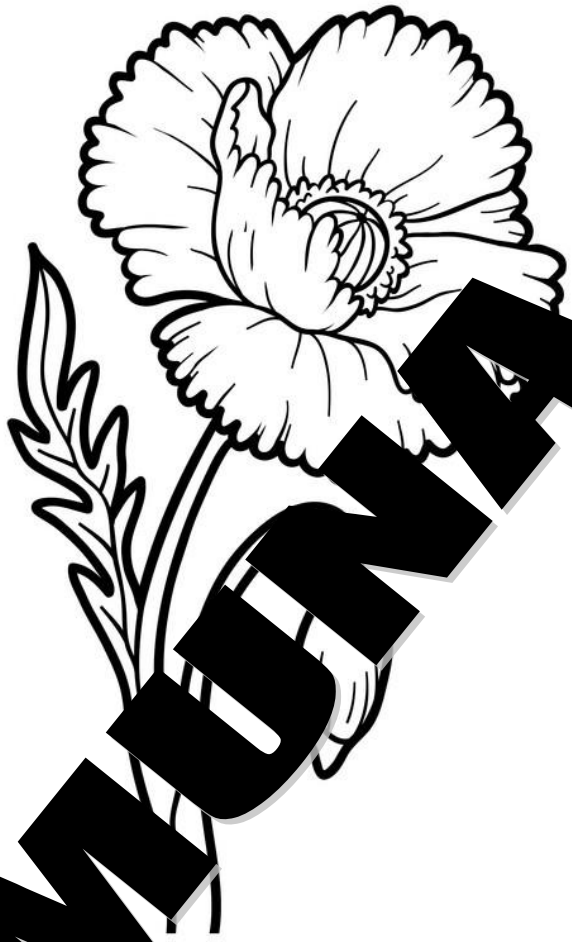

NAMUNA

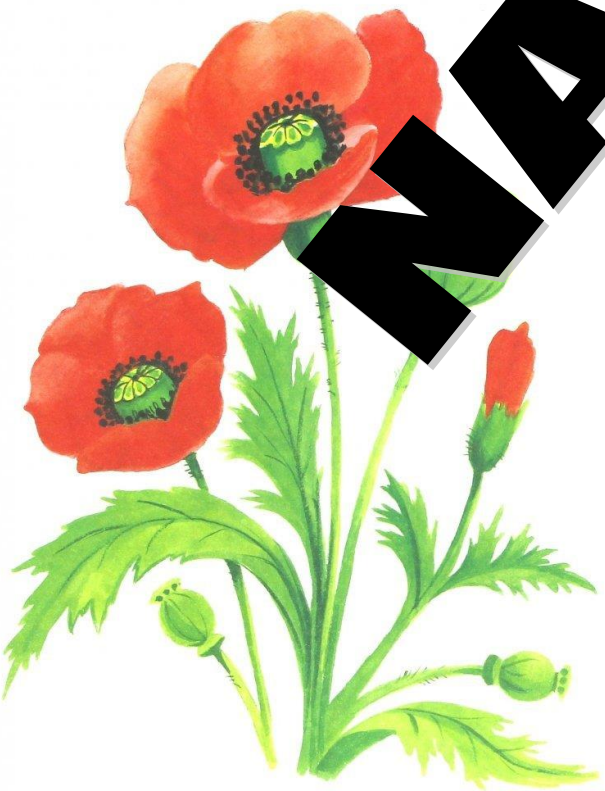

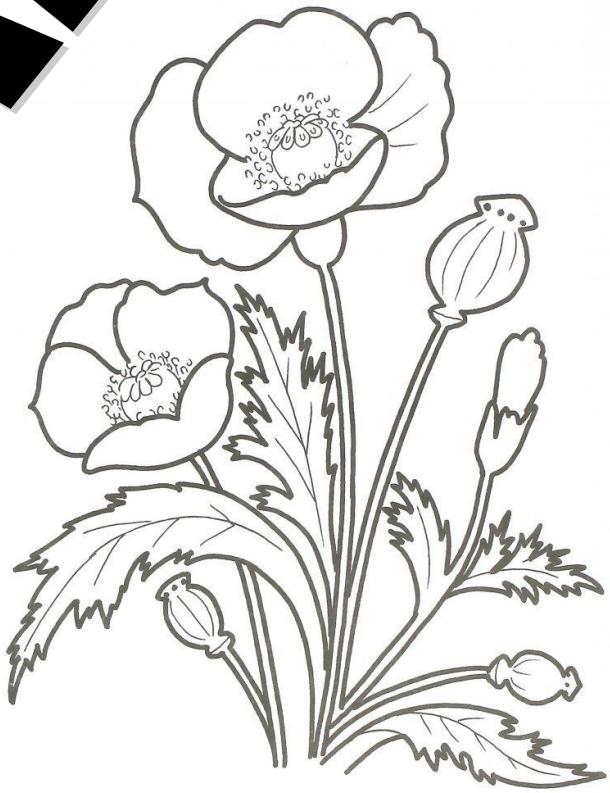

Мак

Matematika

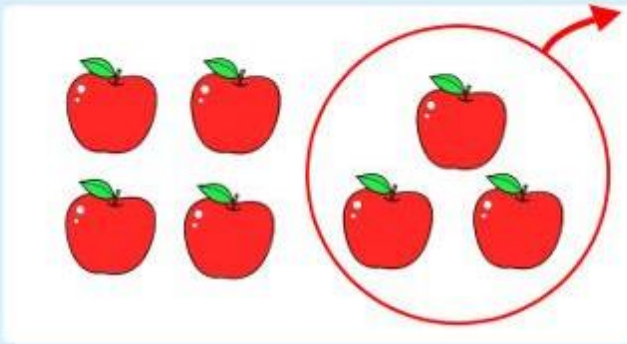

7 − 3 = ☐

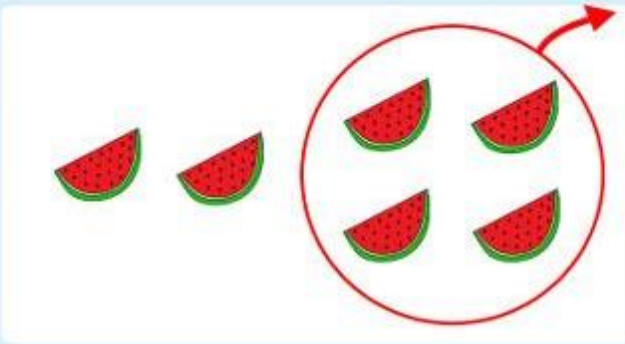

6 − 4 = ☐

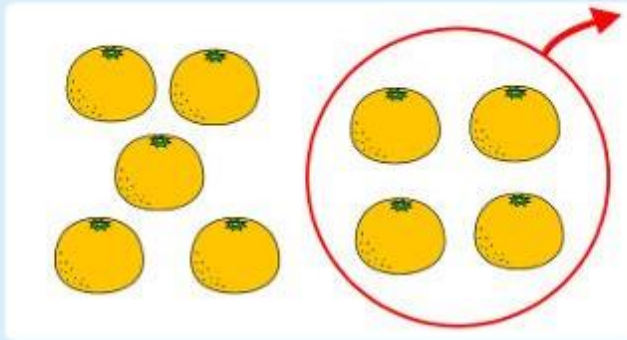

9 − 4 = ☐

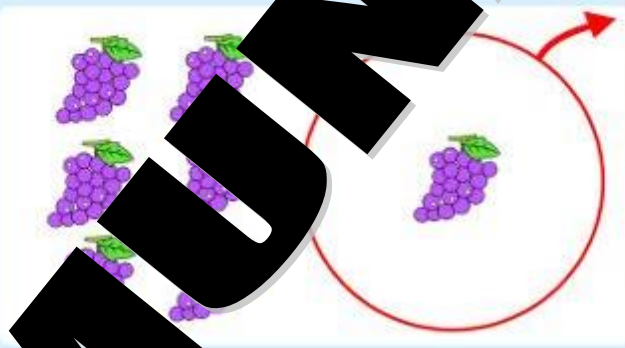

− 1 = ☐

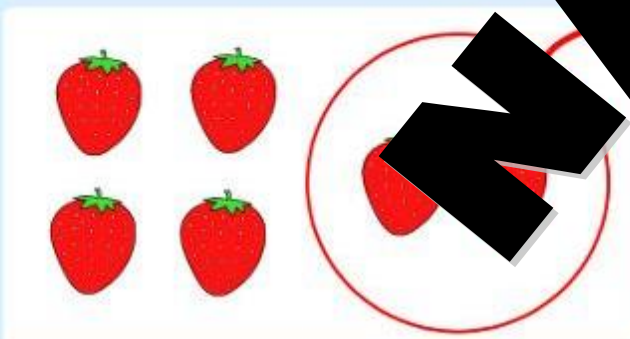

6 − 2 = ☐

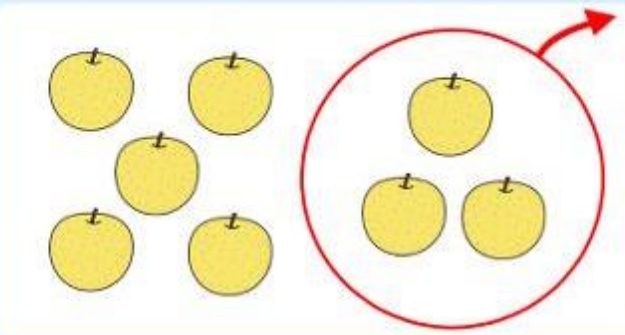

8 − 3 = ☐

NAMUNA

Matematika

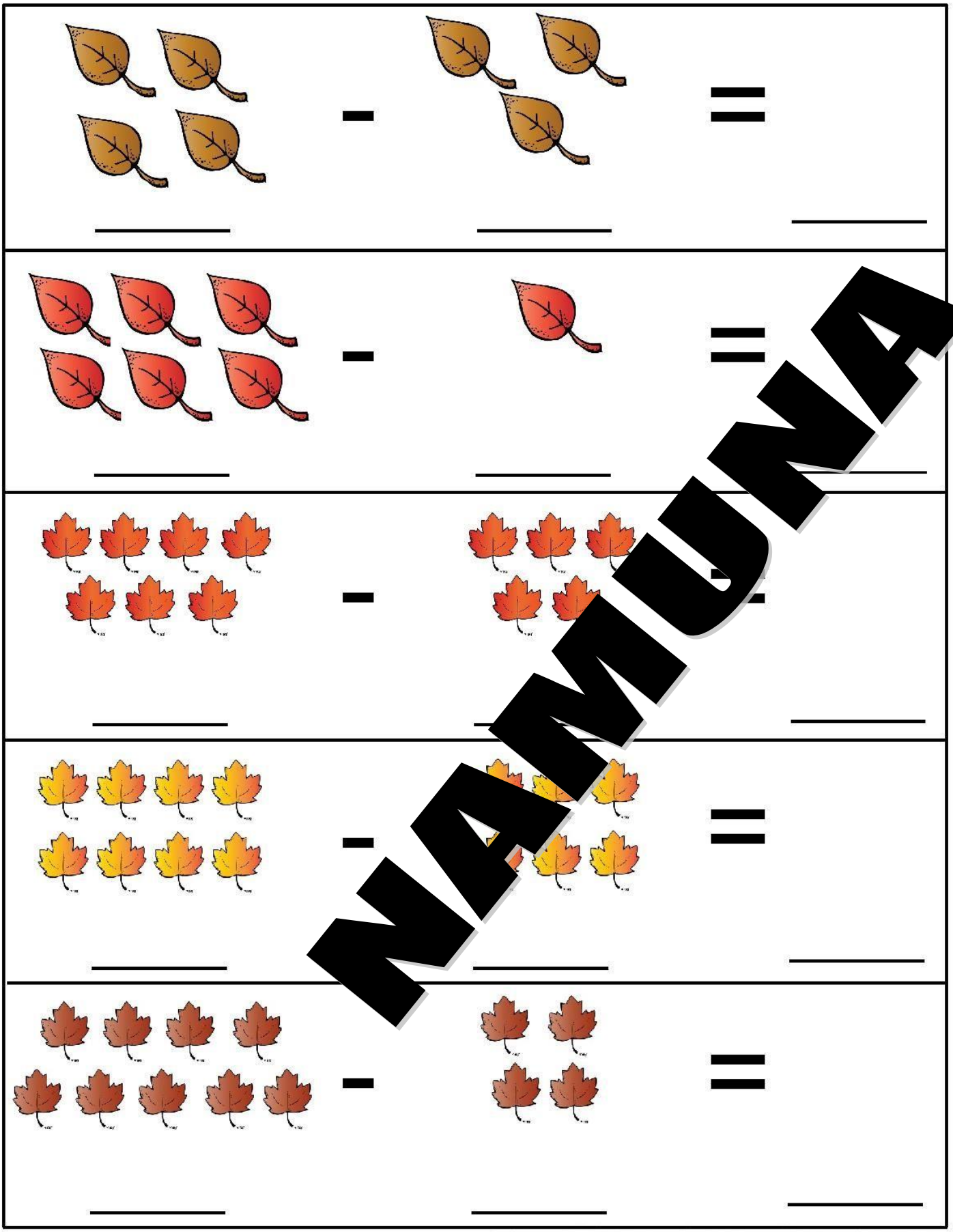

Matematika

SUMAS

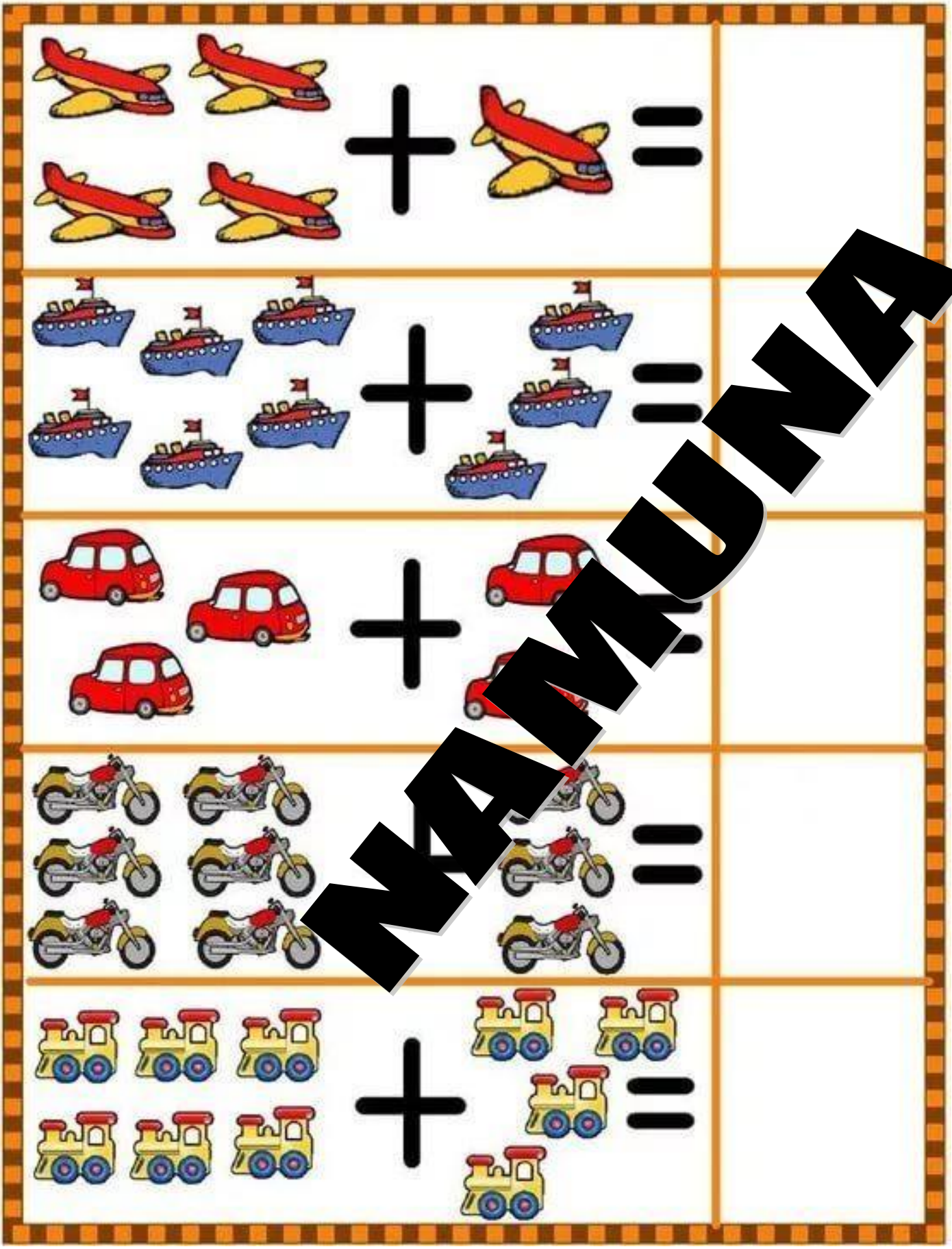

MAMUNA

Qirqish uchun

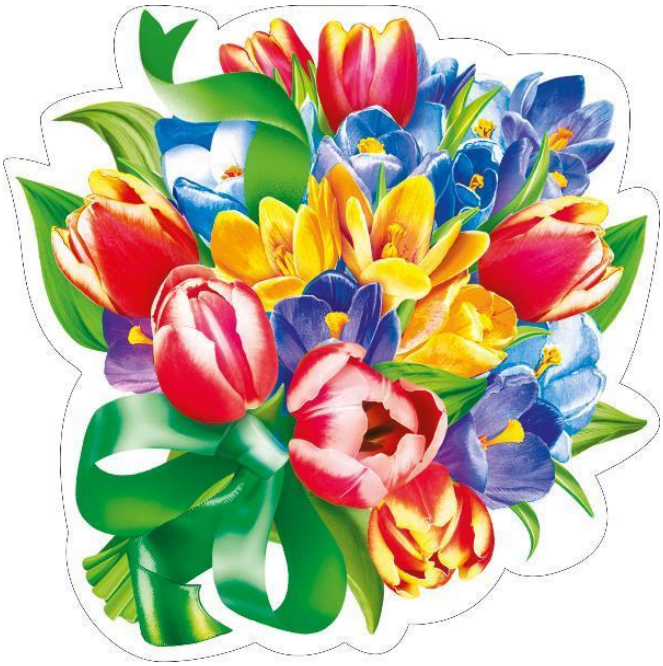

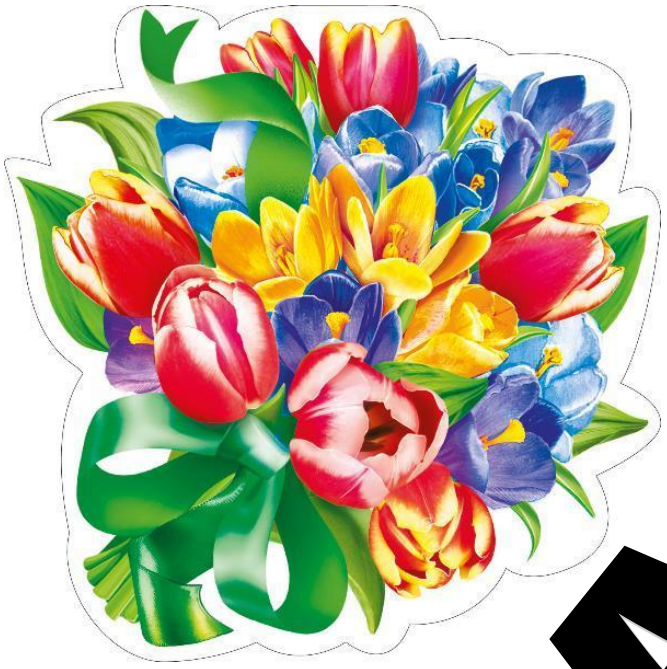

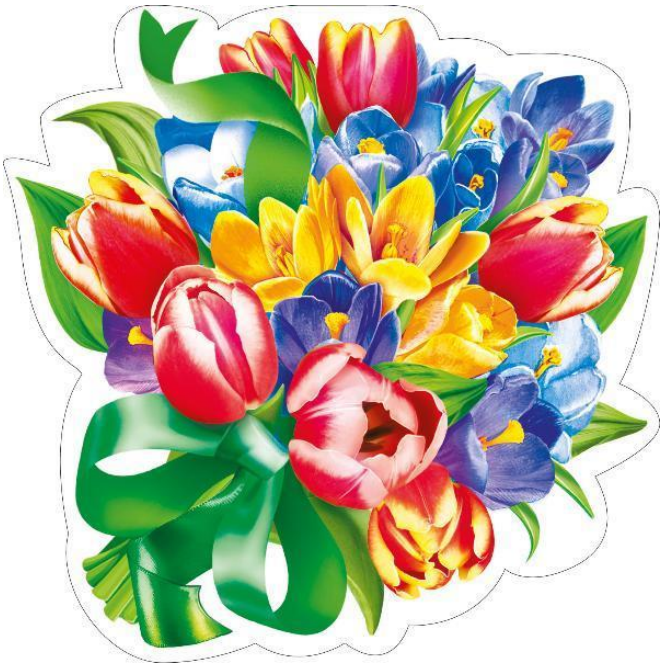

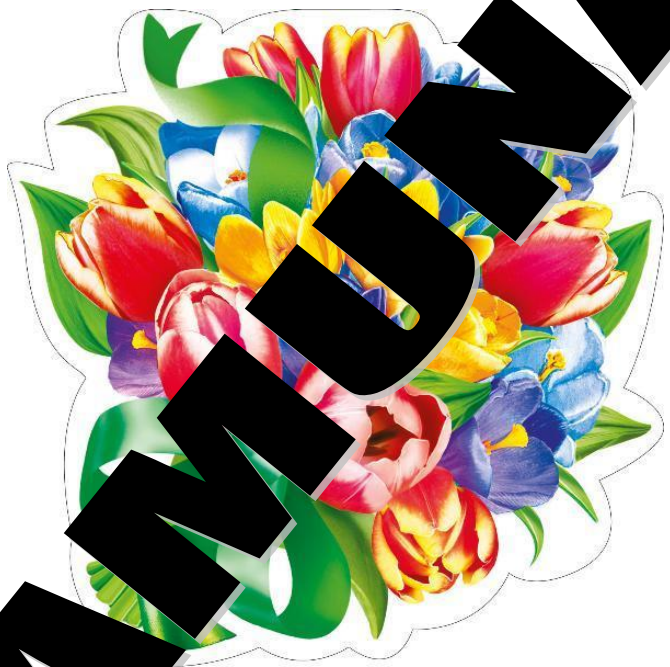

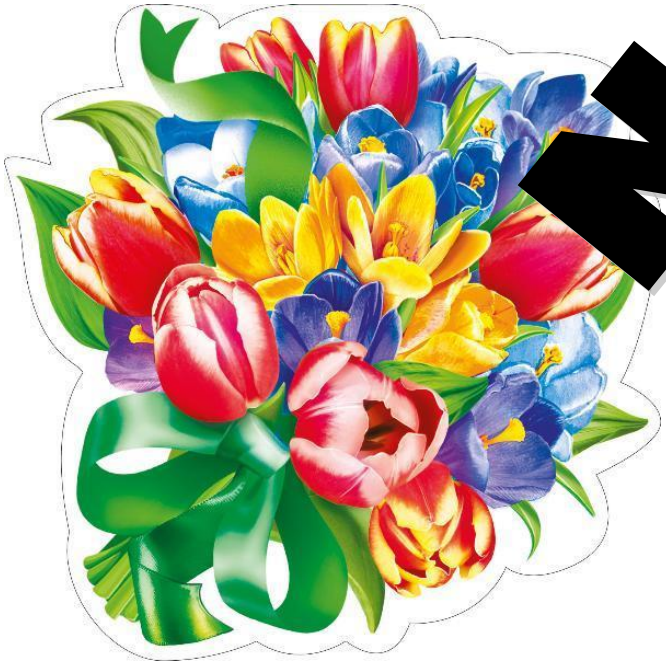

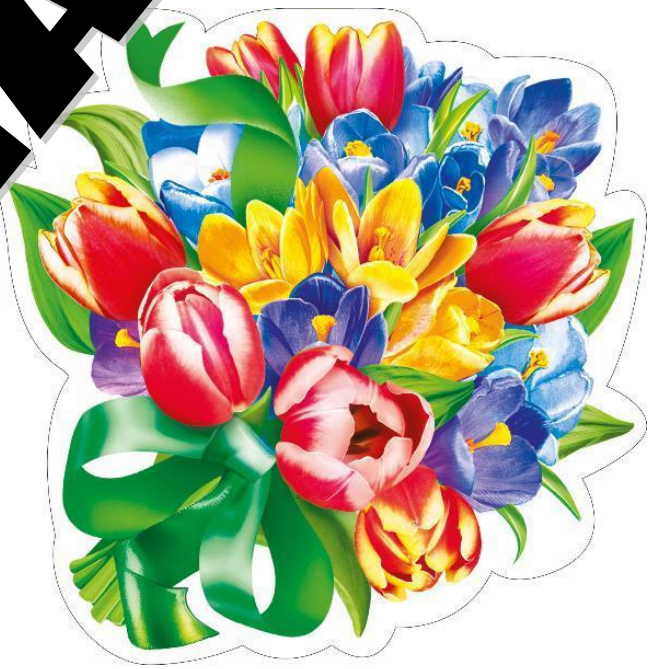

NAMUNA

Qirqish uchun

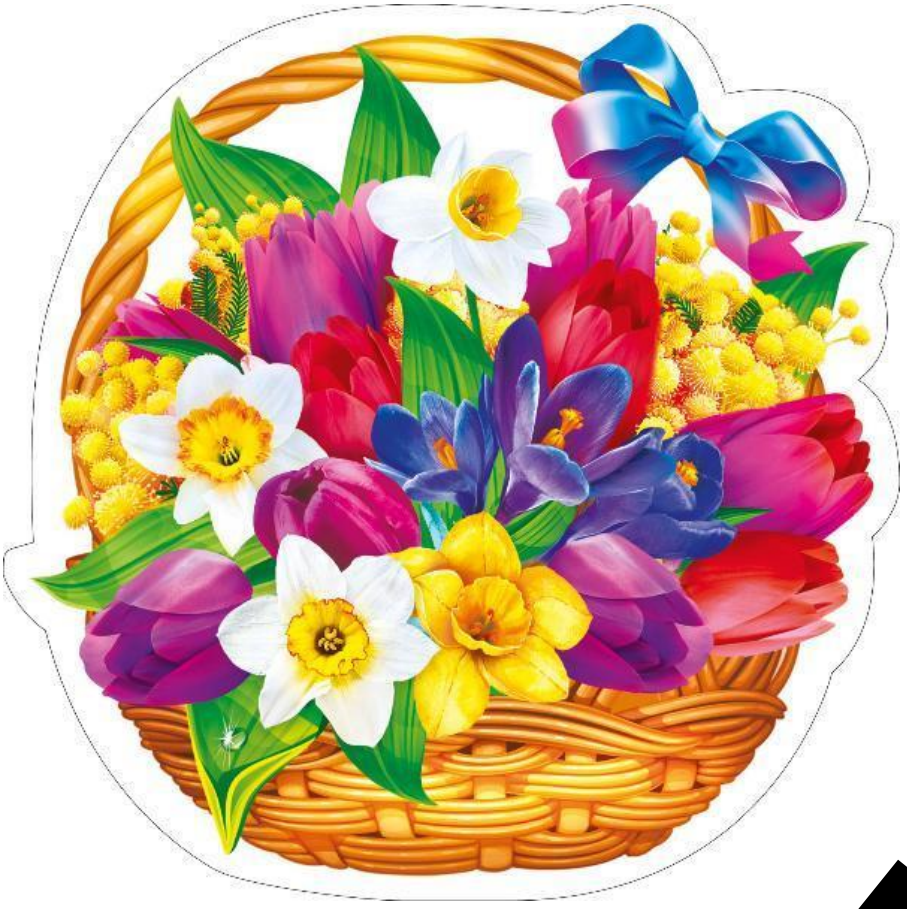

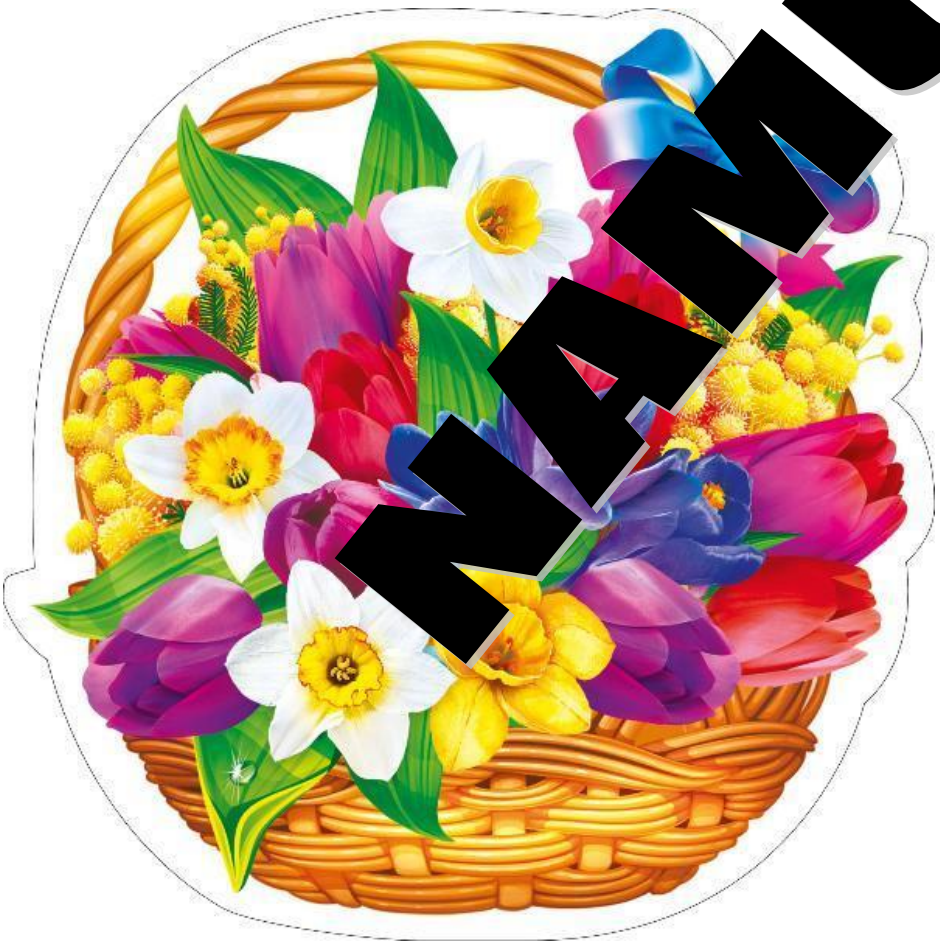

NAMUNA

Farqini top

Найди отличие.

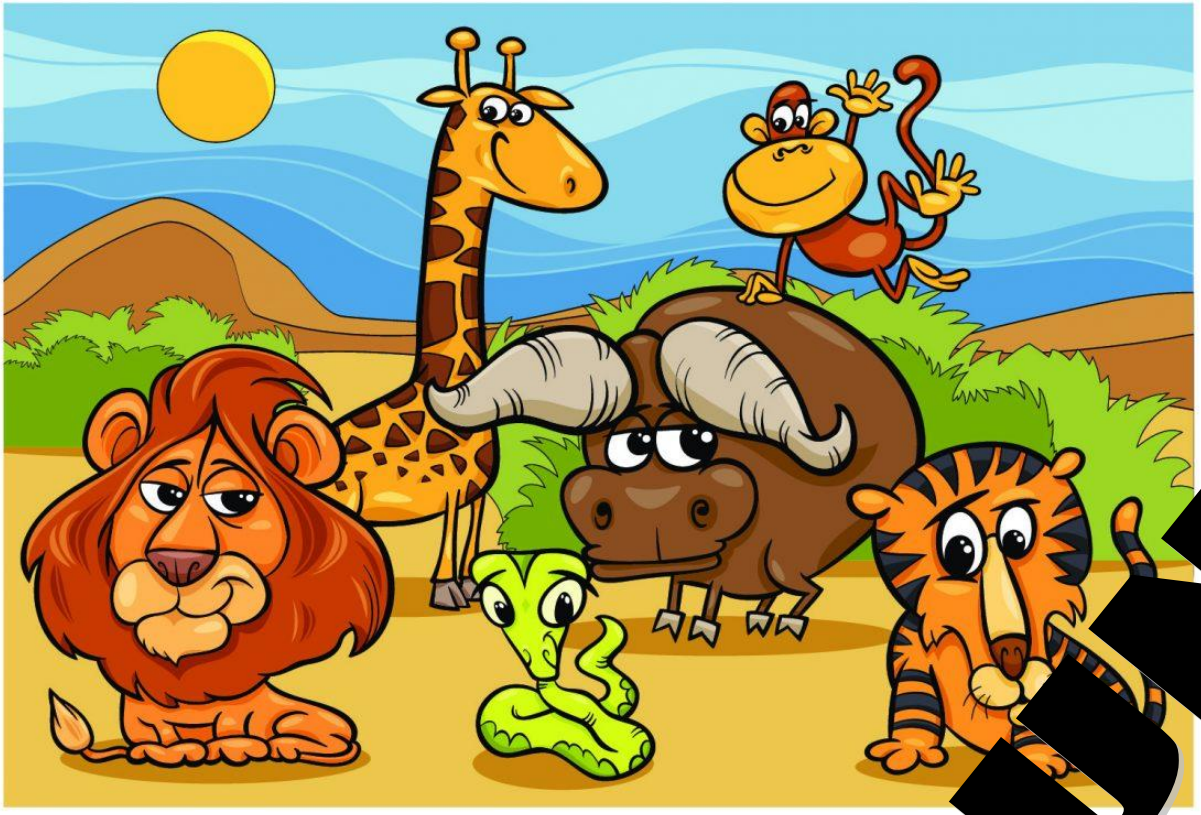

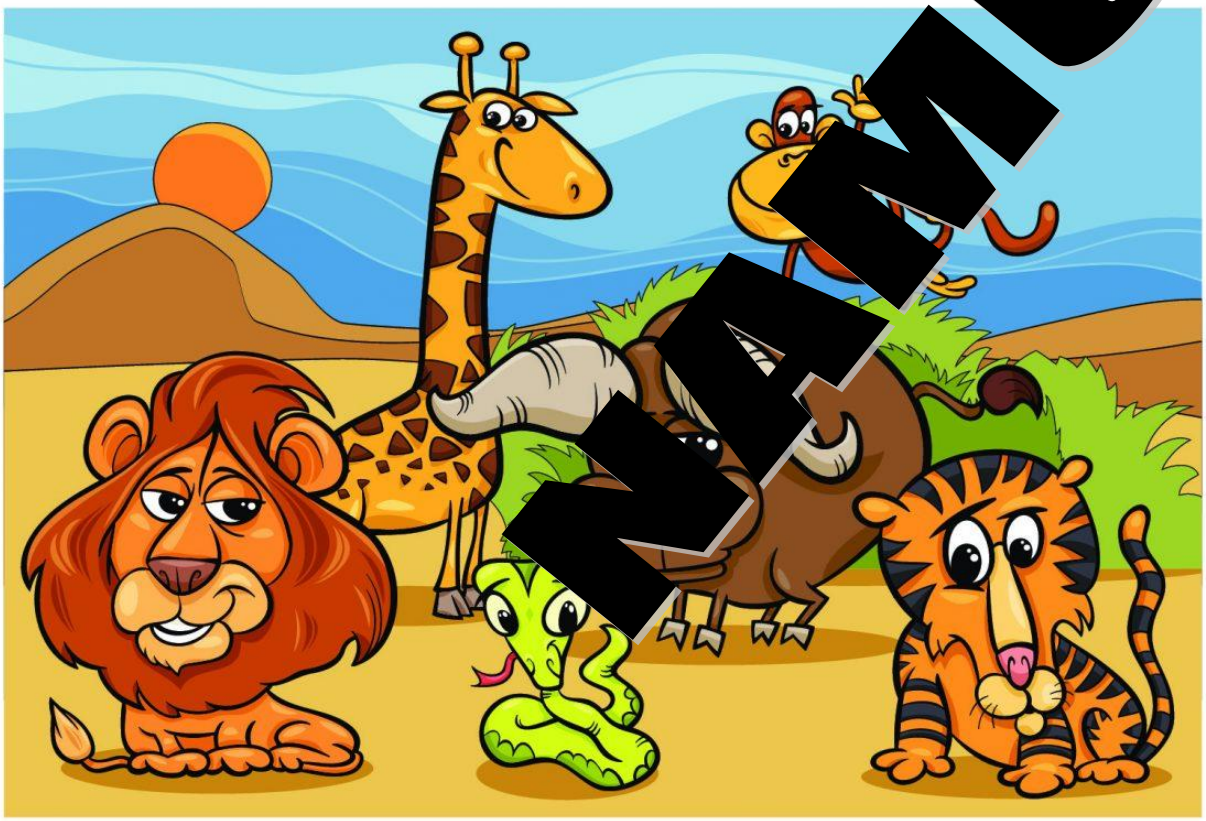

Найди 10 отличий между двумя картинками.

NAMUNA

Farqini top

Найди отличие.

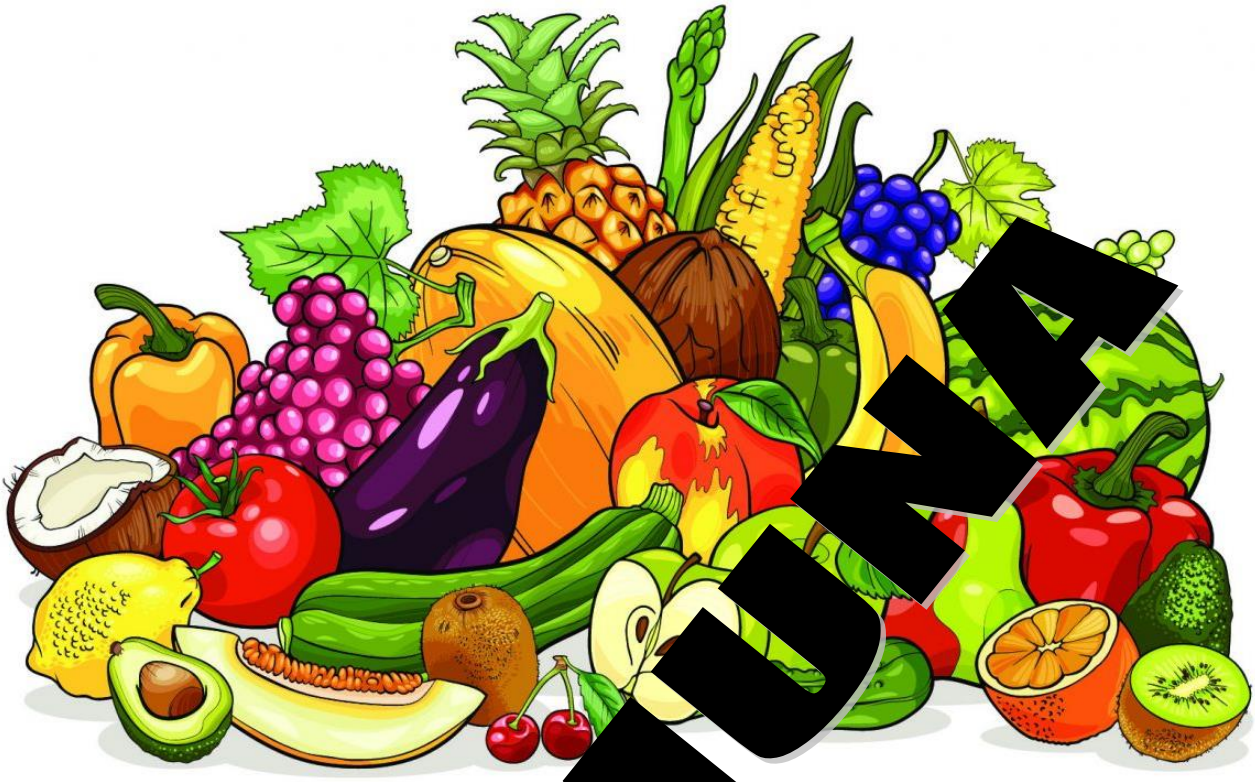

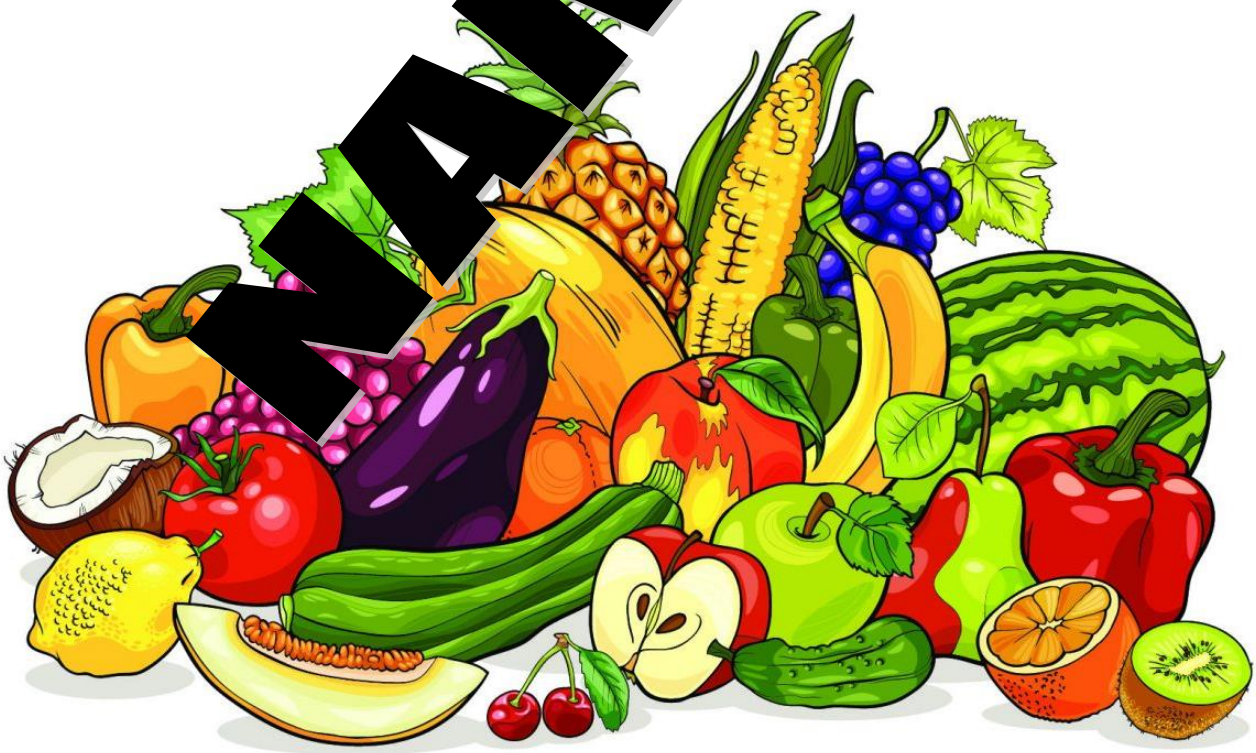

Найди 10 отличий между двумя картинками.

MAMUNA

O'rnini top!

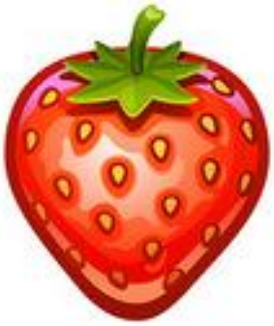

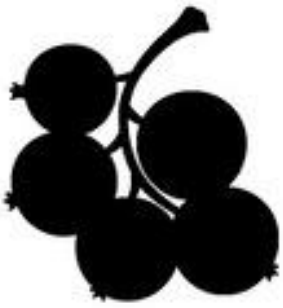

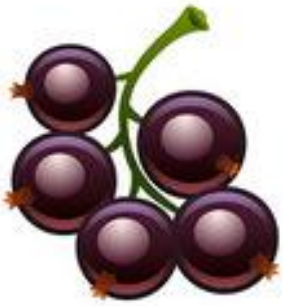

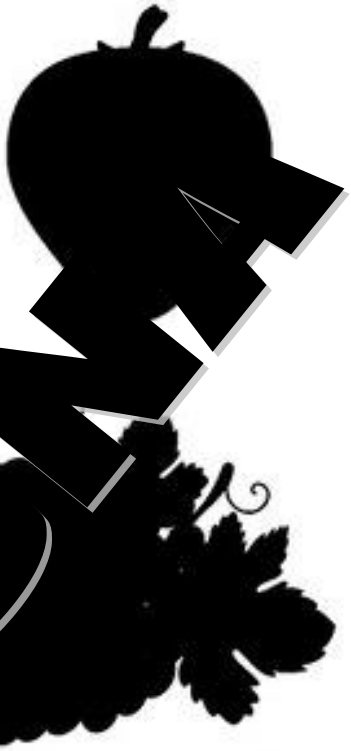

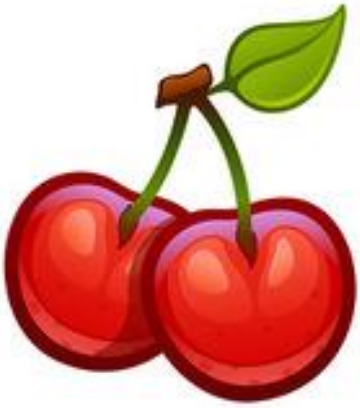

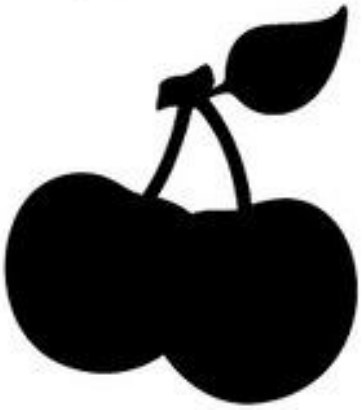

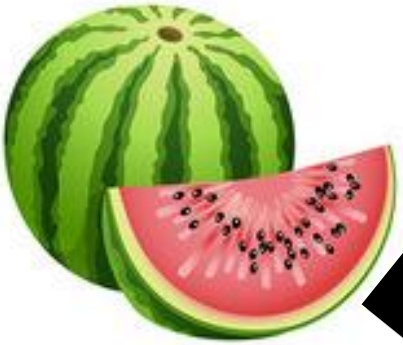

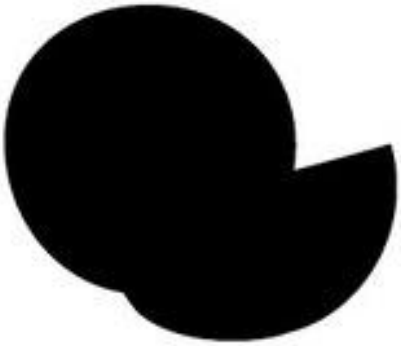

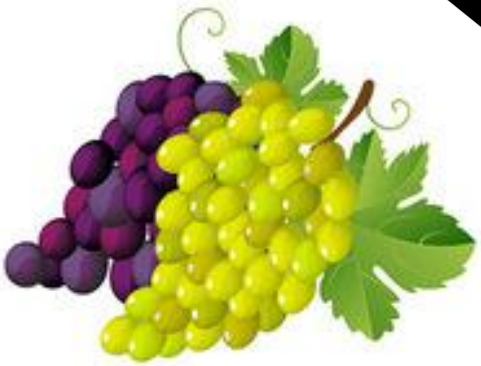

Найди тень

МамАнуа

O'rnini top!

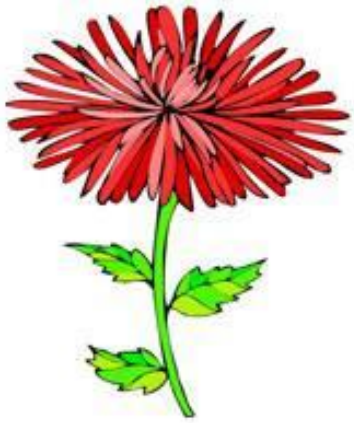

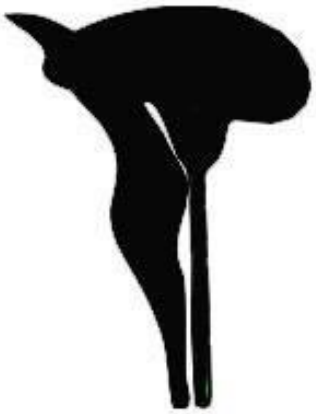

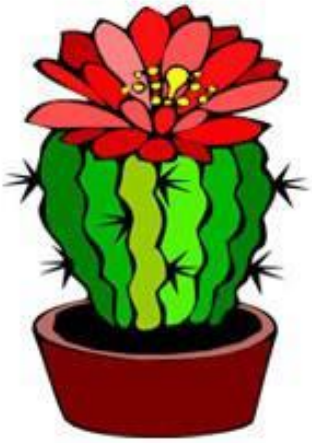

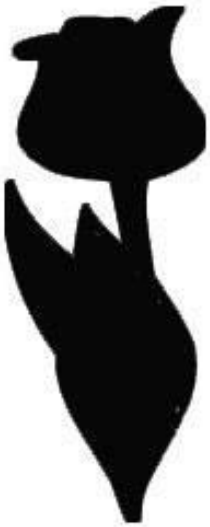

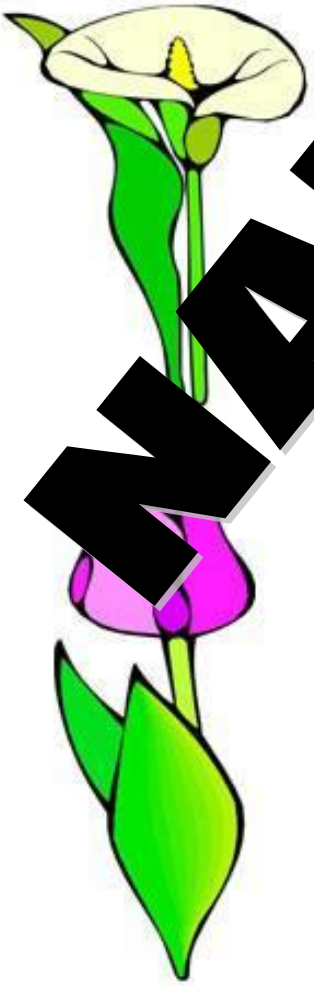

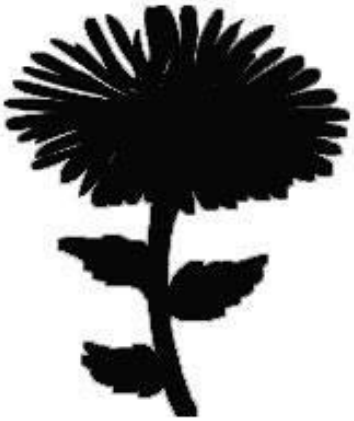

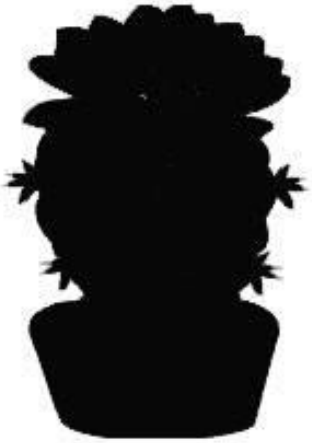

NAMUNA

Applikatsiya

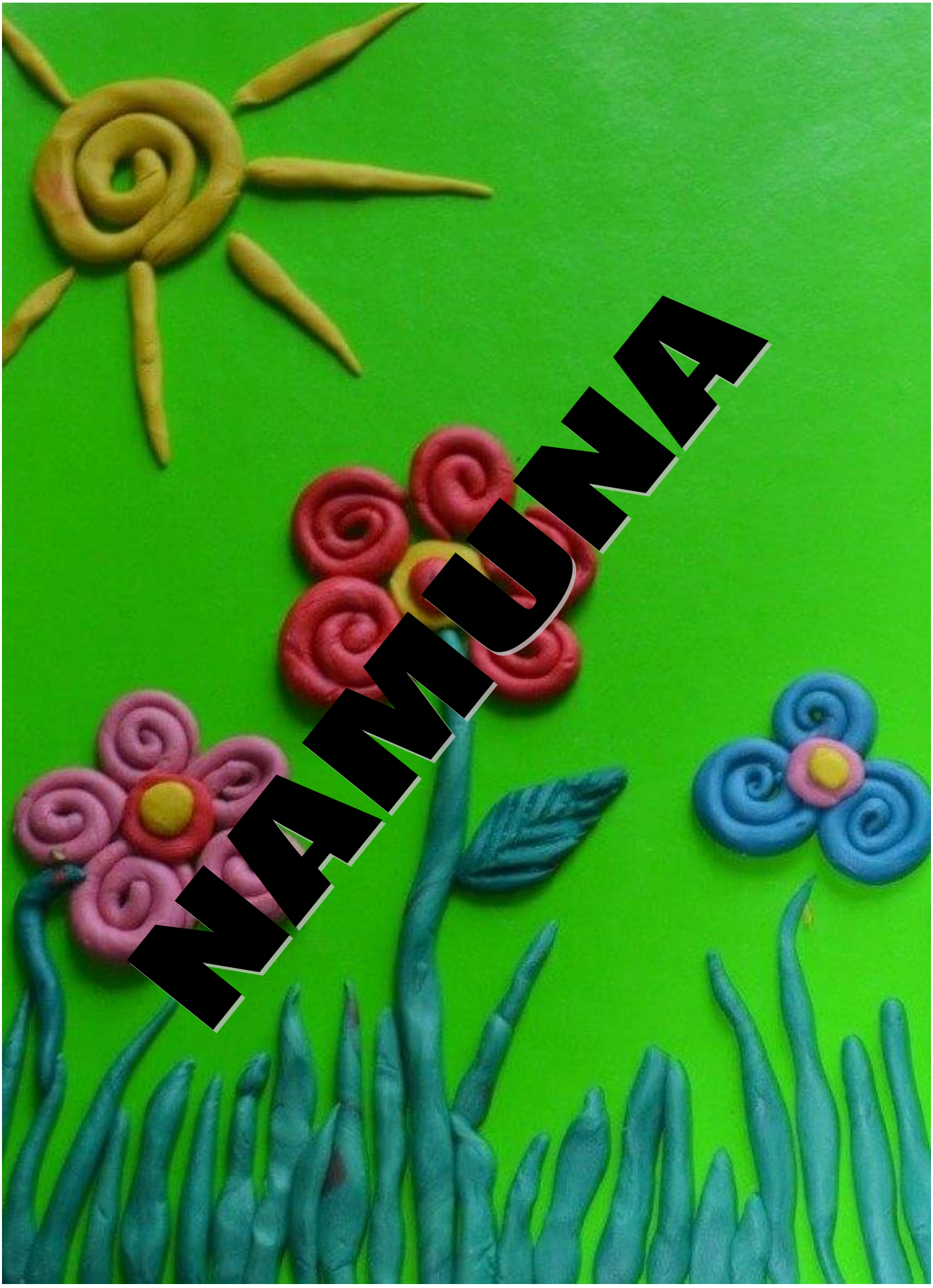

Applikatsiya

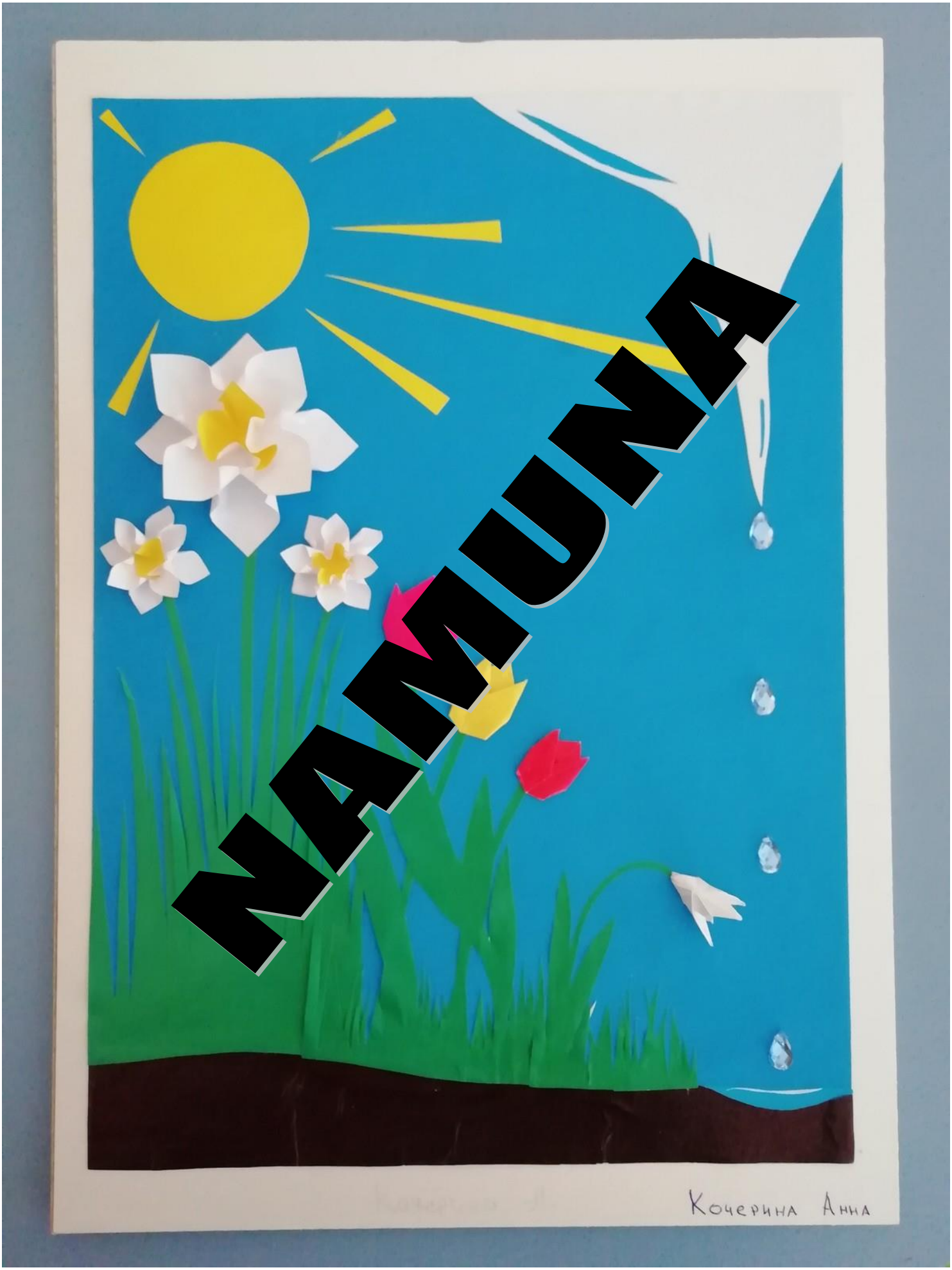

Rag'bat kartochkalari

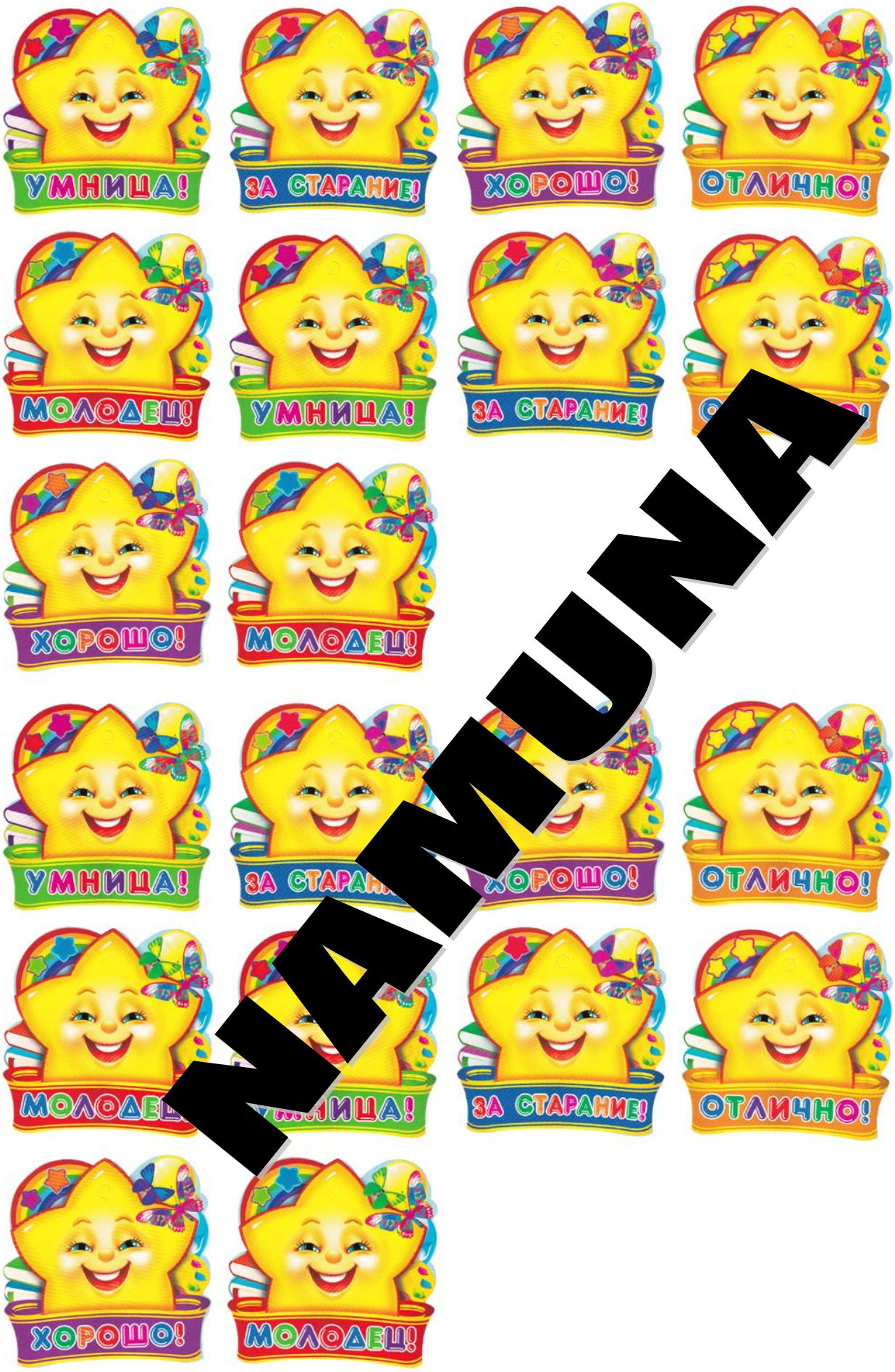

NAMUNA