veb-saytimiz: Zokirjon.com

Hujjat Word variantda beriladi.

Zokirjon Admin bilan

+99890-530-88-18 nomerga murojaat qilishingiz jek456 izlab telegramga yozishingiz yoki shu nomerdagi telegram orqali bog‘lanishingiz so‘raladi.

Telegramda murojaatingizga o‘z vaqtida javob beriladi

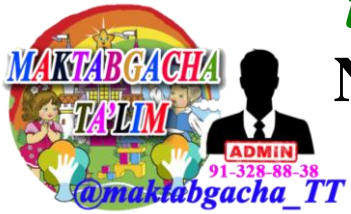

Kichik guruhlarga avgust oyi 4-hafta “Zavqli yoz” mavzusida tayyorlangan ko‘rgazmani to‘liq holda olish uchun telegramdan yozing.

Narxi: 5 ming so‘m

Telegram kanalimiz:

@maktabgacha_tt

To‘lov uchun: UZCARD *880*9860230104973329*summa#

Nabiyev Zokirjon plastik egasi

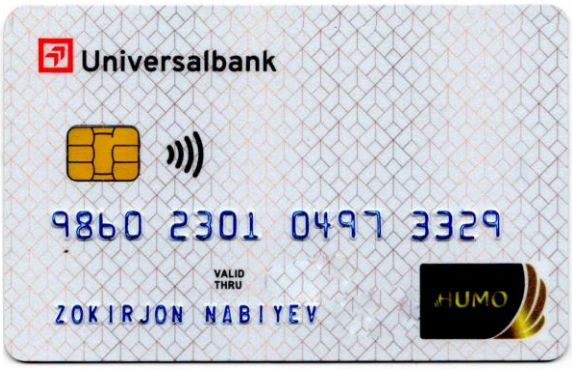

DIQQAT!!!

Sizga bu OMONAT qilib beriladi.

To‘liq holda olganingizdan so‘ng:

Faqat o‘zingiz uchun foydalaning.

Hech kimga bermang hattoki eng yaqin insoningizga ham.

Internet orqali veb-saytlarga joylamang.

Kanal va gruppalarga tarqatmang.

OMONATGA HIYONAT QILMANG.

Avgust

OY MAVZUSI:

QUVNOQ VA SOG'LOM BOLALAR

KICHIK GURUH

4-HAFTA

Zavqli yoz

NAMUNA

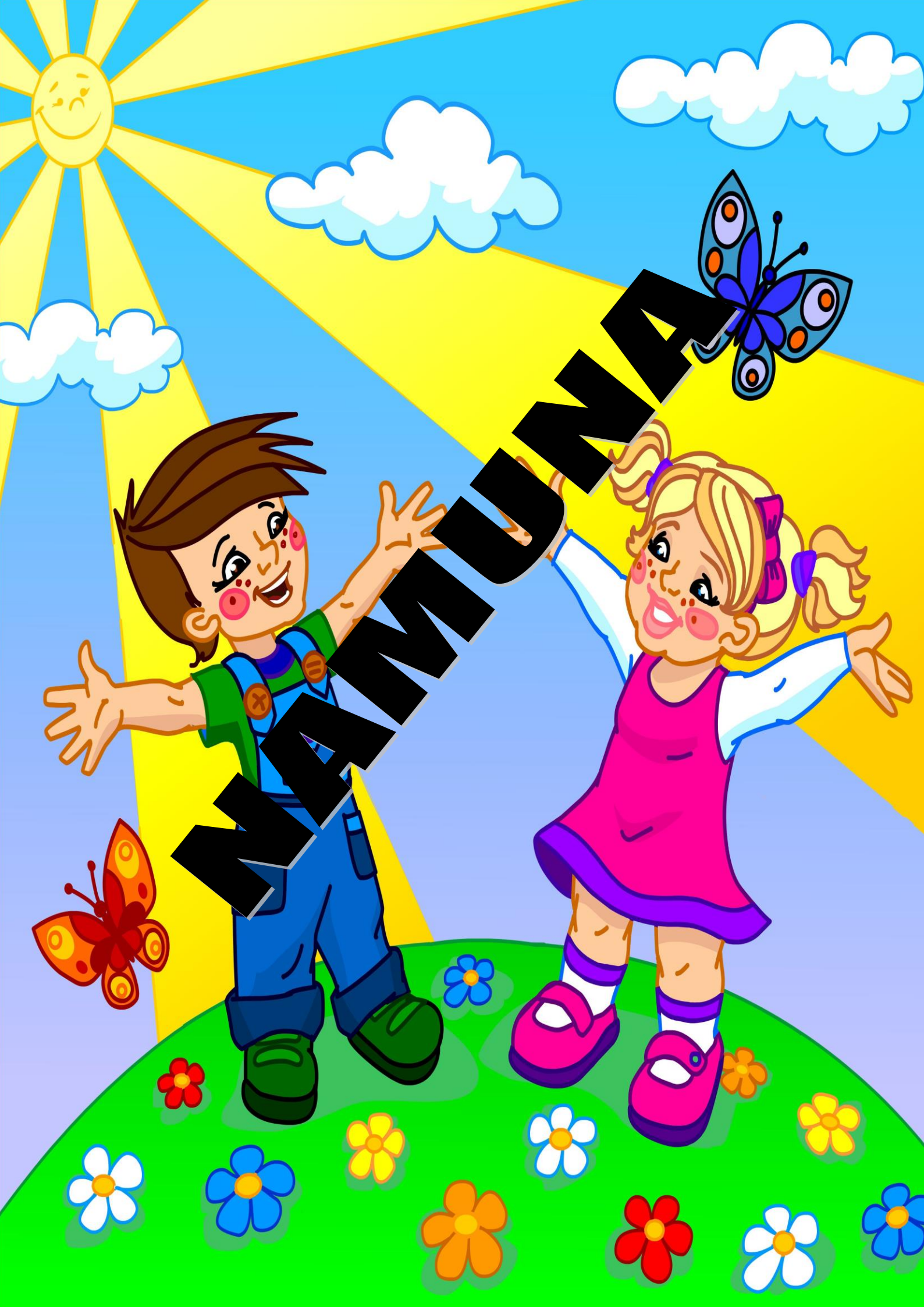
MAMUNA

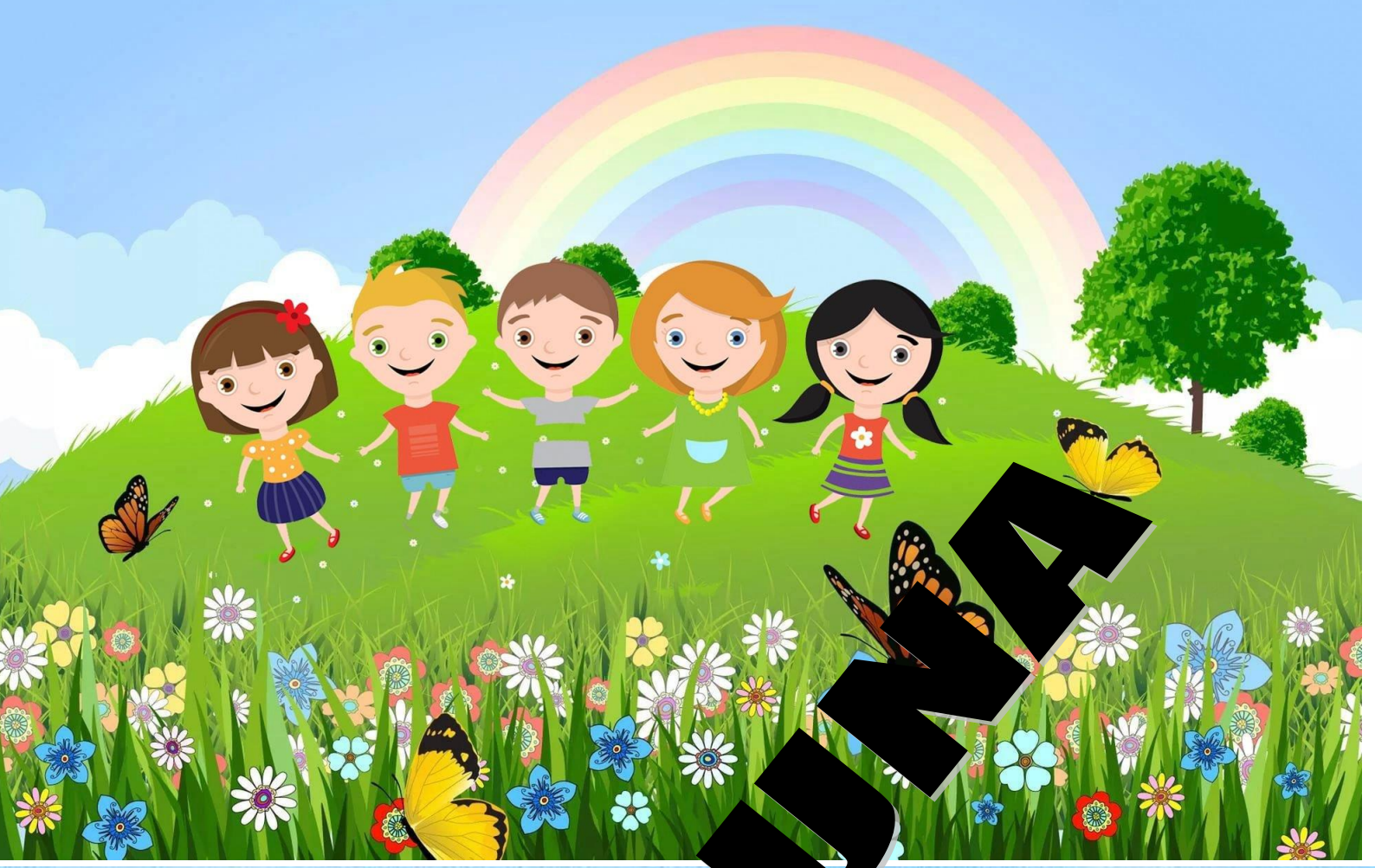

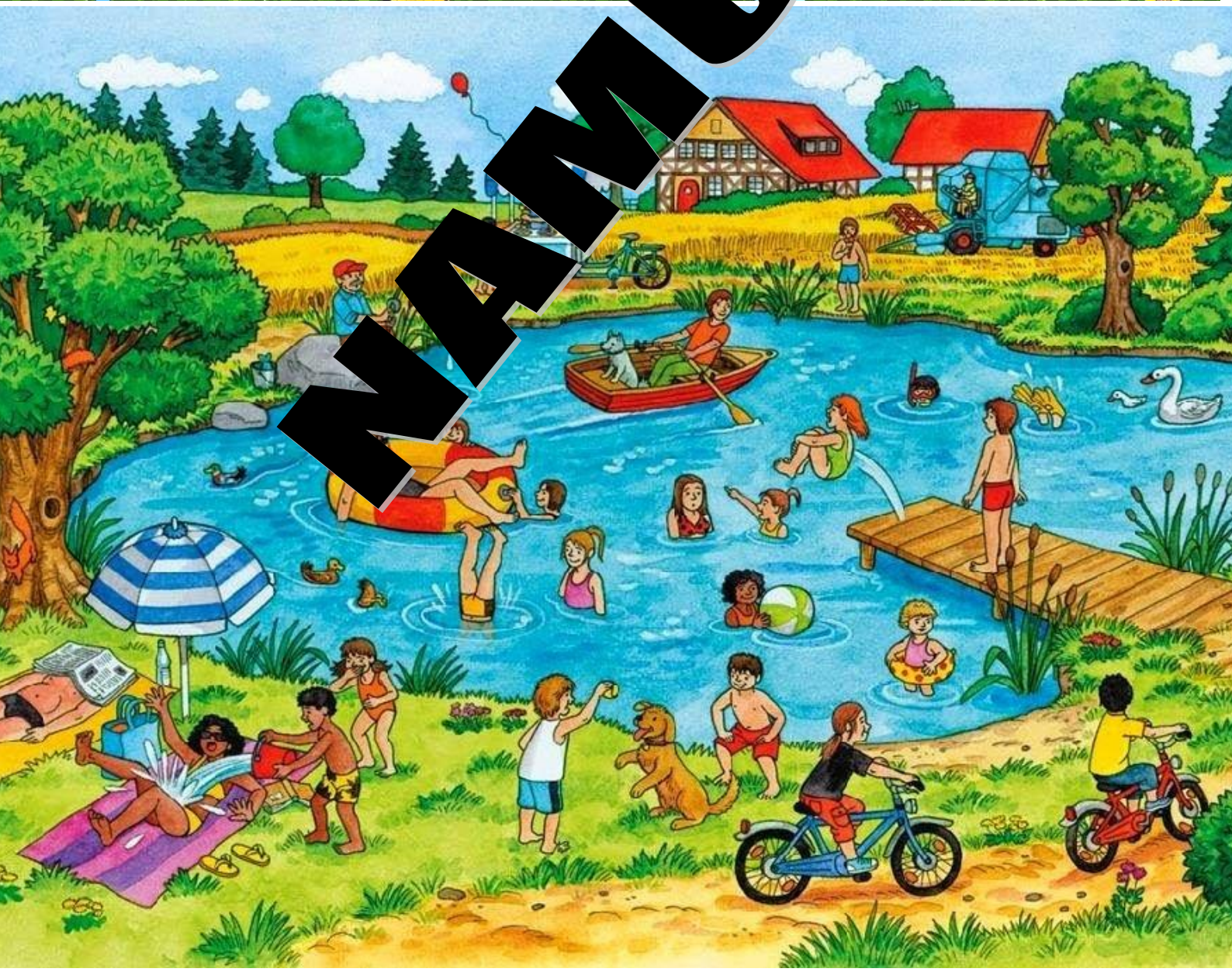

NAMUNA

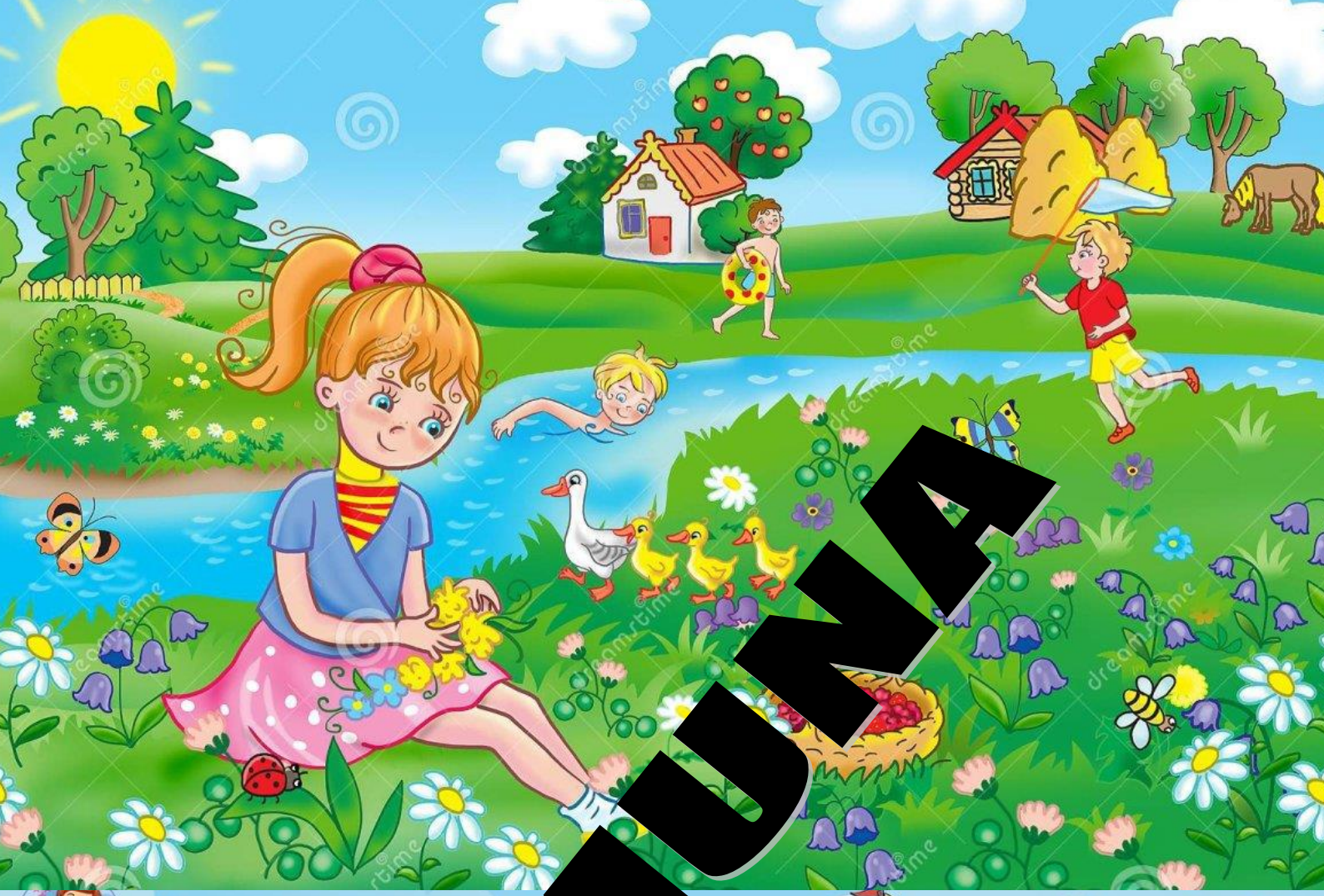

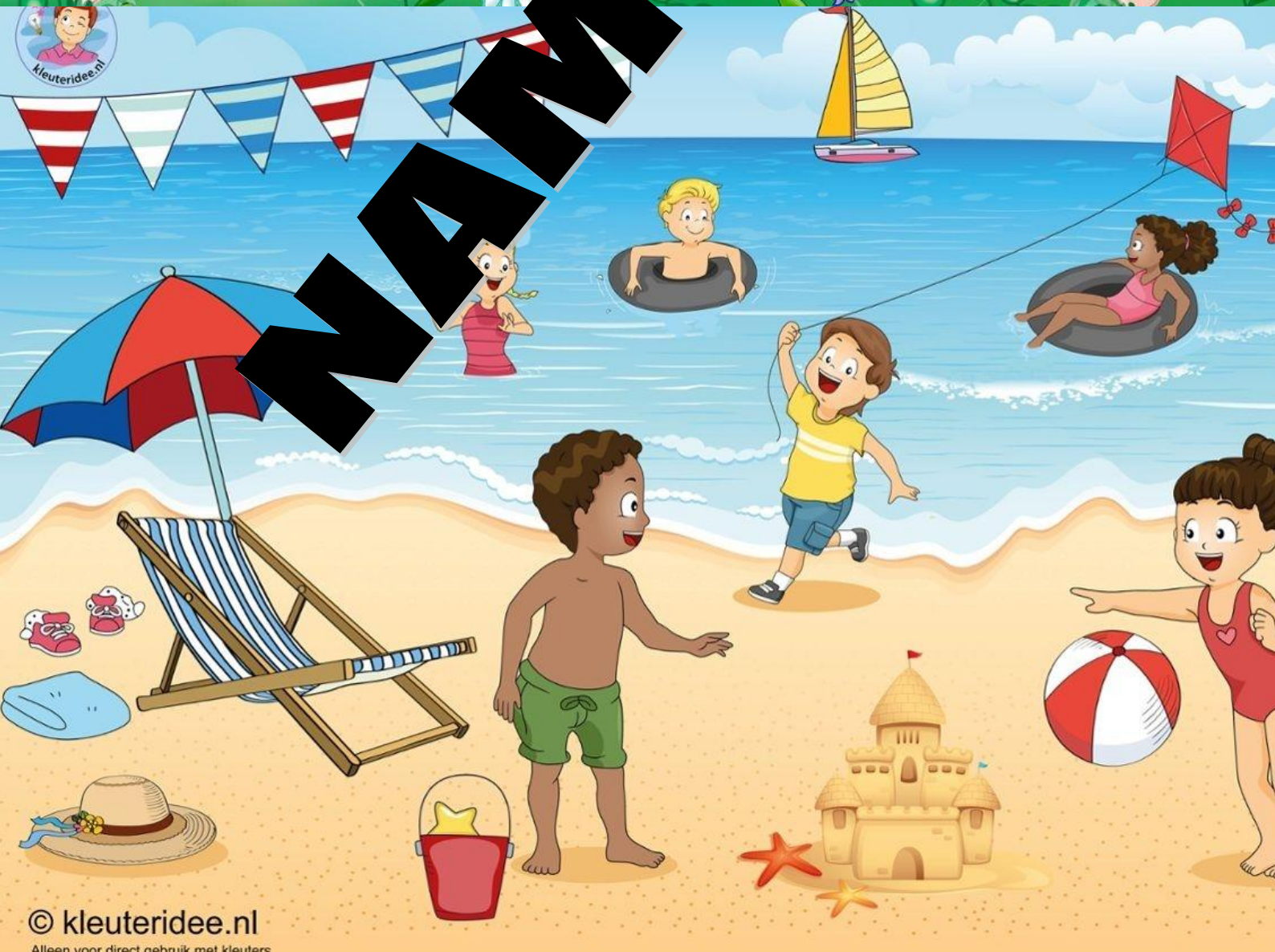

NAMUNA

© kleuteridee.nl
Alleen voor direct gebruik met kleuters

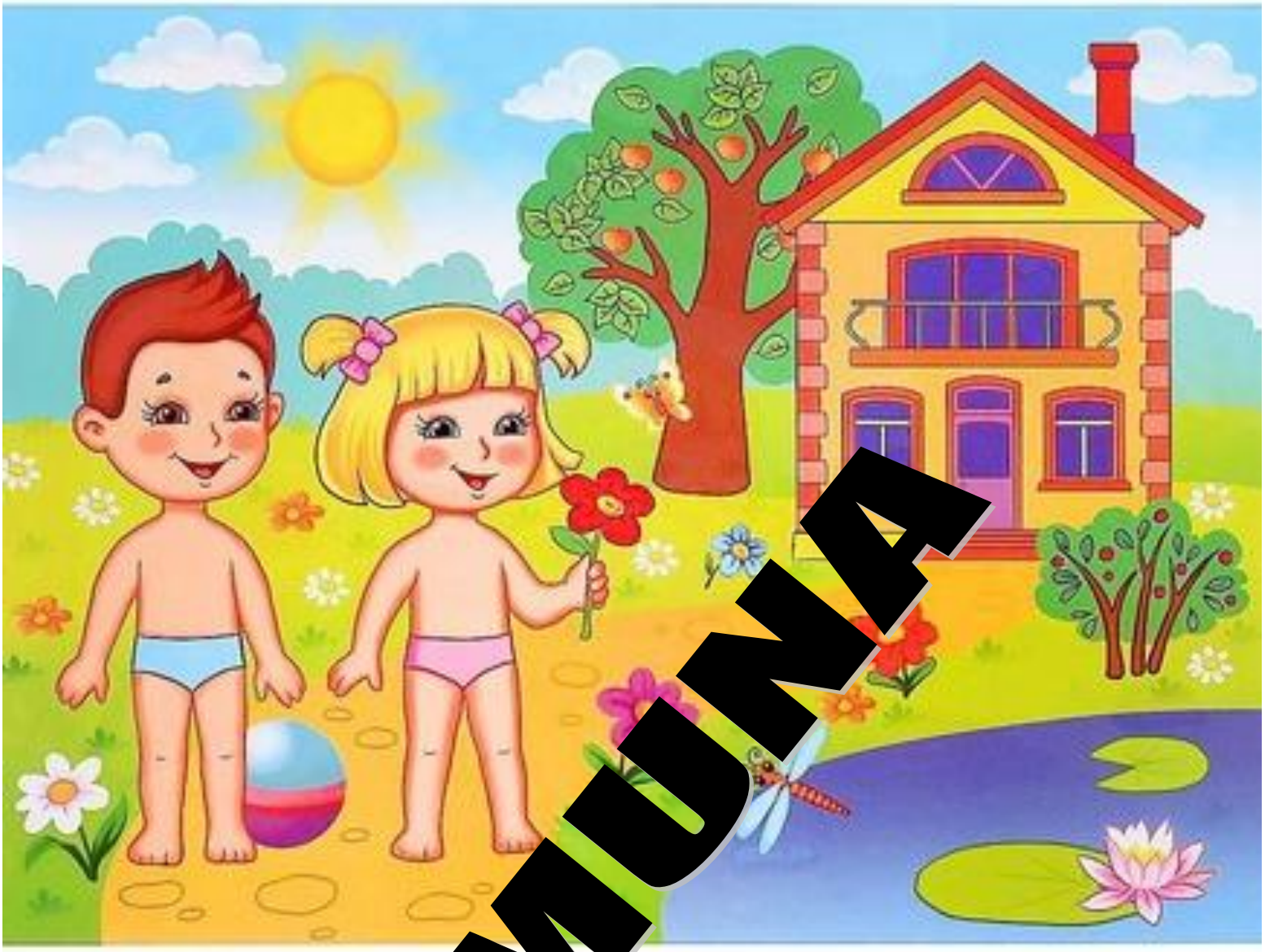

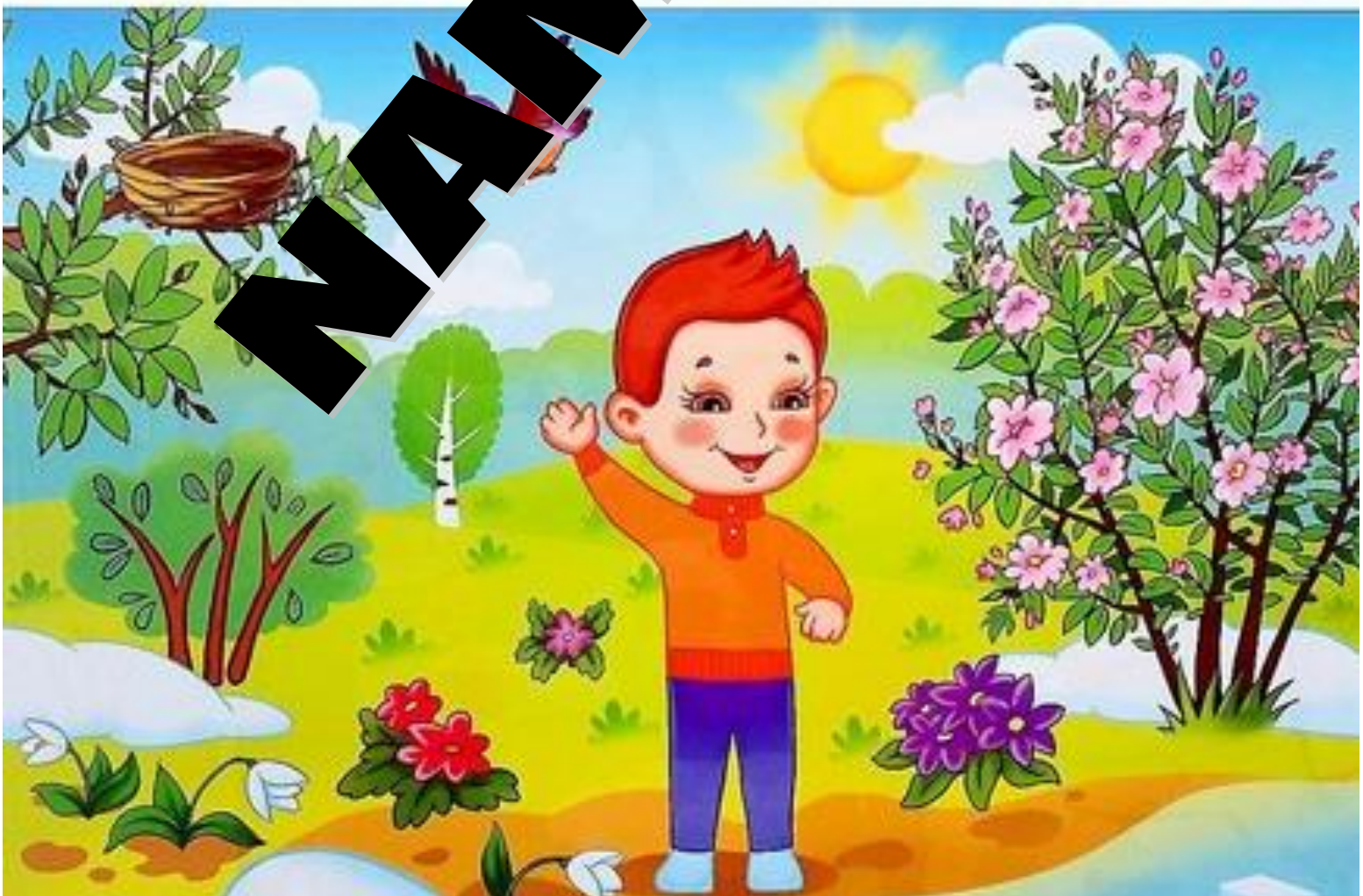

NAMUNA

Tasviriy faoliyat

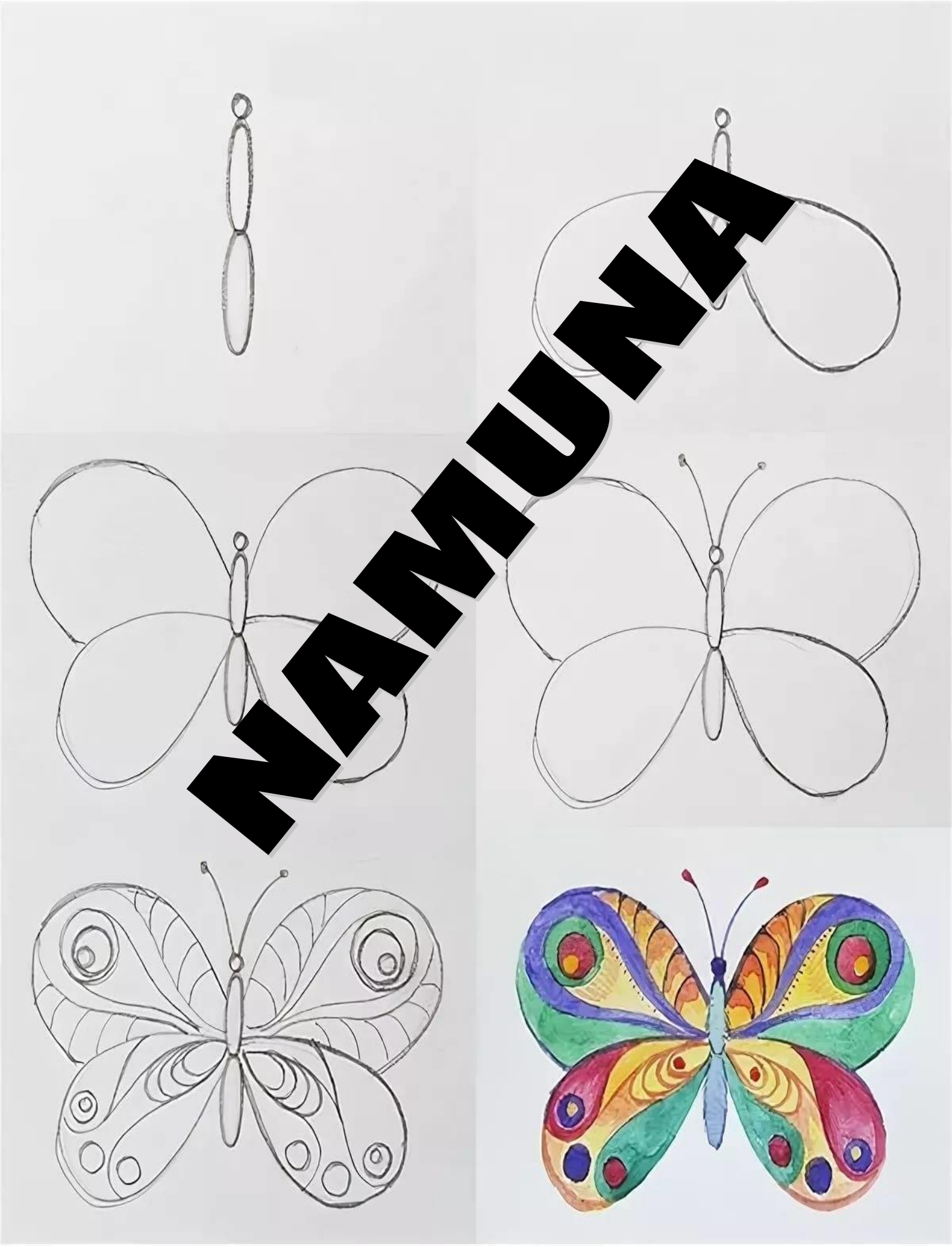

Tasviriy faoliyat

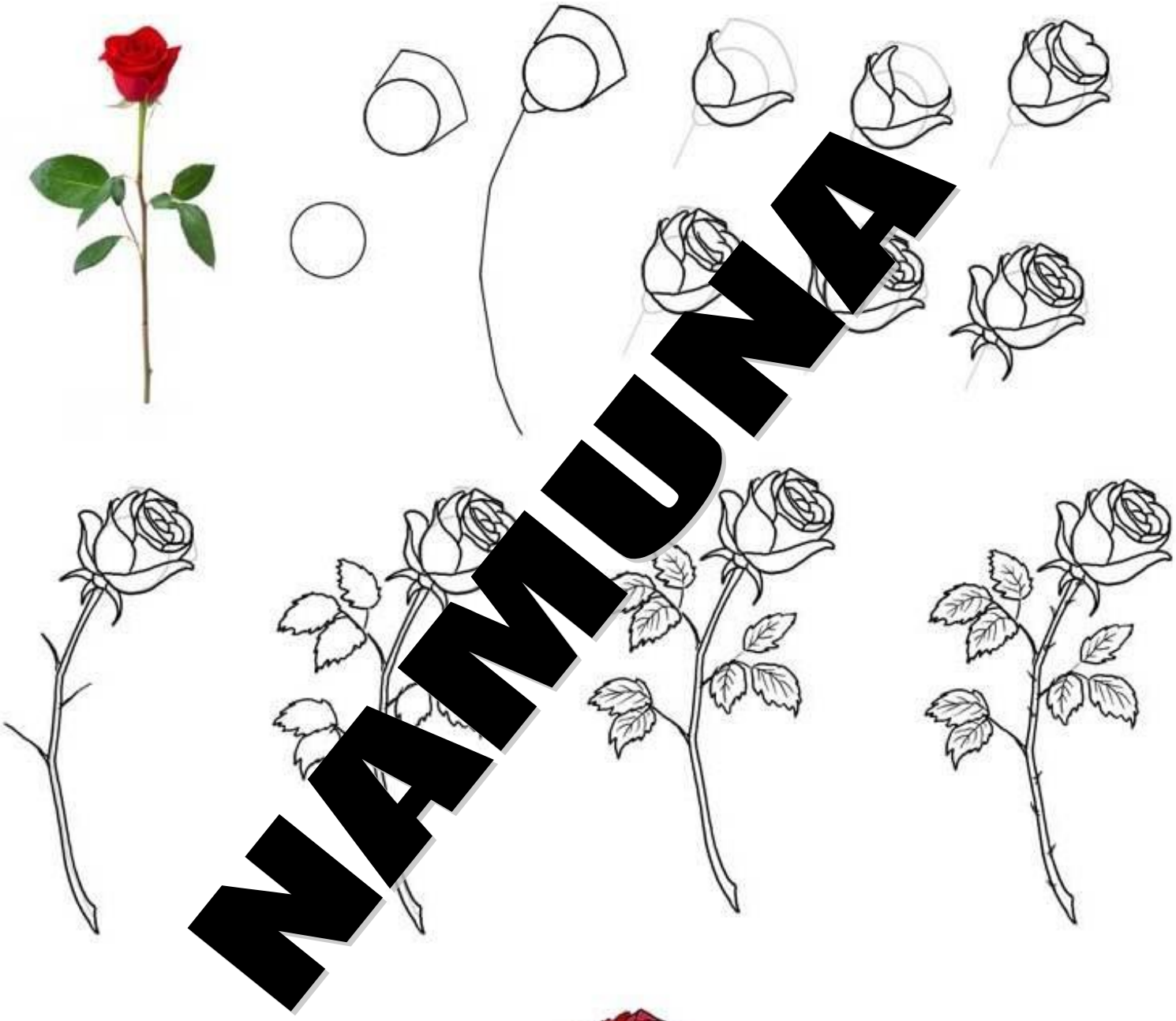

NAMUNA

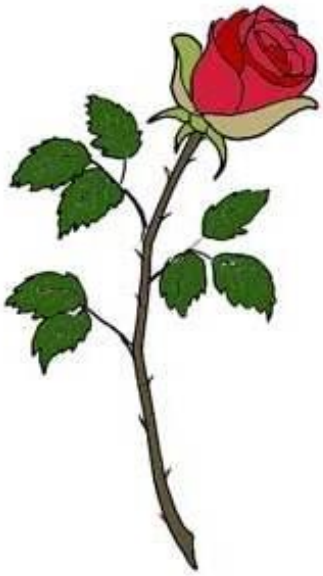

Bo'yash uchun

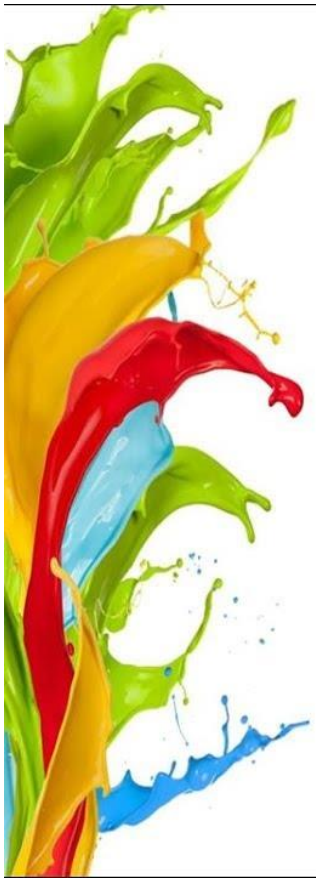

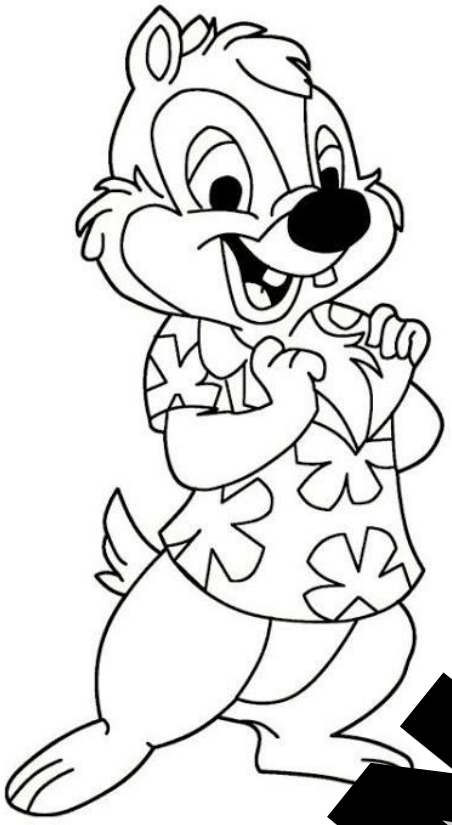

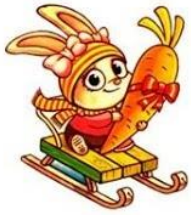

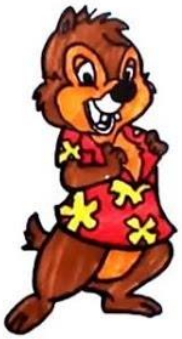

NAMUNA

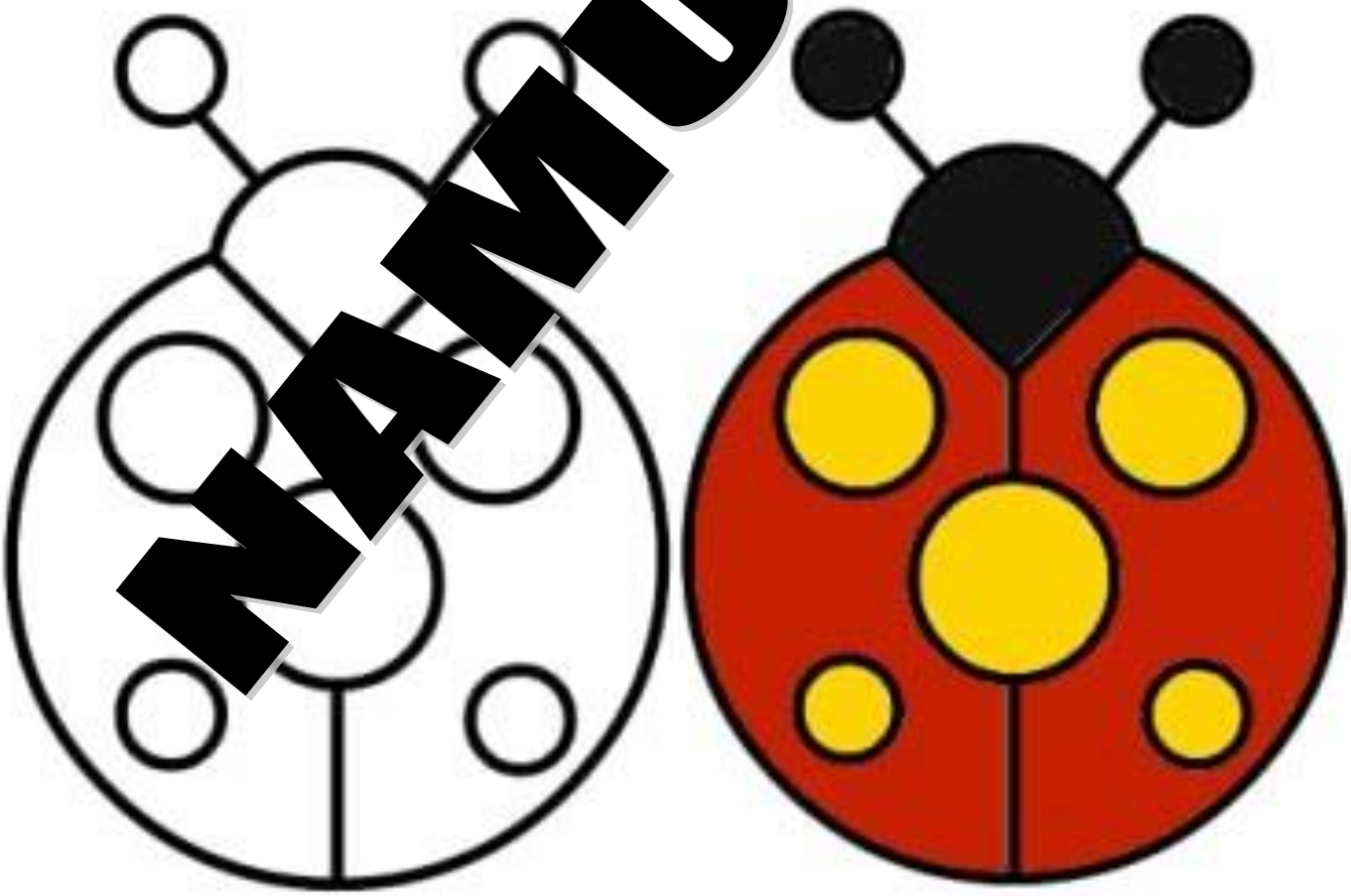

Bo'yash uchun

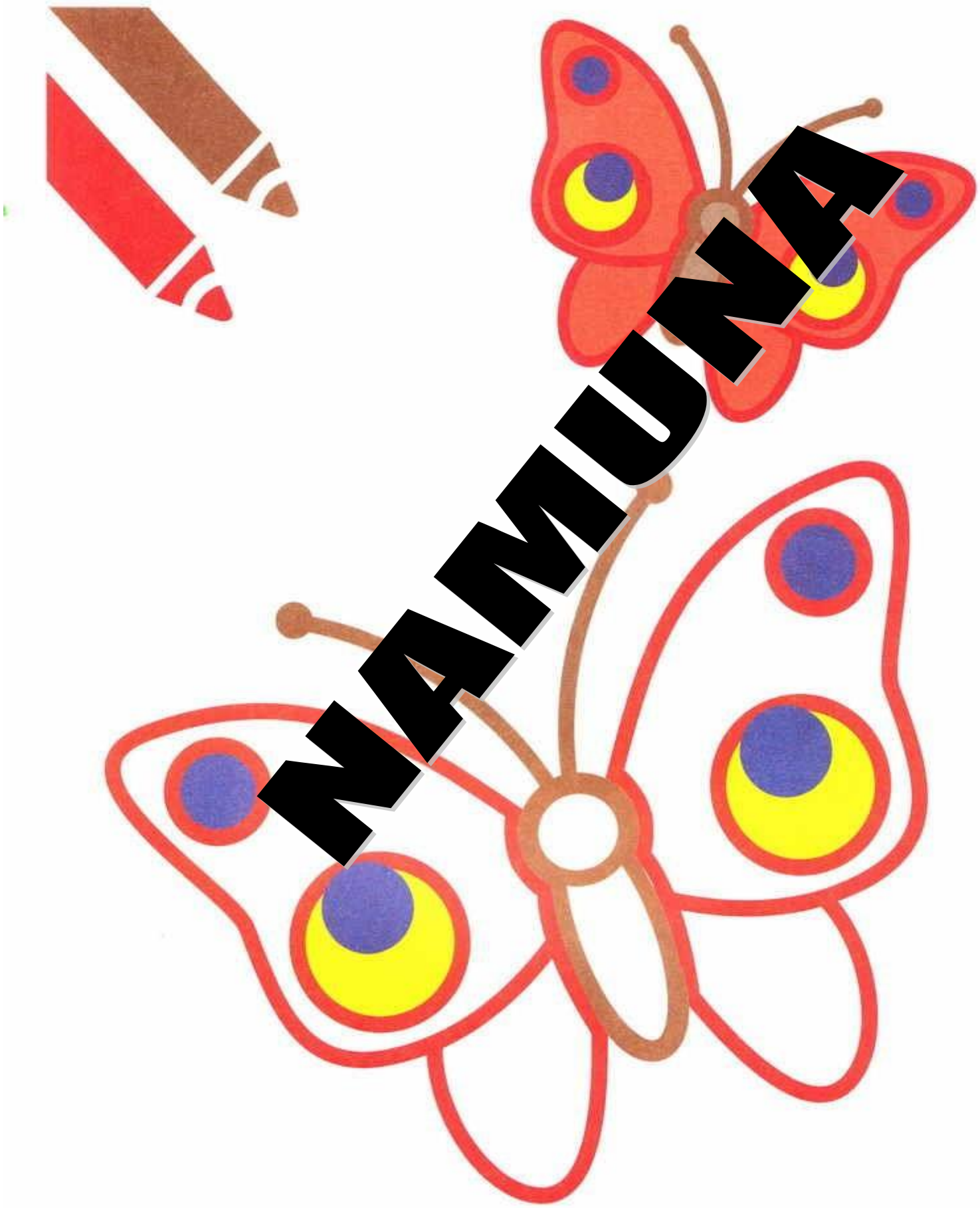

NAMUNA

Matematika

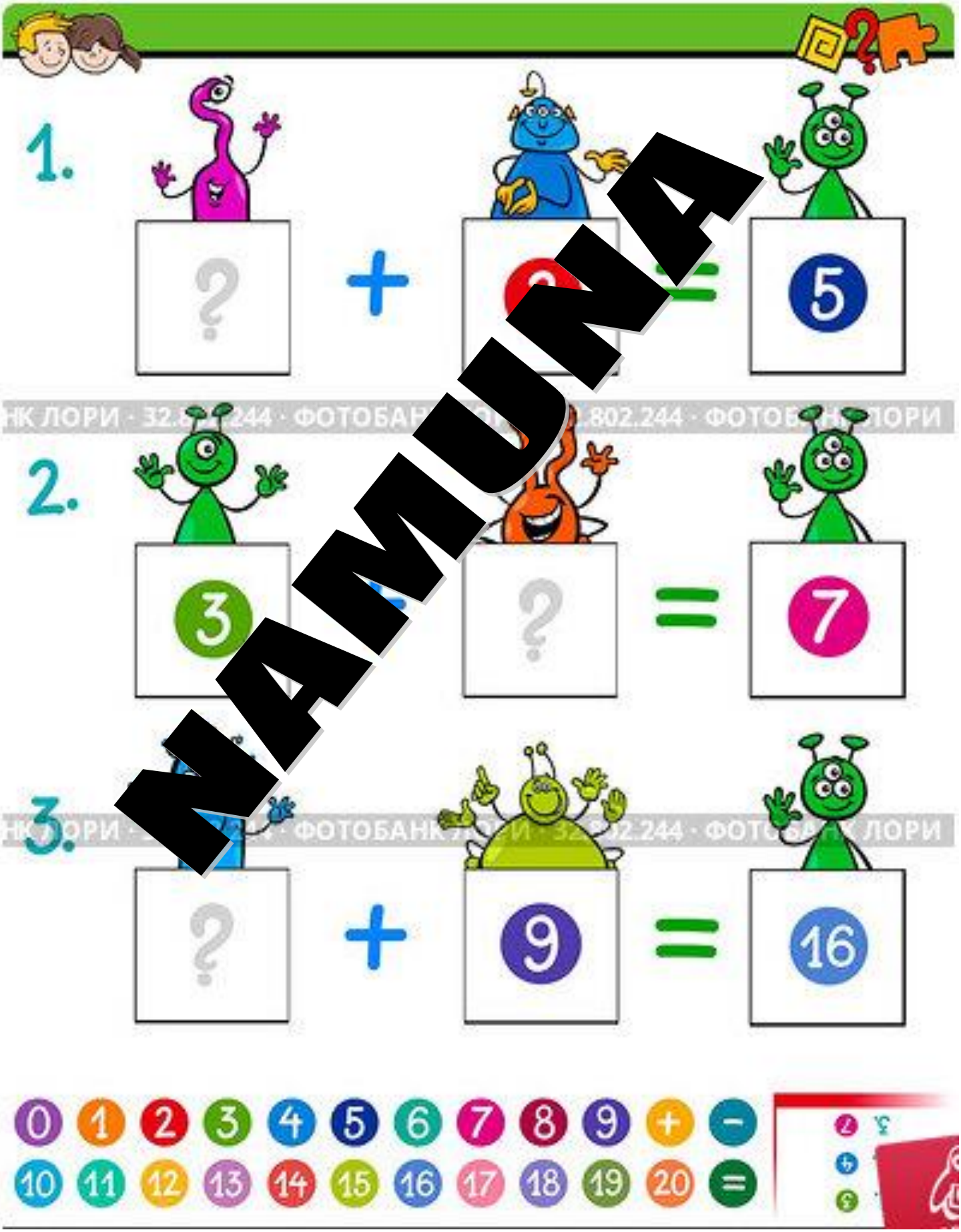

NAMUNA

Matematika

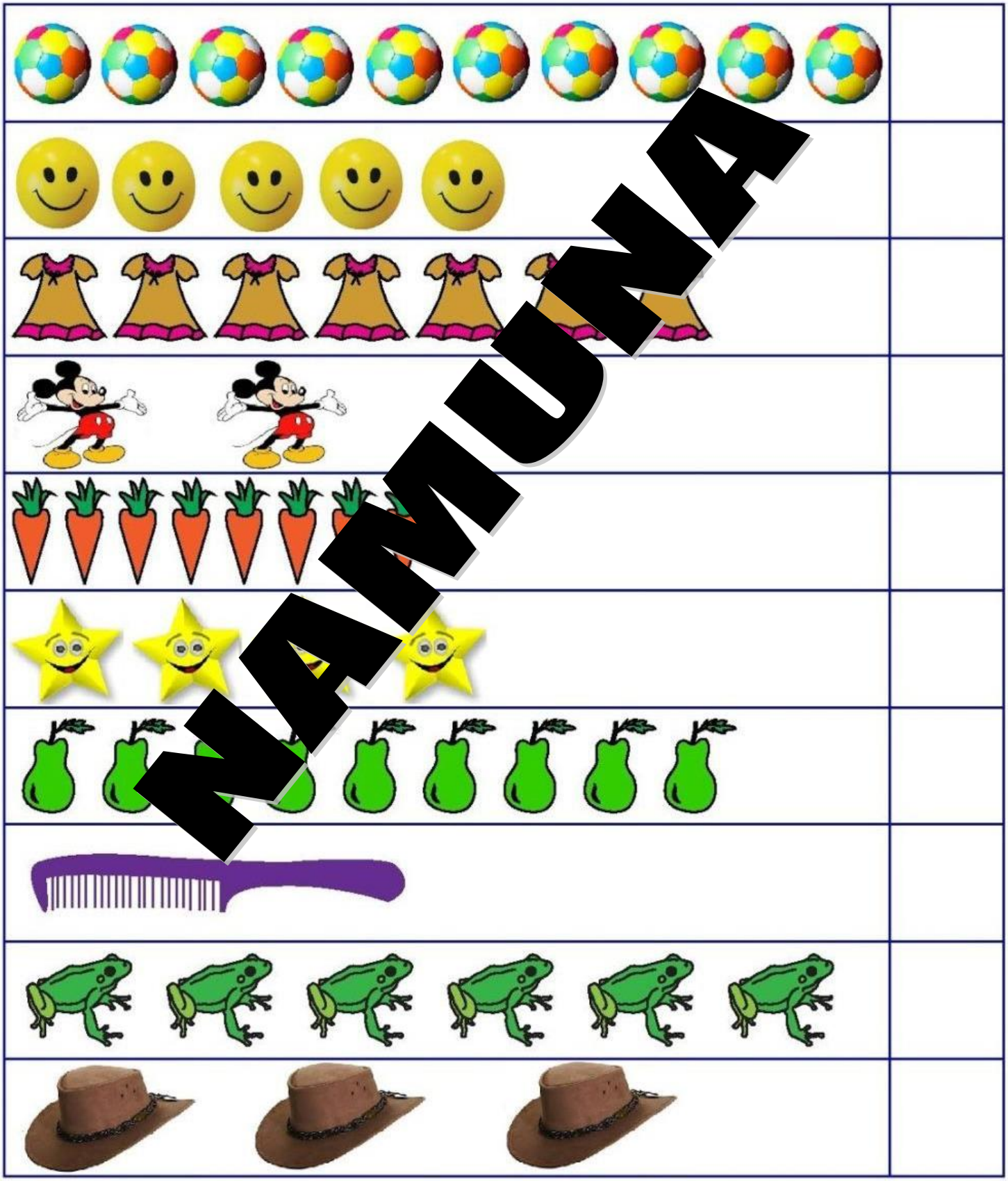

Count the number of pictures

NAMUNA

Matematika

SUMAS

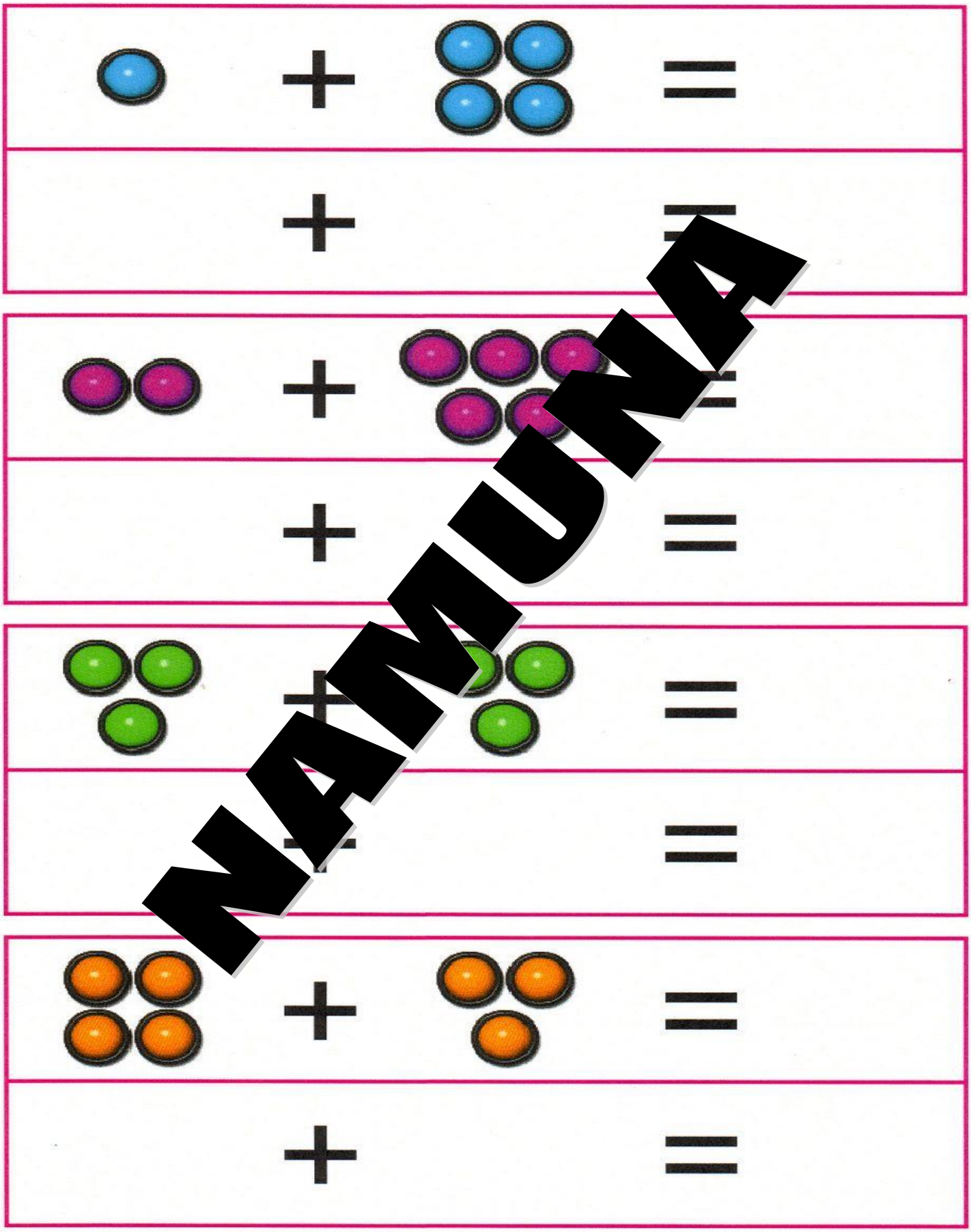

NAMUNA

Qirqish uchun

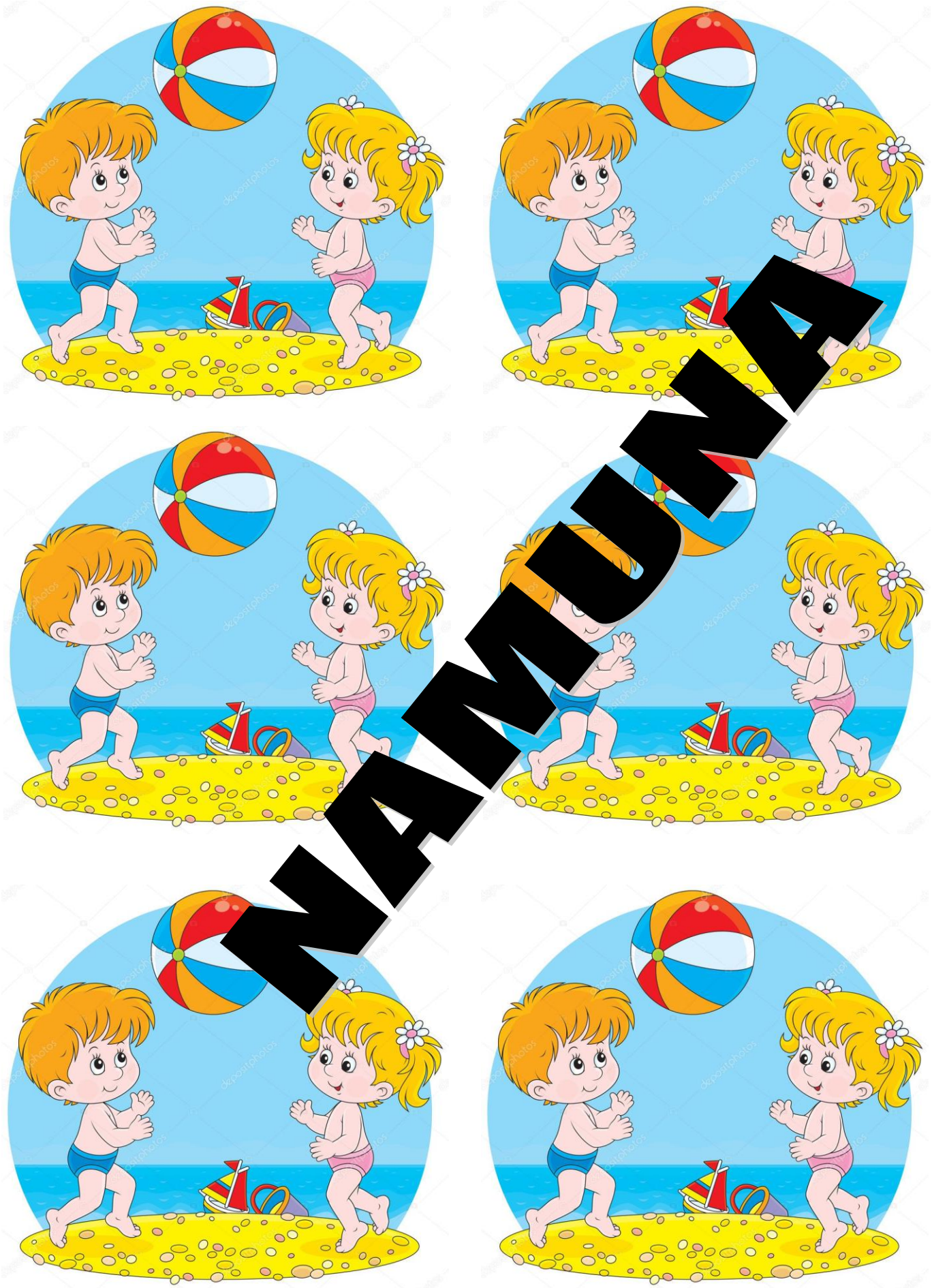

Qirqish uchun

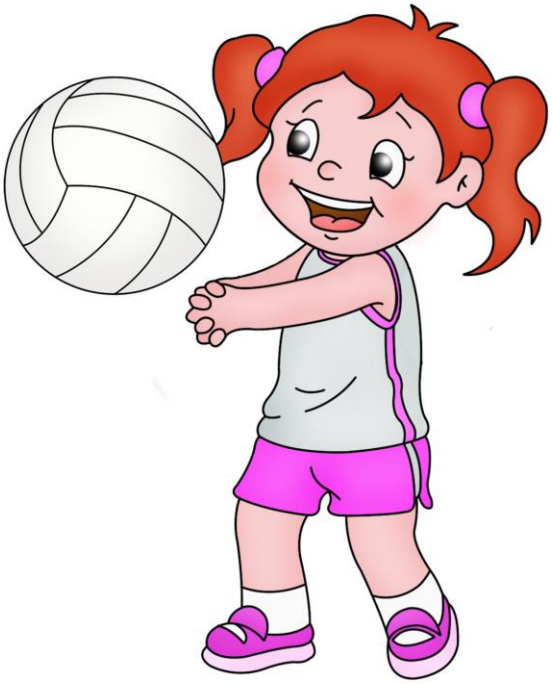

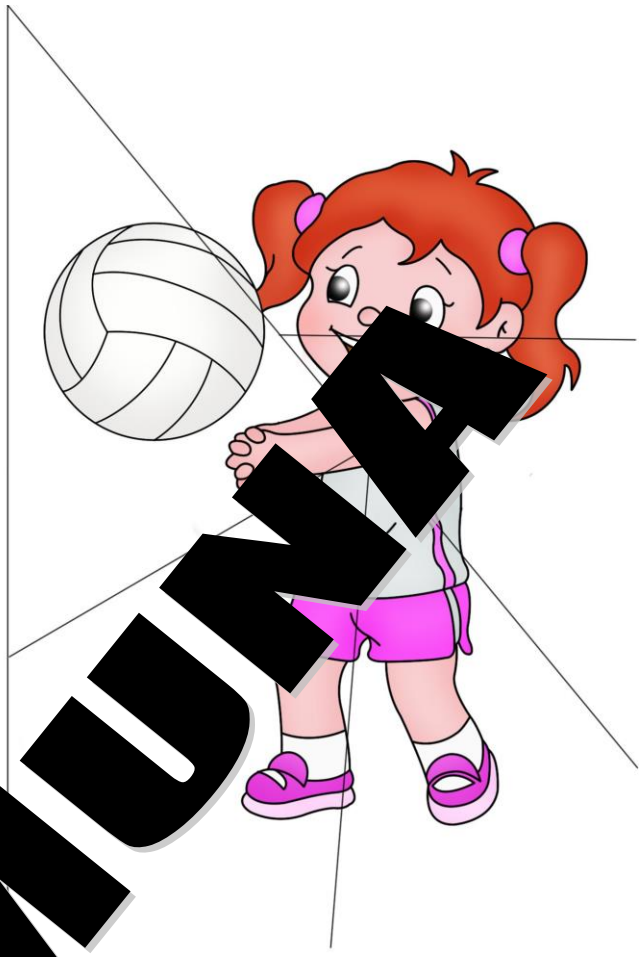

NAMUNA

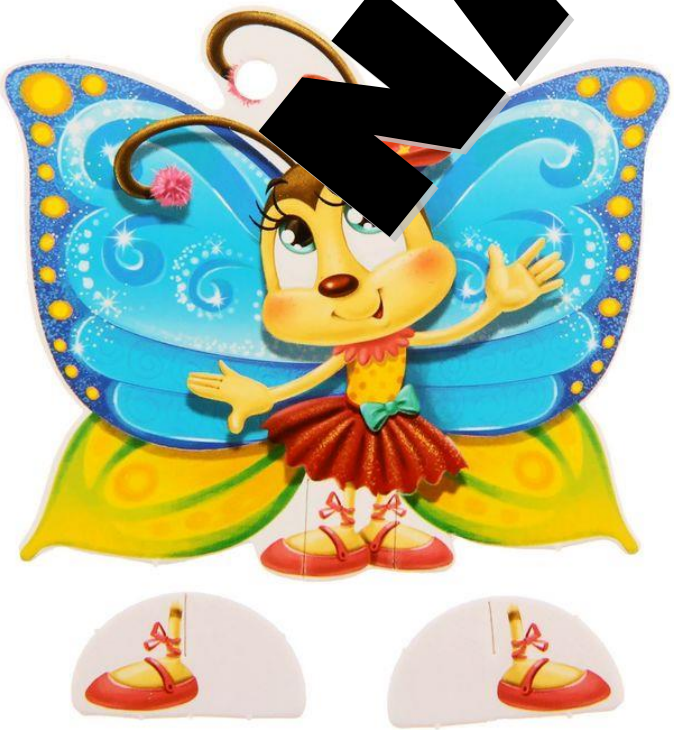

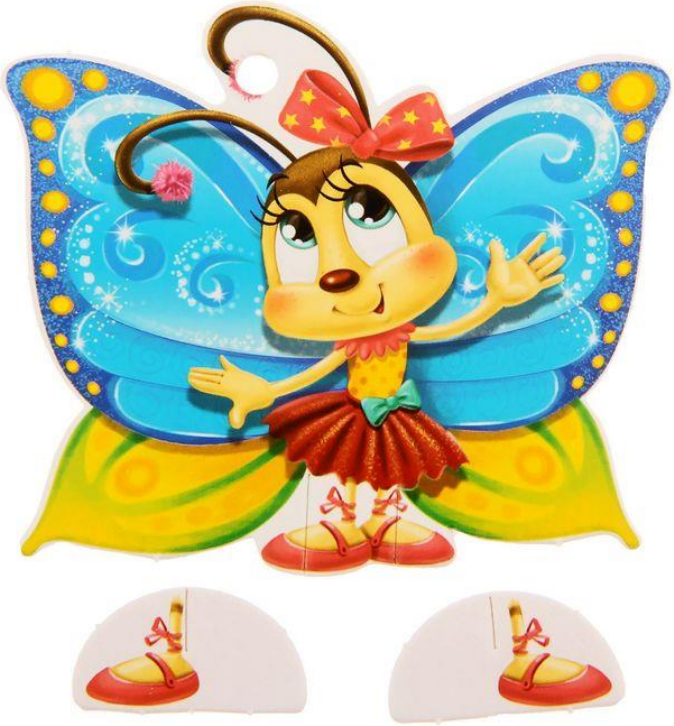

Farqini top

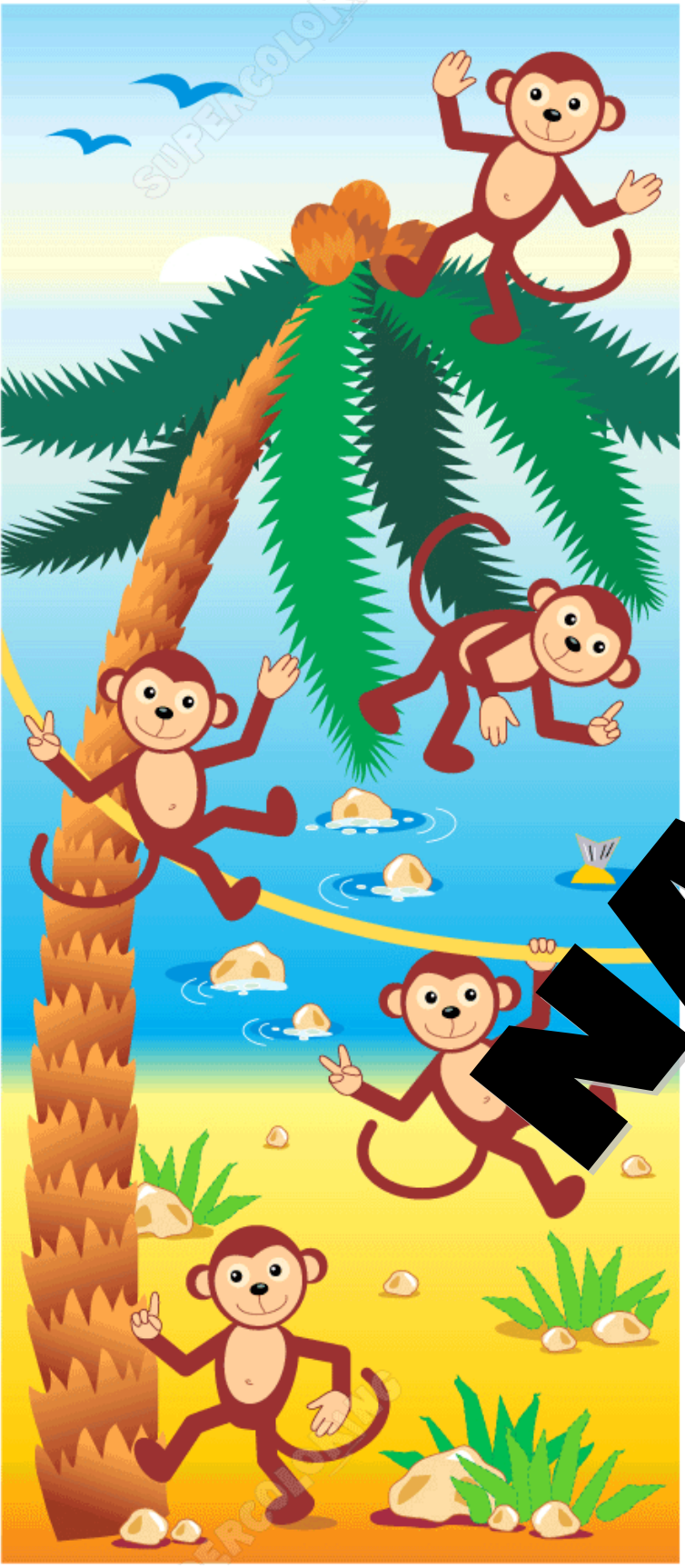

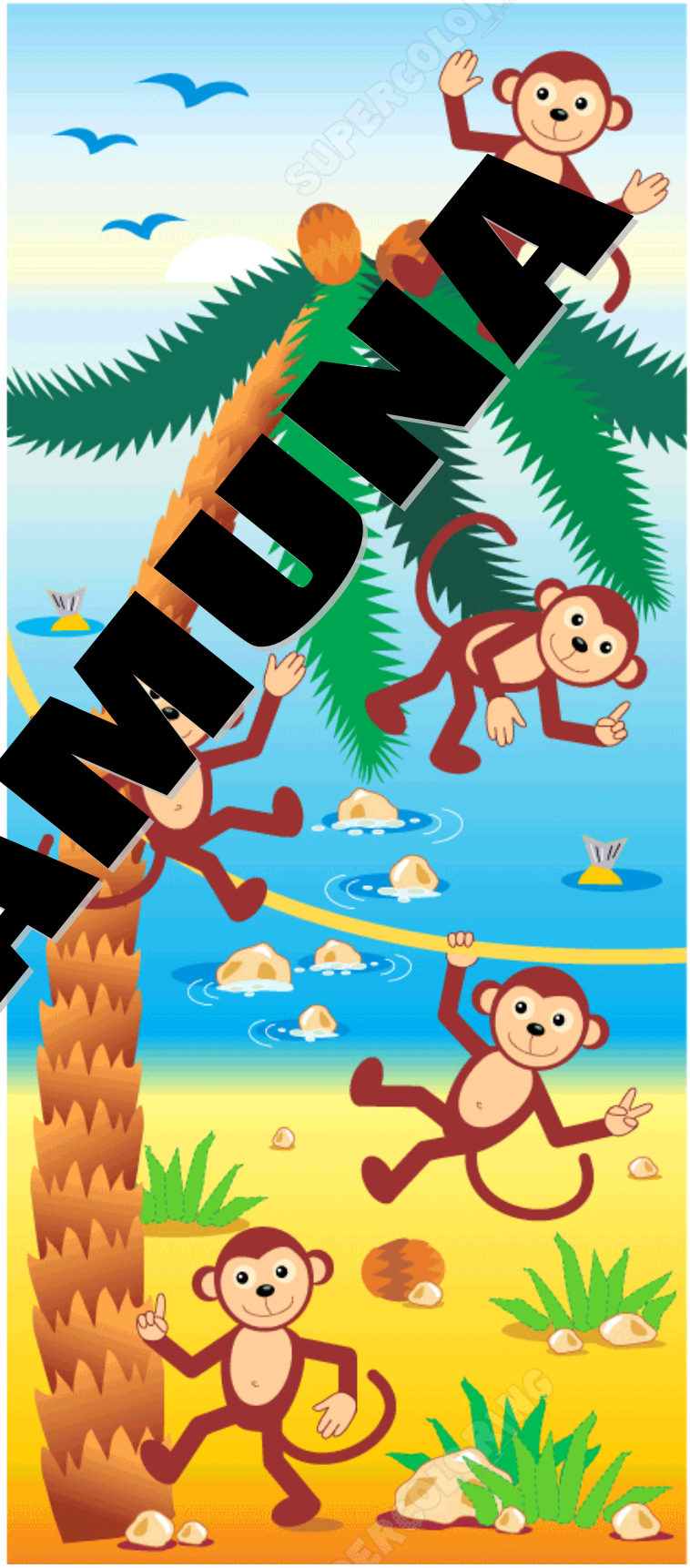

NAMUNA

Farqini top

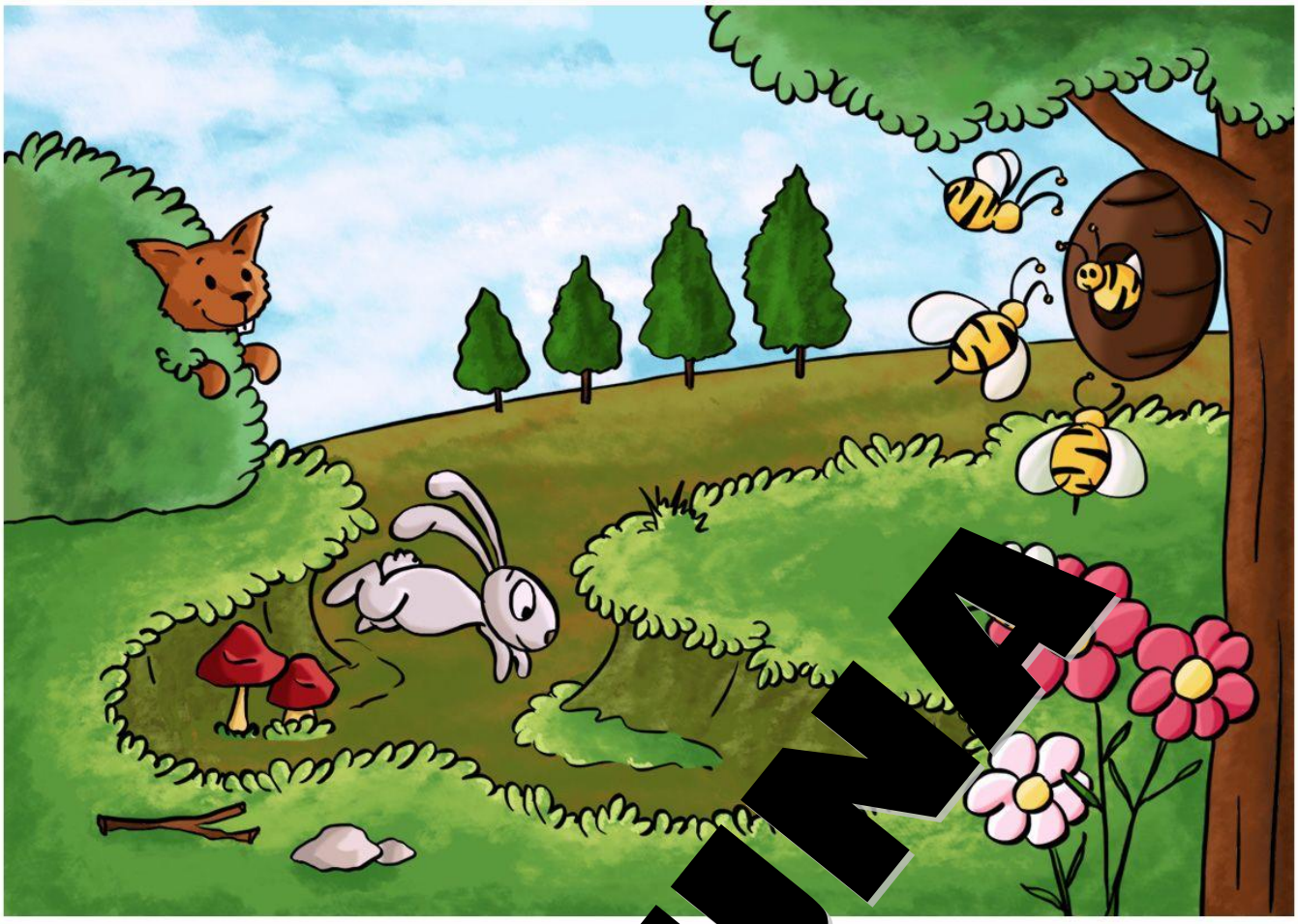

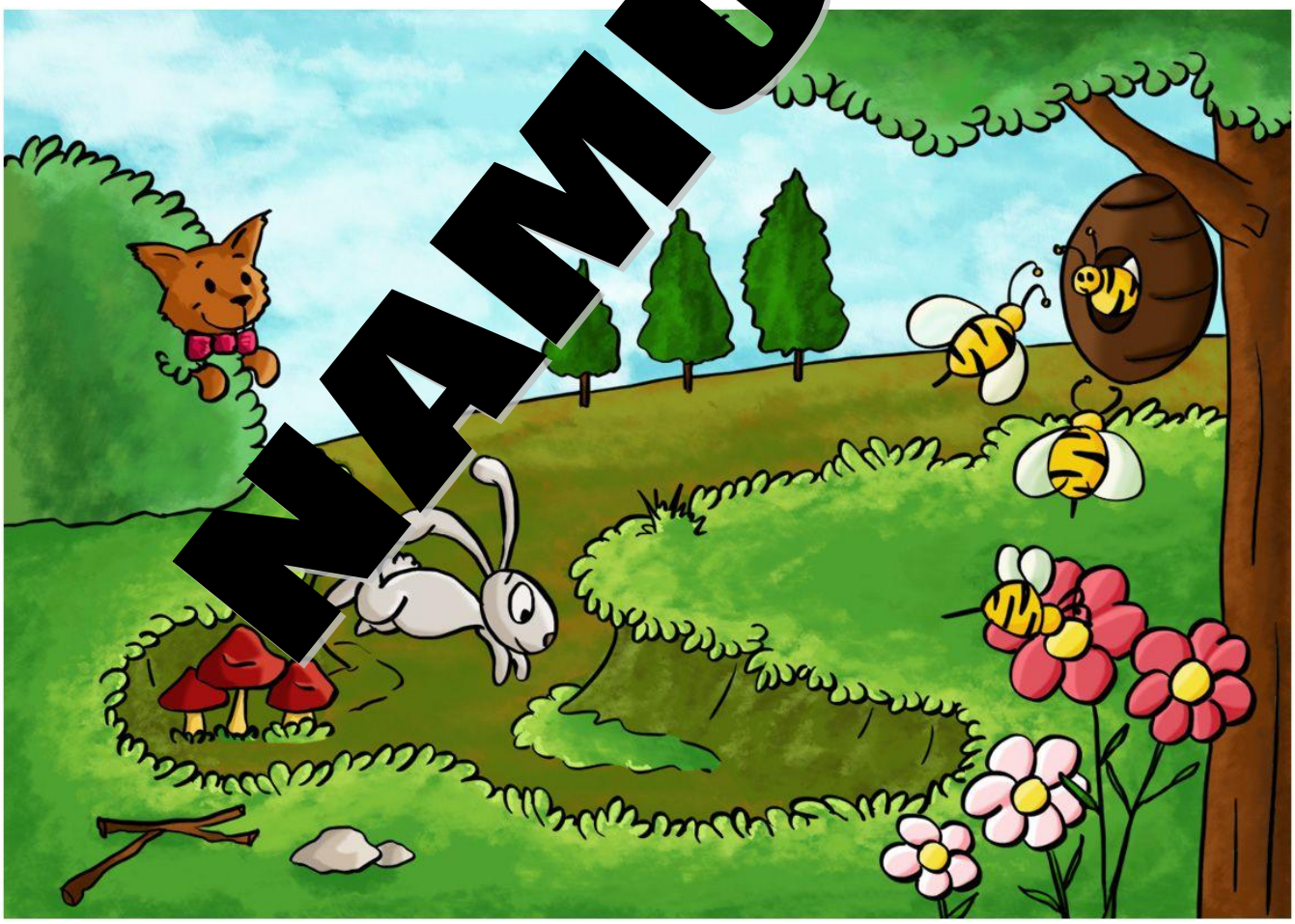

NAMUNA

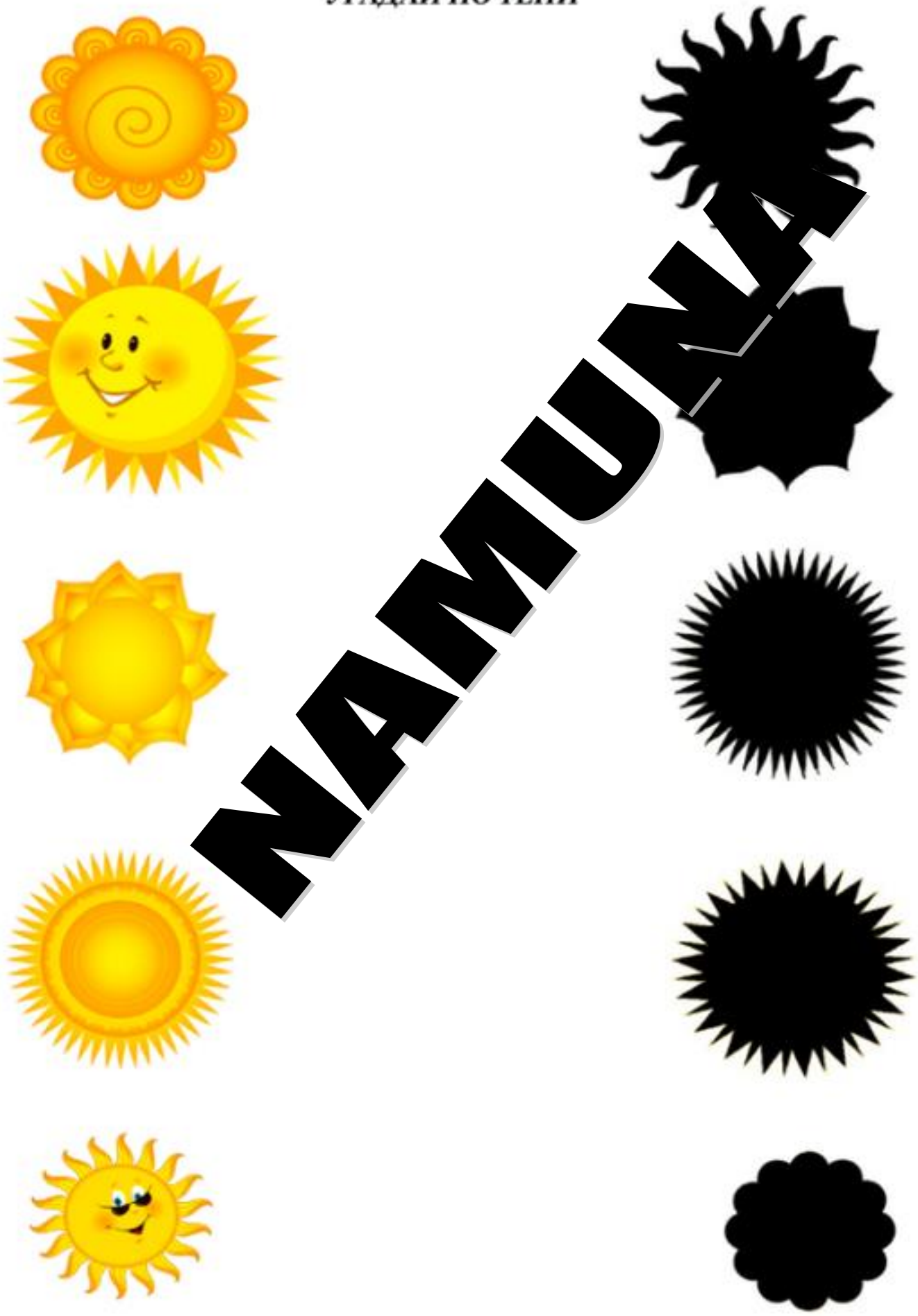

O'rnini top!

УГАДАЙ ПО ТЕНИ

NAMUNA

O'rnini top!

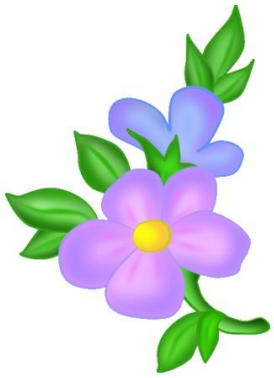

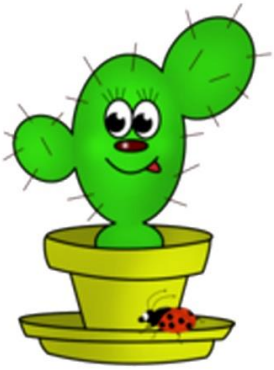

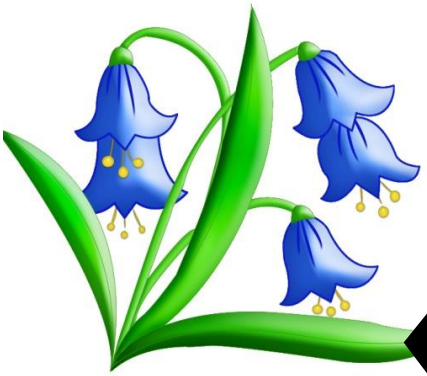

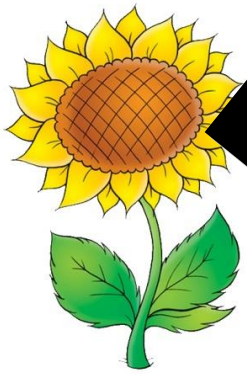

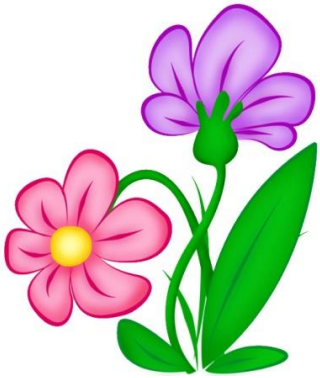

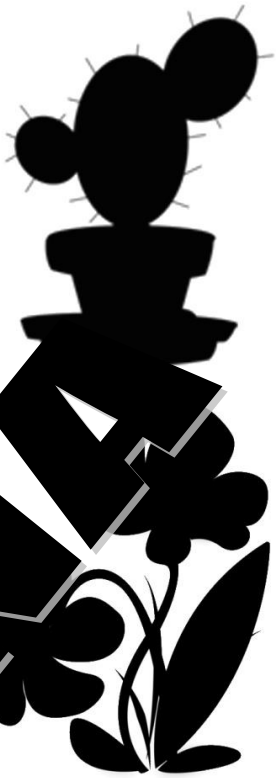

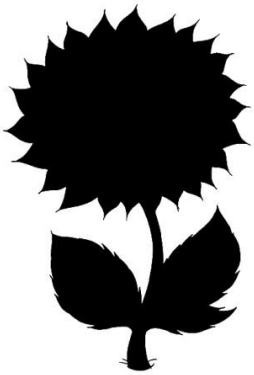

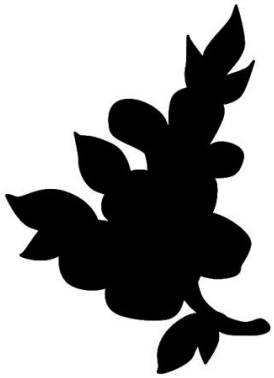

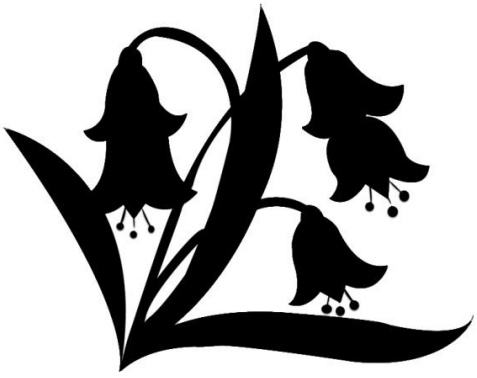

NAMUNA

Applikatsiya

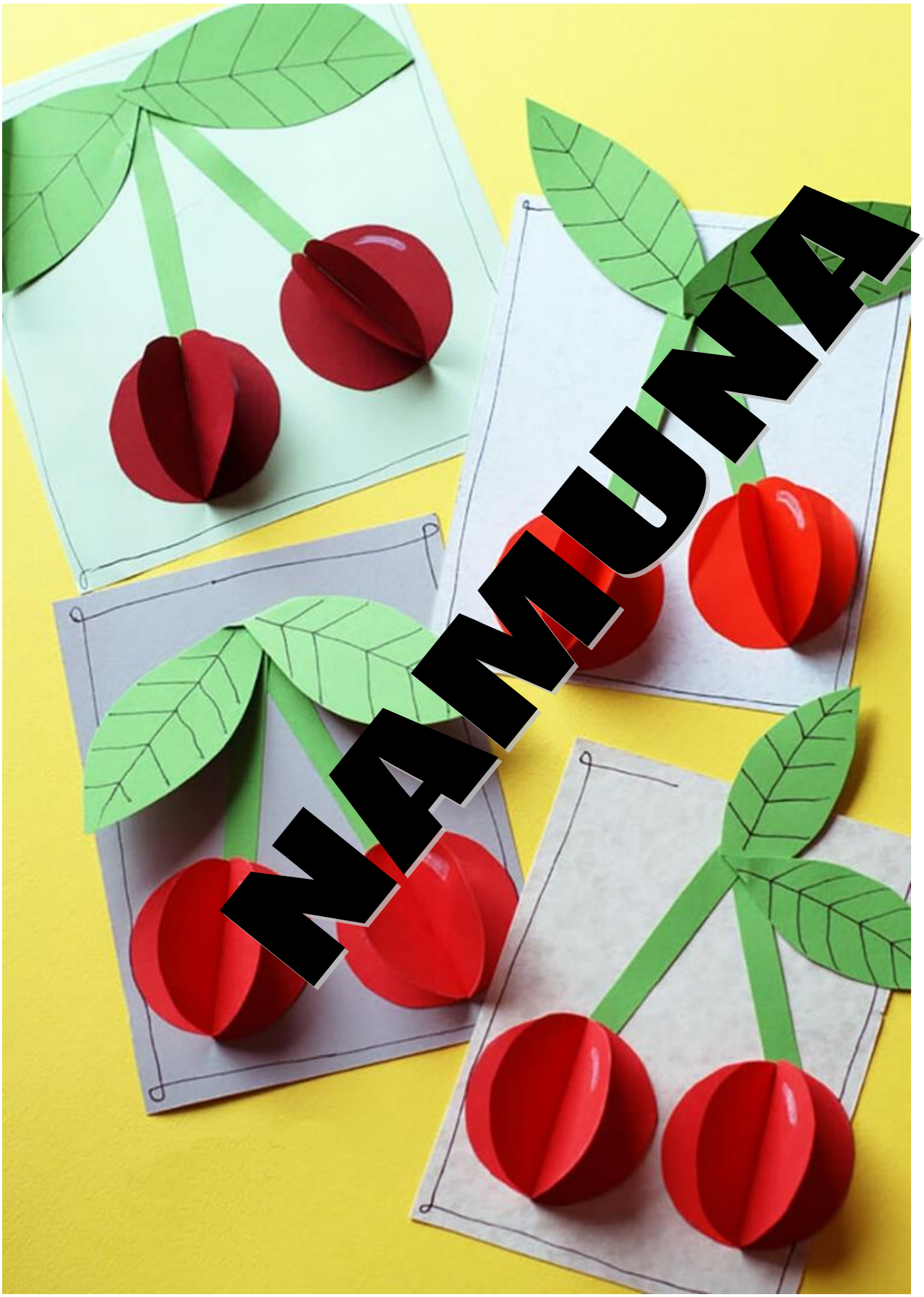

Applikatsiya

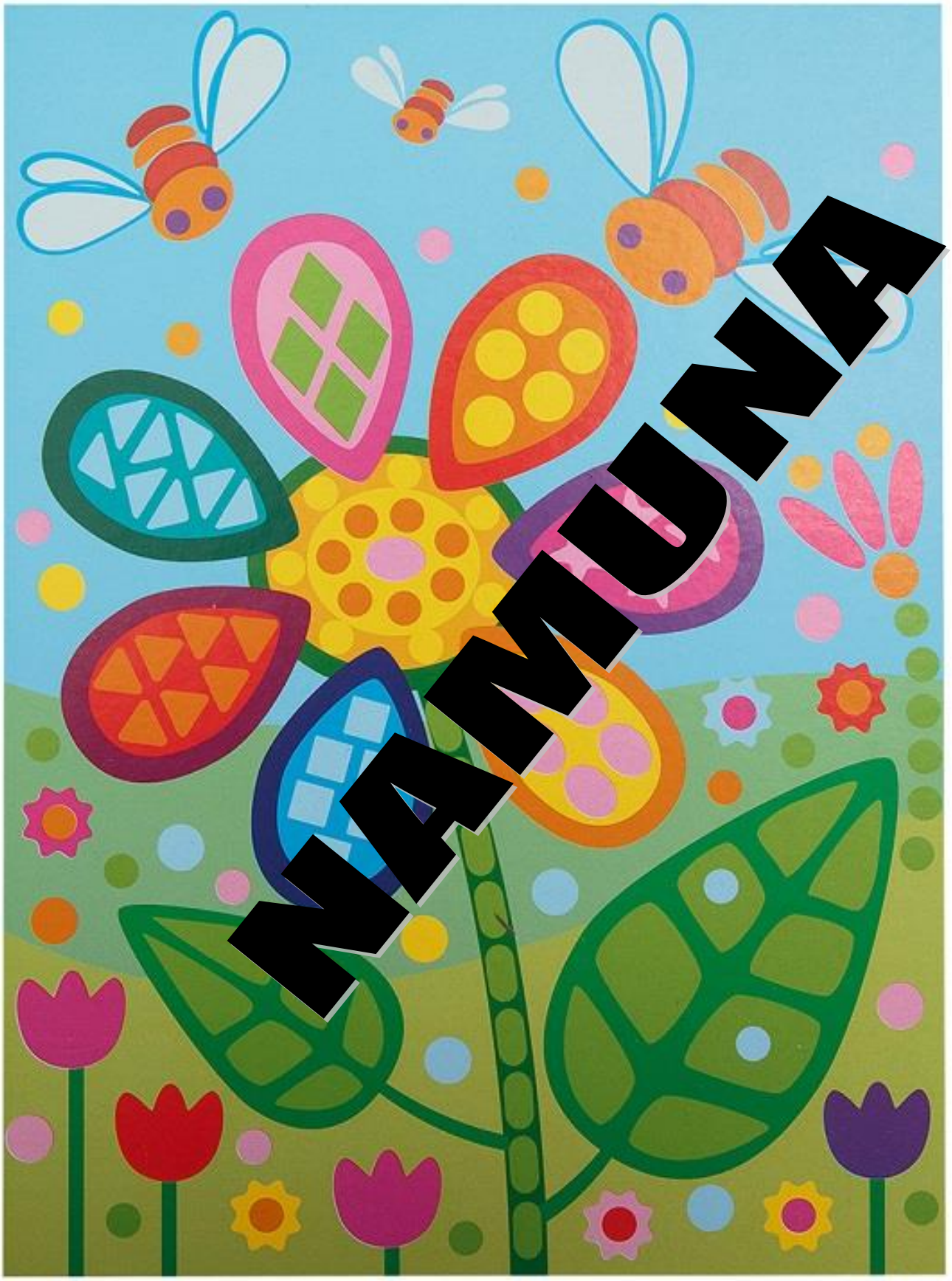

Rag'bat kartochkalari

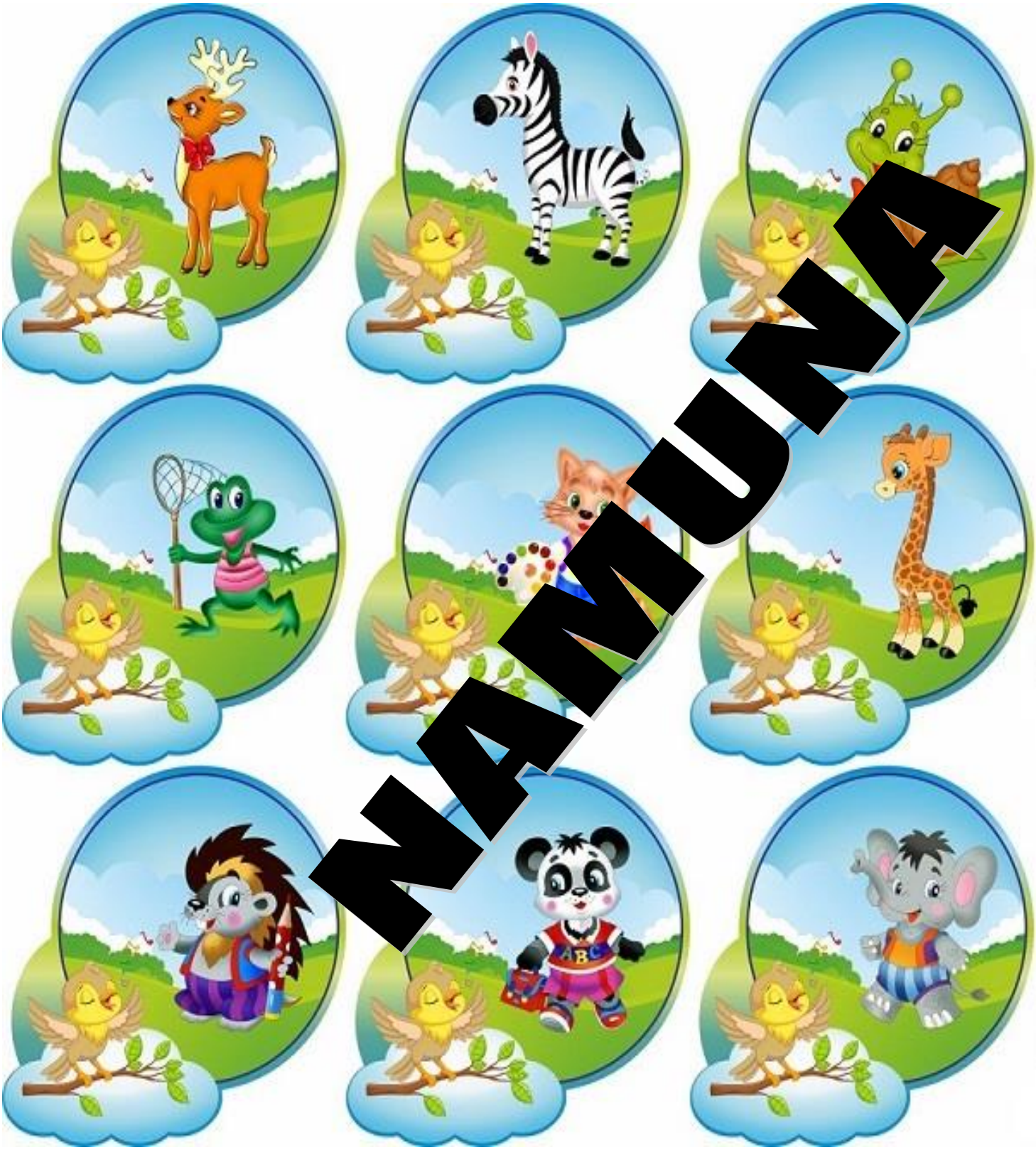